Complementary Angles (C)

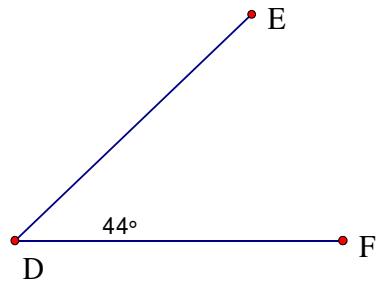

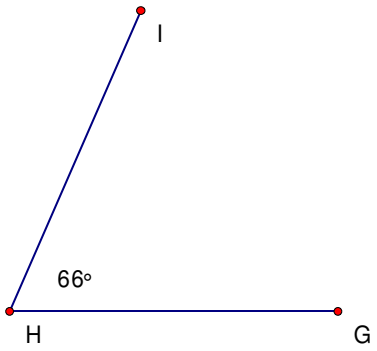

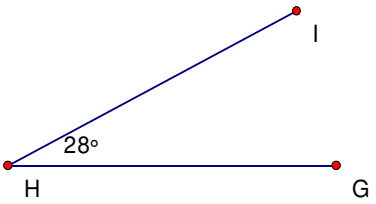

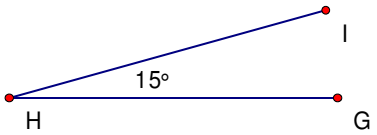

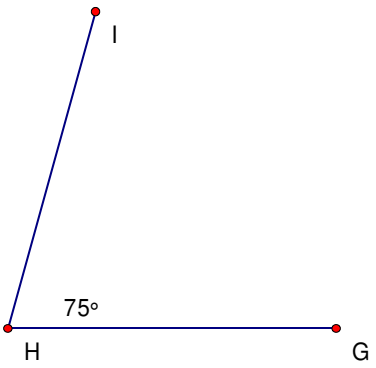

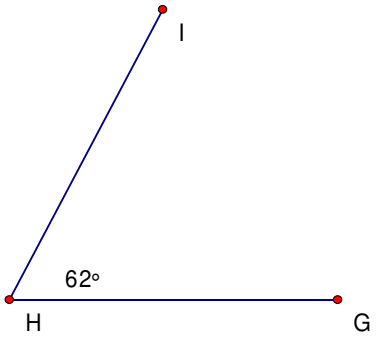

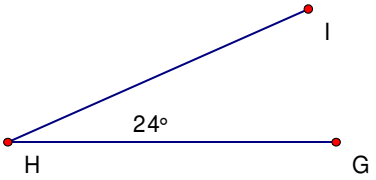

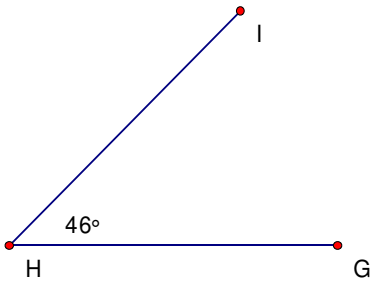

Instructions: Match the angles on the left with their complementary angles on the right.

Complementary Angles (C) Answers

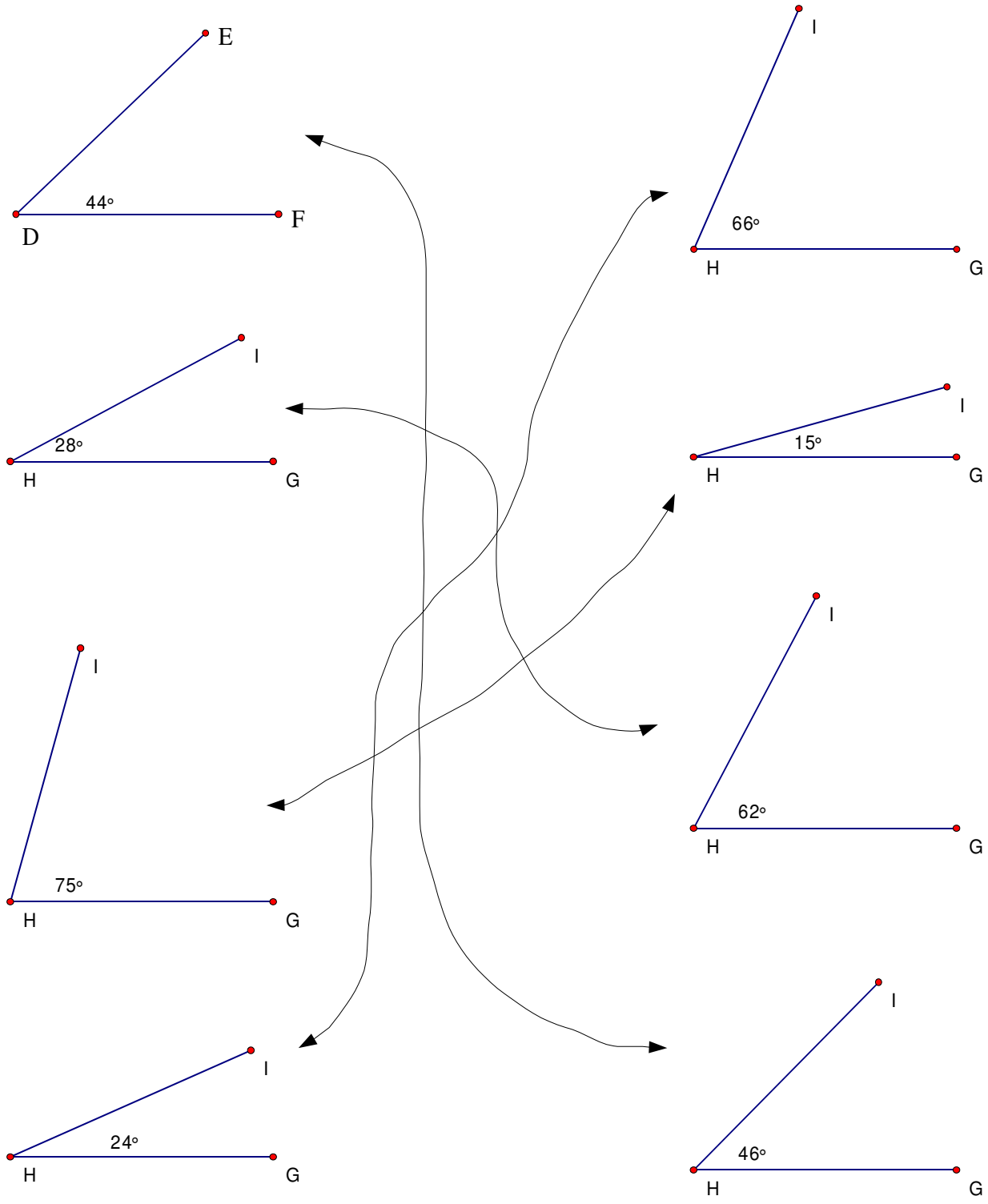

Instructions: Identify the missing angle measurement in each set of complementary angles.