Surface Area of Triangular Prisms (2)

1)

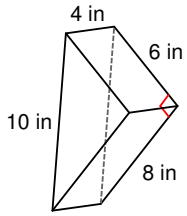

2)

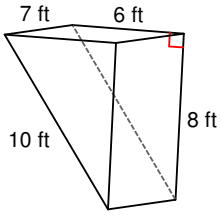

3)

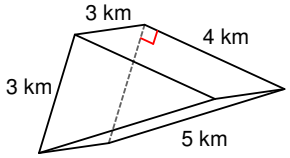

4)

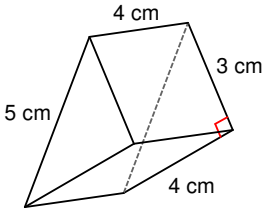

5)

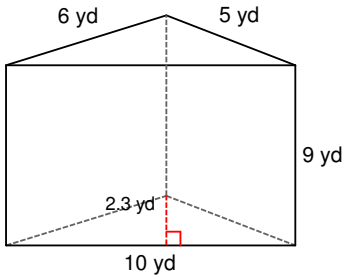

6)

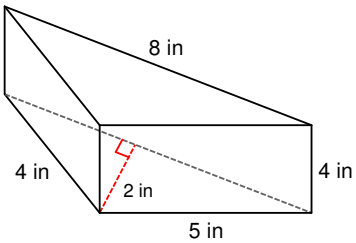

Created with Infinite Pre-Algebra / www.kutasoftware.com

Free Math Worksheets at http://www.math-drills.com

Surface Area of Triangular Prisms (2) Answers

1)

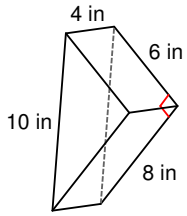

144 in²

2)

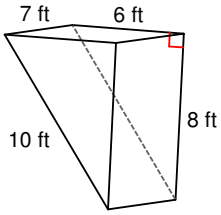

216 ft²

3)

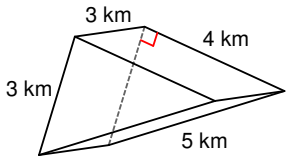

48 km²

4)

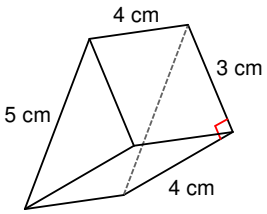

60 cm²

5)

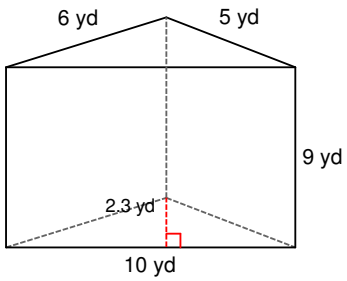

212 yd²

6)

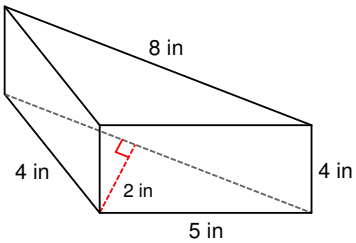

84 in²

Created with Infinite Pre-Algebra / www.kutasoftware.com

Free Math Worksheets at http://www.math-drills.com