Lattice Multiplication (G)

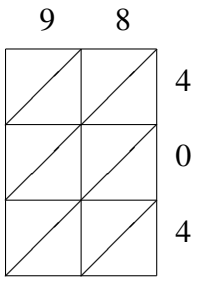

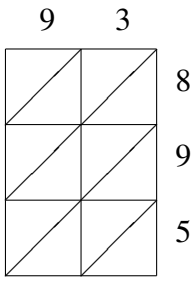

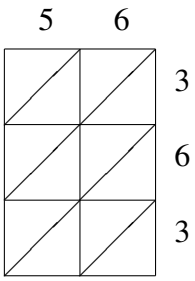

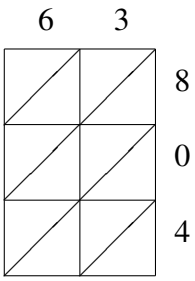

Use lattice multiplication to find each product.

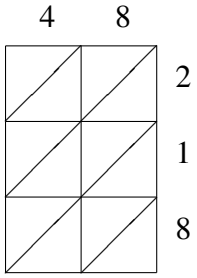

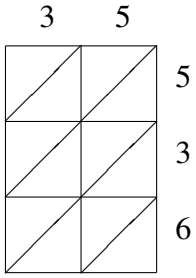

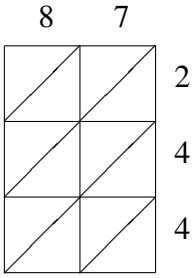

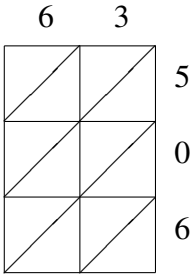

$98 \times 404 =$ _____ $93 \times 895 =$ _____ $56 \times 363 =$ _____ $63 \times 804 =$ _____

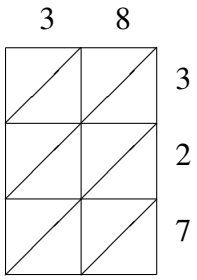

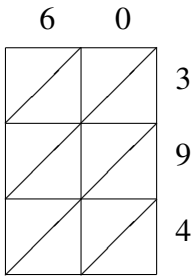

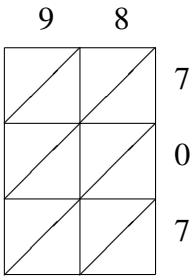

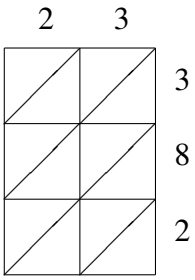

$48 \times 218 =$ _____ $35 \times 536 =$ _____ $87 \times 244 =$ _____ $63 \times 506 =$ _____

$38 \times 327 =$ _____ $60 \times 394 =$ _____ $98 \times 707 =$ _____ $23 \times 382 =$ _____