Lattice Multiplication (H)

Use lattice multiplication to find each product.

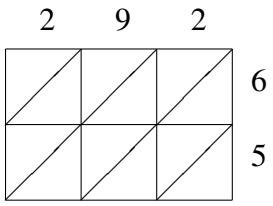

$292 \times 65 =$ _____

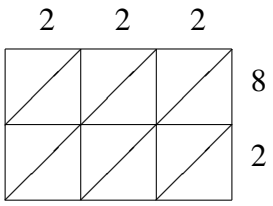

$222 \times 82 =$ _____

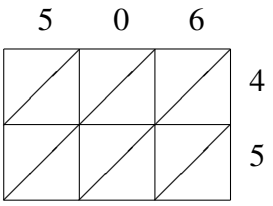

$506 \times 45 =$ _____

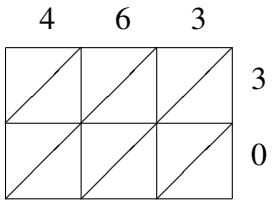

$463 \times 30 =$ _____

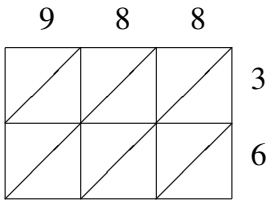

$988 \times 36 =$ _____

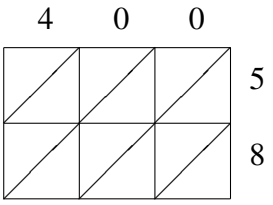

$400 \times 58 =$ _____

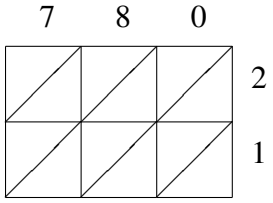

$780 \times 21 =$ _____

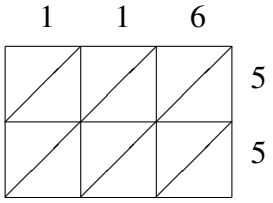

$116 \times 55 =$ _____

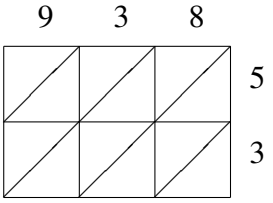

$938 \times 53 =$ _____

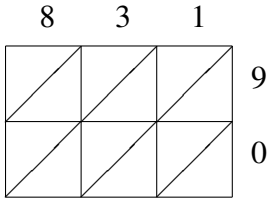

$831 \times 90 =$ _____

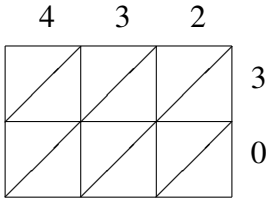

$432 \times 30 =$ _____

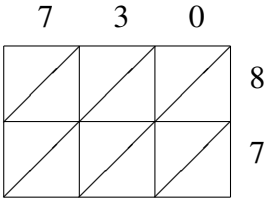

$730 \times 87 =$ _____