Lattice Multiplication (B)

Use lattice multiplication to find each product.

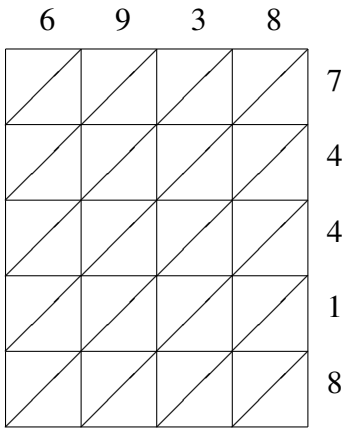

$6938 \times 74418 =$ _____

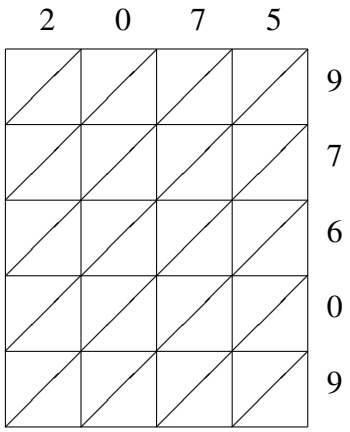

$2075 \times 97609 =$ _____

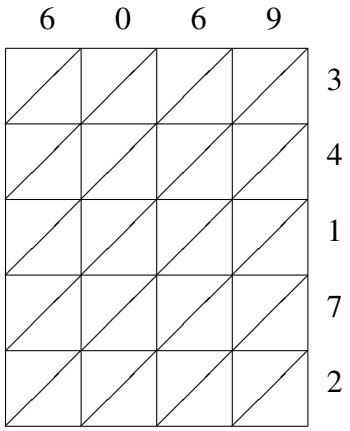

$6069 \times 34172 =$ _____

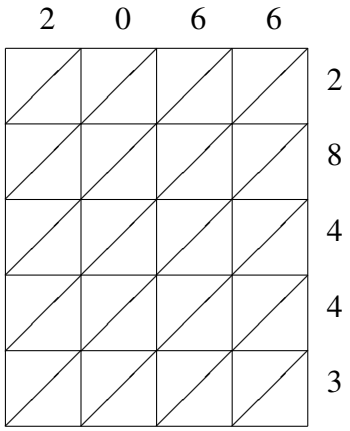

$2066 \times 28443 =$ _____

Lattice Multiplication (B) Answers

Use lattice multiplication to find each product.

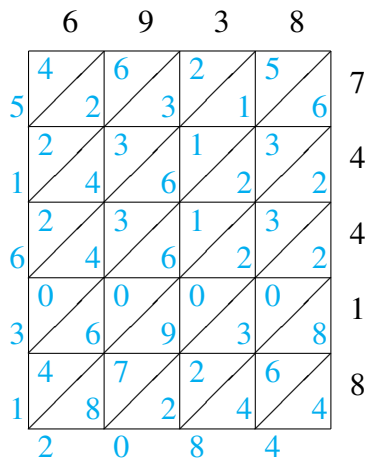

$6938 \times 74418 = 516,312,084$

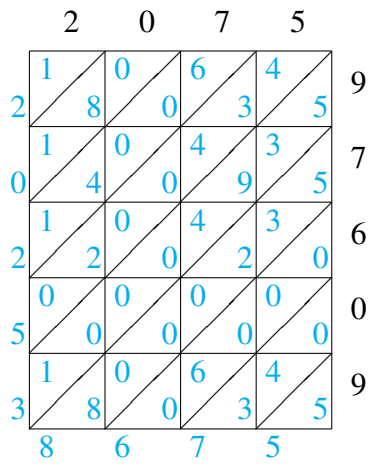

$2075 \times 97609 = 202,538,675$

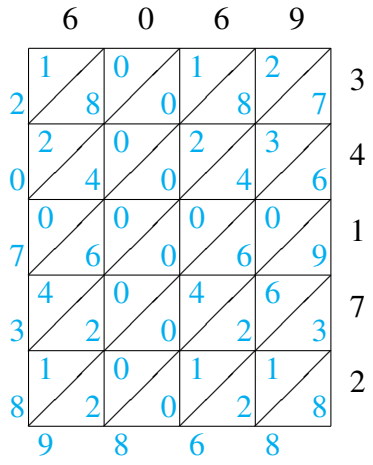

$6069 \times 34172 = 207,389,868$

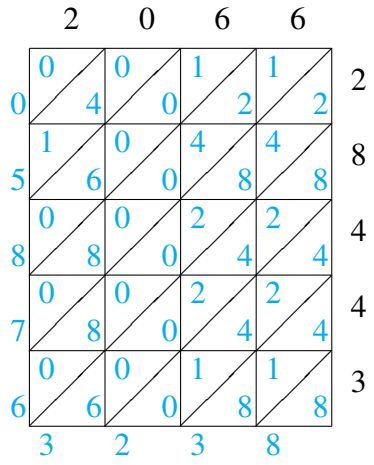

$2066 \times 28443 = 58,763,238$