Lattice Multiplication (I)

Use lattice multiplication to find each product.

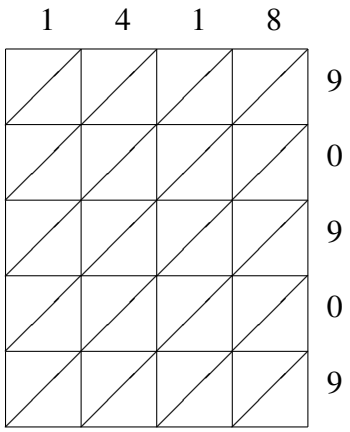

$1418 \times 90909 =$ _____

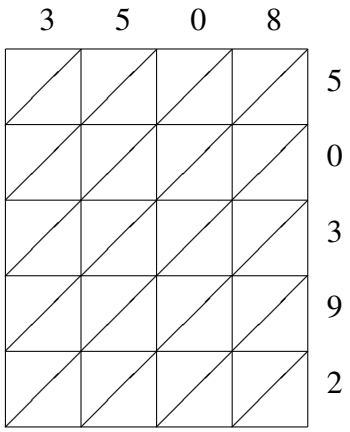

$3508 \times 50392 =$ _____

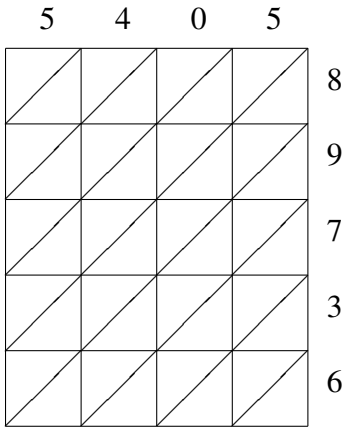

$5405 \times 89736 =$ _____

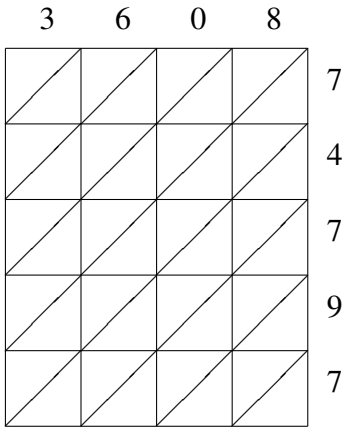

$3608 \times 74797 =$ _____