Lattice Multiplication (B)

Use lattice multiplication to find each product.

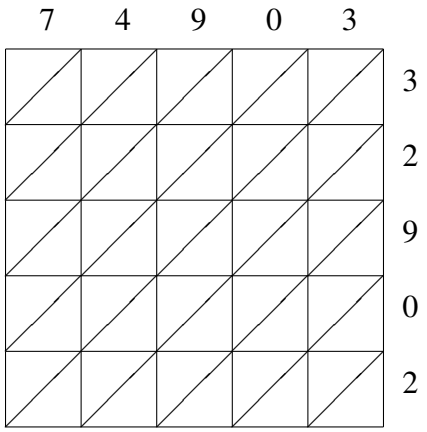

$74903 \times 32902 =$ _____

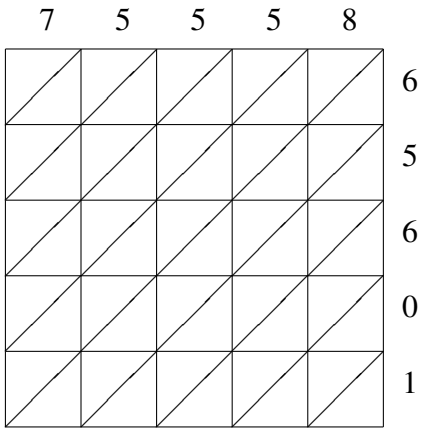

$75558 \times 65601 =$ _____

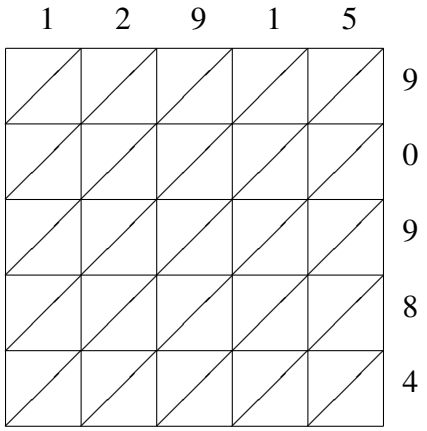

$12915 \times 90984 =$ _____

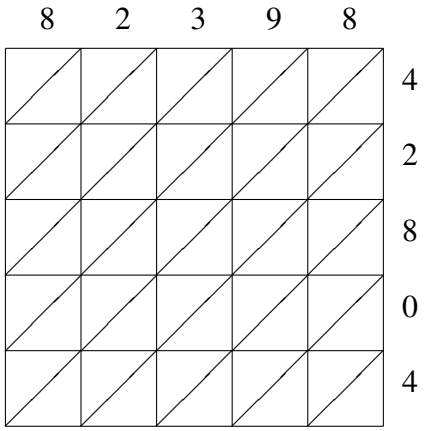

$82398 \times 42804 =$ _____