Lattice Multiplication (A)

Use lattice multiplication to find each product.

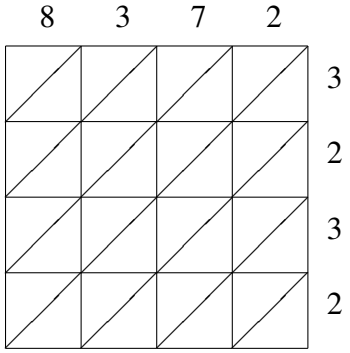

$8372 \times 3232 =$ _____

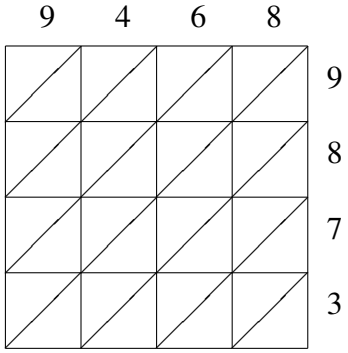

$9468 \times 9873 =$ _____

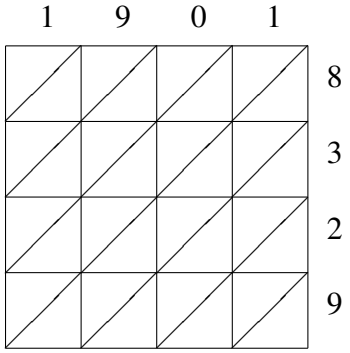

$1901 \times 8329 =$ _____

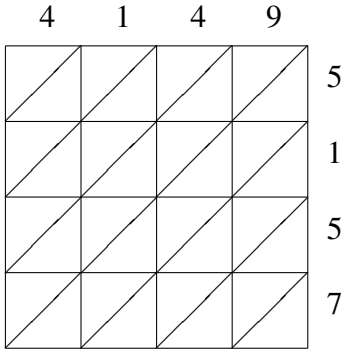

$4149 \times 5157 =$ _____

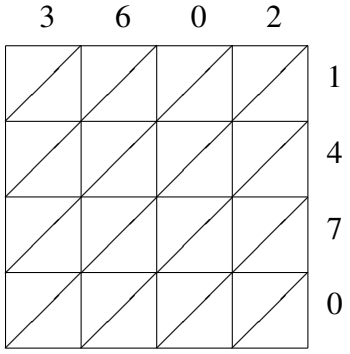

$3602 \times 1470 =$ _____

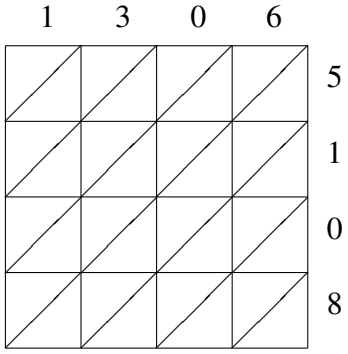

$1306 \times 5108 =$ _____

Lattice Multiplication (A) Answers

Use lattice multiplication to find each product.

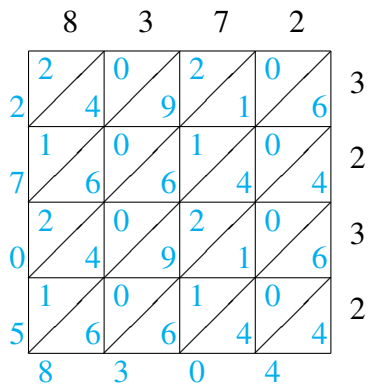

$8372 \times 3232 = 27,058,304$

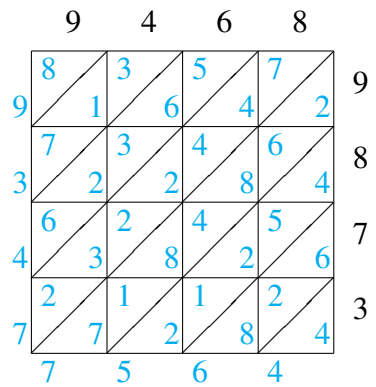

$9468 \times 9873 = 93,477,564$

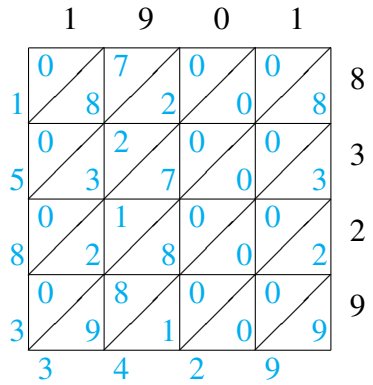

$1901 \times 8329 = 15,833,429$

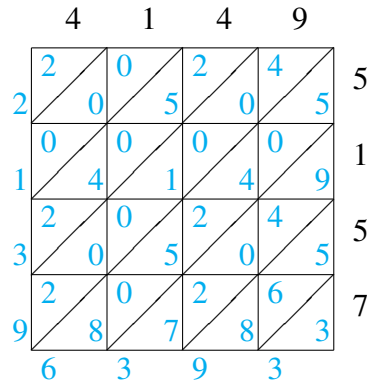

$4149 \times 5157 = 21,396,393$

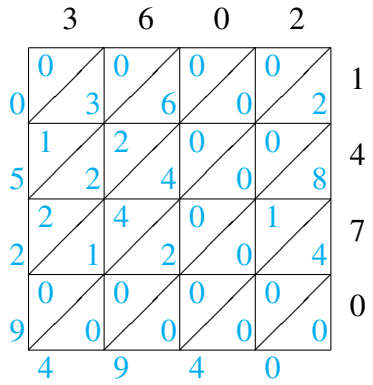

$3602 \times 1470 = 5,294,940$

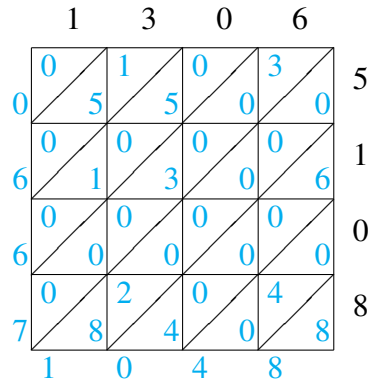

$1306 \times 5108 = 6,671,048$