Counting by 7's (A)

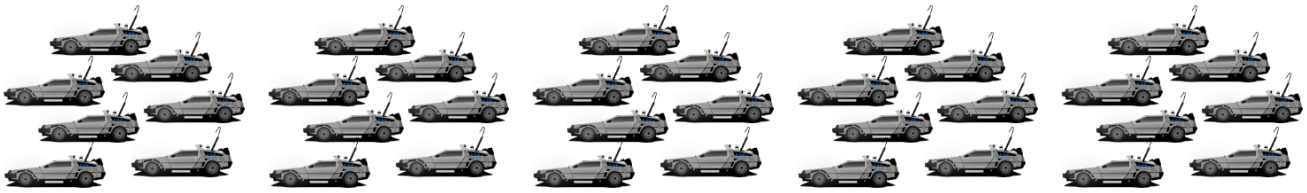

Fill in the blanks.

7 ___ ___ ___ 35

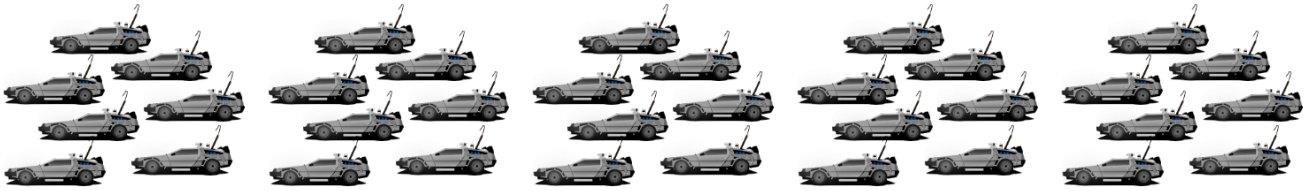

___ ___ ___ 63 ___

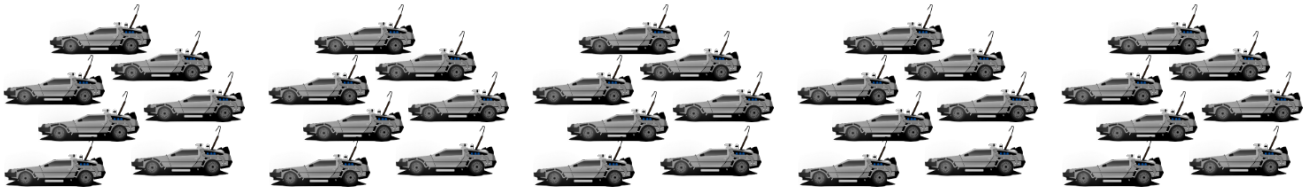

___ 84 ___ 98 ____

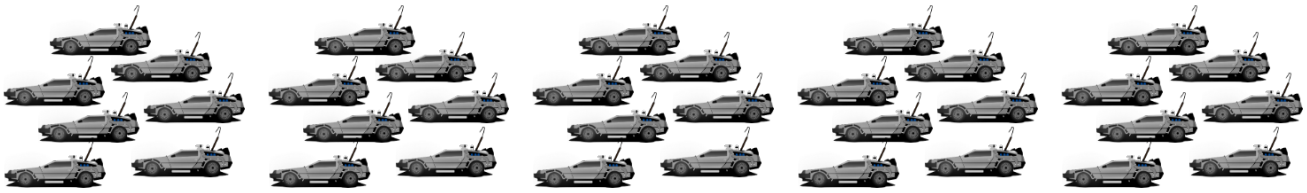

____ 119 ____ ____ ____

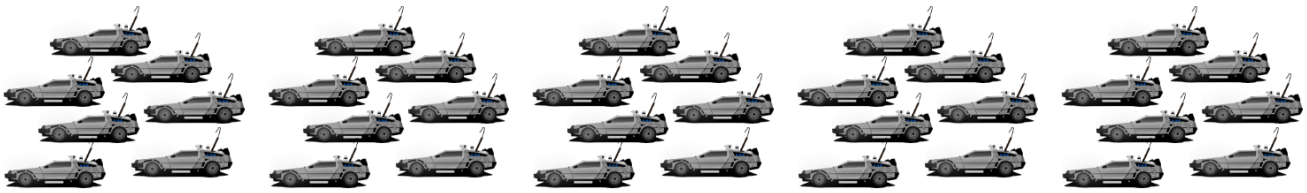

____ ____ ____ ____ ____

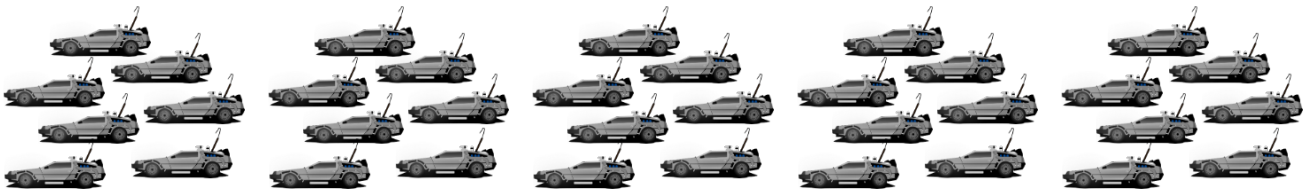

____ 189 ____ 203 ____

Images from Openclipart.org