Counting by 11's (A)

Fill in the blanks.

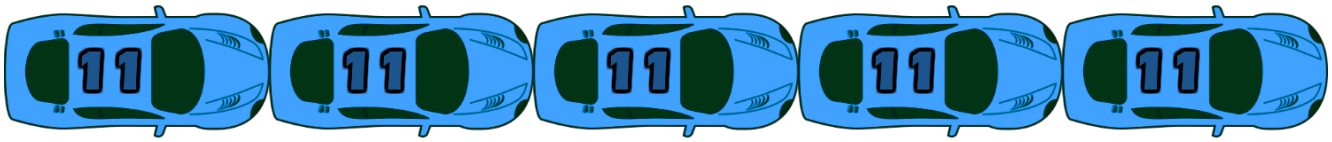

11 22 ___ ___ ___

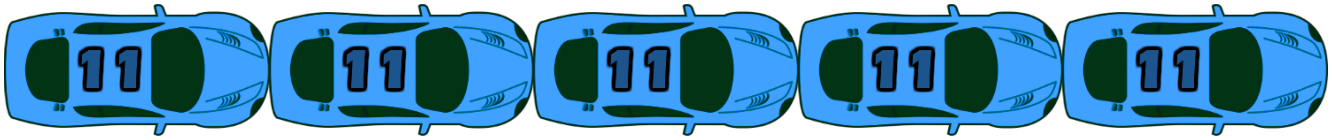

___ 77 ___ ___ ___

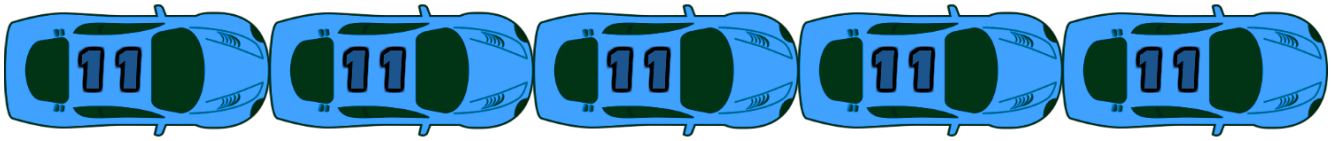

121 ___ ___ ___ ___

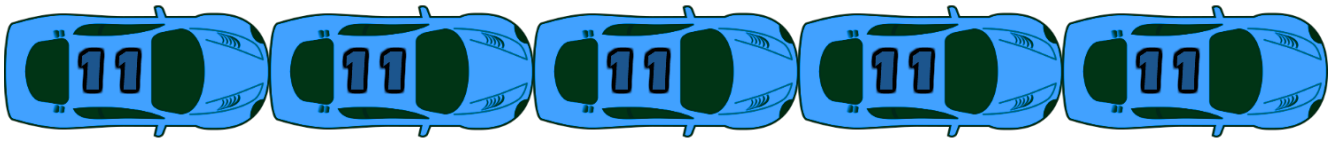

___ 187 ___ ___ ___

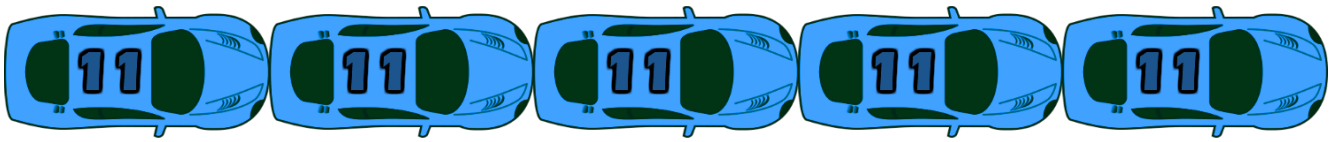

___ ___ ___ 264 ___

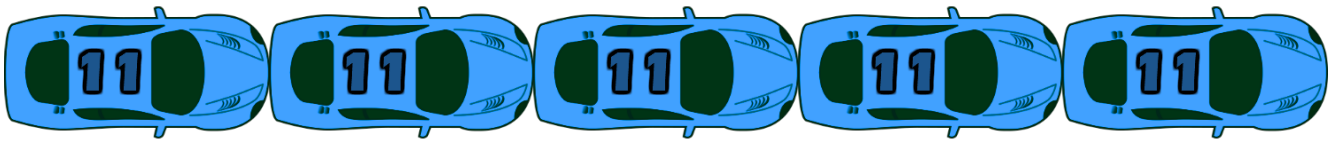

___ 297 ___ ___ ___

Images from Openclipart.org