Pots of Gold Addition (B)

Instructions: Each friend found two pots of gold. Add the values of the two pots of gold. Who found the most gold?

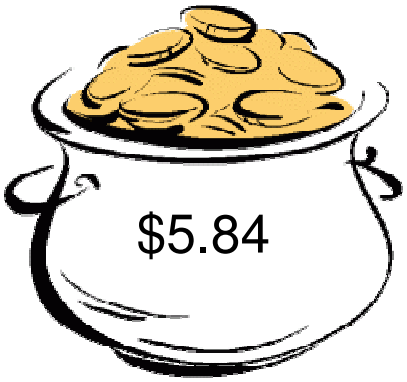

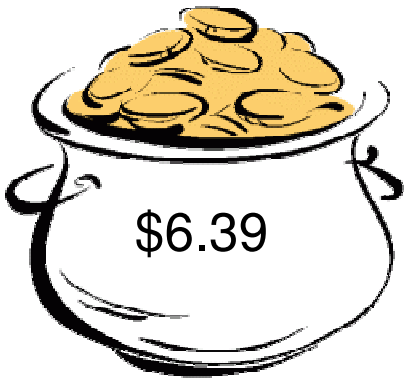

Jeremiah's Gold

Show your work.

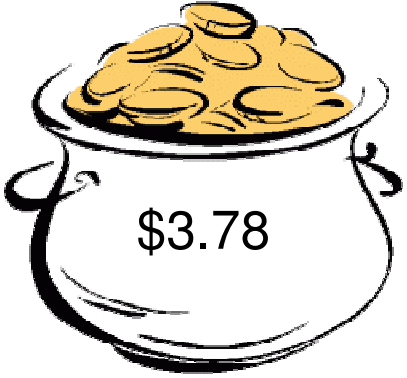

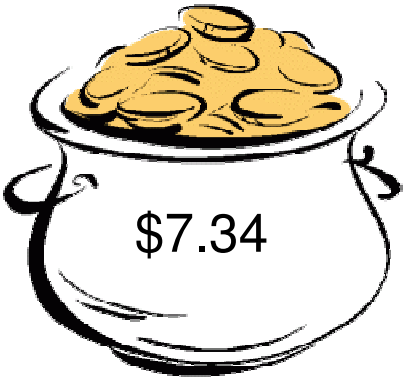

Ashley's Gold

Show your work.

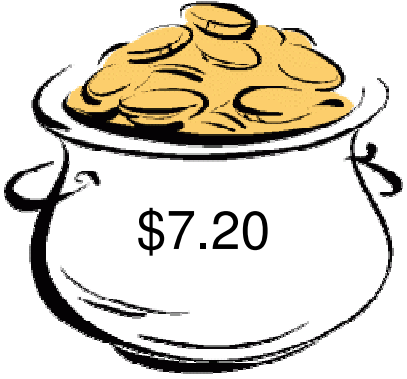

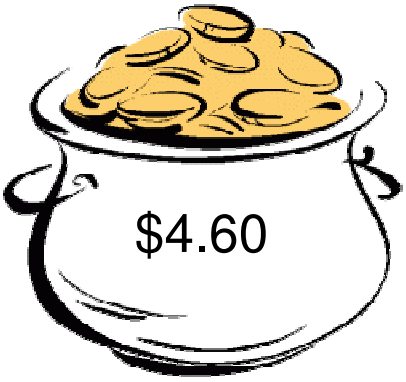

Alejandro's Gold

Show your work.

Happy St. Patrick's Day from http://www.math-drills.com

Pots of Gold Addition (B) Answers

Instructions: Each friend found two pots of gold. Add the values of the two pots of gold. Who found the most gold?

Jeremiah's Gold

$5.84 $6.39

Show your work.

$12.23
Greatest

Ashley's Gold

$3.78 $7.34

Show your work.

$11.12

Alejandro's Gold

$7.20 $4.60

Show your work.

$11.80

Happy St. Patrick's Day from http://www.math-drills.com