Make Twenty Addition Strategy (F)

Name: _____ Date: _____

Make twenty to help you calculate each sum.

$19 + 2 =$

Keep Split

$19 + 1 + 1 = 21$

Make 20

$18 + 6 =$

Keep Split

$\_\_ + \_\_ + \_\_ =$

Make 20

$17 + 4 =$

Keep Split

$\_\_ + \_\_ + \_\_ =$

Make 20

$18 + 3 =$

Keep Split

$\_\_ + \_\_ + \_\_ =$

Make 20

$16 + 9 =$

Keep Split

$\_\_ + \_\_ + \_\_ =$

Make 20

$12 + 9 =$

Keep Split

$\_\_ + \_\_ + \_\_ =$

Make 20

$16 + 5 =$

Keep Split

$\_\_ + \_\_ + \_\_ =$

Make 20

$16 + 8 =$

Keep Split

$\_\_ + \_\_ + \_\_ =$

Make 20

$17 + 8 =$

Keep Split

$\_\_ + \_\_ + \_\_ =$

Make 20

$18 + 7 =$

Keep Split

$\_\_ + \_\_ + \_\_ =$

Make 20

Make Twenty Addition Strategy (F) Answers

Name: _____ Date: _____

Make twenty to help you calculate each sum.

$19 + 2 =$

Keep Split

$\underbrace{19 + 1}_{\text{Make 20}} + 1 = 21$

$18 + 6 =$

Keep Split

$\underbrace{18 + 2}_{\text{Make 20}} + 4 = 24$

$17 + 4 =$

Keep Split

$\underbrace{17 + 3}_{\text{Make 20}} + 1 = 21$

$18 + 3 =$

Keep Split

$\underbrace{18 + 2}_{\text{Make 20}} + 1 = 21$

$16 + 9 =$

Keep Split

$\underbrace{16 + 4}_{\text{Make 20}} + 5 = 25$

$12 + 9 =$

Keep Split

$\underbrace{12 + 8}_{\text{Make 20}} + 1 = 21$

$16 + 5 =$

Keep Split

$\underbrace{16 + 4}_{\text{Make 20}} + 1 = 21$

$16 + 8 =$

Keep Split

$\underbrace{16 + 4}_{\text{Make 20}} + 4 = 24$

$17 + 8 =$

Keep Split

$\underbrace{17 + 3}_{\text{Make 20}} + 5 = 25$

$18 + 7 =$

Keep Split

$\underbrace{18 + 2}_{\text{Make 20}} + 5 = 25$