Make Twenty Addition Strategy (H)

Name: _____ Date: _____

Make twenty to help you calculate each sum.

$15 + 8 =$

Keep Split

$15 + 5 + 3 = 23$

Make 20

$19 + 7 =$

Keep Split

$\_\_ + \_\_ + \_\_ =$

Make 20

$17 + 7 =$

Keep Split

$\_\_ + \_\_ + \_\_ =$

Make 20

$16 + 5 =$

Keep Split

$\_\_ + \_\_ + \_\_ =$

Make 20

$19 + 4 =$

Keep Split

$\_\_ + \_\_ + \_\_ =$

Make 20

$17 + 9 =$

Keep Split

$\_\_ + \_\_ + \_\_ =$

Make 20

$19 + 5 =$

Keep Split

$\_\_ + \_\_ + \_\_ =$

Make 20

$18 + 7 =$

Keep Split

$\_\_ + \_\_ + \_\_ =$

Make 20

$18 + 6 =$

Keep Split

$\_\_ + \_\_ + \_\_ =$

Make 20

$19 + 8 =$

Keep Split

$\_\_ + \_\_ + \_\_ =$

Make 20

Make Twenty Addition Strategy (H) Answers

Name: _____ Date: _____

Make twenty to help you calculate each sum.

$15 + 8 =$

Keep Split

$\underbrace{15 + 5}_{\text{Make 20}} + 3 = 23$

$19 + 7 =$

Keep Split

$\underbrace{19 + 1}_{\text{Make 20}} + 6 = 26$

$17 + 7 =$

Keep Split

$\underbrace{17 + 3}_{\text{Make 20}} + 4 = 24$

$16 + 5 =$

Keep Split

$\underbrace{16 + 4}_{\text{Make 20}} + 1 = 21$

$19 + 4 =$

Keep Split

$\underbrace{19 + 1}_{\text{Make 20}} + 3 = 23$

$17 + 9 =$

Keep Split

$\underbrace{17 + 3}_{\text{Make 20}} + 6 = 26$

$19 + 5 =$

Keep Split

$\underbrace{19 + 1}_{\text{Make 20}} + 4 = 24$

$18 + 7 =$

Keep Split

$\underbrace{18 + 2}_{\text{Make 20}} + 5 = 25$

$18 + 6 =$

Keep Split

$\underbrace{18 + 2}_{\text{Make 20}} + 4 = 24$

$19 + 8 =$

Keep Split

$\underbrace{19 + 1}_{\text{Make 20}} + 7 = 27$