Make Twenty Addition Strategy (X)

Name: _____ Date: _____

Make twenty to help you calculate each sum.

$12 + 9 =$

Keep Split

$12 + 8 + 1 = 21$

Make 20

$19 + 8 =$

Keep Split

$\_\_ + \_\_ + \_\_ =$

Make 20

$13 + 9 =$

Keep Split

$\_\_ + \_\_ + \_\_ =$

Make 20

$19 + 5 =$

Keep Split

$\_\_ + \_\_ + \_\_ =$

Make 20

$19 + 3 =$

Keep Split

$\_\_ + \_\_ + \_\_ =$

Make 20

$19 + 2 =$

Keep Split

$\_\_ + \_\_ + \_\_ =$

Make 20

$14 + 7 =$

Keep Split

$\_\_ + \_\_ + \_\_ =$

Make 20

$13 + 8 =$

Keep Split

$\_\_ + \_\_ + \_\_ =$

Make 20

$17 + 7 =$

Keep Split

$\_\_ + \_\_ + \_\_ =$

Make 20

$19 + 7 =$

Keep Split

$\_\_ + \_\_ + \_\_ =$

Make 20

Make Twenty Addition Strategy (X) Answers

Name: _____ Date: _____

Make twenty to help you calculate each sum.

$12 + 9 =$

Keep Split

$\underbrace{12 + 8}_{\text{Make 20}} + 1 = 21$

$19 + 8 =$

Keep Split

$\underbrace{19 + 1}_{\text{Make 20}} + 7 = 27$

$13 + 9 =$

Keep Split

$\underbrace{13 + 7}_{\text{Make 20}} + 2 = 22$

$19 + 5 =$

Keep Split

$\underbrace{19 + 1}_{\text{Make 20}} + 4 = 24$

$19 + 3 =$

Keep Split

$\underbrace{19 + 1}_{\text{Make 20}} + 2 = 22$

$19 + 2 =$

Keep Split

$\underbrace{19 + 1}_{\text{Make 20}} + 1 = 21$

$14 + 7 =$

Keep Split

$\underbrace{14 + 6}_{\text{Make 20}} + 1 = 21$

$13 + 8 =$

Keep Split

$\underbrace{13 + 7}_{\text{Make 20}} + 1 = 21$

$17 + 7 =$

Keep Split

$\underbrace{17 + 3}_{\text{Make 20}} + 4 = 24$

$19 + 7 =$

Keep Split

$\underbrace{19 + 1}_{\text{Make 20}} + 6 = 26$