Make Ten Addition Strategy (C)

Name: _____ Date: _____

Make ten to help you calculate each sum.

$6 + 6 =$

Keep Split

$6 + 4 + 2 = 12$

Make 10

$6 + 9 =$

Keep Split

$\_\_ + \_\_ + \_\_ =$

Make 10

$9 + 8 =$

Keep Split

$\_\_ + \_\_ + \_\_ =$

Make 10

$7 + 5 =$

Keep Split

$\_\_ + \_\_ + \_\_ =$

Make 10

$9 + 3 =$

Keep Split

$\_\_ + \_\_ + \_\_ =$

Make 10

$9 + 2 =$

Keep Split

$\_\_ + \_\_ + \_\_ =$

Make 10

$7 + 9 =$

Keep Split

$\_\_ + \_\_ + \_\_ =$

Make 10

$5 + 9 =$

Keep Split

$\_\_ + \_\_ + \_\_ =$

Make 10

$9 + 5 =$

Keep Split

$\_\_ + \_\_ + \_\_ =$

Make 10

$5 + 7 =$

Keep Split

$\_\_ + \_\_ + \_\_ =$

Make 10

Make Ten Addition Strategy (C) Answers

Name: _____ Date: _____

Make ten to help you calculate each sum.

$6 + 6 =$

Keep Split

$\underbrace{6 + 4}_{\text{Make 10}} + 2 = 12$

$6 + 9 =$

Keep Split

$\underbrace{6 + 4}_{\text{Make 10}} + 5 = 15$

$9 + 8 =$

Keep Split

$\underbrace{9 + 1}_{\text{Make 10}} + 7 = 17$

$7 + 5 =$

Keep Split

$\underbrace{7 + 3}_{\text{Make 10}} + 2 = 12$

$9 + 3 =$

Keep Split

$\underbrace{9 + 1}_{\text{Make 10}} + 2 = 12$

$9 + 2 =$

Keep Split

$\underbrace{9 + 1}_{\text{Make 10}} + 1 = 11$

$7 + 9 =$

Keep Split

$\underbrace{7 + 3}_{\text{Make 10}} + 6 = 16$

$5 + 9 =$

Keep Split

$\underbrace{5 + 5}_{\text{Make 10}} + 4 = 14$

$9 + 5 =$

Keep Split

$\underbrace{9 + 1}_{\text{Make 10}} + 4 = 14$

$5 + 7 =$

Keep Split

$\underbrace{5 + 5}_{\text{Make 10}} + 2 = 12$