Make Ten Addition Strategy (Q)

Name: _____ Date: _____

Make ten to help you calculate each sum.

$6 + 5 =$

Keep Split

$6 + 4 + 1 = 11$

Make 10

$8 + 6 =$

Keep Split

$\_\_ + \_\_ + \_\_ =$

Make 10

$9 + 3 =$

Keep Split

$\_\_ + \_\_ + \_\_ =$

Make 10

$9 + 8 =$

Keep Split

$\_\_ + \_\_ + \_\_ =$

Make 10

$6 + 6 =$

Keep Split

$\_\_ + \_\_ + \_\_ =$

Make 10

$3 + 9 =$

Keep Split

$\_\_ + \_\_ + \_\_ =$

Make 10

$7 + 8 =$

Keep Split

$\_\_ + \_\_ + \_\_ =$

Make 10

$4 + 9 =$

Keep Split

$\_\_ + \_\_ + \_\_ =$

Make 10

$5 + 7 =$

Keep Split

$\_\_ + \_\_ + \_\_ =$

Make 10

$8 + 5 =$

Keep Split

$\_\_ + \_\_ + \_\_ =$

Make 10

Make Ten Addition Strategy (Q) Answers

Name: _____ Date: _____

Make ten to help you calculate each sum.

$6 + 5 =$

Keep Split

$\underline{6 + 4} + 1 = 11$

Make 10

$8 + 6 =$

Keep Split

$\underline{8 + 2} + 4 = 14$

Make 10

$9 + 3 =$

Keep Split

$\underline{9 + 1} + 2 = 12$

Make 10

$9 + 8 =$

Keep Split

$\underline{9 + 1} + 7 = 17$

Make 10

$6 + 6 =$

Keep Split

$\underline{6 + 4} + 2 = 12$

Make 10

$3 + 9 =$

Keep Split

$\underline{3 + 7} + 2 = 12$

Make 10

$7 + 8 =$

Keep Split

$\underline{7 + 3} + 5 = 15$

Make 10

$4 + 9 =$

Keep Split

$\underline{4 + 6} + 3 = 13$

Make 10

$5 + 7 =$

Keep Split

$\underline{5 + 5} + 2 = 12$

Make 10

$8 + 5 =$

Keep Split

$\underline{8 + 2} + 3 = 13$

Make 10