Make Ten Addition Strategy (W)

Name: _____ Date: _____

Make ten to help you calculate each sum.

$6 + 6 =$

Keep Split

$6 + 4 + 2 = 12$

Make 10

$8 + 9 =$

Keep Split

$\_\_ + \_\_ + \_\_ =$

Make 10

$6 + 7 =$

Keep Split

$\_\_ + \_\_ + \_\_ =$

Make 10

$9 + 2 =$

Keep Split

$\_\_ + \_\_ + \_\_ =$

Make 10

$6 + 9 =$

Keep Split

$\_\_ + \_\_ + \_\_ =$

Make 10

$3 + 8 =$

Keep Split

$\_\_ + \_\_ + \_\_ =$

Make 10

$5 + 8 =$

Keep Split

$\_\_ + \_\_ + \_\_ =$

Make 10

$8 + 7 =$

Keep Split

$\_\_ + \_\_ + \_\_ =$

Make 10

$7 + 5 =$

Keep Split

$\_\_ + \_\_ + \_\_ =$

Make 10

$6 + 8 =$

Keep Split

$\_\_ + \_\_ + \_\_ =$

Make 10

Make Ten Addition Strategy (W) Answers

Name: _____ Date: _____

Make ten to help you calculate each sum.

$6 + 6 =$

Keep Split

$\underbrace{6 + 4}_{\text{Make 10}} + 2 = 12$

$8 + 9 =$

Keep Split

$\underbrace{8 + 2}_{\text{Make 10}} + 7 = 17$

$6 + 7 =$

Keep Split

$\underbrace{6 + 4}_{\text{Make 10}} + 3 = 13$

$9 + 2 =$

Keep Split

$\underbrace{9 + 1}_{\text{Make 10}} + 1 = 11$

$6 + 9 =$

Keep Split

$\underbrace{6 + 4}_{\text{Make 10}} + 5 = 15$

$3 + 8 =$

Keep Split

$\underbrace{3 + 7}_{\text{Make 10}} + 1 = 11$

$5 + 8 =$

Keep Split

$\underbrace{5 + 5}_{\text{Make 10}} + 3 = 13$

$8 + 7 =$

Keep Split

$\underbrace{8 + 2}_{\text{Make 10}} + 5 = 15$

$7 + 5 =$

Keep Split

$\underbrace{7 + 3}_{\text{Make 10}} + 2 = 12$

$6 + 8 =$

Keep Split

$\underbrace{6 + 4}_{\text{Make 10}} + 4 = 14$