Regrouping Base Ten Blocks (G)

Name: _____ Date: _____

What number is shown in each group of base ten blocks?

1.

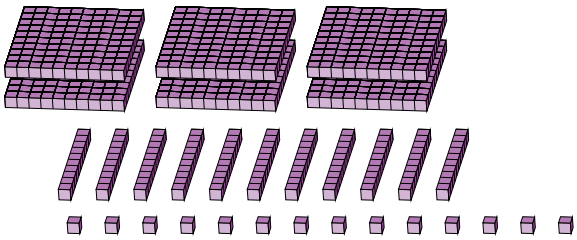

Expanded Form

Standard Form

2.

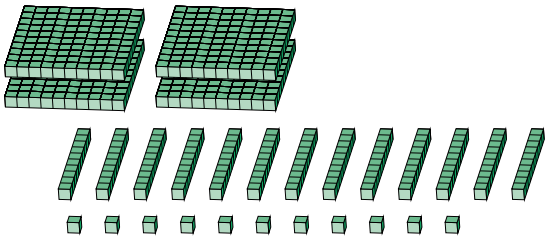

Expanded Form

Standard Form

Regrouping Base Ten Blocks (G) Answers

Name: _____ Date: _____

What number is shown in each group of base ten blocks?

1.

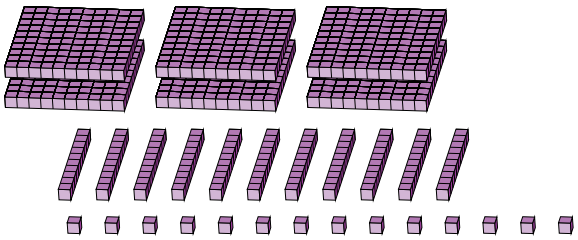

Expanded Form

$(6 \times 100) + (11 \times 10) + (14 \times 1)$

$(7 \times 100) + (2 \times 10) + (4 \times 1)$

$700 + 20 + 4$

Standard Form

724

2.

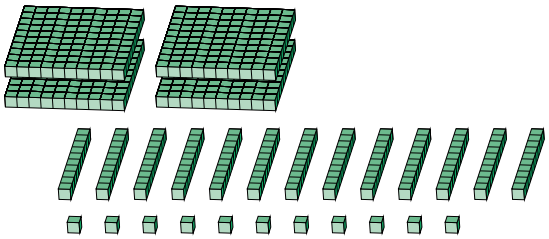

Expanded Form

$(4 \times 100) + (13 \times 10) + (11 \times 1)$

$(5 \times 100) + (4 \times 10) + (1 \times 1)$

$500 + 40 + 1$

Standard Form

541