Trading Flats for Blocks (A)

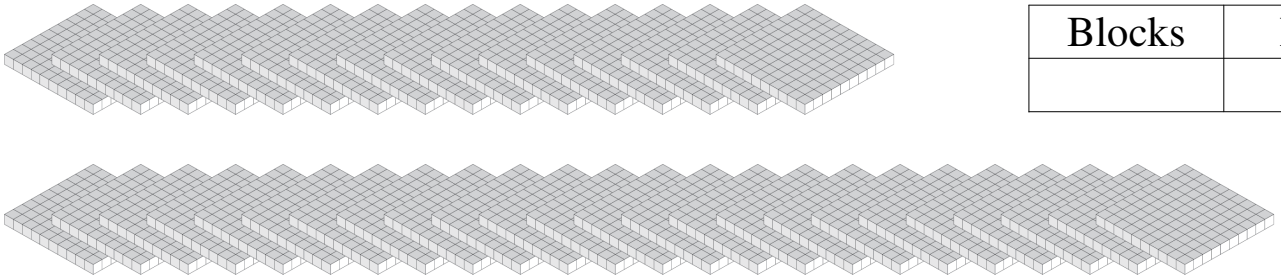

How many flats can you trade for blocks and how many will be left?

Blocks	Flats

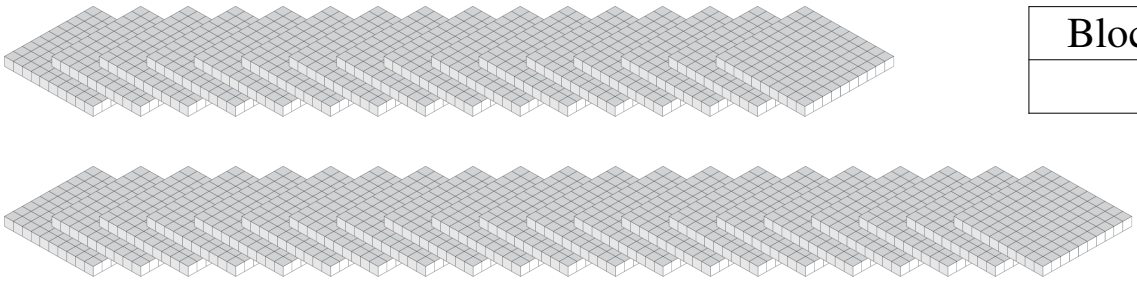

Blocks	Flats

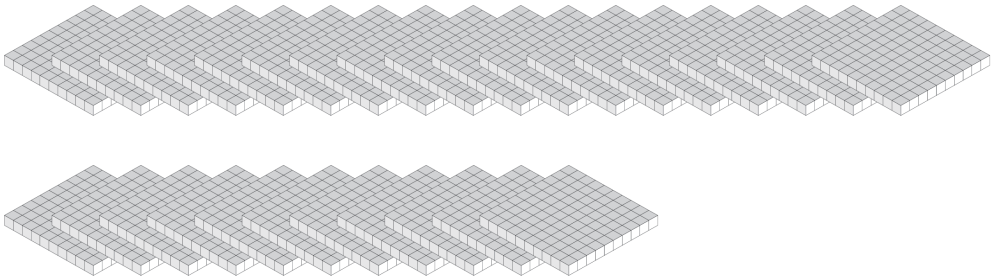

Blocks	Flats

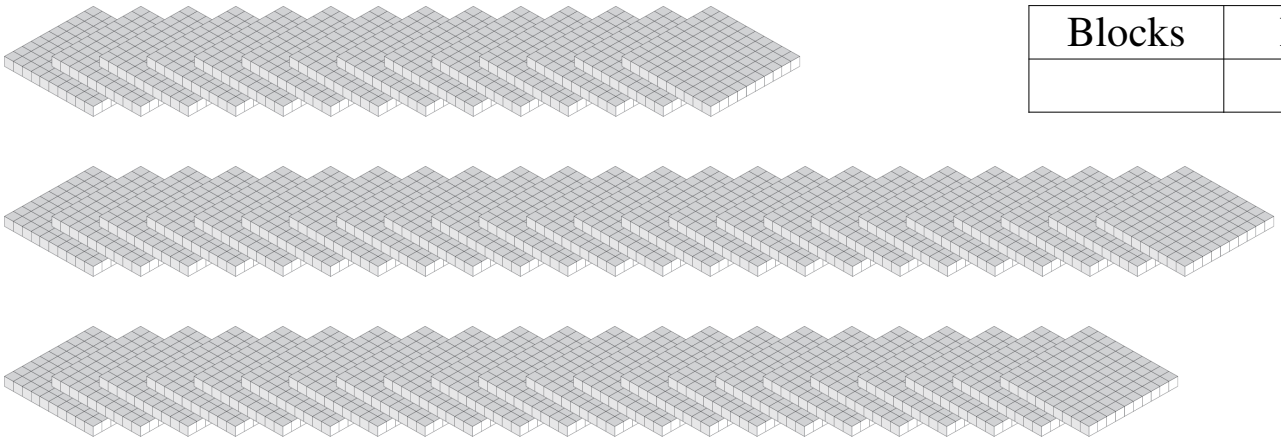

Blocks	Flats

Trading Flats for Blocks (A) Answers

How many flats can you trade for blocks and how many will be left?

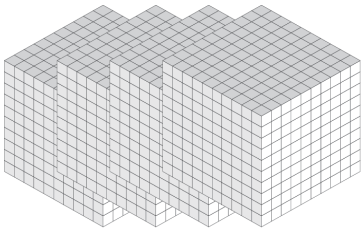

Blocks	Flats
4	0

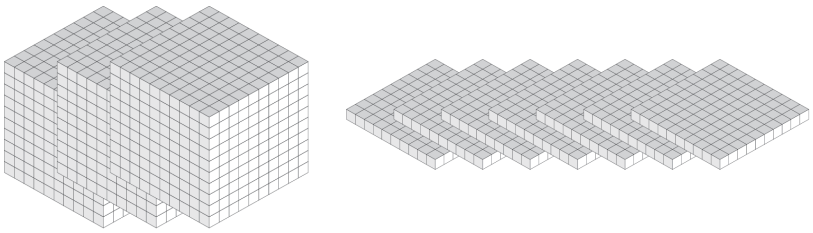

Blocks	Flats
3	7

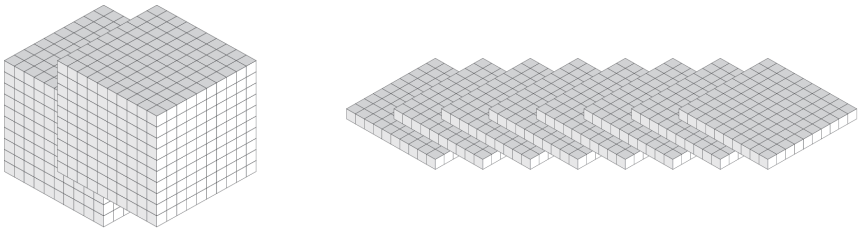

Blocks	Flats
2	8

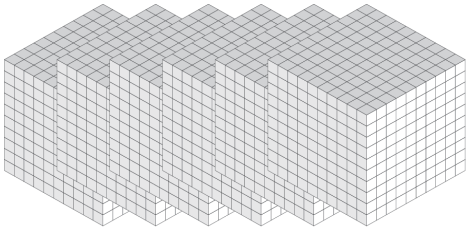

Blocks	Flats
6	0

Trading Flats for Blocks (B)

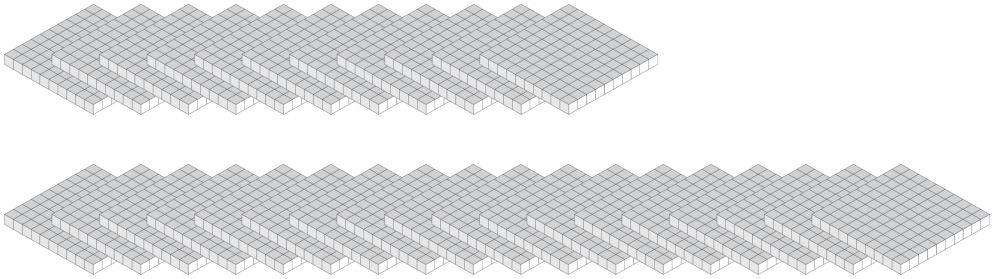

How many flats can you trade for blocks and how many will be left?

Blocks	Flats

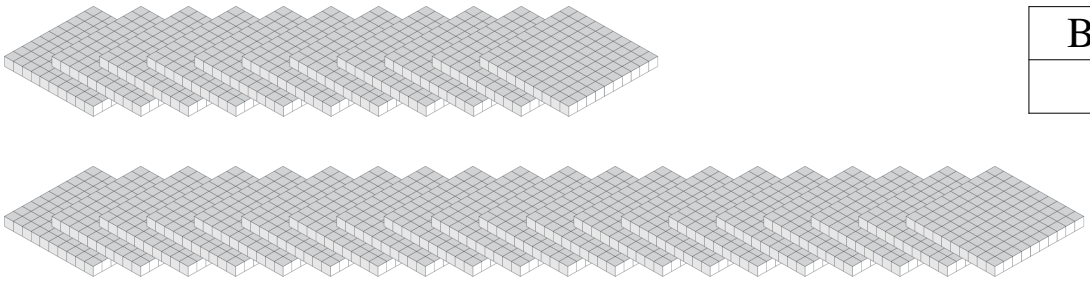

Blocks	Flats

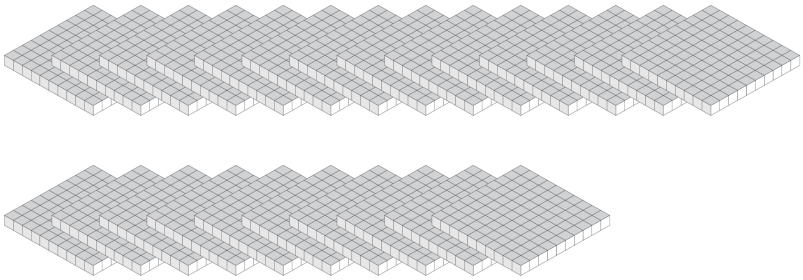

Blocks	Flats

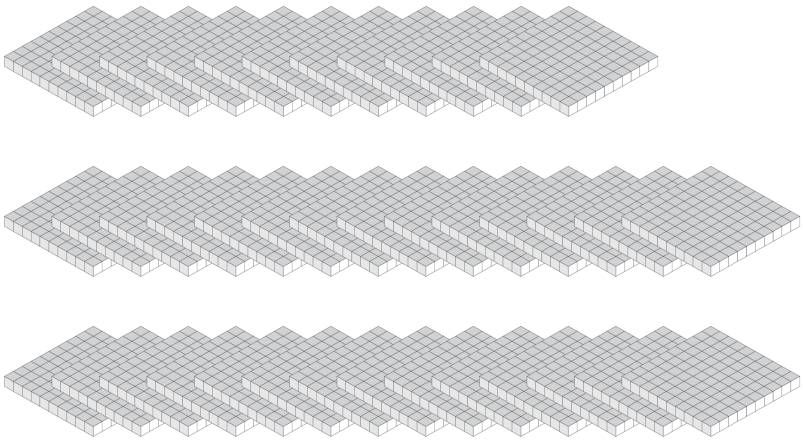

Blocks	Flats

Trading Flats for Blocks (B) Answers

How many flats can you trade for blocks and how many will be left?

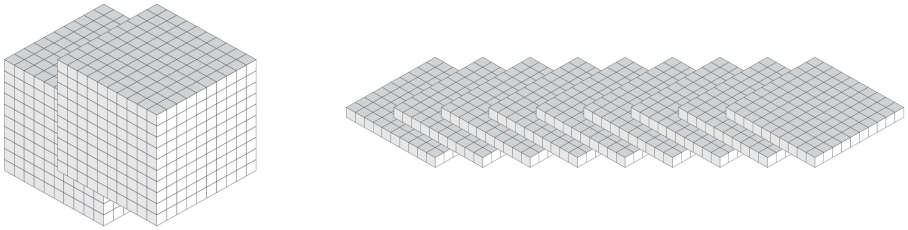

Blocks	Flats
2	9

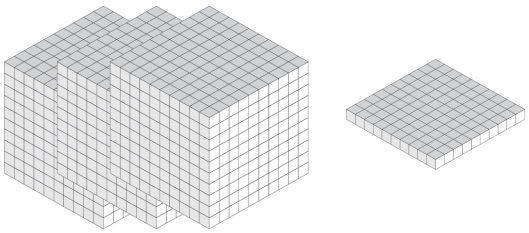

Blocks	Flats
3	1

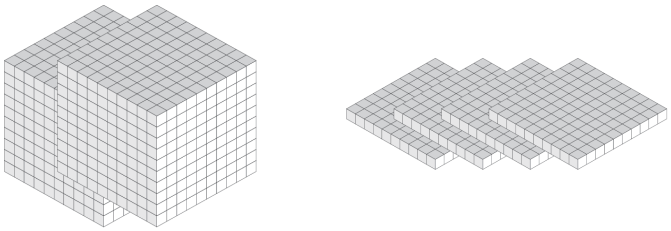

Blocks	Flats
2	4

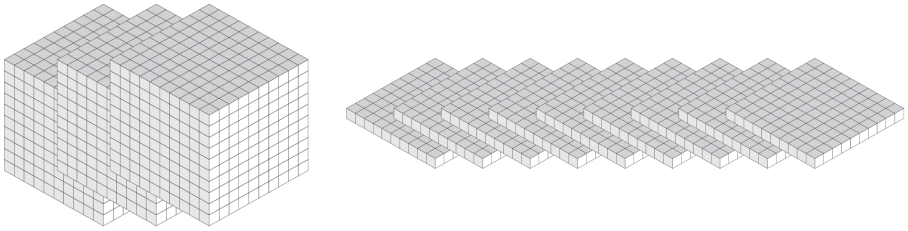

Blocks	Flats
3	9

Trading Flats for Blocks (C)

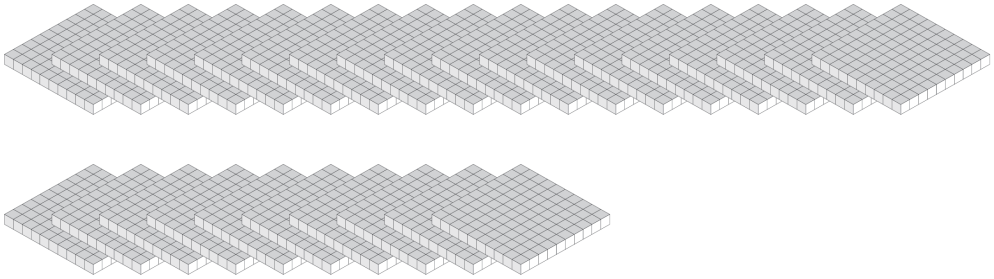

How many flats can you trade for blocks and how many will be left?

Blocks	Flats

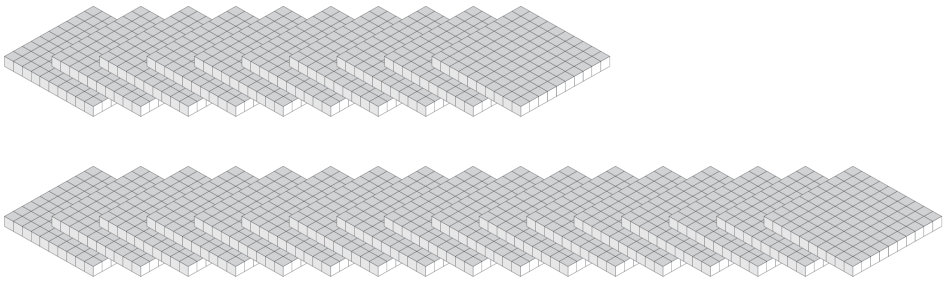

Blocks	Flats

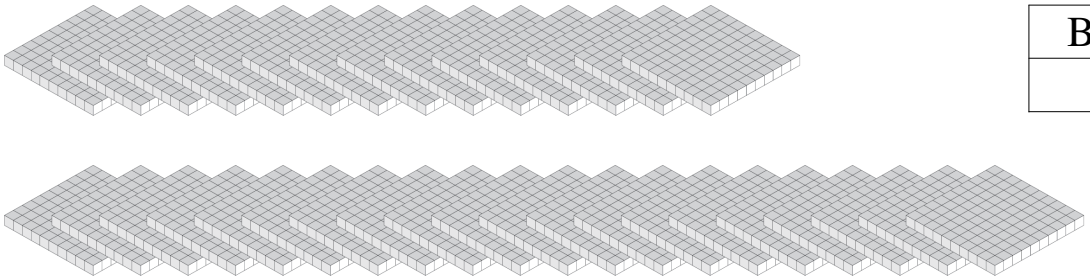

Blocks	Flats

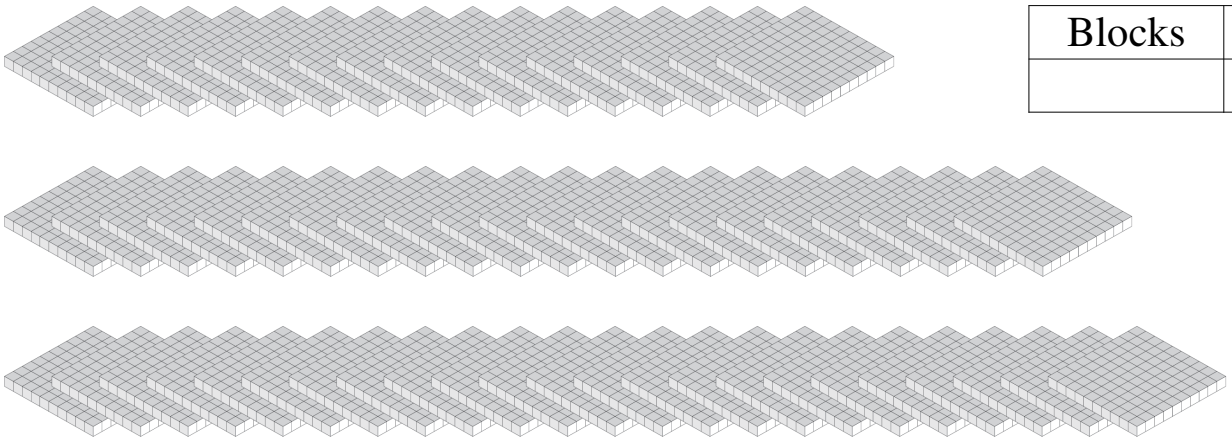

Blocks	Flats

Trading Flats for Blocks (C) Answers

How many flats can you trade for blocks and how many will be left?

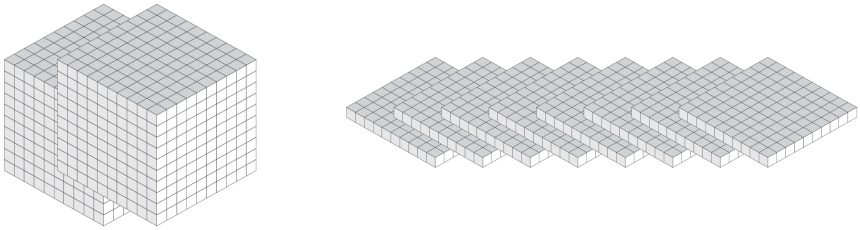

Blocks	Flats
2	8

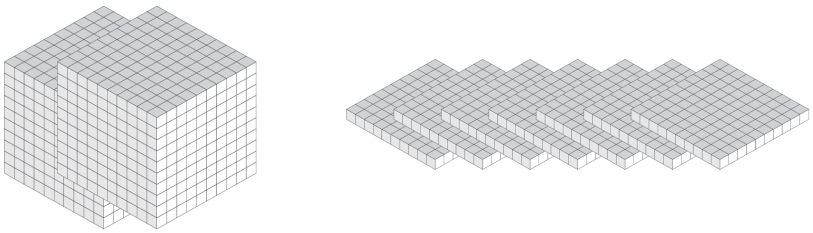

Blocks	Flats
2	7

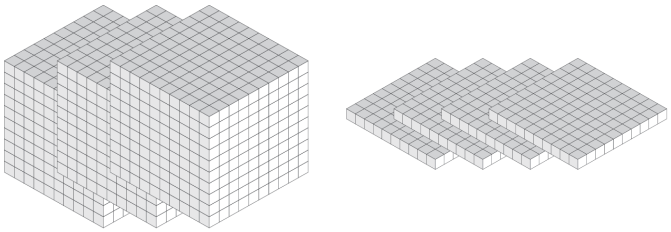

Blocks	Flats
3	4

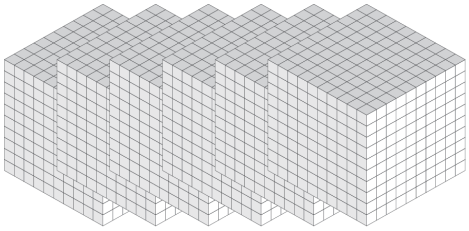

Blocks	Flats
6	0

Trading Flats for Blocks (D)

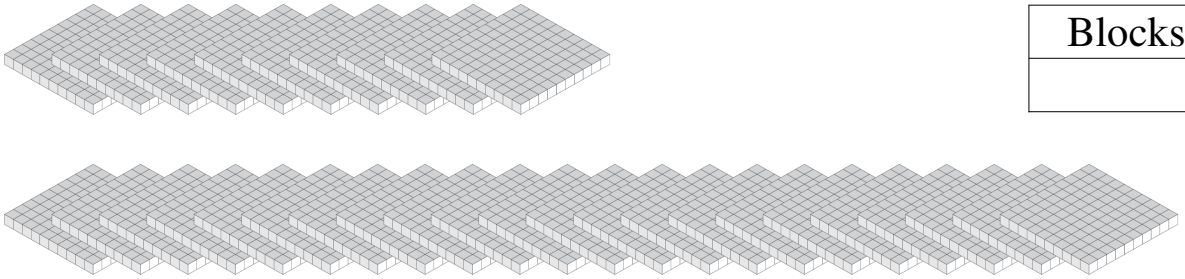

How many flats can you trade for blocks and how many will be left?

Blocks	Flats

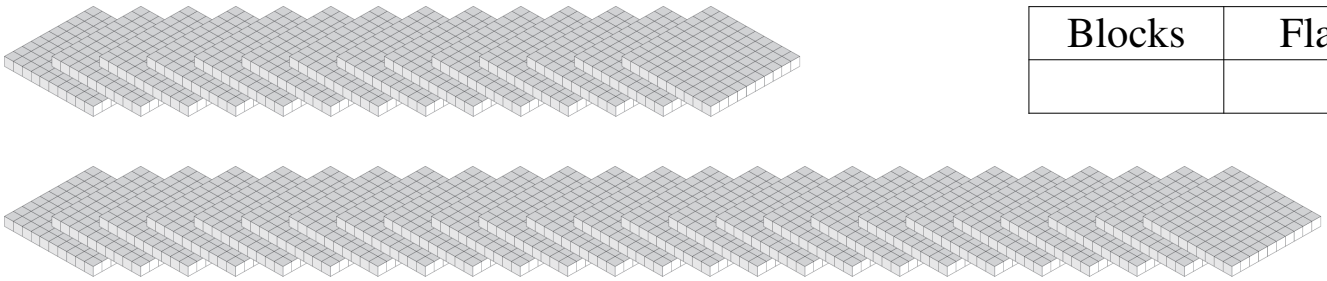

Blocks	Flats

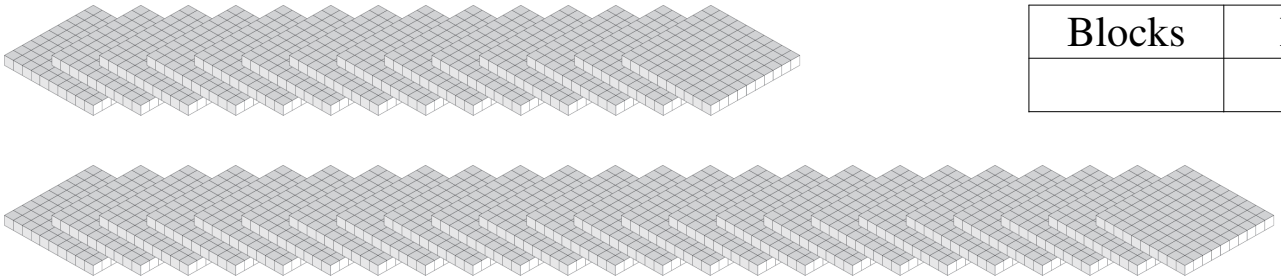

Blocks	Flats

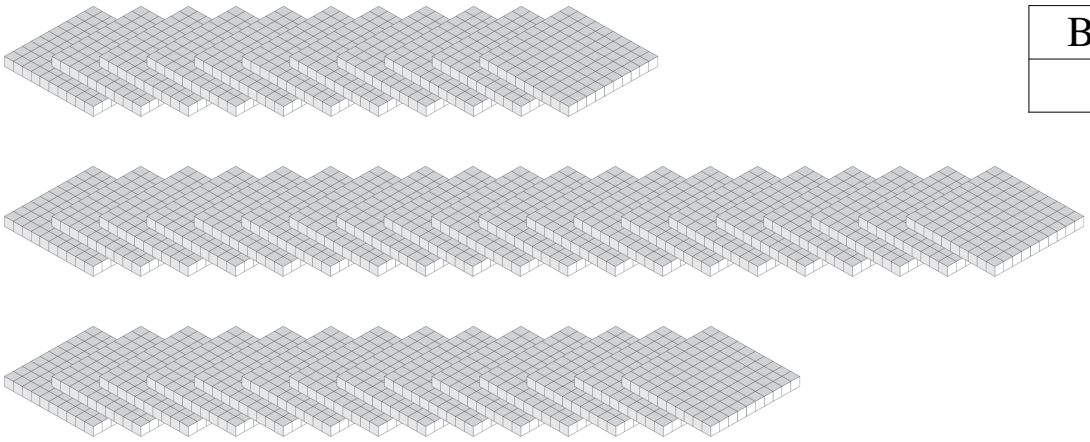

Blocks	Flats

Trading Flats for Blocks (D) Answers

How many flats can you trade for blocks and how many will be left?

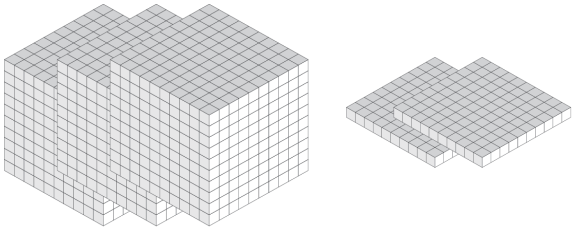

Blocks	Flats
3	2

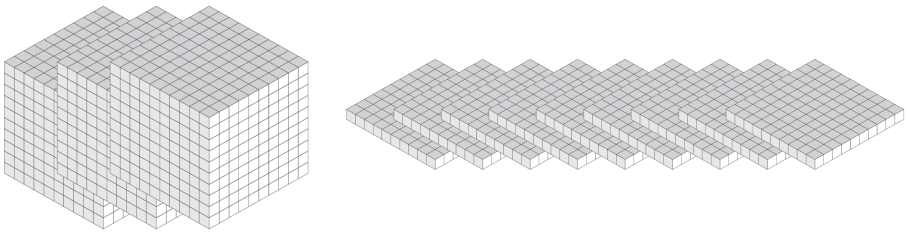

Blocks	Flats
3	9

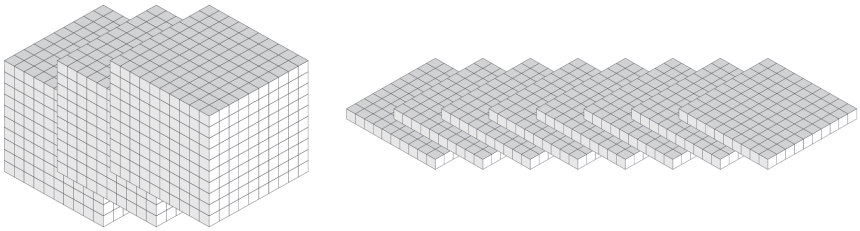

Blocks	Flats
3	8

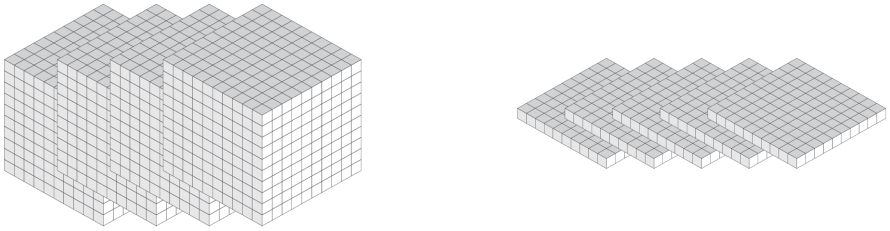

Blocks	Flats
4	5

Trading Flats for Blocks (E)

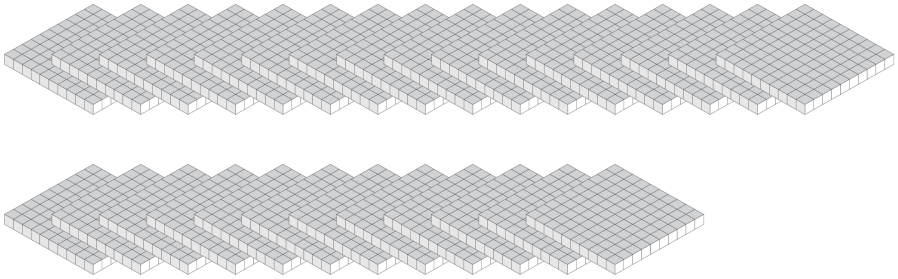

How many flats can you trade for blocks and how many will be left?

Blocks	Flats

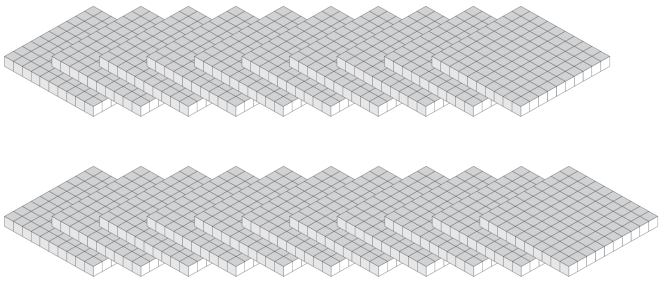

Blocks	Flats

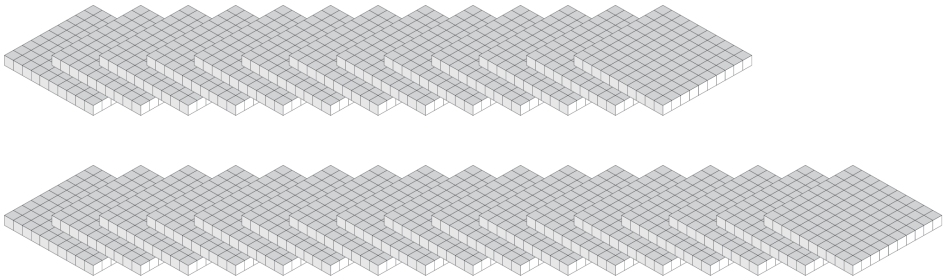

Blocks	Flats

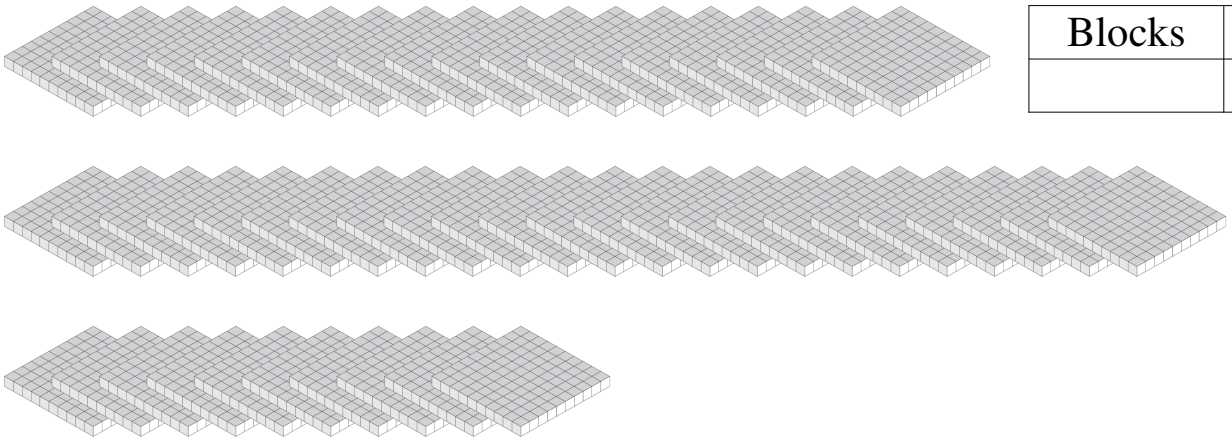

Blocks	Flats

Trading Flats for Blocks (E) Answers

How many flats can you trade for blocks and how many will be left?

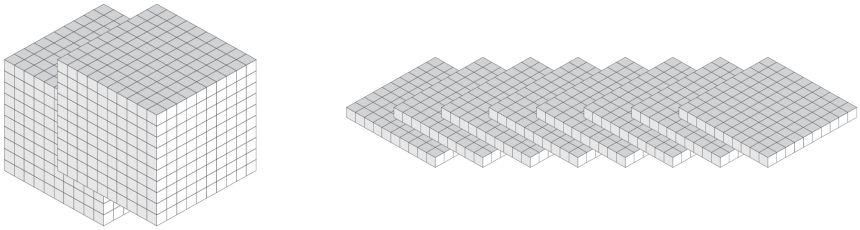

Blocks	Flats
2	8

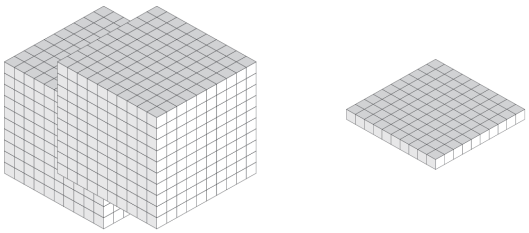

Blocks	Flats
2	1

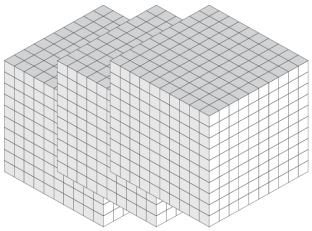

Blocks	Flats
3	0

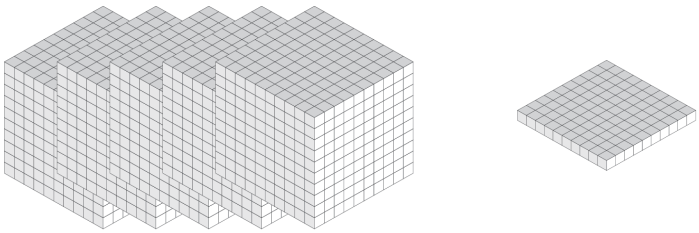

Blocks	Flats
5	1

Trading Flats for Blocks (F)

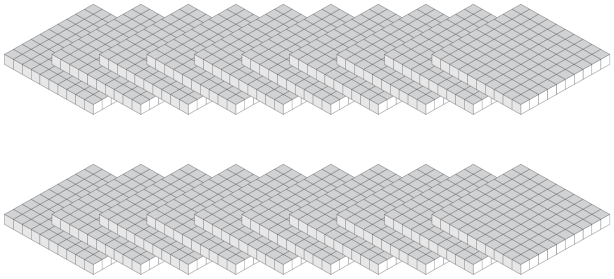

How many flats can you trade for blocks and how many will be left?

Blocks	Flats

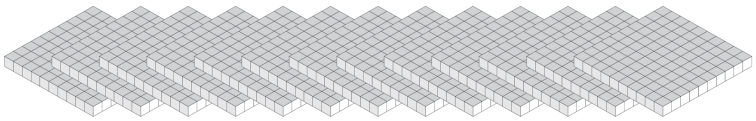

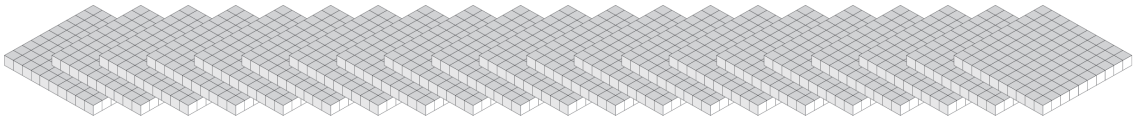

Blocks	Flats

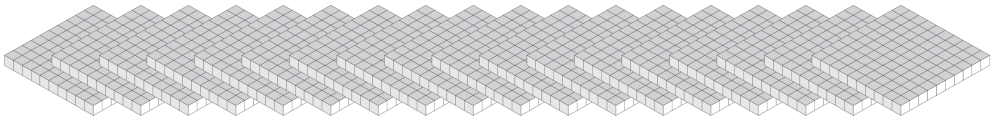

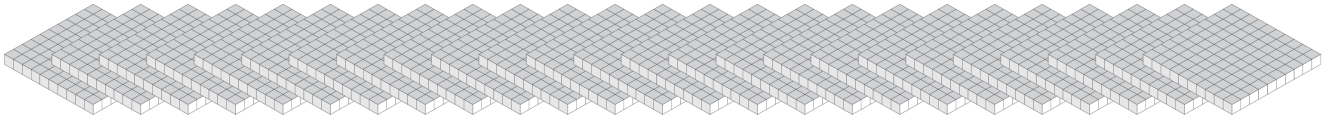

Blocks	Flats

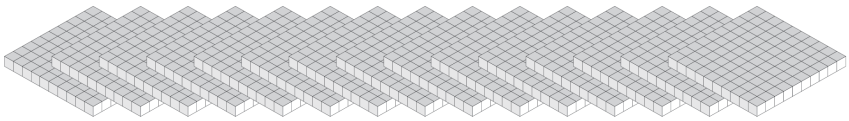

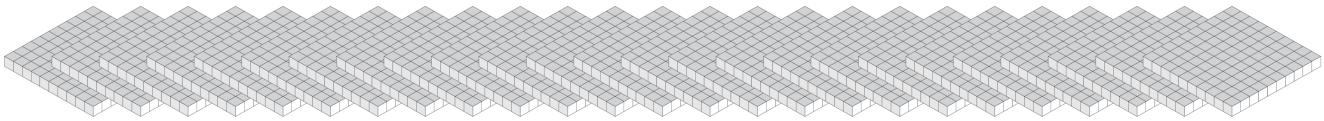

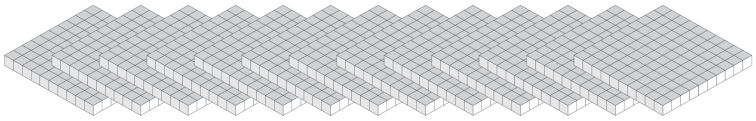

Blocks	Flats

Trading Flats for Blocks (F) Answers

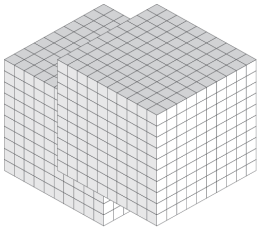

How many flats can you trade for blocks and how many will be left?

Blocks	Flats
2	0

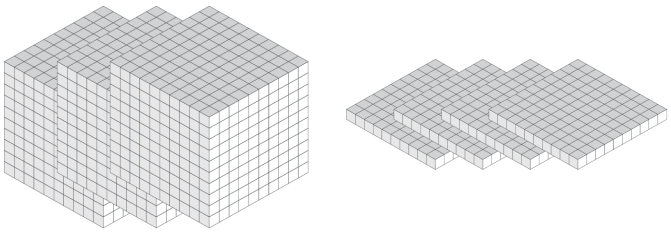

Blocks	Flats
3	4

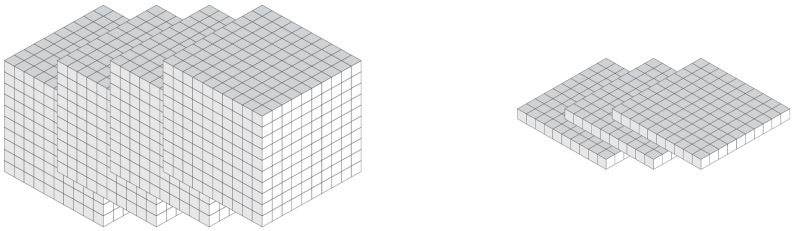

Blocks	Flats
4	3

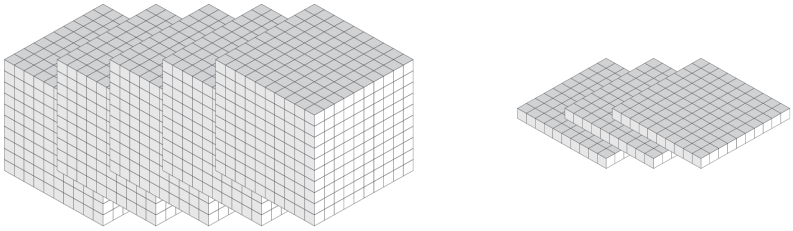

Blocks	Flats
5	3

Trading Flats for Blocks (G)

How many flats can you trade for blocks and how many will be left?

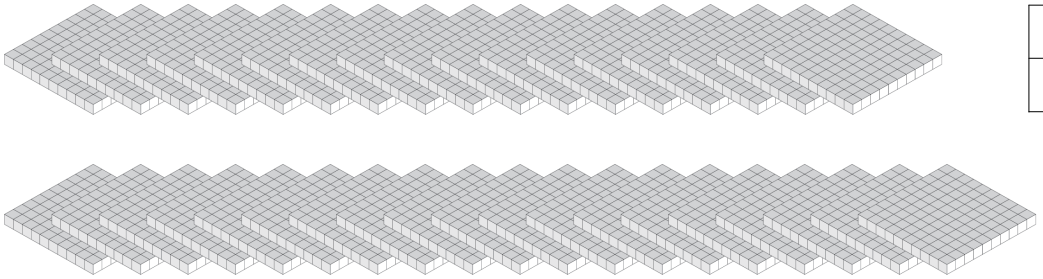

Blocks	Flats

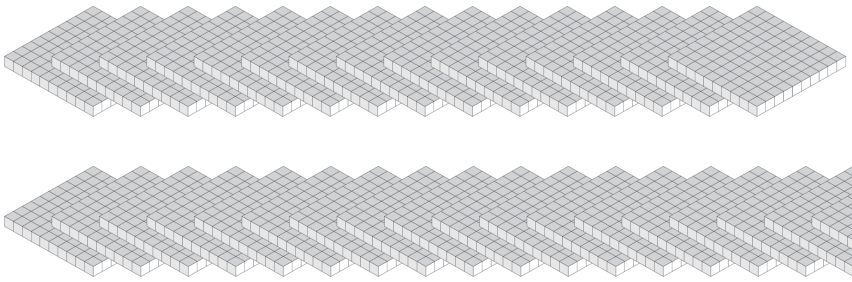

Blocks	Flats

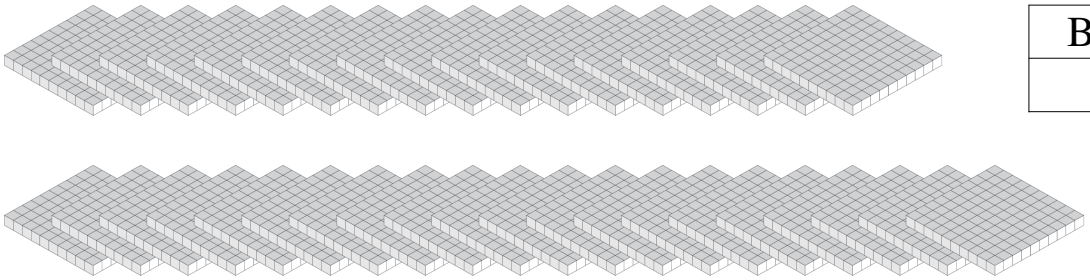

Blocks	Flats

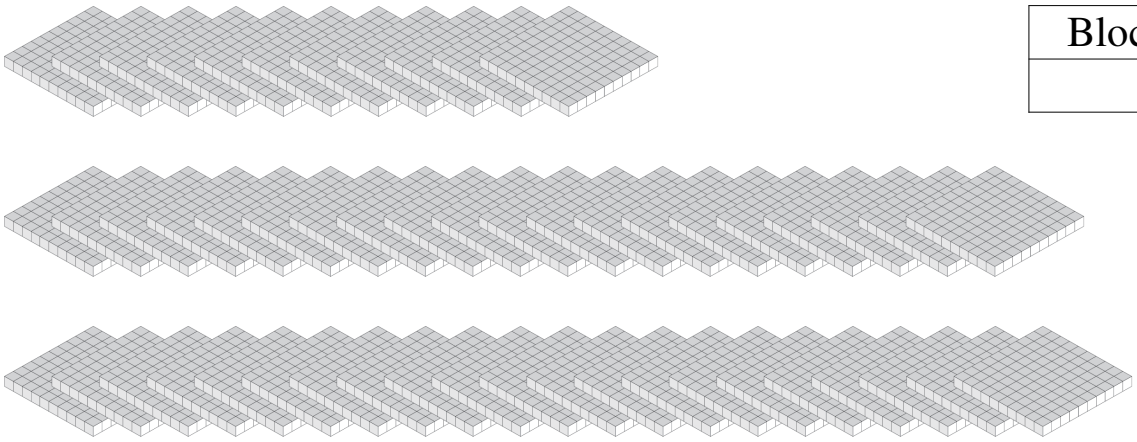

Blocks	Flats

Trading Flats for Blocks (G) Answers

How many flats can you trade for blocks and how many will be left?

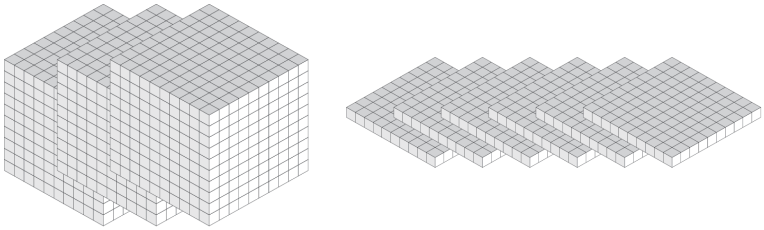

Blocks	Flats
3	6

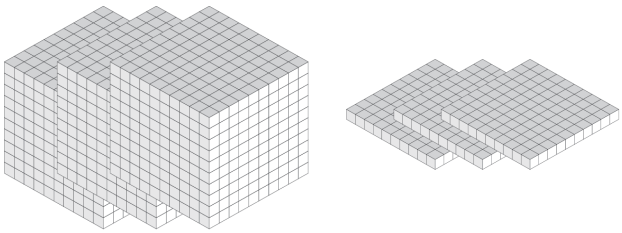

Blocks	Flats
3	3

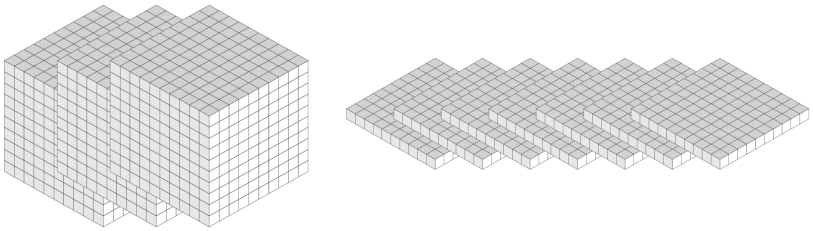

Blocks	Flats
3	7

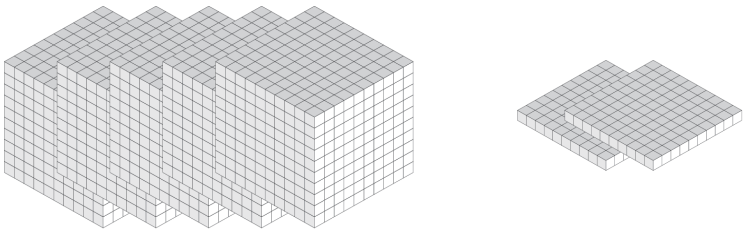

Blocks	Flats
5	2

Trading Flats for Blocks (H)

How many flats can you trade for blocks and how many will be left?

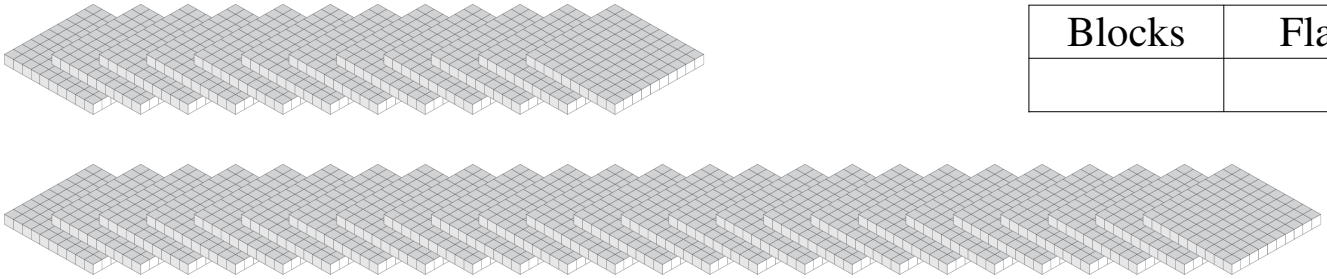

Blocks	Flats

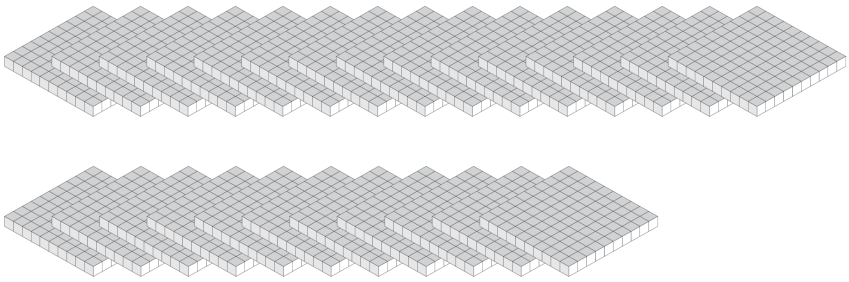

Blocks	Flats

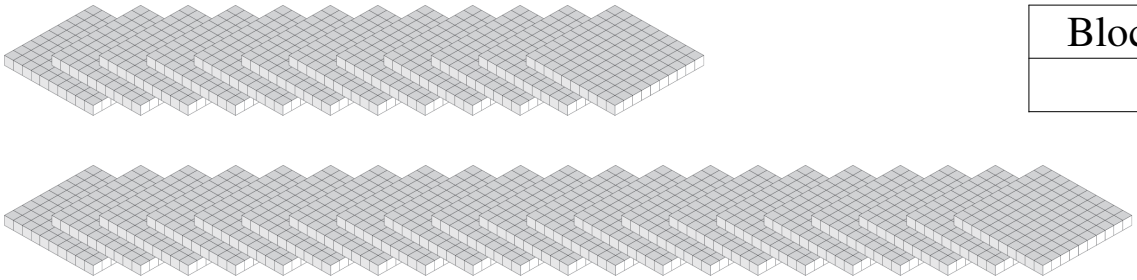

Blocks	Flats

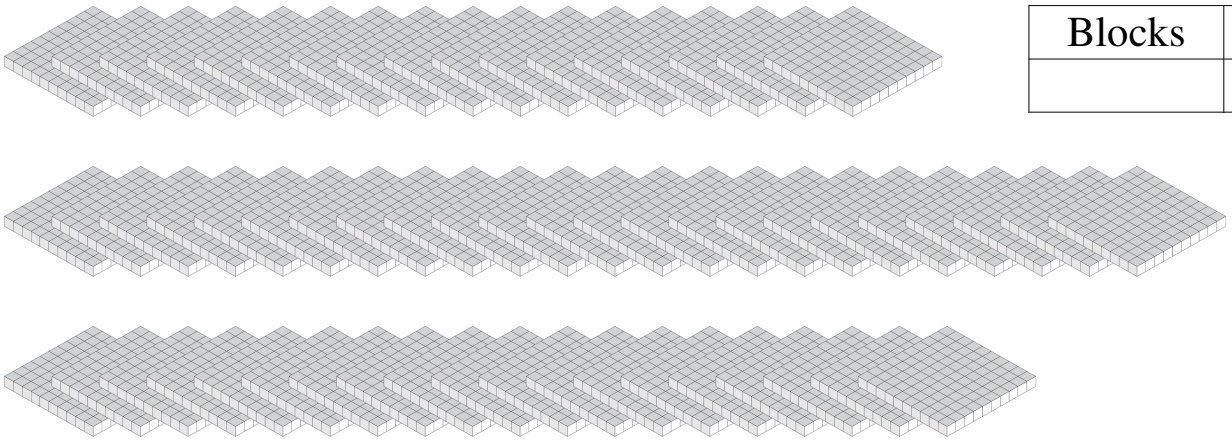

Blocks	Flats

Trading Flats for Blocks (H) Answers

How many flats can you trade for blocks and how many will be left?

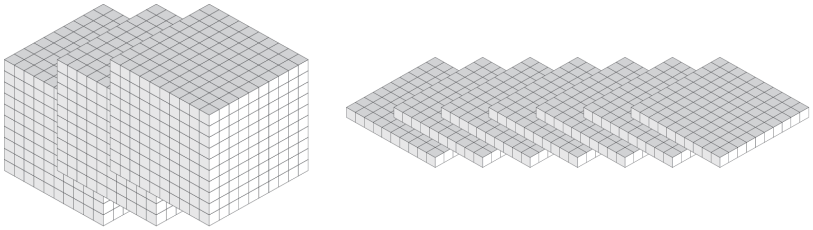

Blocks	Flats
3	7

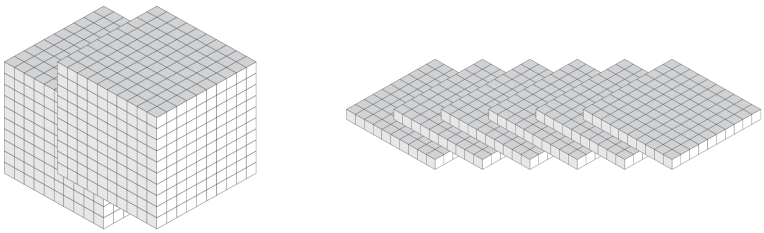

Blocks	Flats
2	6

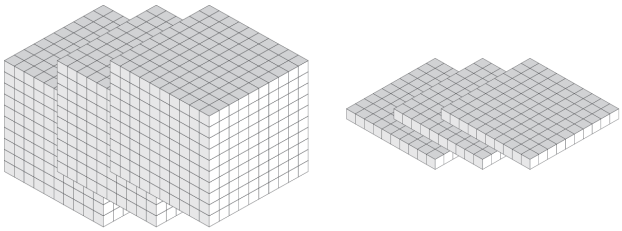

Blocks	Flats
3	3

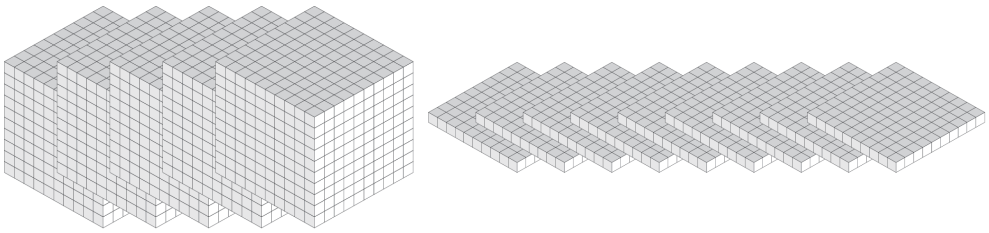

Blocks	Flats
5	9

Trading Flats for Blocks (I)

How many flats can you trade for blocks and how many will be left?

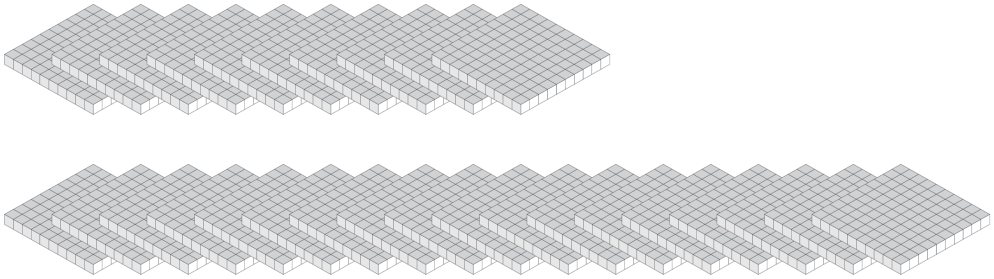

Blocks	Flats

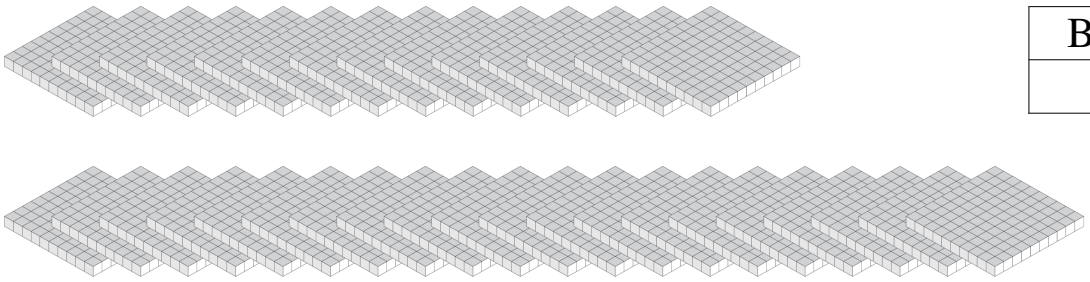

Blocks	Flats

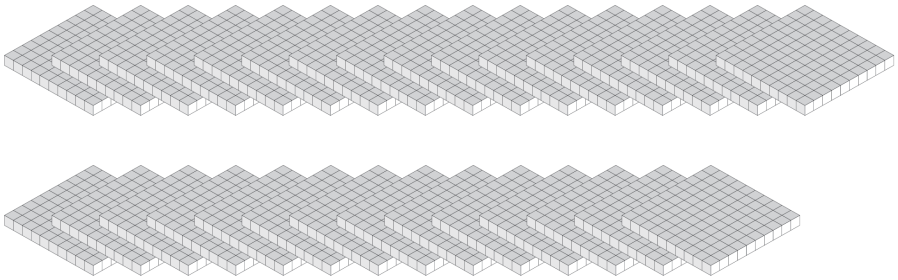

Blocks	Flats

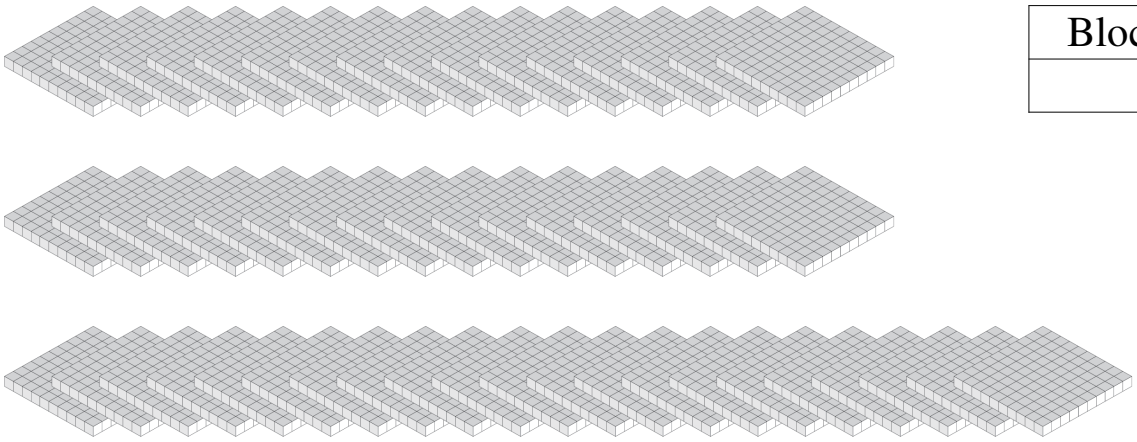

Blocks	Flats

Trading Flats for Blocks (I) Answers

How many flats can you trade for blocks and how many will be left?

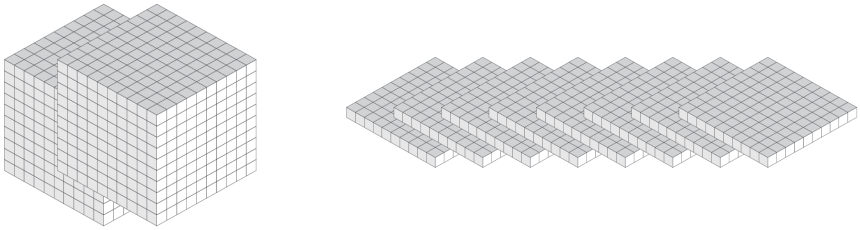

Blocks	Flats
2	8

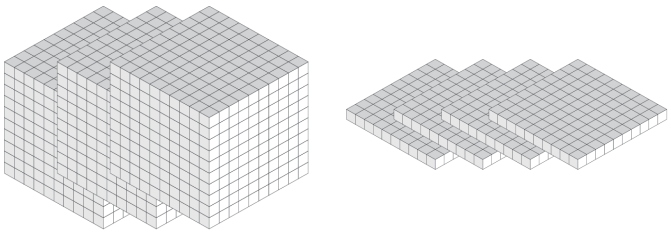

Blocks	Flats
3	4

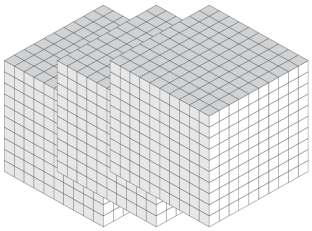

Blocks	Flats
3	0

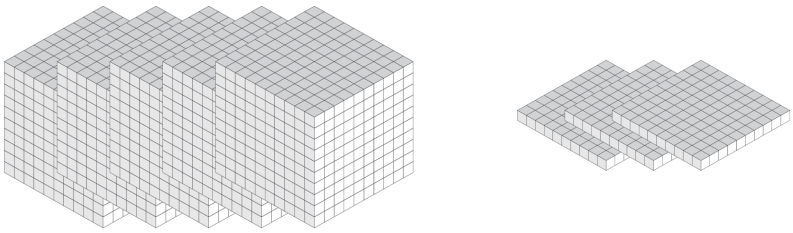

Blocks	Flats
5	3

Trading Flats for Blocks (J)

How many flats can you trade for blocks and how many will be left?

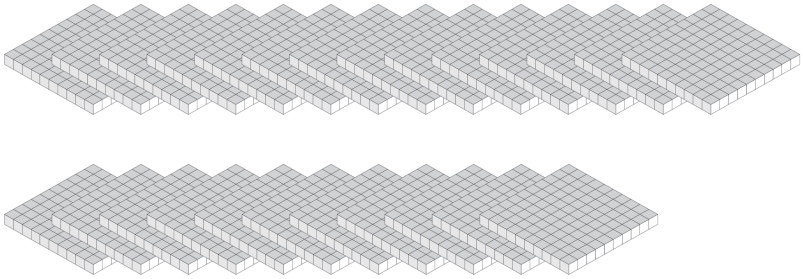

Blocks	Flats

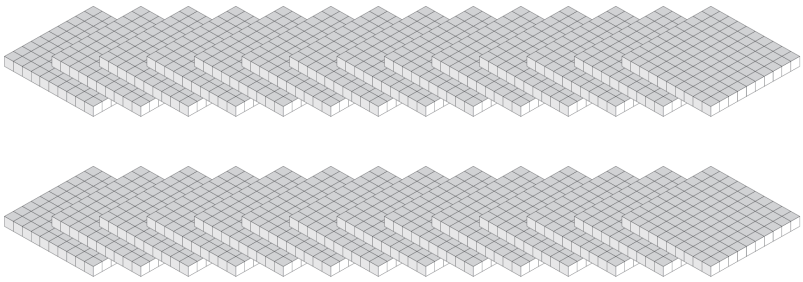

Blocks	Flats

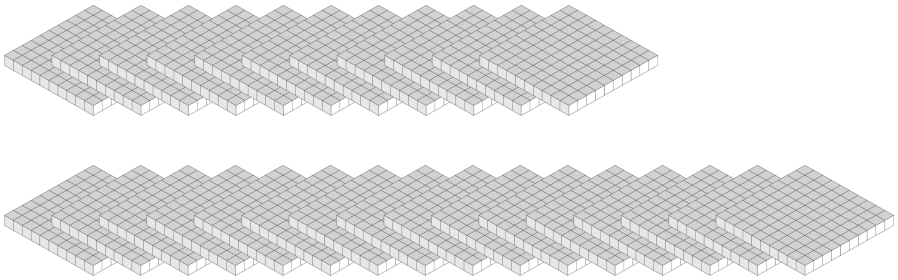

Blocks	Flats

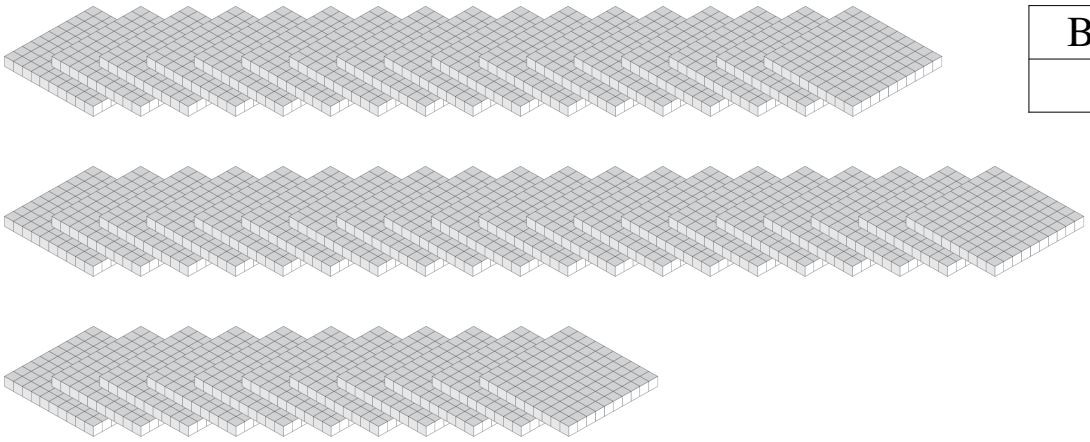

Blocks	Flats

Trading Flats for Blocks (J) Answers

How many flats can you trade for blocks and how many will be left?

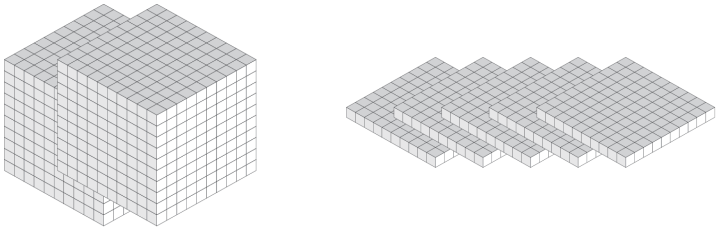

Blocks	Flats
2	5

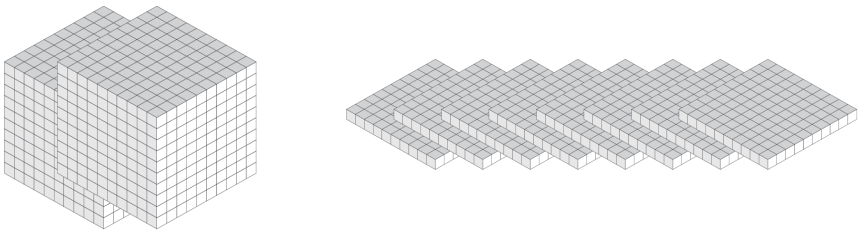

Blocks	Flats
2	8

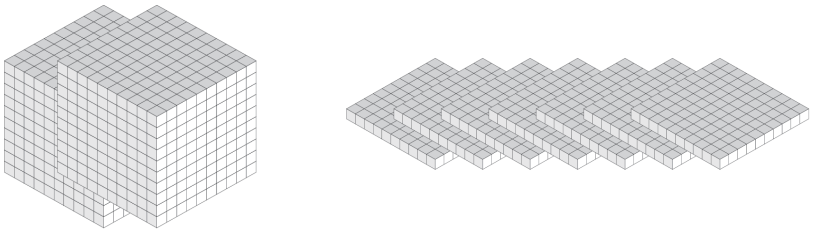

Blocks	Flats
2	7

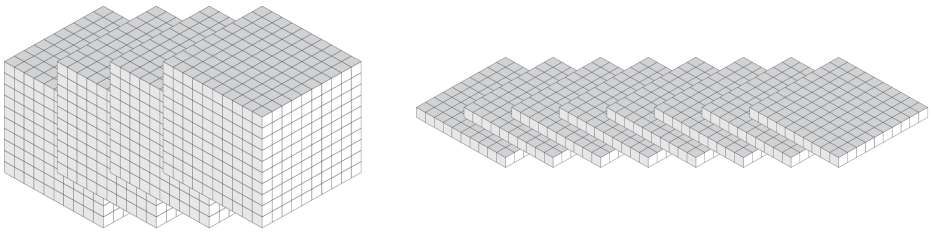

Blocks	Flats
4	8