Trading Rods for Flats (A)

How many rods can you trade for flats and how many will be left?

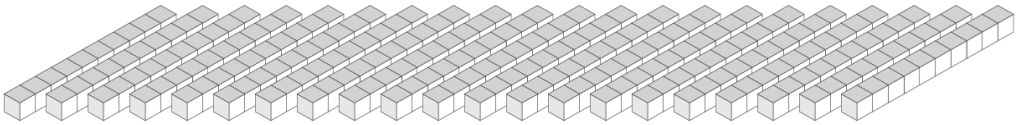

Flats	Rods

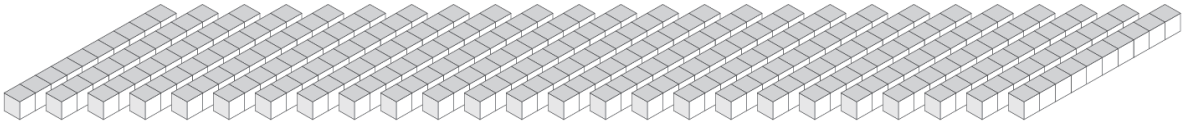

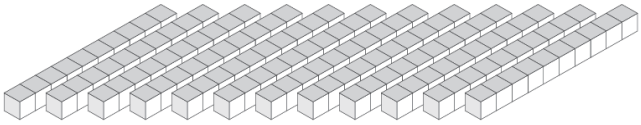

Flats	Rods

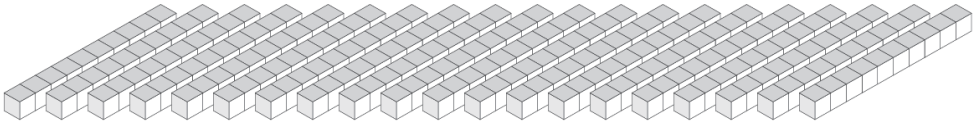

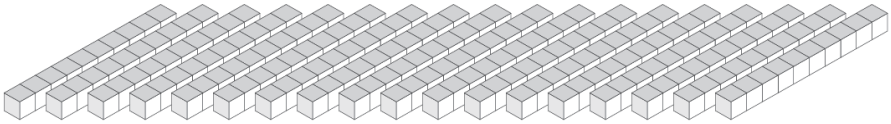

Flats	Rods

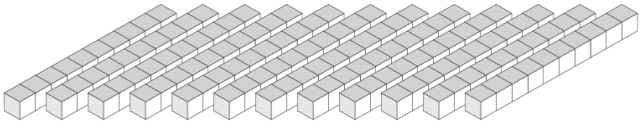

Flats	Rods

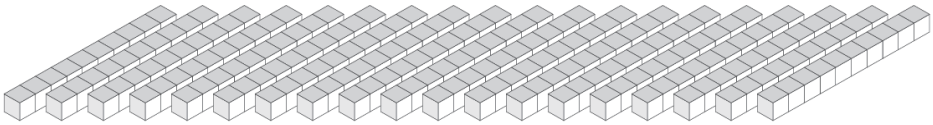

Flats	Rods

Trading Rods for Flats (A) Answers

How many rods can you trade for flats and how many will be left?

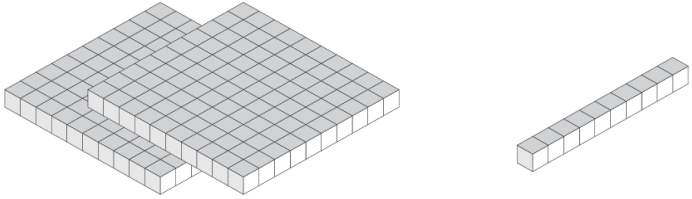

Flats	Rods
2	1

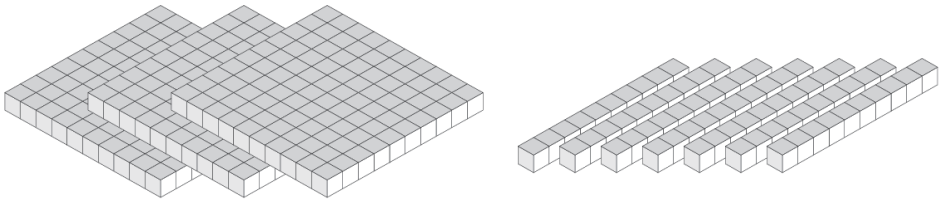

Flats	Rods
3	7

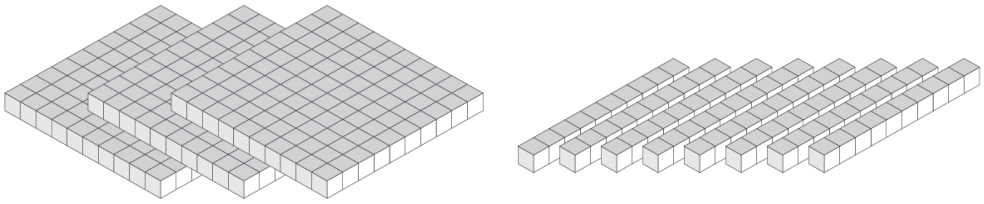

Flats	Rods
3	8

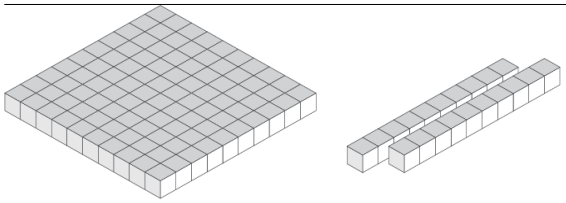

Flats	Rods
1	2

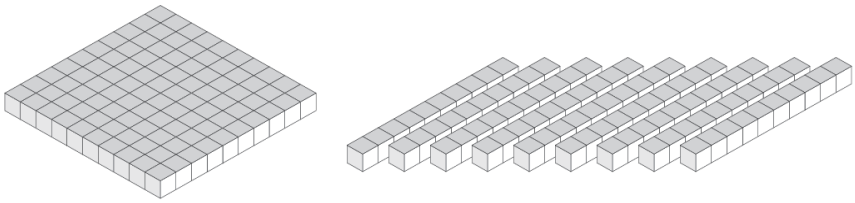

Flats	Rods
1	9

Trading Rods for Flats (B)

How many rods can you trade for flats and how many will be left?

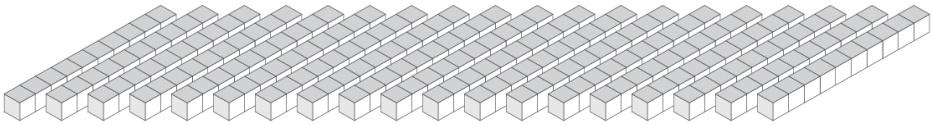

Flats	Rods

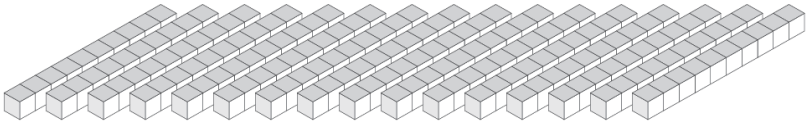

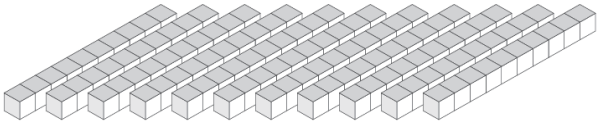

Flats	Rods

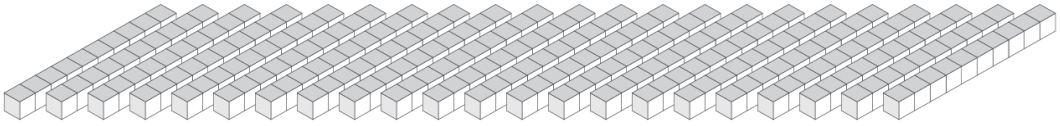

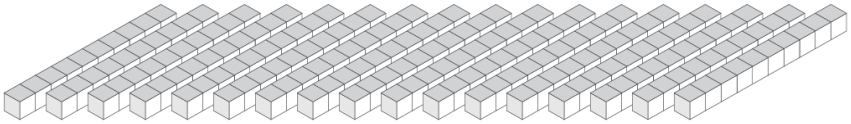

Flats	Rods

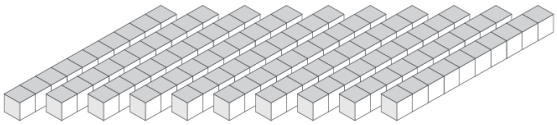

Flats	Rods

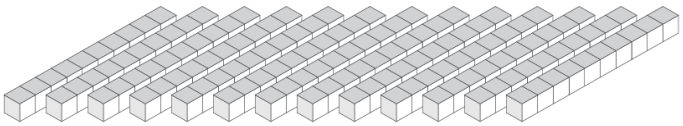

Flats	Rods

Trading Rods for Flats (B) Answers

How many rods can you trade for flats and how many will be left?

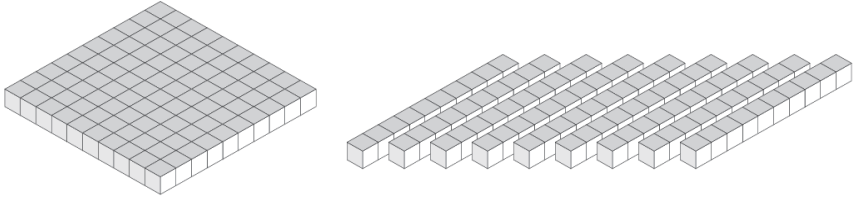

Flats	Rods
1	9

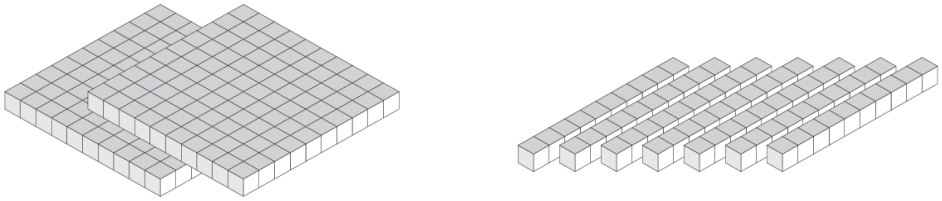

Flats	Rods
2	7

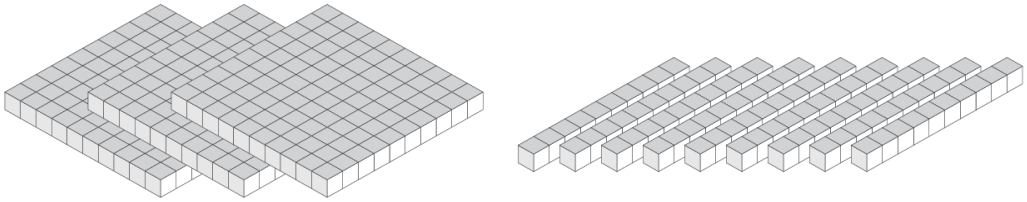

Flats	Rods
3	9

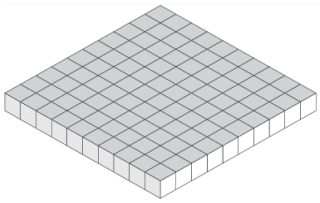

Flats	Rods
1	0

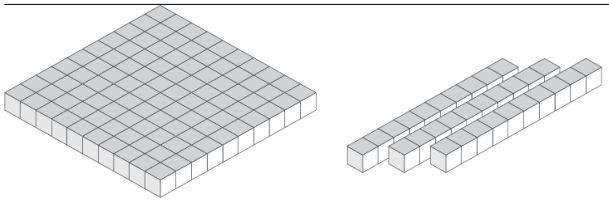

Flats	Rods
1	3

Trading Rods for Flats (C)

How many rods can you trade for flats and how many will be left?

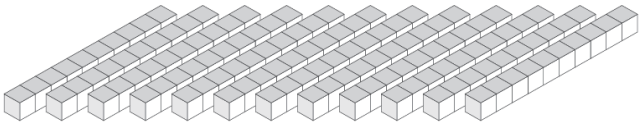

Flats	Rods

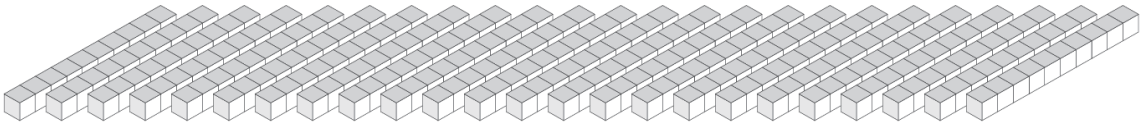

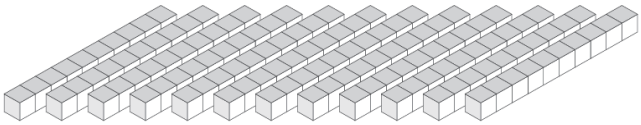

Flats	Rods

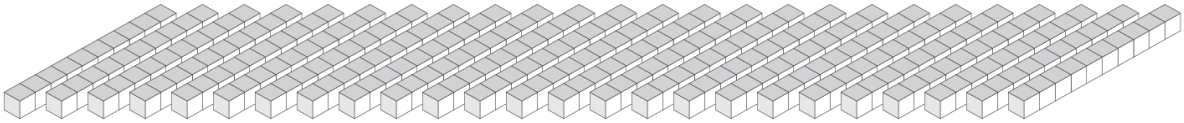

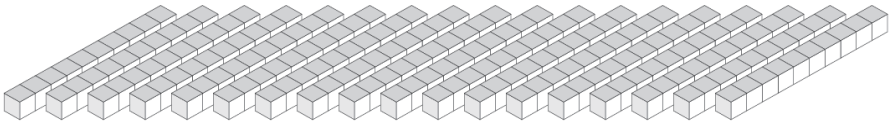

Flats	Rods

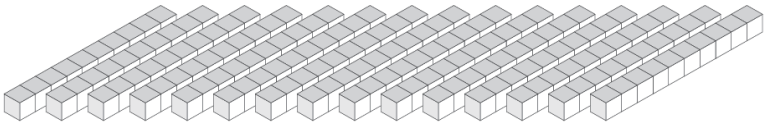

Flats	Rods

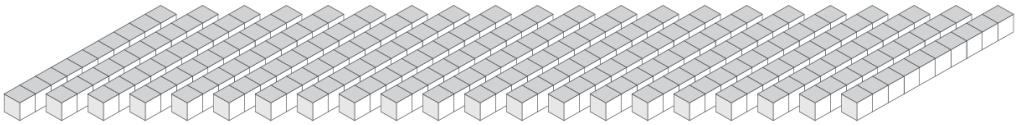

Flats	Rods

Trading Rods for Flats (C) Answers

How many rods can you trade for flats and how many will be left?

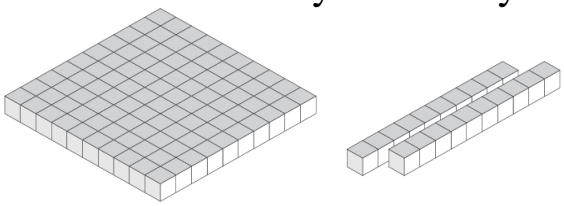

Flats	Rods
1	2

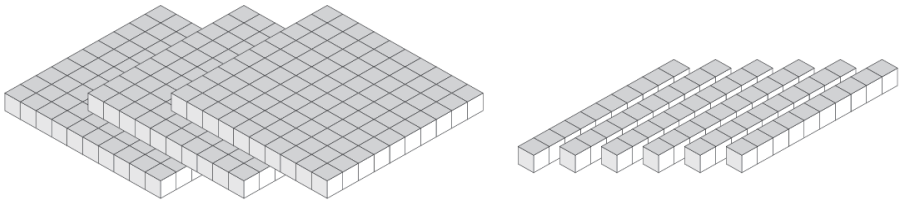

Flats	Rods
3	6

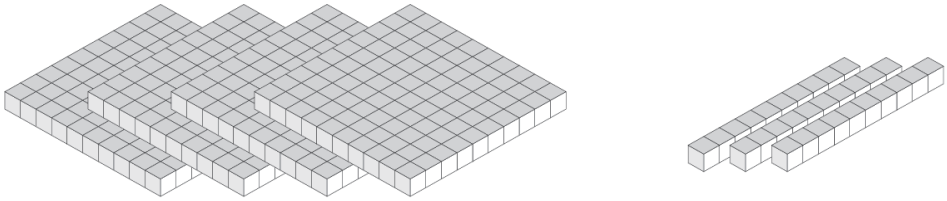

Flats	Rods
4	3

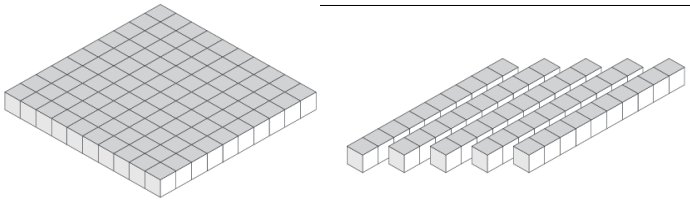

Flats	Rods
1	5

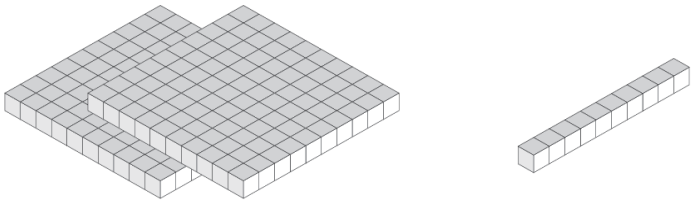

Flats	Rods
2	1

Trading Rods for Flats (D)

How many rods can you trade for flats and how many will be left?

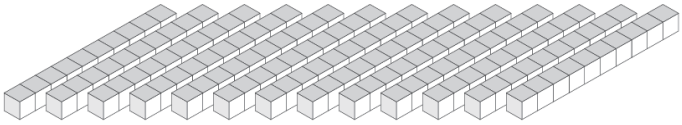

Flats	Rods

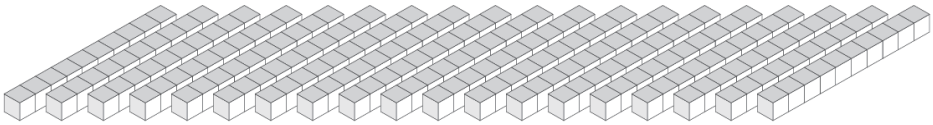

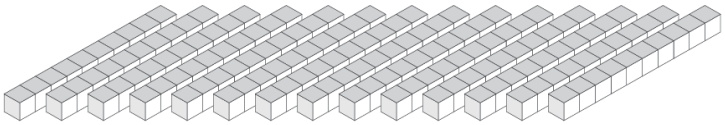

Flats	Rods

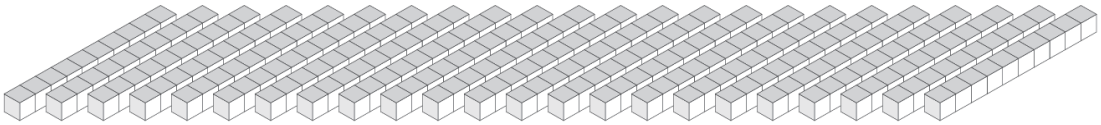

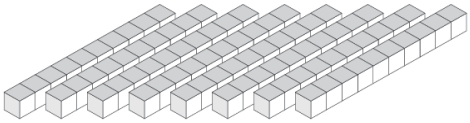

Flats	Rods

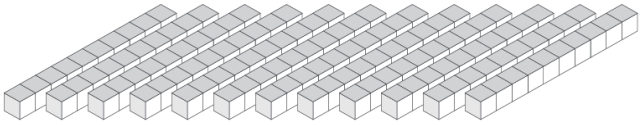

Flats	Rods

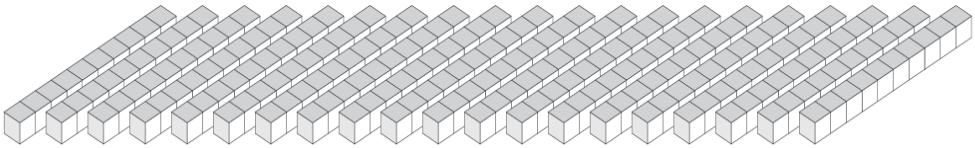

Flats	Rods

Trading Rods for Flats (D) Answers

How many rods can you trade for flats and how many will be left?

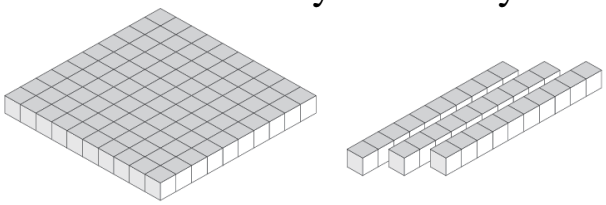

Flats	Rods
1	3

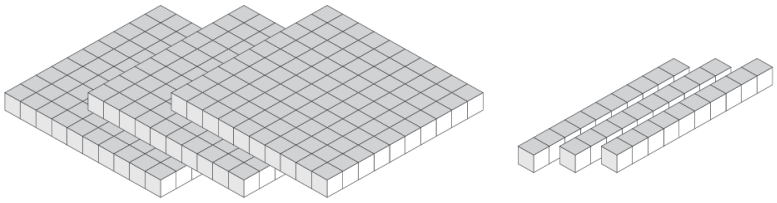

Flats	Rods
3	3

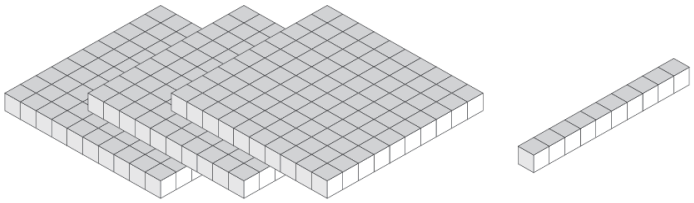

Flats	Rods
3	1

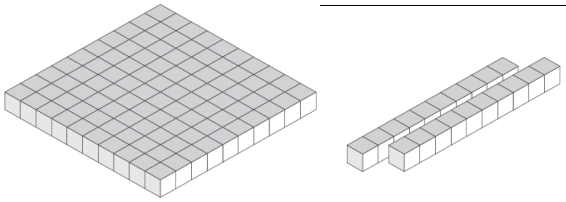

Flats	Rods
1	2

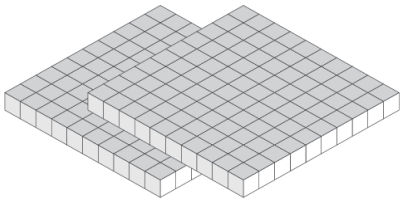

Flats	Rods
2	0

Trading Rods for Flats (E)

How many rods can you trade for flats and how many will be left?

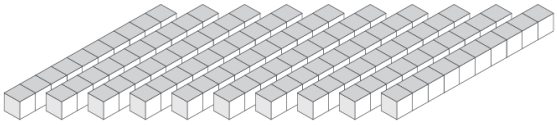

Flats	Rods

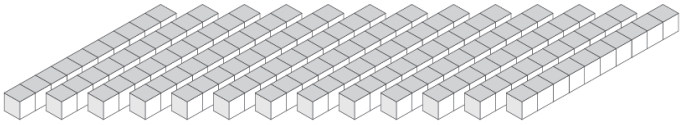

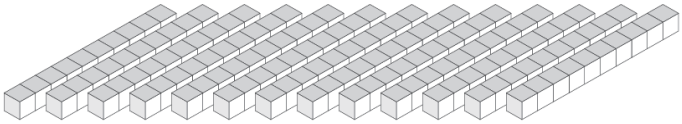

Flats	Rods

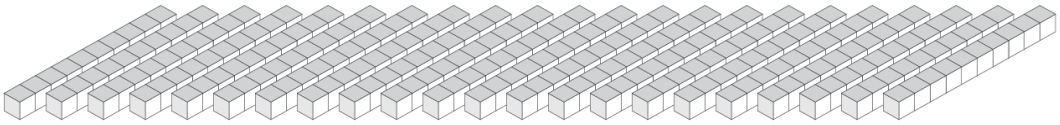

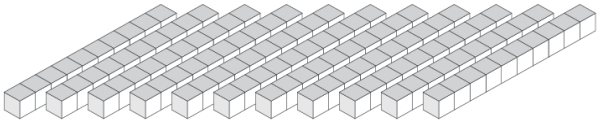

Flats	Rods

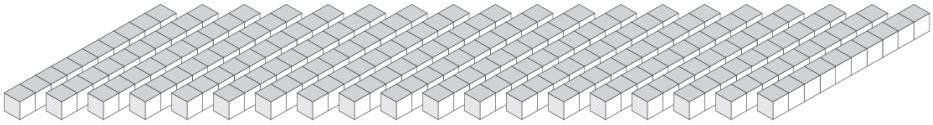

Flats	Rods

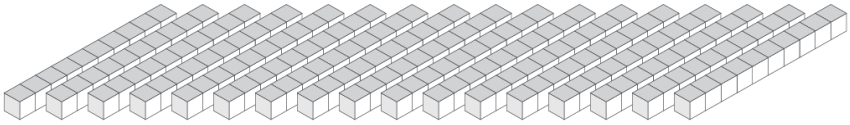

Flats	Rods

Trading Rods for Flats (E) Answers

How many rods can you trade for flats and how many will be left?

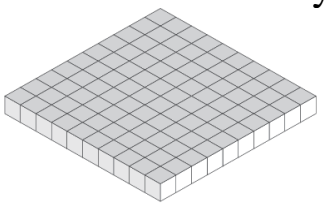

Flats	Rods
1	0

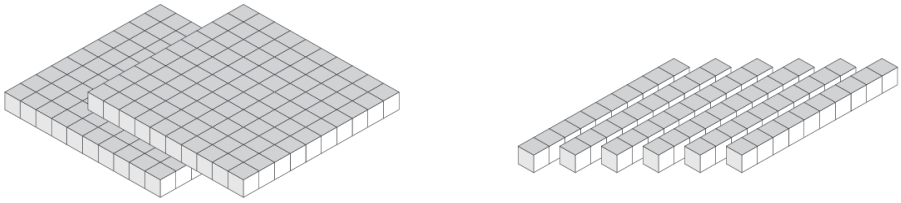

Flats	Rods
2	6

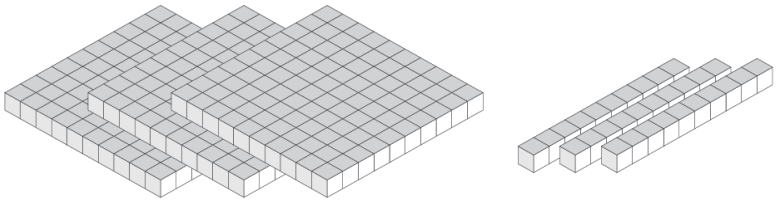

Flats	Rods
3	3

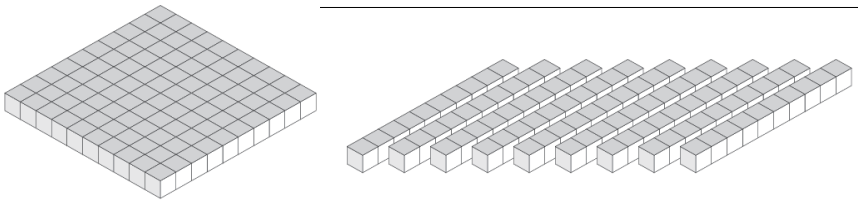

Flats	Rods
1	9

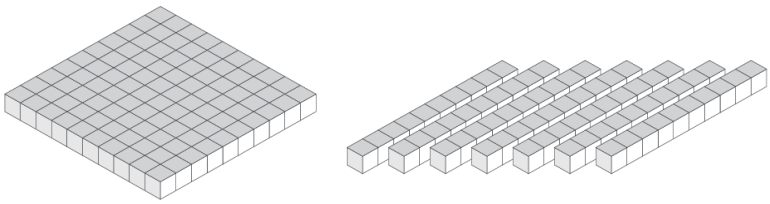

Flats	Rods
1	7

Trading Rods for Flats (F)

How many rods can you trade for flats and how many will be left?

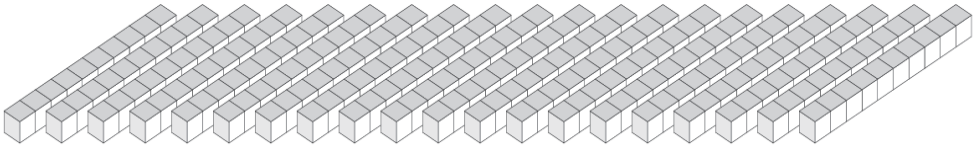

Flats	Rods

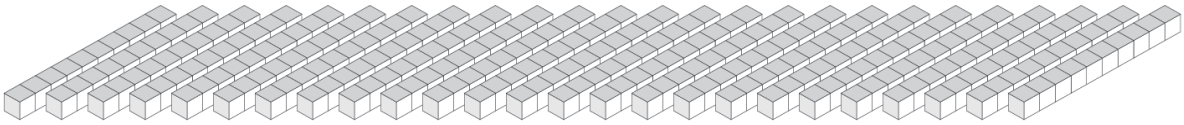

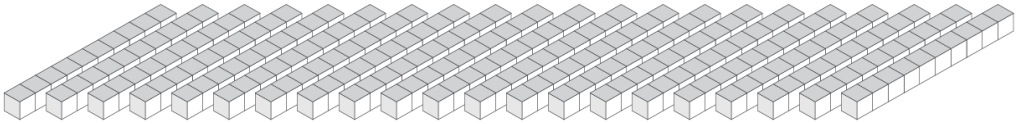

Flats	Rods

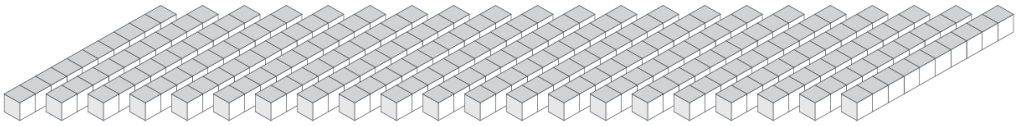

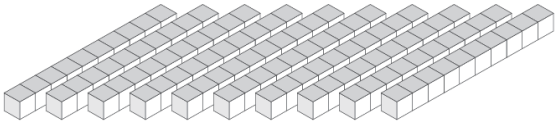

Flats	Rods

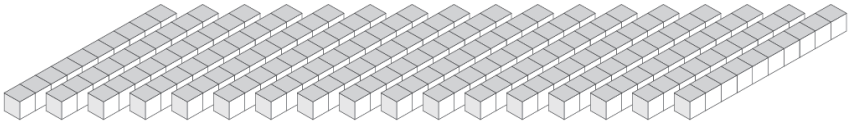

Flats	Rods

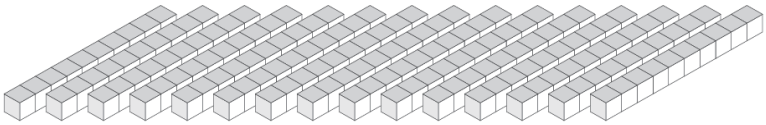

Flats	Rods

Trading Rods for Flats (F) Answers

How many rods can you trade for flats and how many will be left?

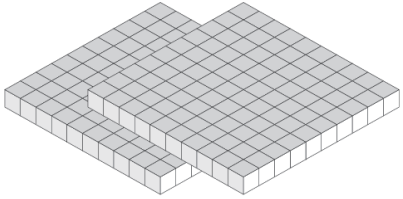

Flats	Rods
2	0

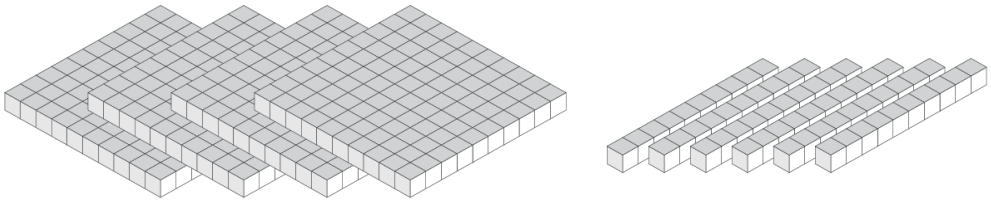

Flats	Rods
4	6

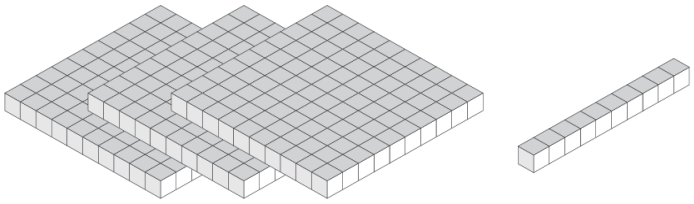

Flats	Rods
3	1

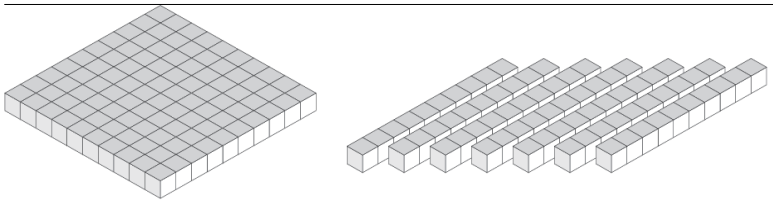

Flats	Rods
1	7

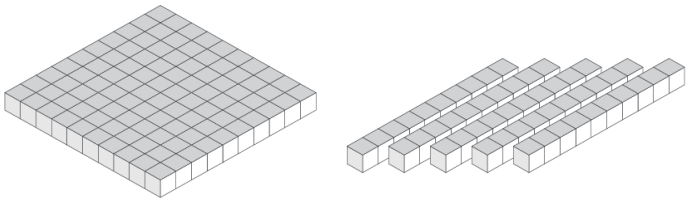

Flats	Rods
1	5

Trading Rods for Flats (G)

How many rods can you trade for flats and how many will be left?

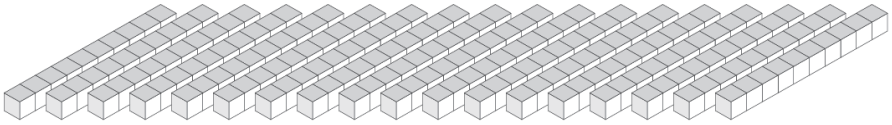

Flats	Rods

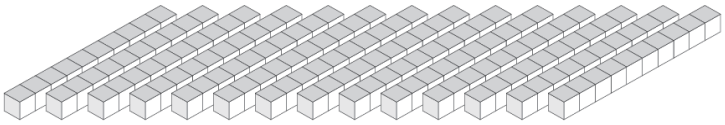

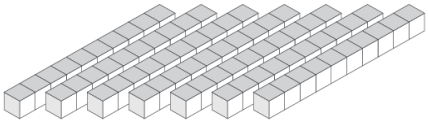

Flats	Rods

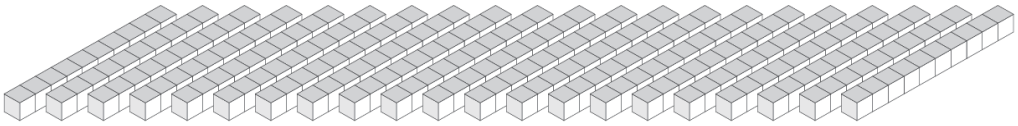

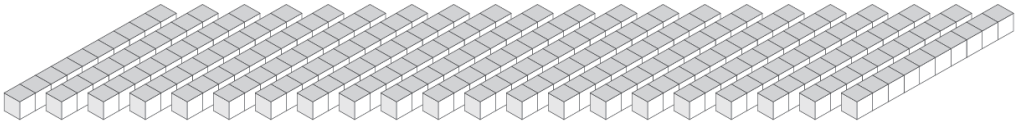

Flats	Rods

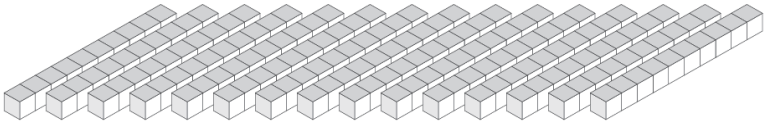

Flats	Rods

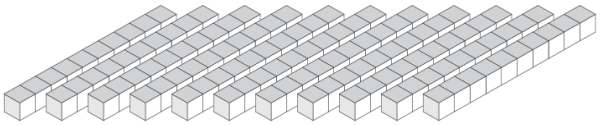

Flats	Rods

Trading Rods for Flats (G) Answers

How many rods can you trade for flats and how many will be left?

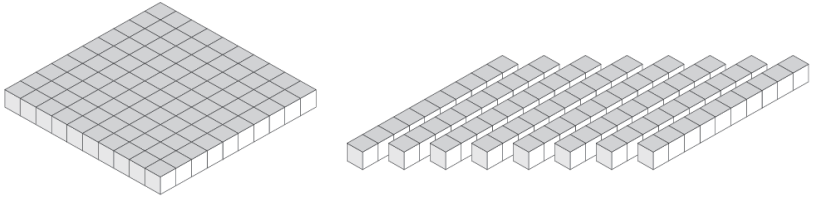

Flats	Rods
1	8

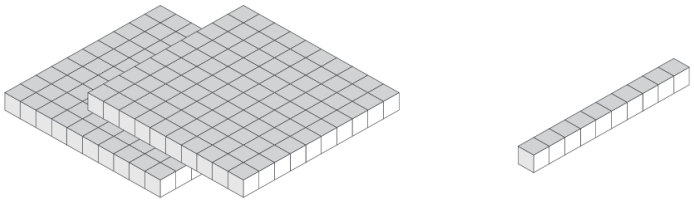

Flats	Rods
2	1

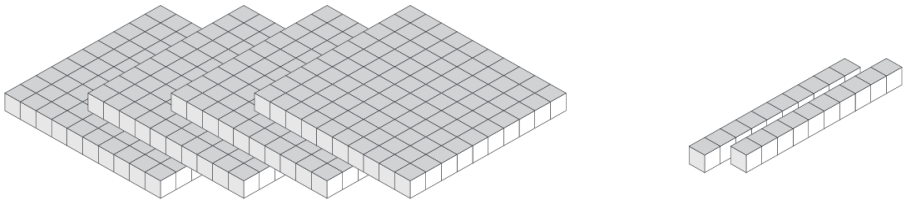

Flats	Rods
4	2

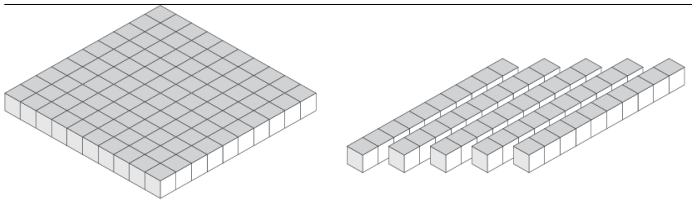

Flats	Rods
1	5

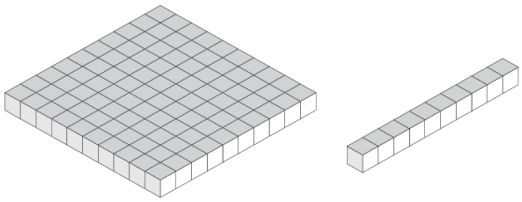

Flats	Rods
1	1

Trading Rods for Flats (H)

How many rods can you trade for flats and how many will be left?

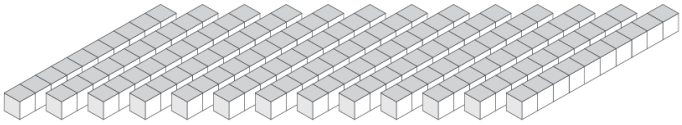

Flats	Rods

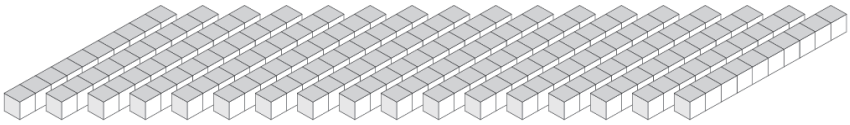

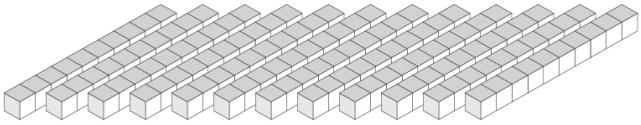

Flats	Rods

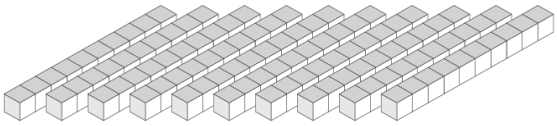

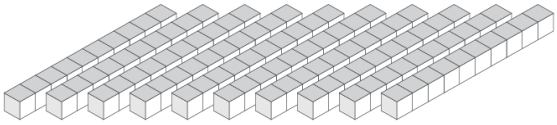

Flats	Rods

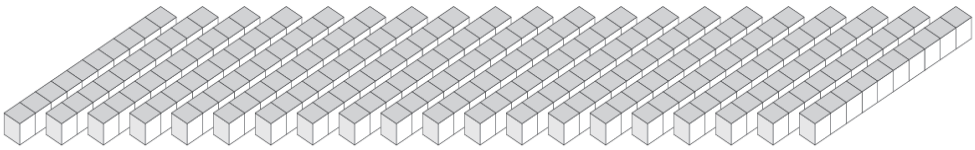

Flats	Rods

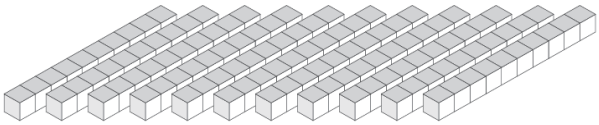

Flats	Rods

Trading Rods for Flats (H) Answers

How many rods can you trade for flats and how many will be left?

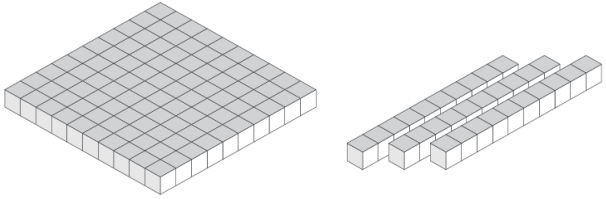

Flats	Rods
1	3

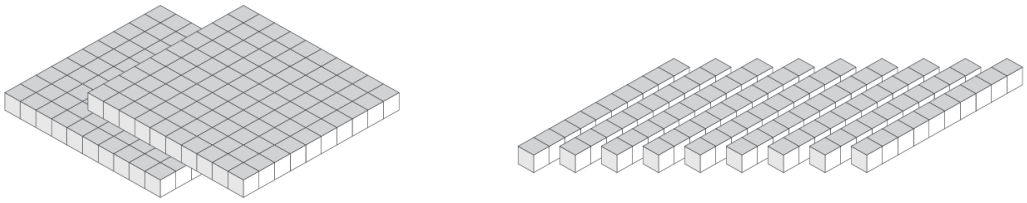

Flats	Rods
2	9

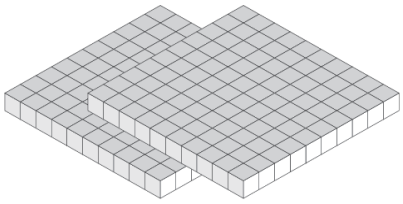

Flats	Rods
2	0

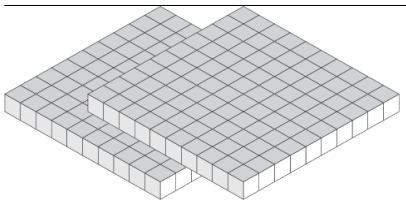

Flats	Rods
2	0

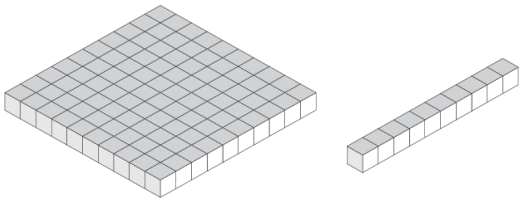

Flats	Rods
1	1

Trading Rods for Flats (I)

How many rods can you trade for flats and how many will be left?

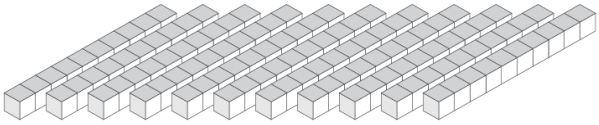

Flats	Rods

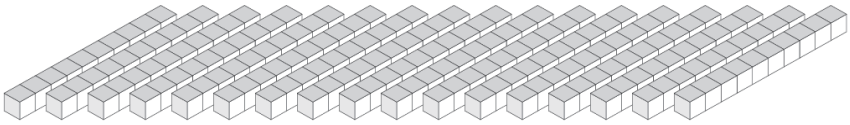

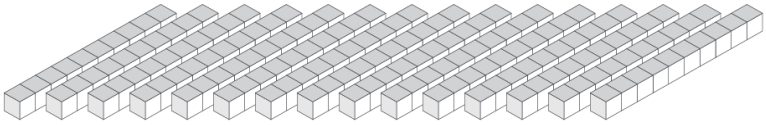

Flats	Rods

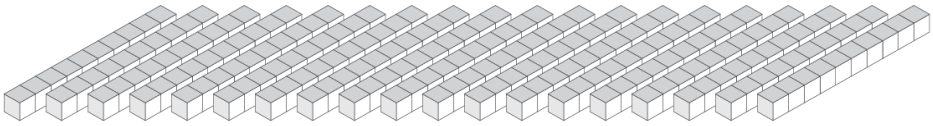

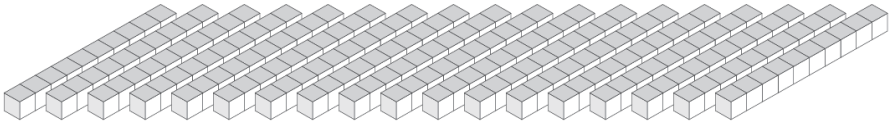

Flats	Rods

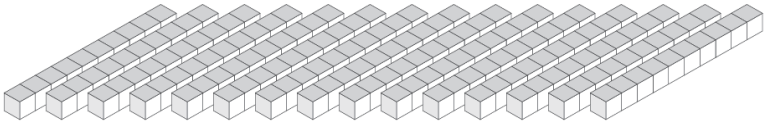

Flats	Rods

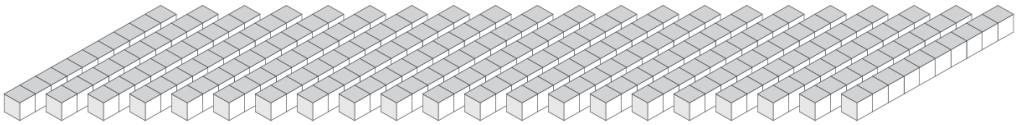

Flats	Rods

Trading Rods for Flats (I) Answers

How many rods can you trade for flats and how many will be left?

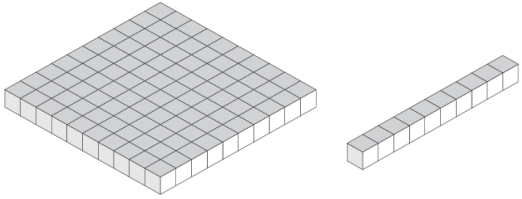

Flats	Rods
1	1

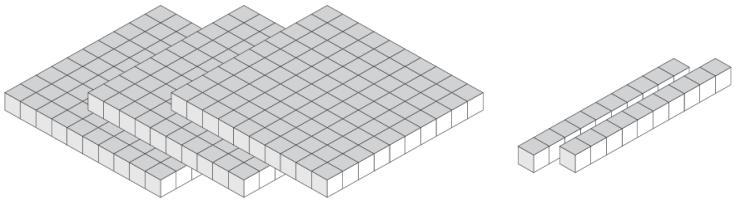

Flats	Rods
3	2

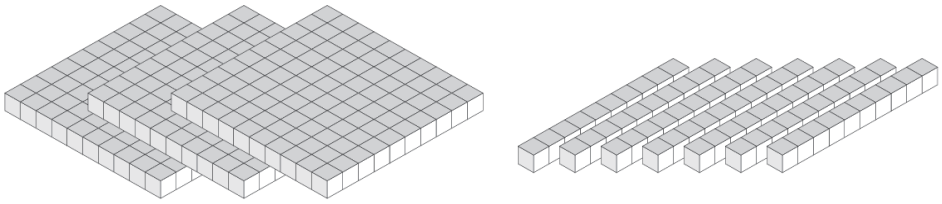

Flats	Rods
3	7

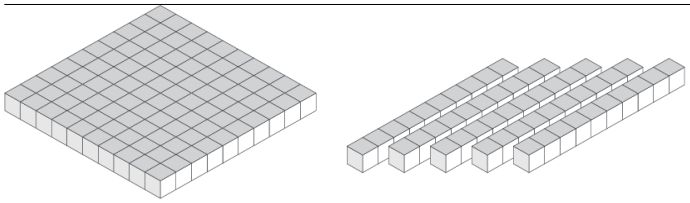

Flats	Rods
1	5

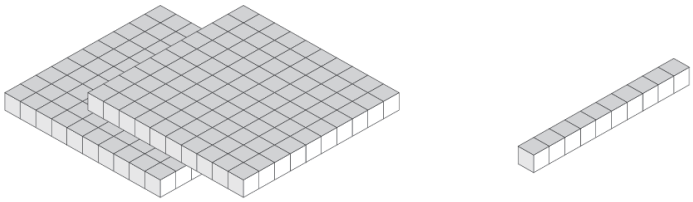

Flats	Rods
2	1

Trading Rods for Flats (J)

How many rods can you trade for flats and how many will be left?

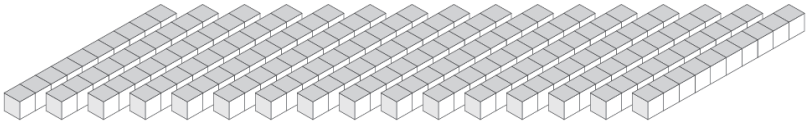

Flats	Rods

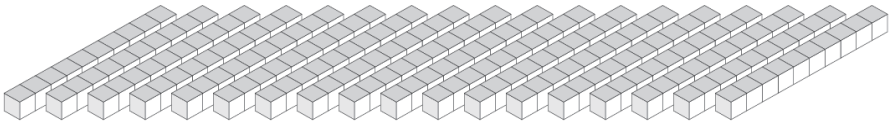

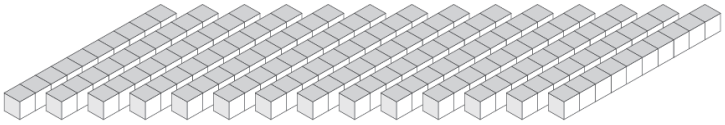

Flats	Rods

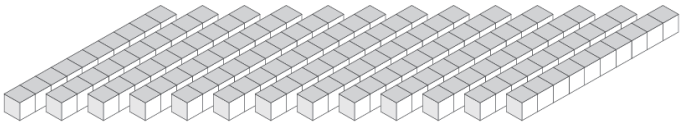

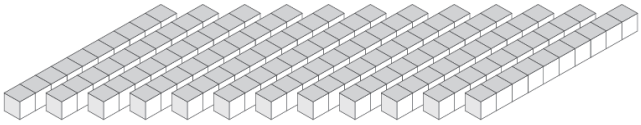

Flats	Rods

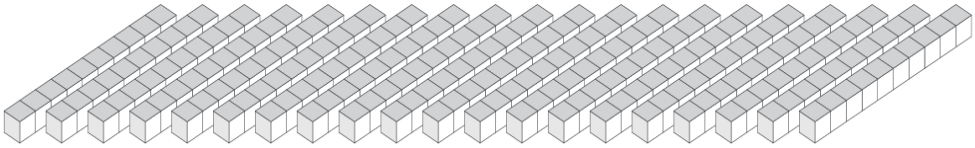

Flats	Rods

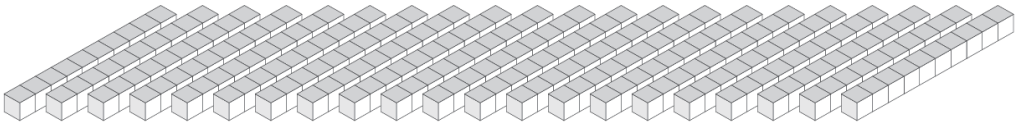

Flats	Rods

Trading Rods for Flats (J) Answers

How many rods can you trade for flats and how many will be left?

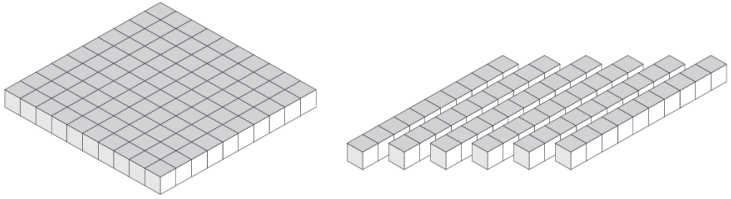

Flats	Rods
1	6

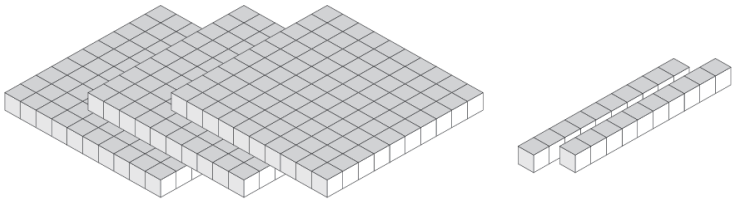

Flats	Rods
3	2

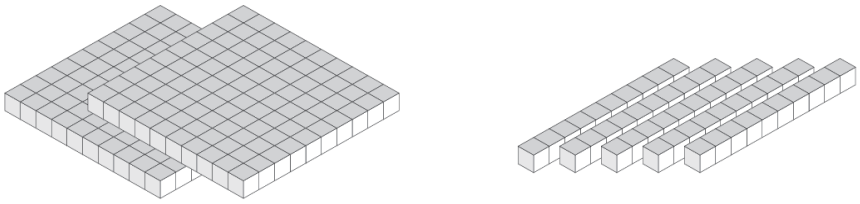

Flats	Rods
2	5

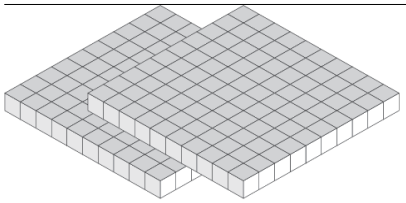

Flats	Rods
2	0

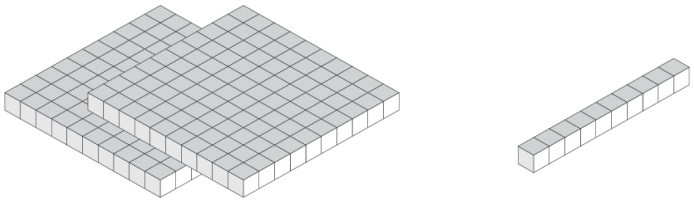

Flats	Rods
2	1