Counting Christmas Objects (H)

Name: _____ Date: _____

Count how many objects there are in each group.

1.

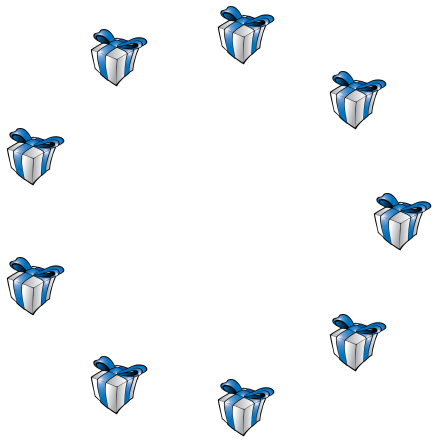

There are _____ presents in the group below.

2.

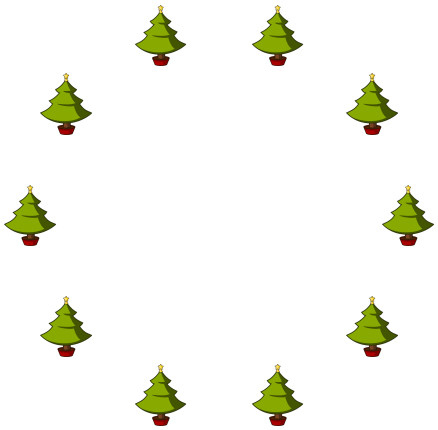

There are _____ Christmas trees in the group below.

3.

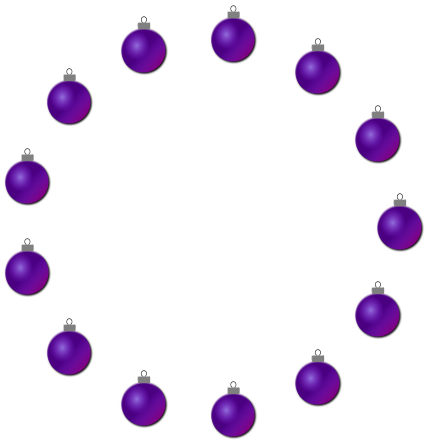

There are _____ baubles in the group below.

4.

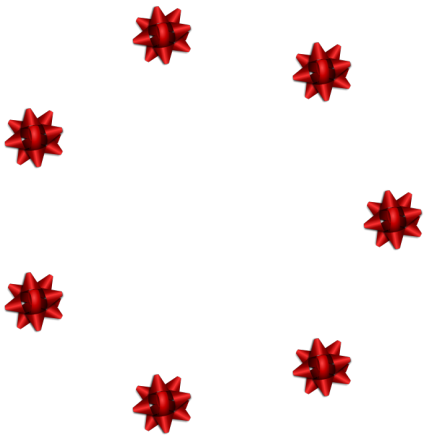

There are _____ bows in the group below.

Counting Christmas Objects (H) Answers

Name: _____ Date: _____

Count how many objects there are in each group.

1.

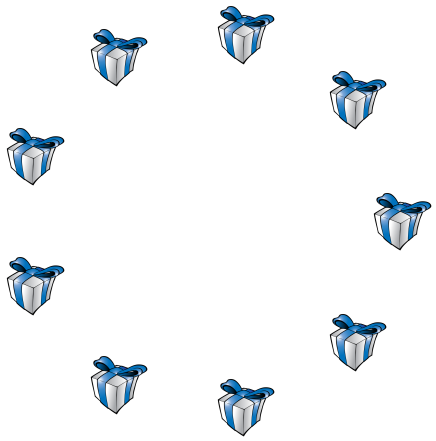

There are __9__ presents in the group below.

2.

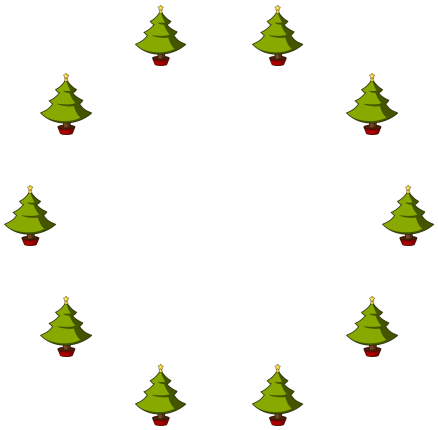

There are __10__ Christmas trees in the group below.

3.

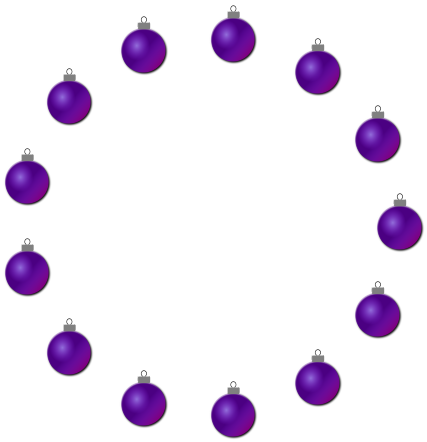

There are __13__ baubles in the group below.

4.

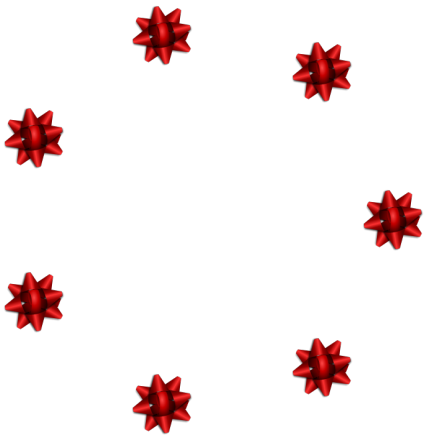

There are __7__ bows in the group below.