Counting Christmas Objects (A)

Name: _____ Date: _____

Count how many objects there are in each group.

1.

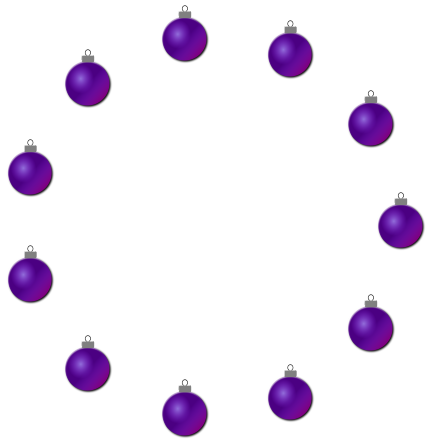

There are _____ baubles in the group below.

2.

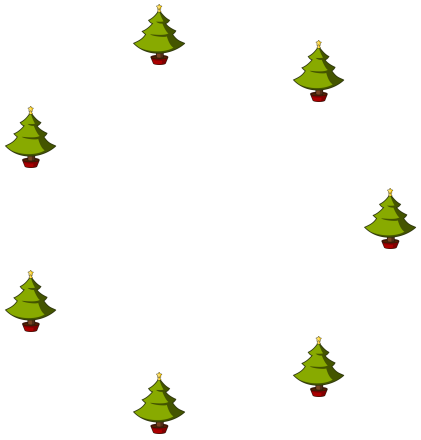

There are _____ Christmas trees in the group below.

3.

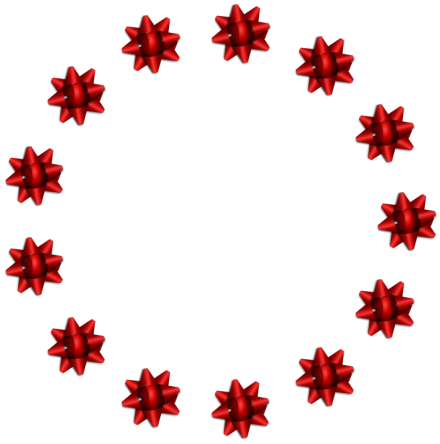

There are _____ bows in the group below.

4.

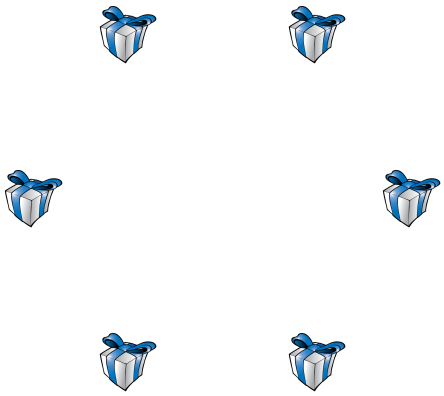

There are _____ presents in the group below.

Counting Christmas Objects (A) Answers

Name: _____ Date: _____

Count how many objects there are in each group.

1.

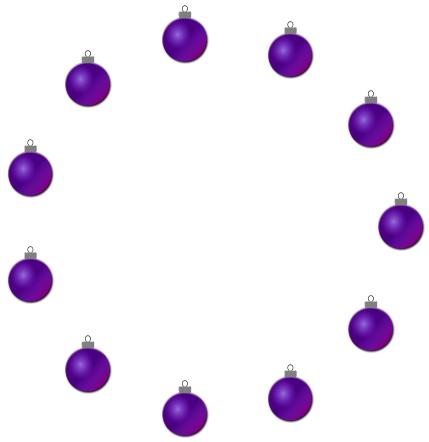

There are 11 baubles in the group below.

2.

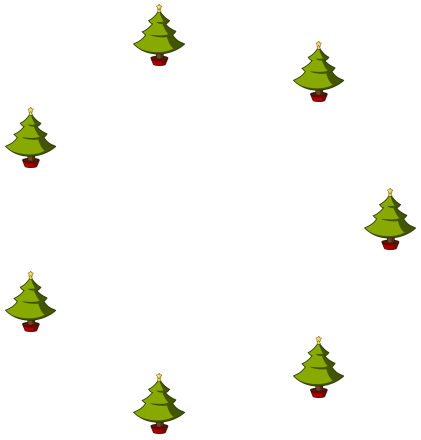

There are 7 Christmas trees in the group below.

3.

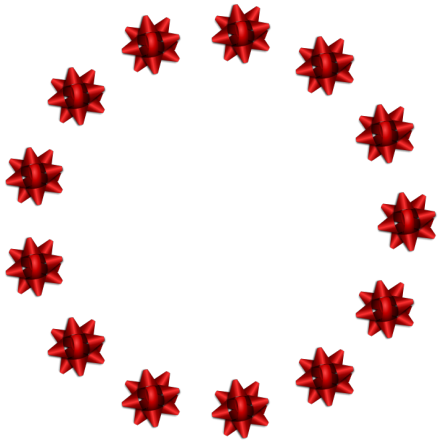

There are 13 bows in the group below.

4.

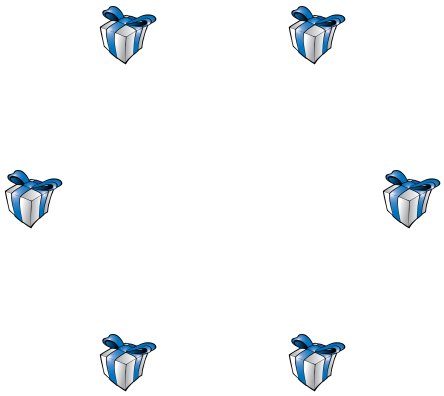

There are 6 presents in the group below.

Counting Christmas Objects (B)

Name: _____ Date: _____

Count how many objects there are in each group.

1.

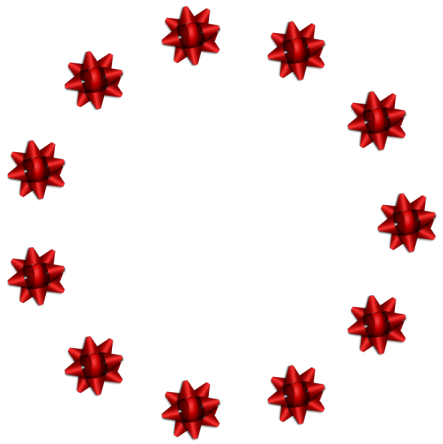

There are _____ bows in the group below.

2.

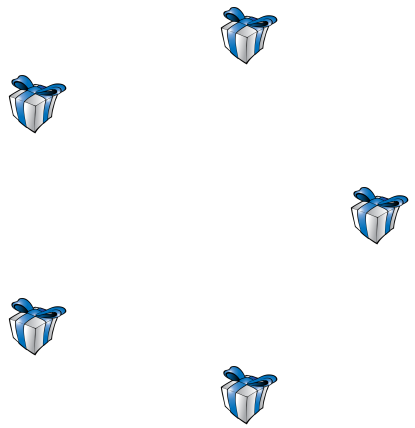

There are _____ presents in the group below.

3.

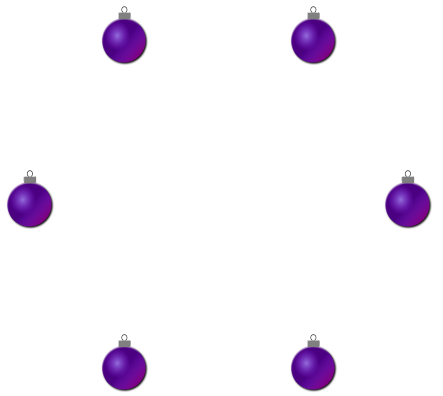

There are _____ baubles in the group below.

4.

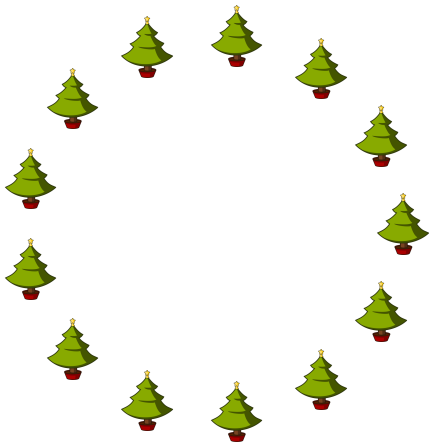

There are _____ Christmas trees in the group below.

Counting Christmas Objects (B) Answers

Name: _____ Date: _____

Count how many objects there are in each group.

1.

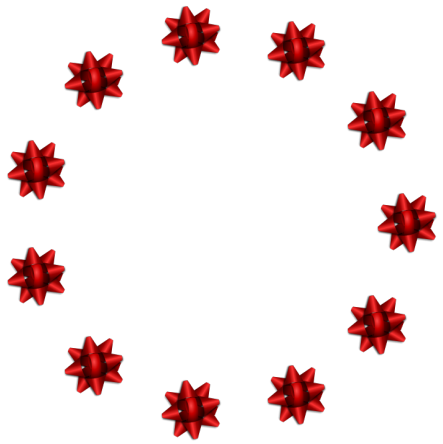

There are 11 bows in the group below.

2.

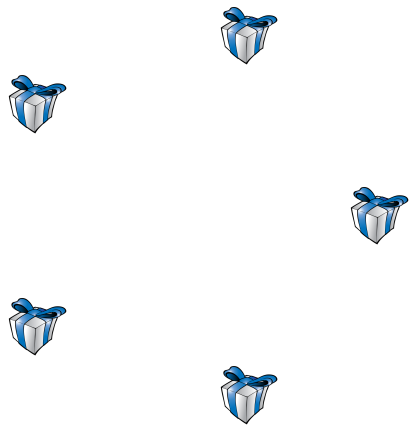

There are 5 presents in the group below.

3.

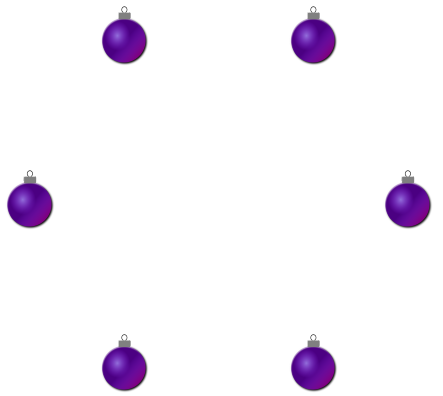

There are 6 baubles in the group below.

4.

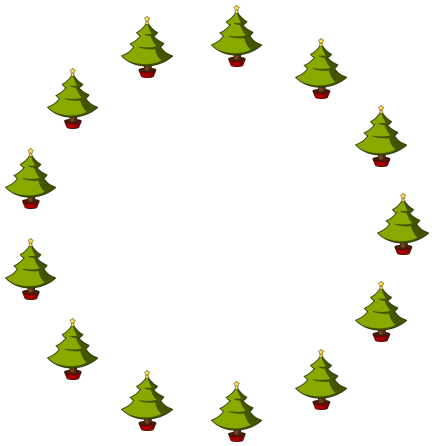

There are 13 Christmas trees in the group below.

Counting Christmas Objects (C)

Name: _____ Date: _____

Count how many objects there are in each group.

1.

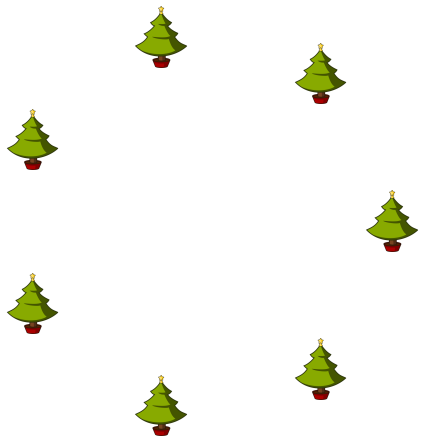

There are _____ Christmas trees in the group below.

2.

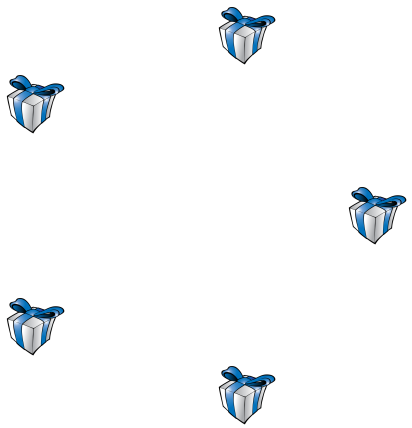

There are _____ presents in the group below.

3.

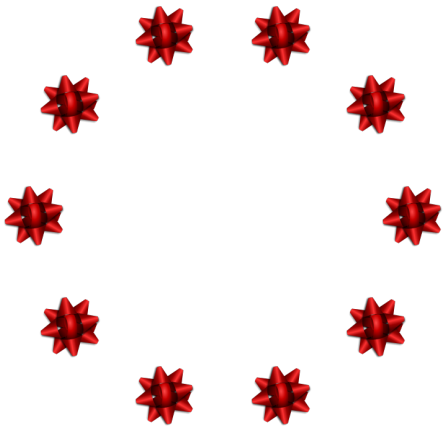

There are _____ bows in the group below.

4.

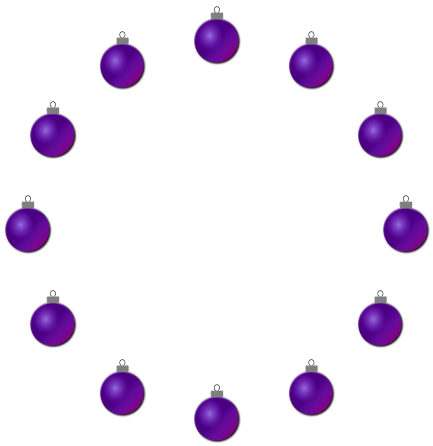

There are _____ baubles in the group below.

Counting Christmas Objects (C) Answers

Name: _____ Date: _____

Count how many objects there are in each group.

1.

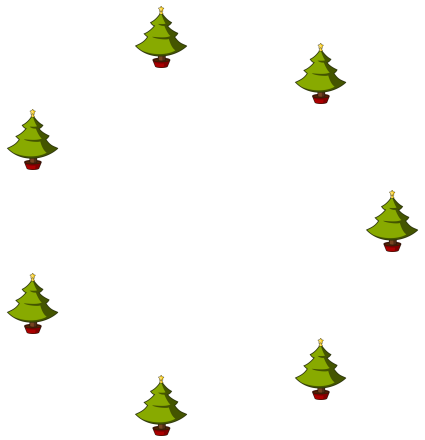

There are __7__ Christmas trees in the group below.

2.

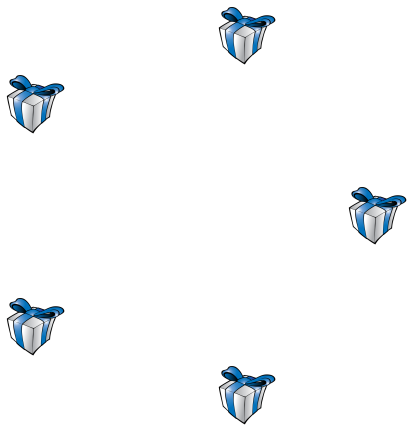

There are __5__ presents in the group below.

3.

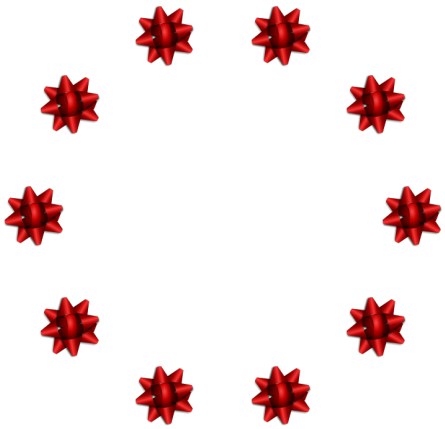

There are __10__ bows in the group below.

4.

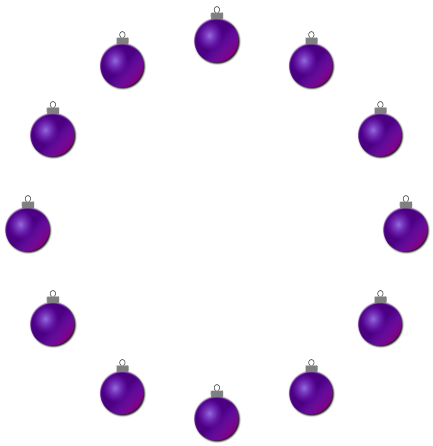

There are __12__ baubles in the group below.

Counting Christmas Objects (D)

Name: _____ Date: _____

Count how many objects there are in each group.

1.

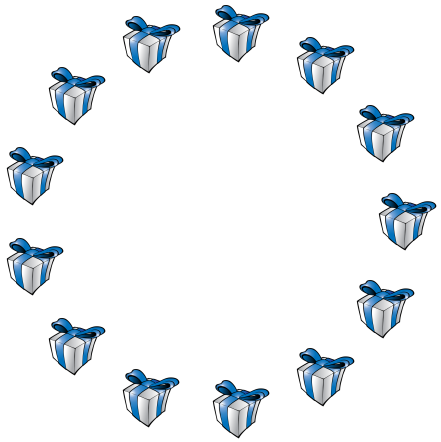

There are _____ presents in the group below.

2.

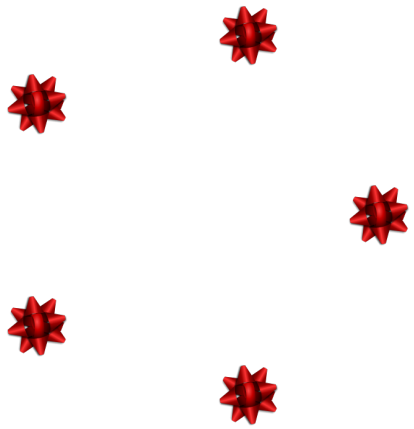

There are _____ bows in the group below.

3.

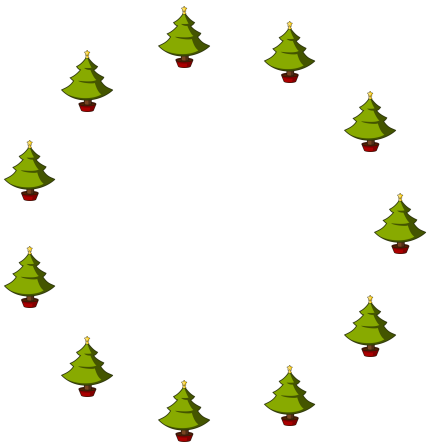

There are _____ Christmas trees in the group below.

4.

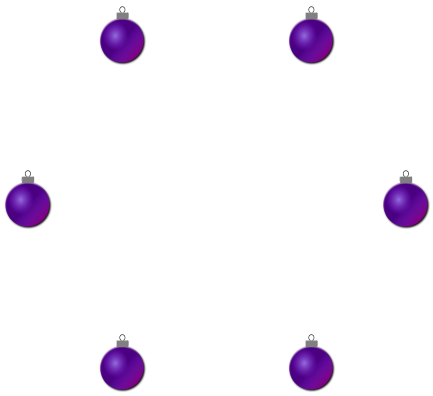

There are _____ baubles in the group below.

Counting Christmas Objects (D) Answers

Name: _____ Date: _____

Count how many objects there are in each group.

1.

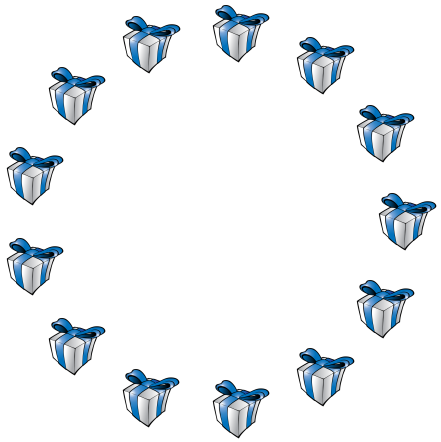

There are 13 presents in the group below.

2.

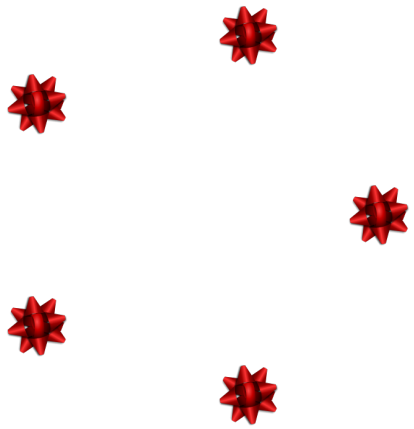

There are 5 bows in the group below.

3.

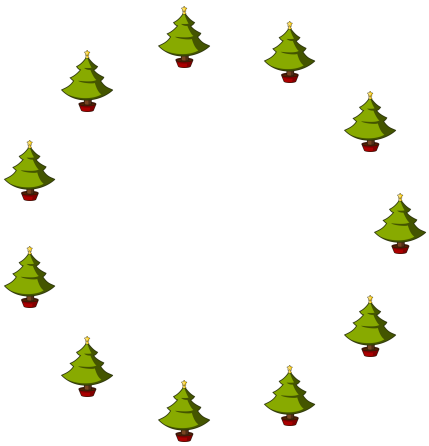

There are 11 Christmas trees in the group below.

4.

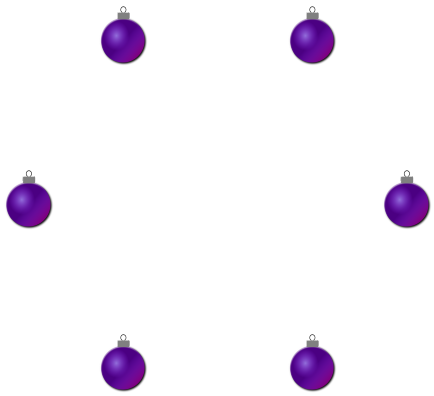

There are 6 baubles in the group below.

Counting Christmas Objects (E)

Name: _____ Date: _____

Count how many objects there are in each group.

1.

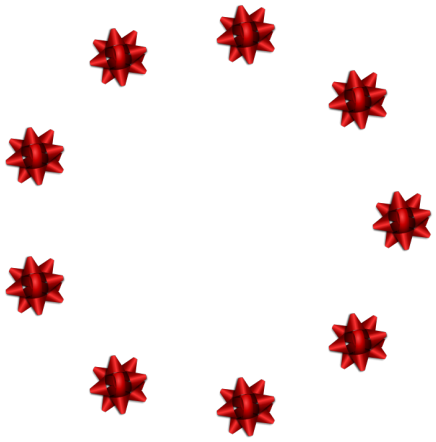

There are _____ bows in the group below.

2.

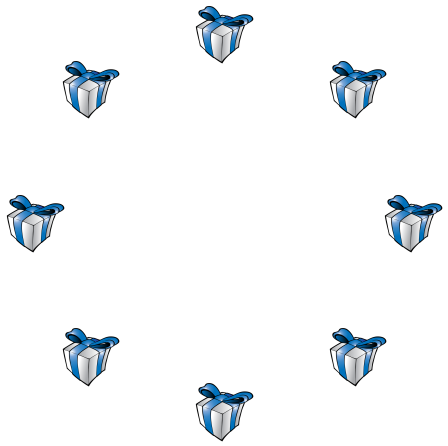

There are _____ presents in the group below.

3.

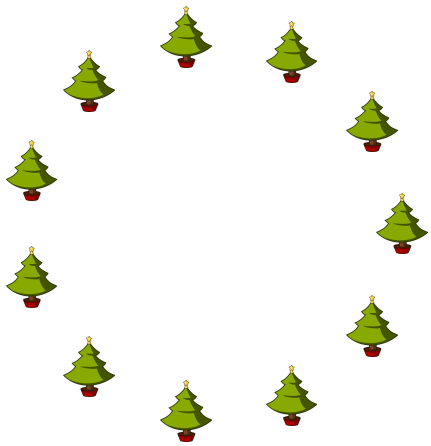

There are _____ Christmas trees in the group below.

4.

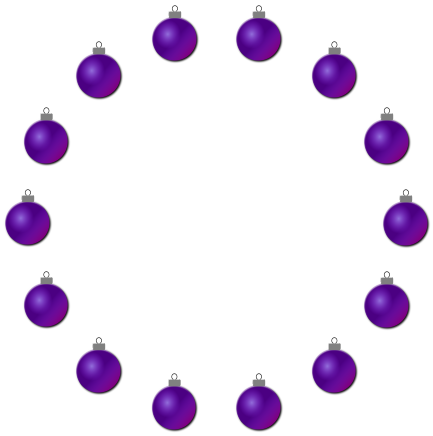

There are _____ baubles in the group below.

Counting Christmas Objects (E) Answers

Name: _____ Date: _____

Count how many objects there are in each group.

1.

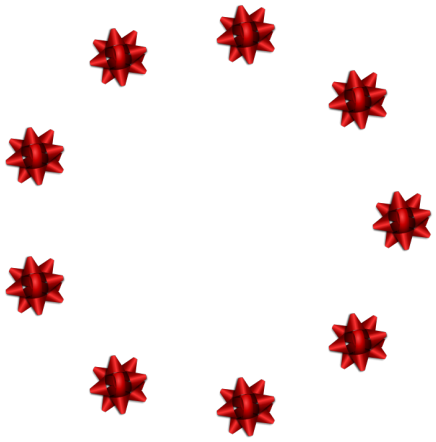

There are __9__ bows in the group below.

2.

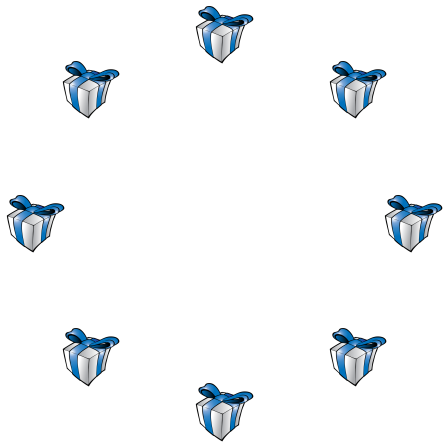

There are __8__ presents in the group below.

3.

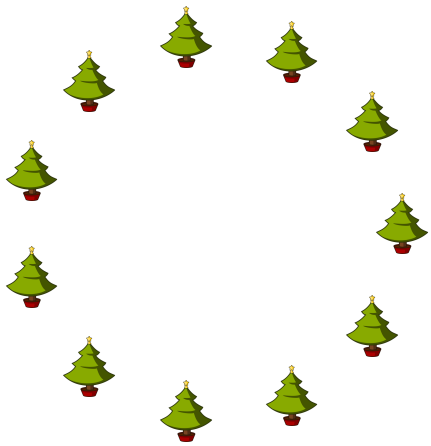

There are __11__ Christmas trees in the group below.

4.

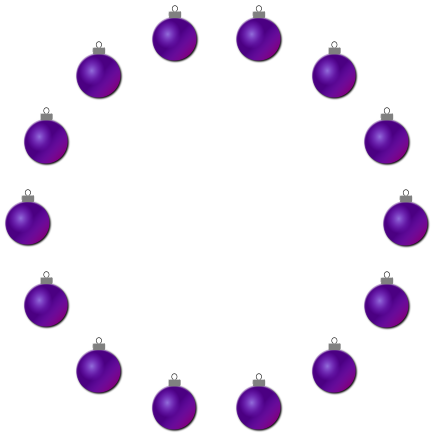

There are __14__ baubles in the group below.

Counting Christmas Objects (F)

Name: _____ Date: _____

Count how many objects there are in each group.

1.

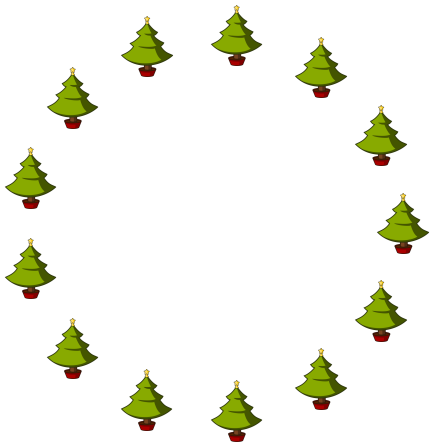

There are _____ Christmas trees in the group below.

2.

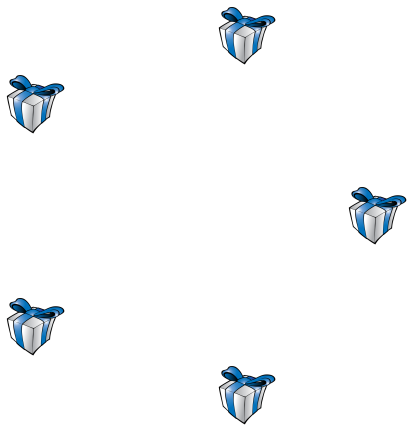

There are _____ presents in the group below.

3.

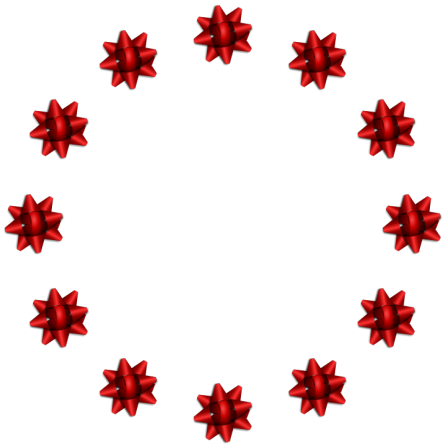

There are _____ bows in the group below.

4.

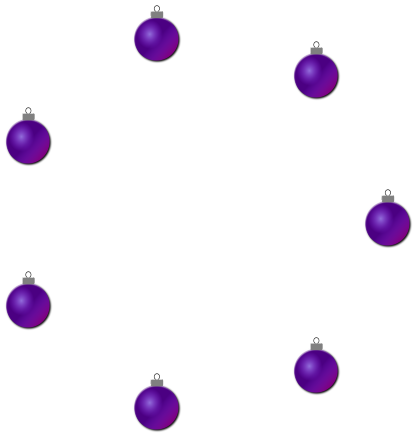

There are _____ baubles in the group below.

Counting Christmas Objects (F) Answers

Name: _____ Date: _____

Count how many objects there are in each group.

1.

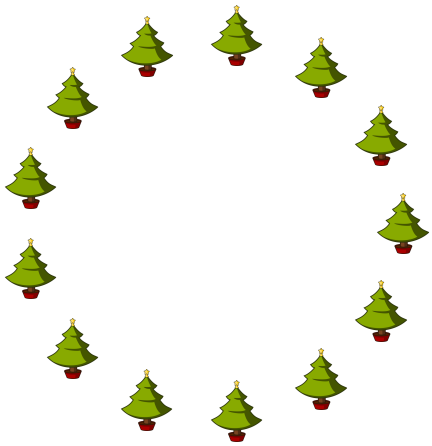

There are 13 Christmas trees in the group below.

2.

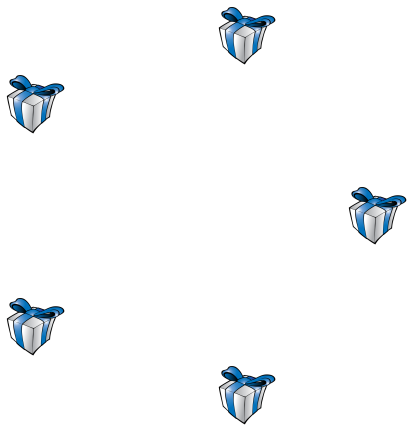

There are 5 presents in the group below.

3.

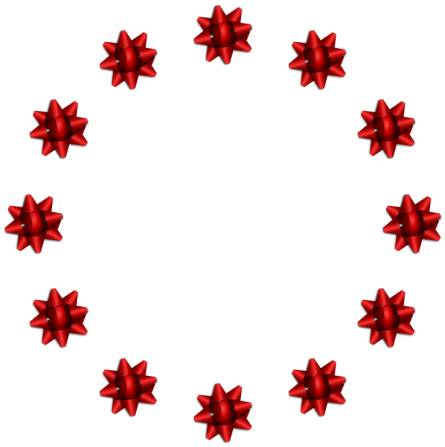

There are 12 bows in the group below.

4.

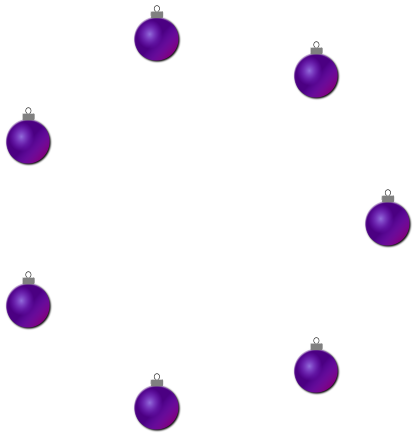

There are 7 baubles in the group below.

Counting Christmas Objects (G)

Name: _____ Date: _____

Count how many objects there are in each group.

1.

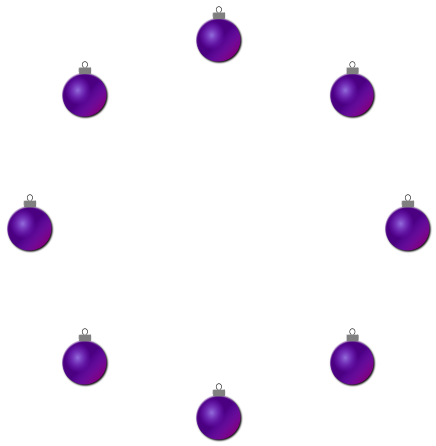

There are _____ baubles in the group below.

2.

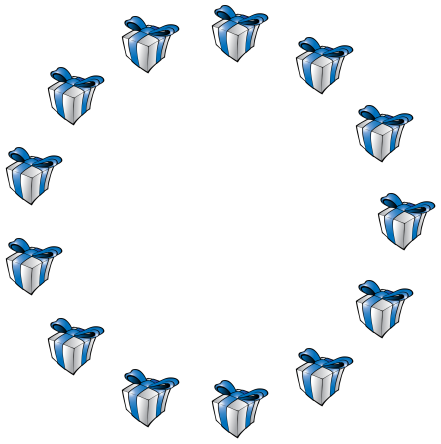

There are _____ presents in the group below.

3.

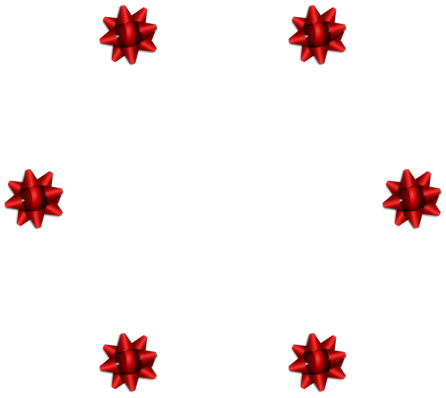

There are _____ bows in the group below.

4.

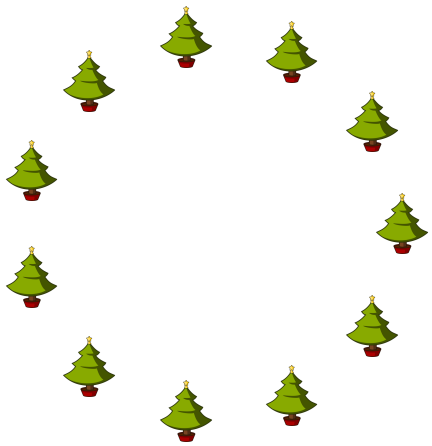

There are _____ Christmas trees in the group below.

Counting Christmas Objects (G) Answers

Name: _____ Date: _____

Count how many objects there are in each group.

1.

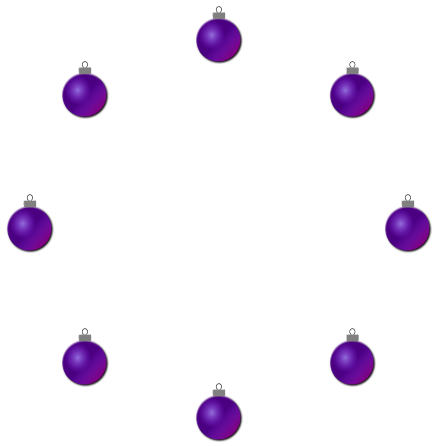

There are __8__ baubles in the group below.

2.

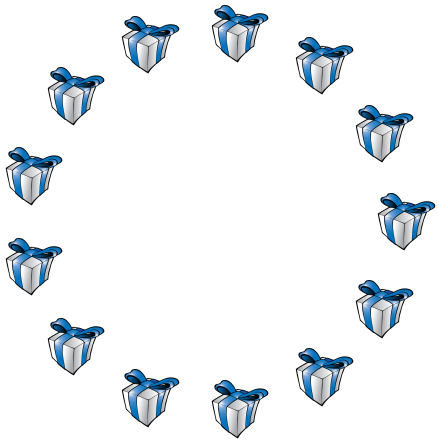

There are __13__ presents in the group below.

3.

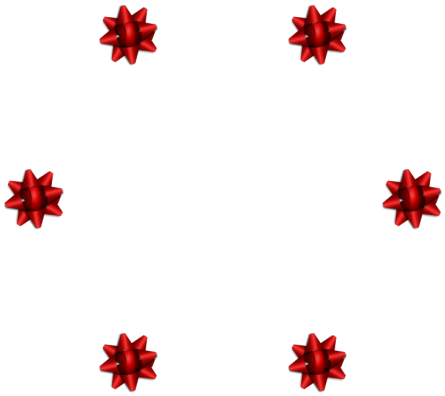

There are __6__ bows in the group below.

4.

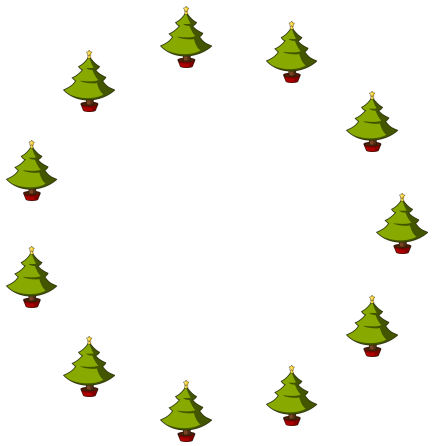

There are __11__ Christmas trees in the group below.

Counting Christmas Objects (H)

Name: _____ Date: _____

Count how many objects there are in each group.

1.

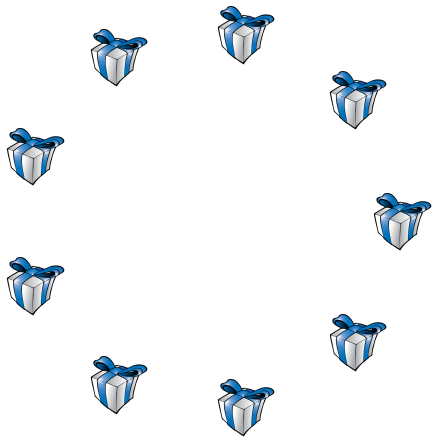

There are _____ presents in the group below.

2.

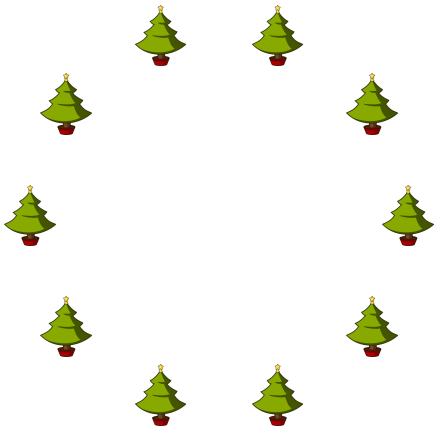

There are _____ Christmas trees in the group below.

3.

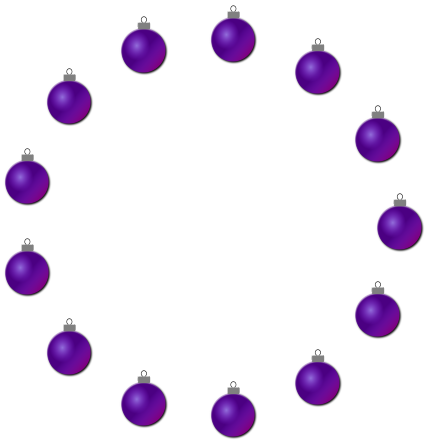

There are _____ baubles in the group below.

4.

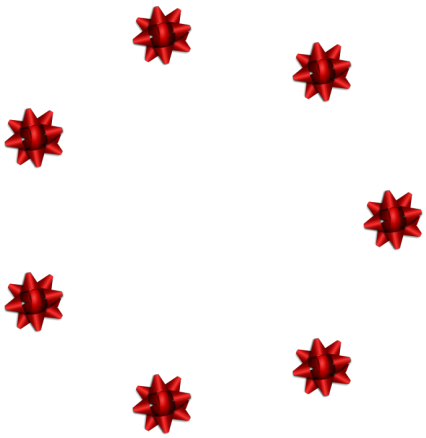

There are _____ bows in the group below.

Counting Christmas Objects (H) Answers

Name: _____ Date: _____

Count how many objects there are in each group.

1.

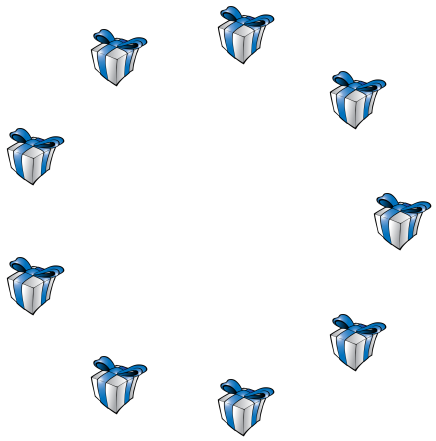

There are __9__ presents in the group below.

2.

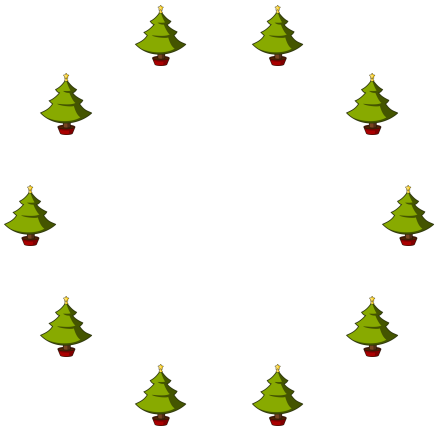

There are __10__ Christmas trees in the group below.

3.

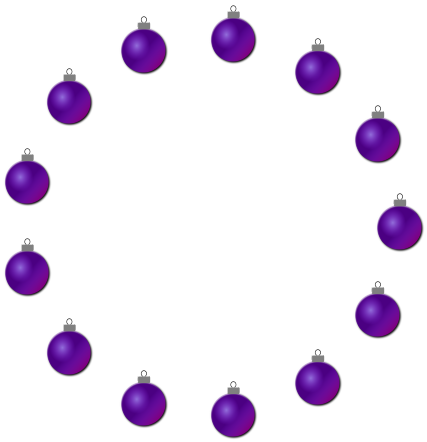

There are __13__ baubles in the group below.

4.

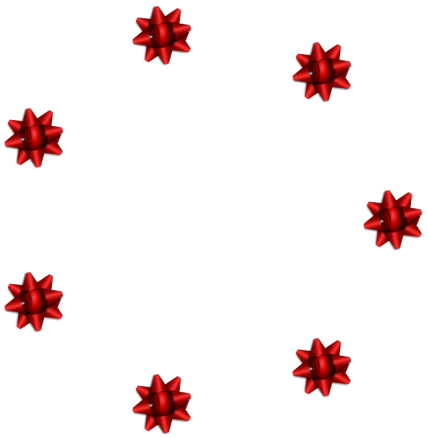

There are __7__ bows in the group below.

Counting Christmas Objects (I)

Name: _____ Date: _____

Count how many objects there are in each group.

1.

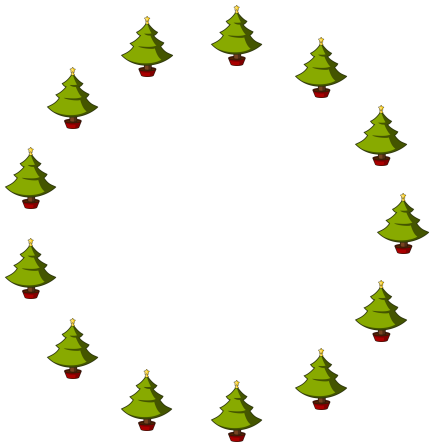

There are _____ Christmas trees in the group below.

2.

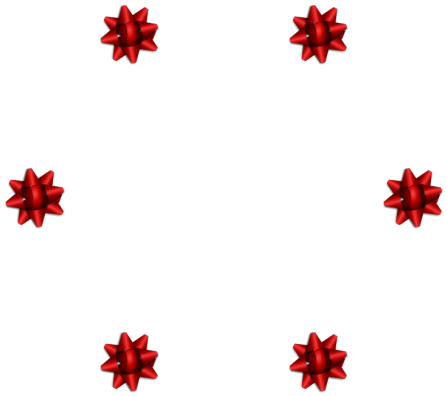

There are _____ bows in the group below.

3.

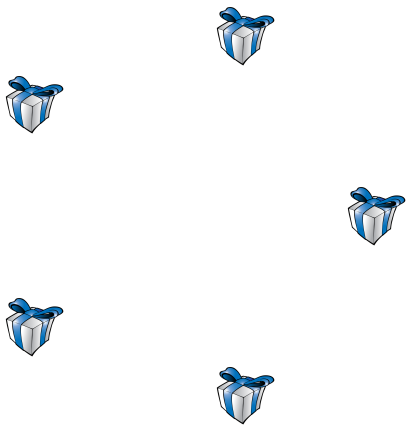

There are _____ presents in the group below.

4.

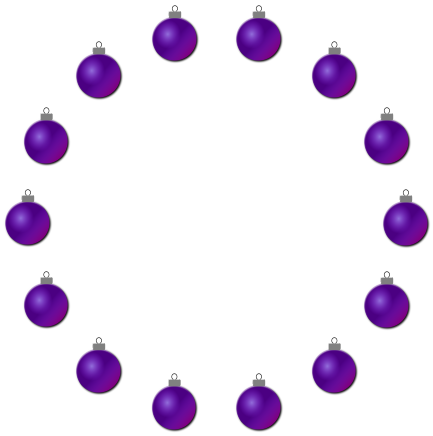

There are _____ baubles in the group below.

Counting Christmas Objects (I) Answers

Name: _____ Date: _____

Count how many objects there are in each group.

1.

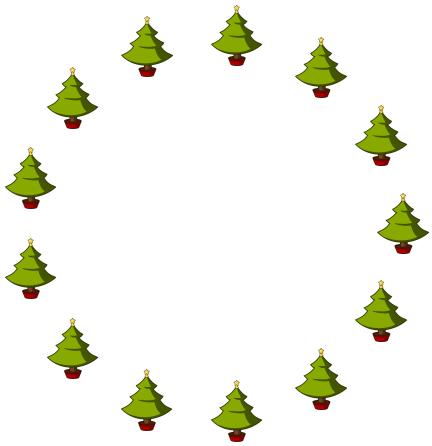

There are 13 Christmas trees in the group below.

2.

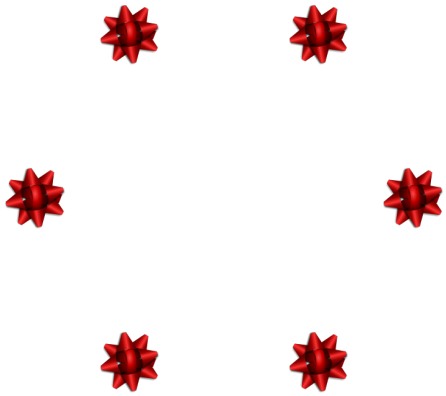

There are 6 bows in the group below.

3.

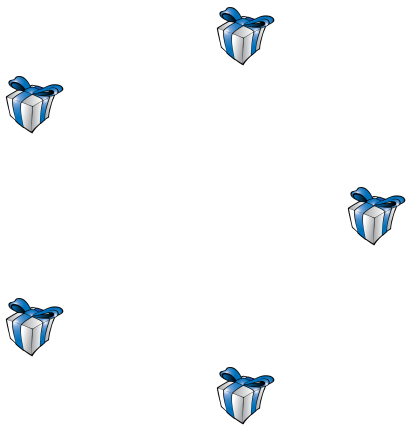

There are 5 presents in the group below.

4.

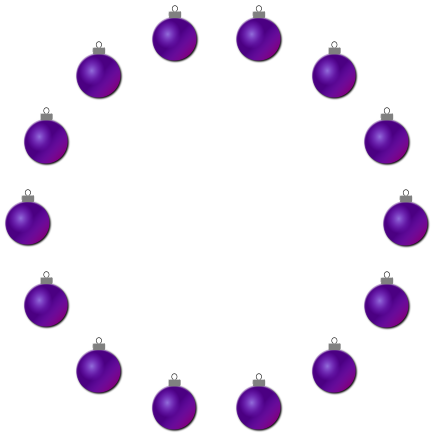

There are 14 baubles in the group below.

Counting Christmas Objects (J)

Name: _____ Date: _____

Count how many objects there are in each group.

1.

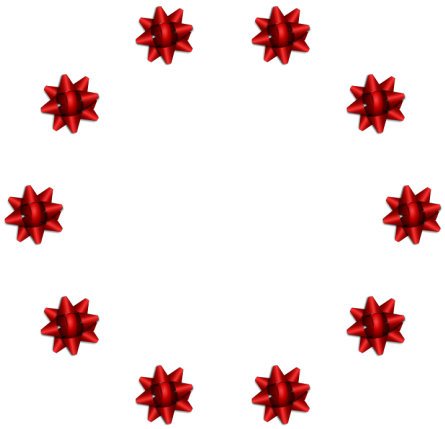

There are _____ bows in the group below.

2.

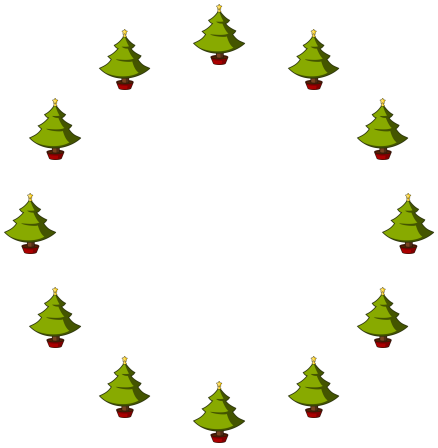

There are _____ Christmas trees in the group below.

3.

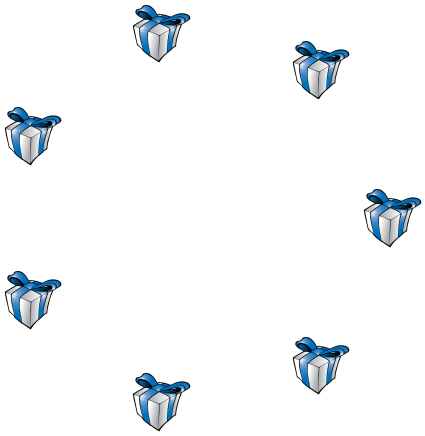

There are _____ presents in the group below.

4.

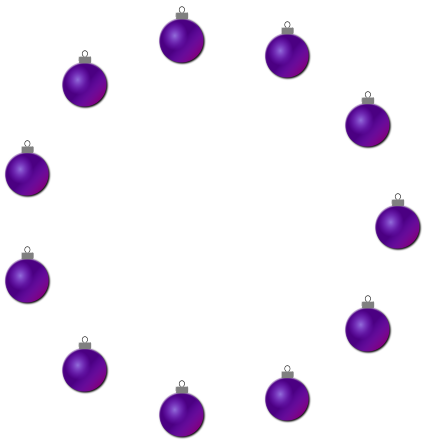

There are _____ baubles in the group below.

Counting Christmas Objects (J) Answers

Name: _____ Date: _____

Count how many objects there are in each group.

1.

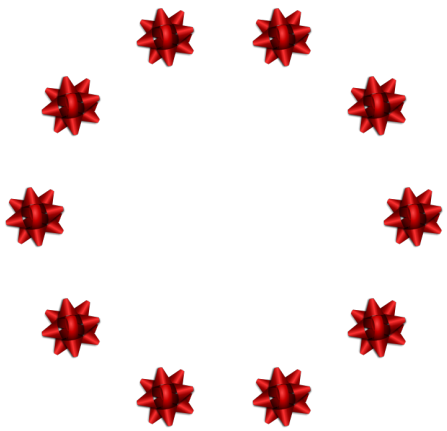

There are 10 bows in the group below.

2.

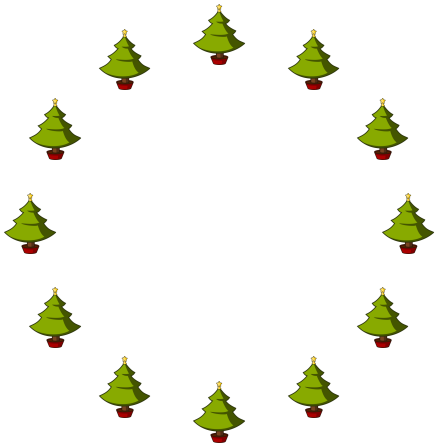

There are 12 Christmas trees in the group below.

3.

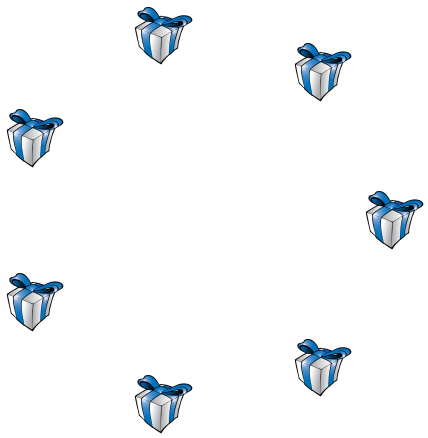

There are 7 presents in the group below.

4.

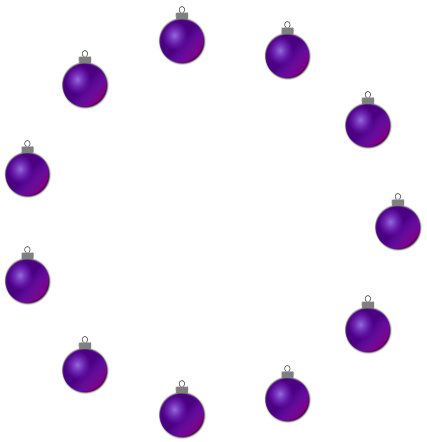

There are 11 baubles in the group below.