Counting Christmas Objects (E)

Name: _____ Date: _____

Count how many objects there are in each group.

1.

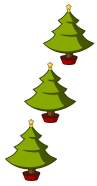

There are _____ Christmas trees in the group below.

2.

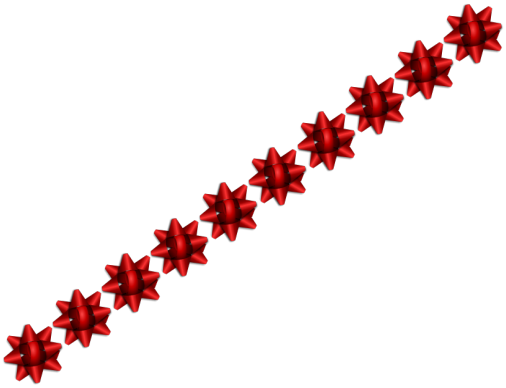

There are _____ bows in the group below.

3.

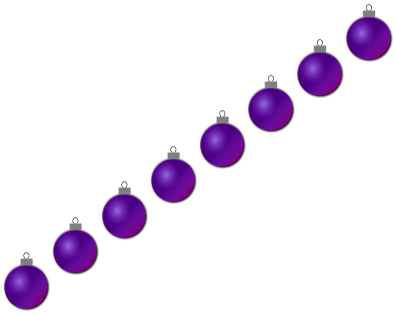

There are _____ baubles in the group below.

4.

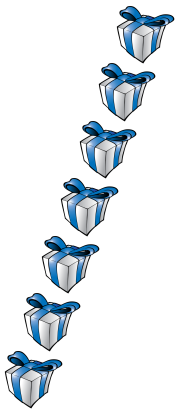

There are _____ presents in the group below.

Counting Christmas Objects (E) Answers

Name: _____ Date: _____

Count how many objects there are in each group.

1.

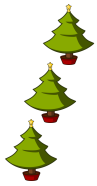

There are 3 Christmas trees in the group below.

2.

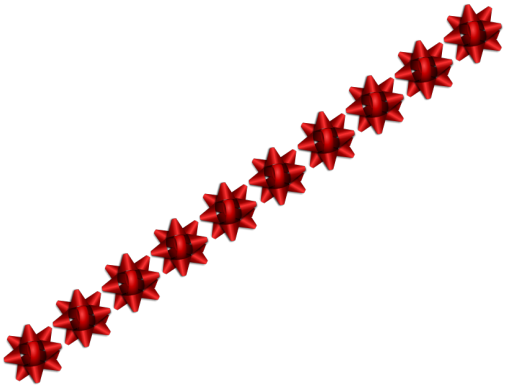

There are 10 bows in the group below.

3.

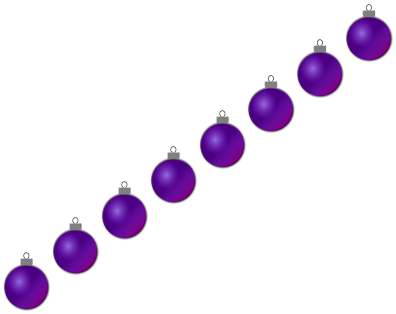

There are 8 baubles in the group below.

4.

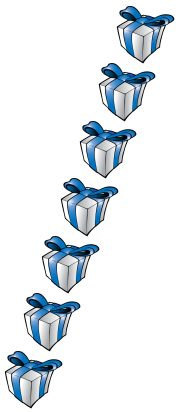

There are 7 presents in the group below.