Counting Christmas Objects (A)

Name: _____ Date: _____

Count how many objects there are in each group.

1.

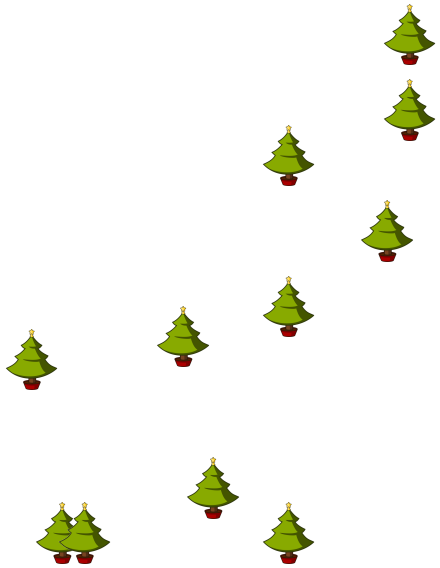

There are _____ Christmas trees in the group below.

2.

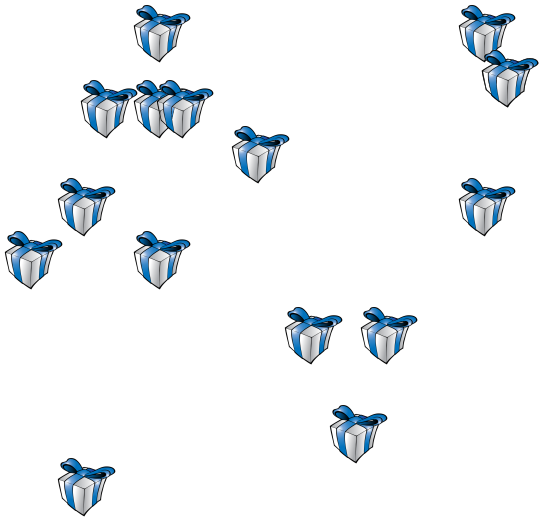

There are _____ presents in the group below.

3.

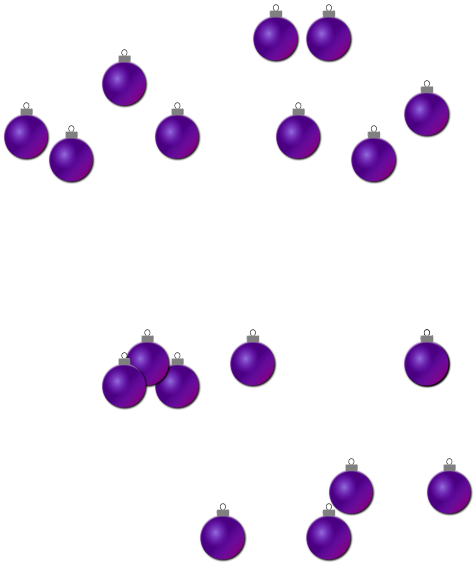

There are _____ baubles in the group below.

4.

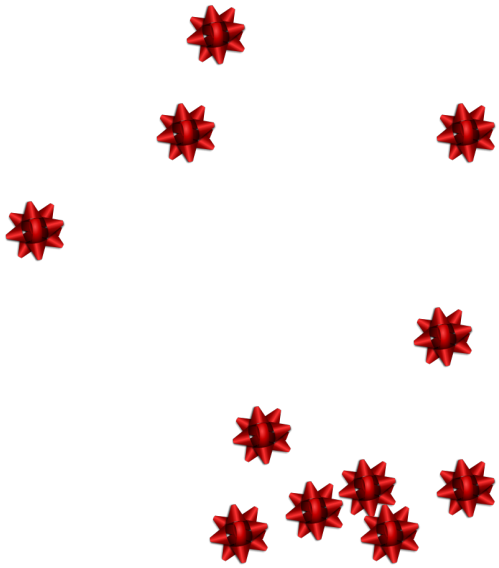

There are _____ bows in the group below.

Counting Christmas Objects (A) Answers

Name: _____ Date: _____

Count how many objects there are in each group.

1.

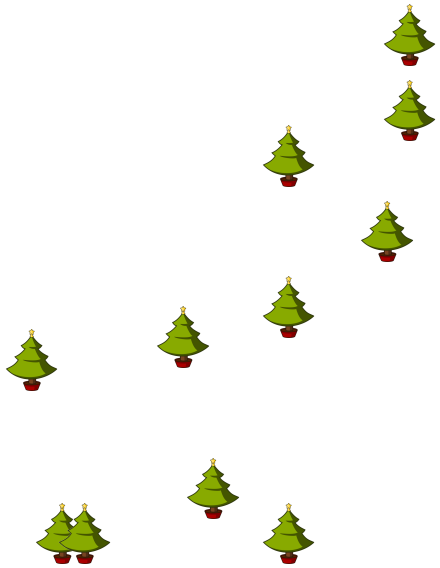

There are 11 Christmas trees in the group below.

2.

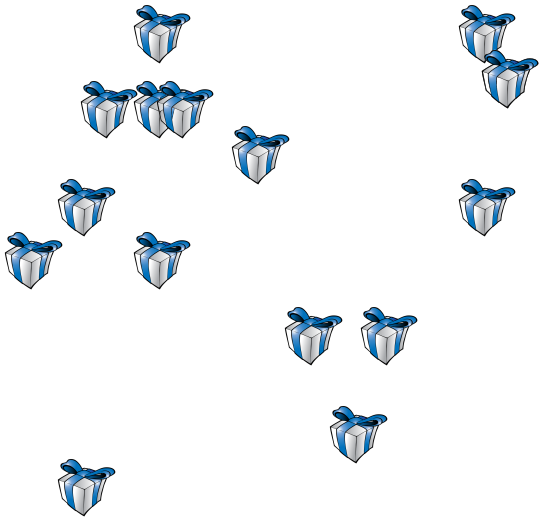

There are 15 presents in the group below.

3.

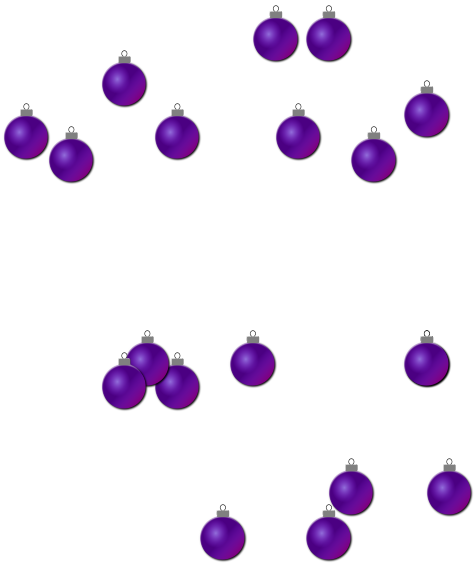

There are 18 baubles in the group below.

4.

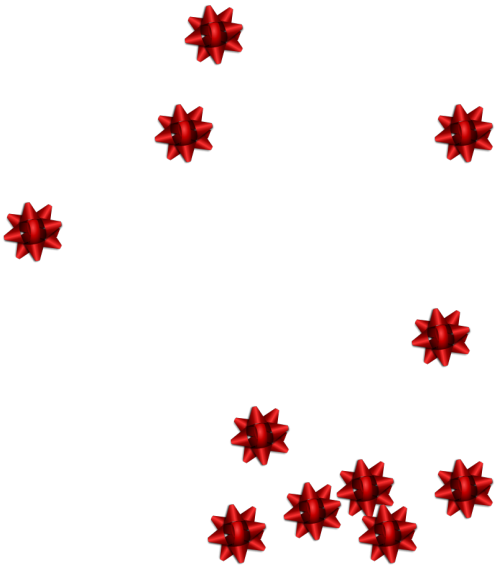

There are 11 bows in the group below.

Counting Christmas Objects (B)

Name: _____ Date: _____

Count how many objects there are in each group.

1.

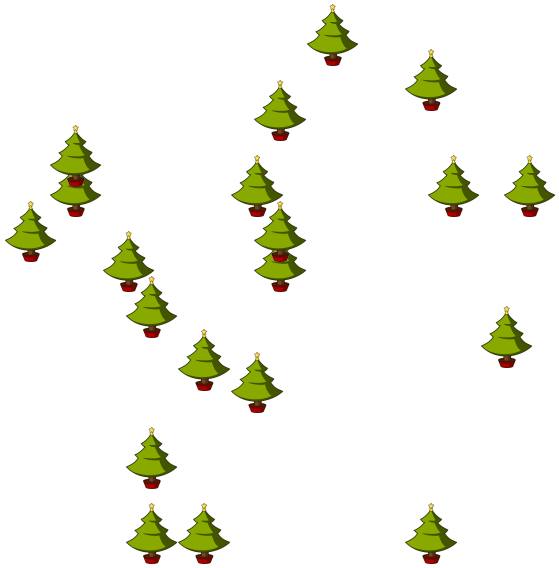

There are _____ Christmas trees in the group below.

2.

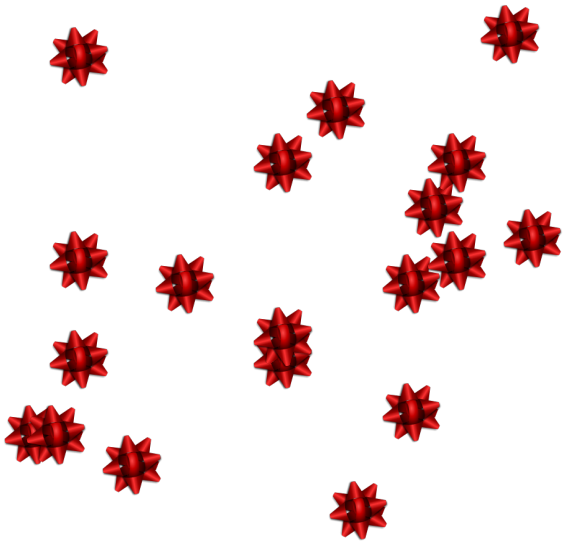

There are _____ bows in the group below.

3.

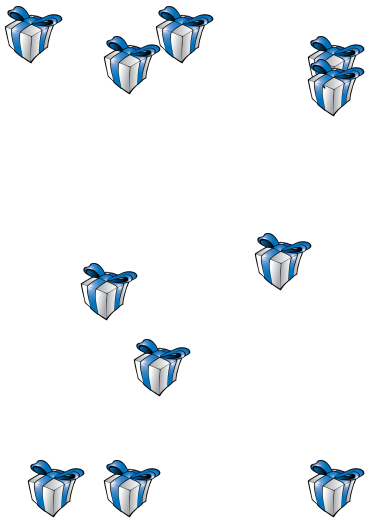

There are _____ presents in the group below.

4.

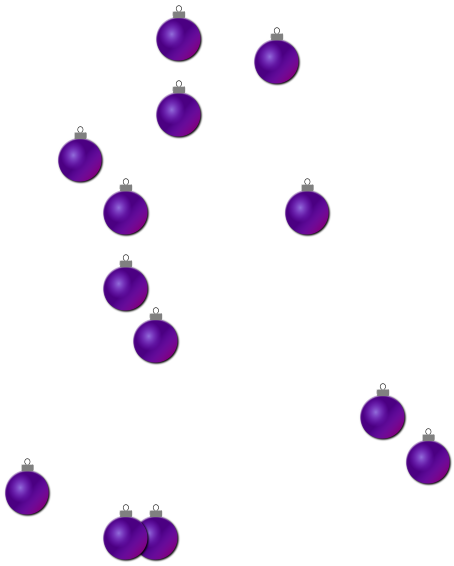

There are _____ baubles in the group below.

Counting Christmas Objects (B) Answers

Name: _____ Date: _____

Count how many objects there are in each group.

1.

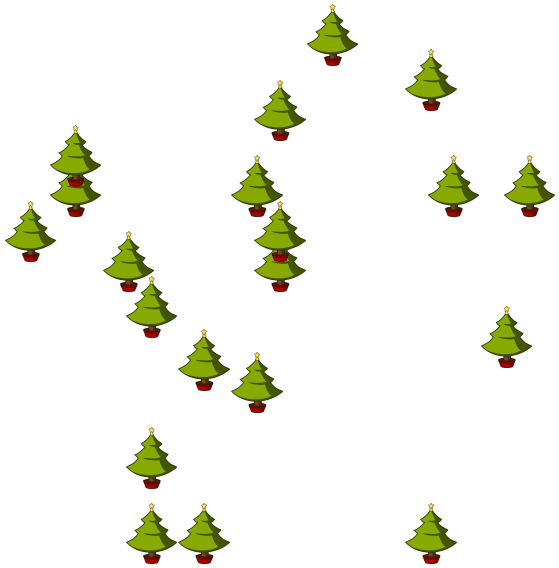

There are 20 Christmas trees in the group below.

2.

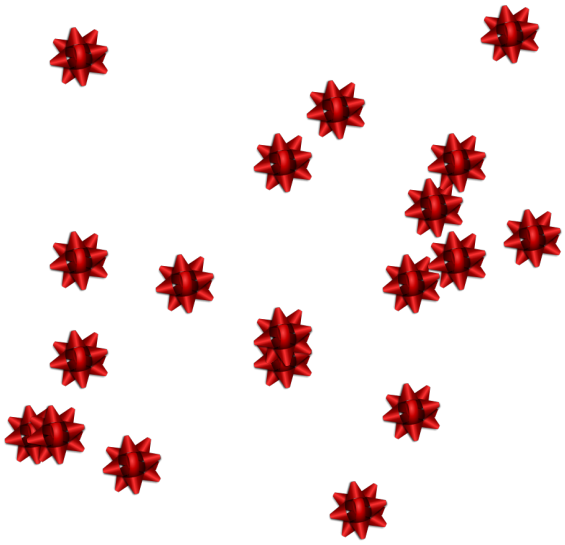

There are 19 bows in the group below.

3.

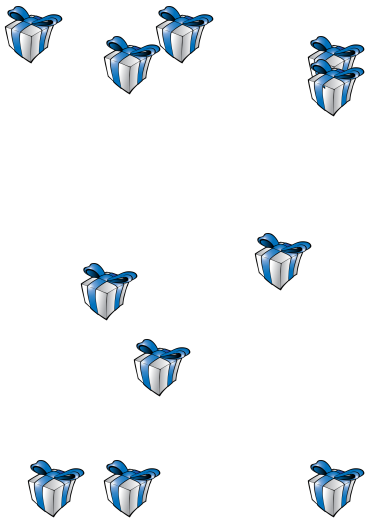

There are 11 presents in the group below.

4.

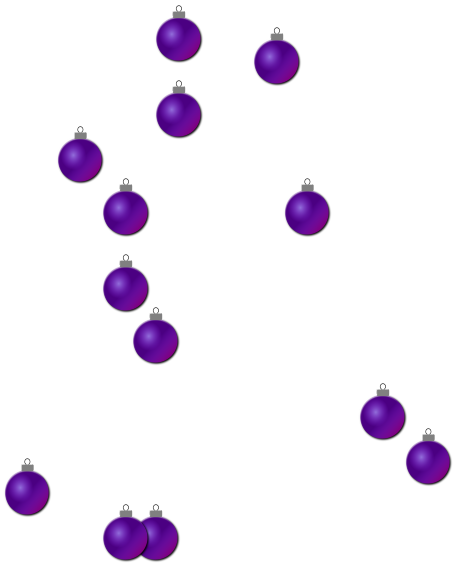

There are 13 baubles in the group below.

Counting Christmas Objects (C)

Name: _____ Date: _____

Count how many objects there are in each group.

1.

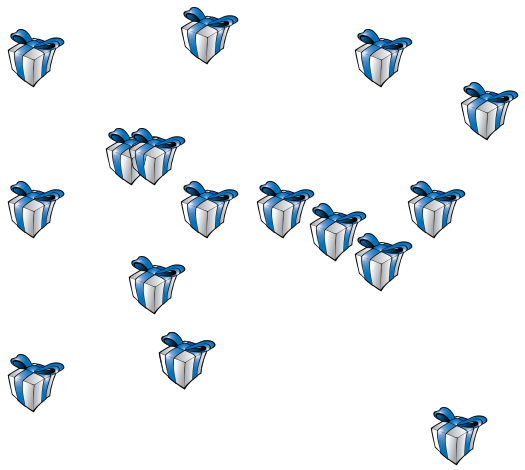

There are _____ presents in the group below.

2.

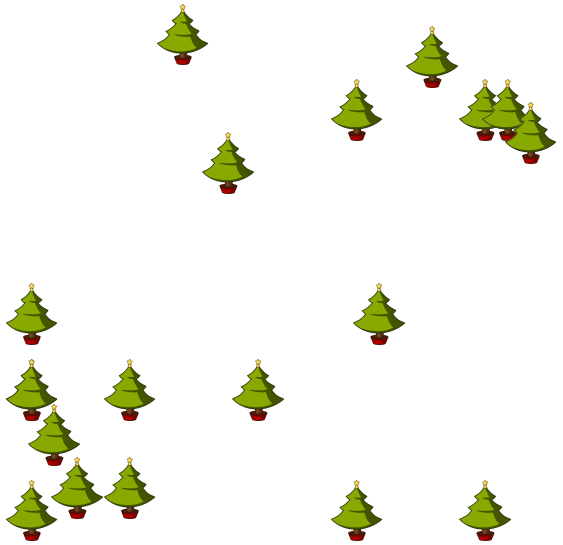

There are _____ Christmas trees in the group below.

3.

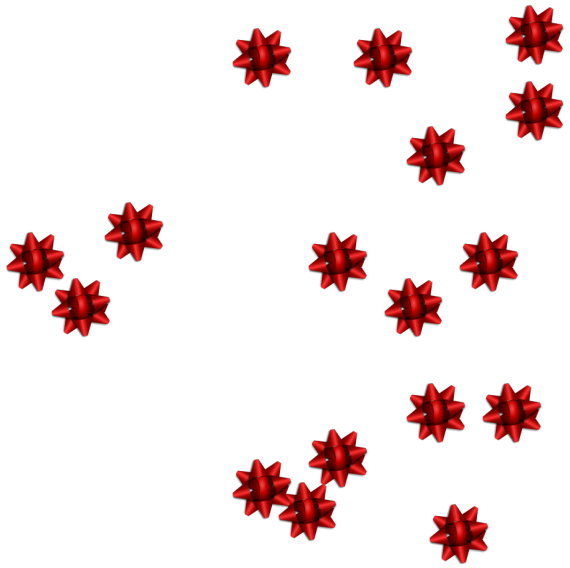

There are _____ bows in the group below.

4.

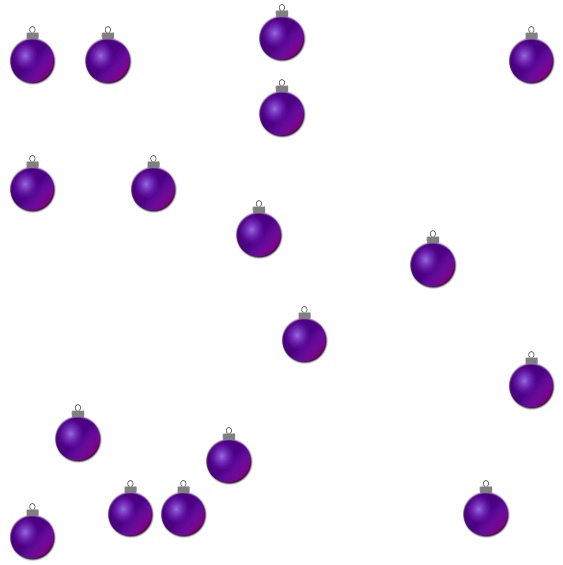

There are _____ baubles in the group below.

Counting Christmas Objects (C) Answers

Name: _____ Date: _____

Count how many objects there are in each group.

1.

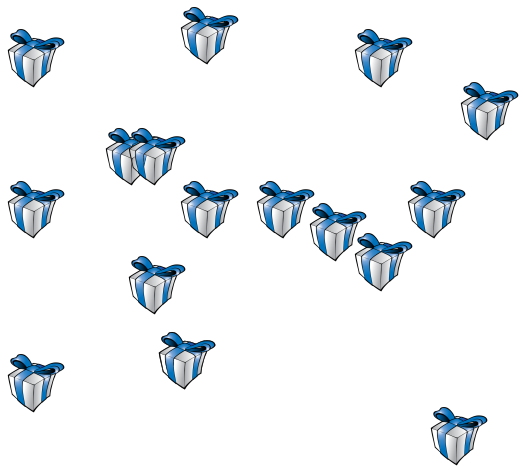

There are 17 presents in the group below.

2.

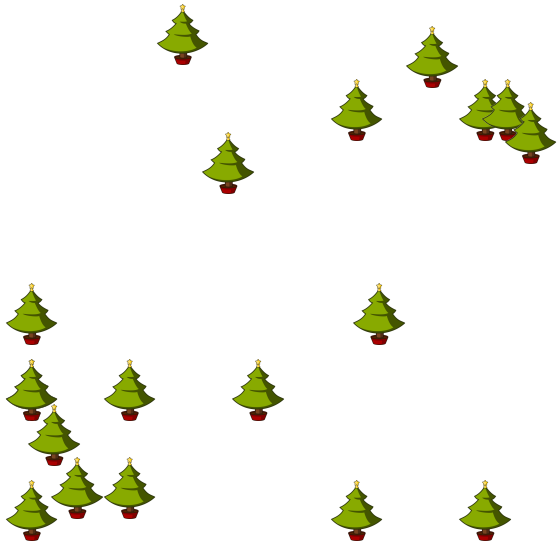

There are 18 Christmas trees in the group below.

3.

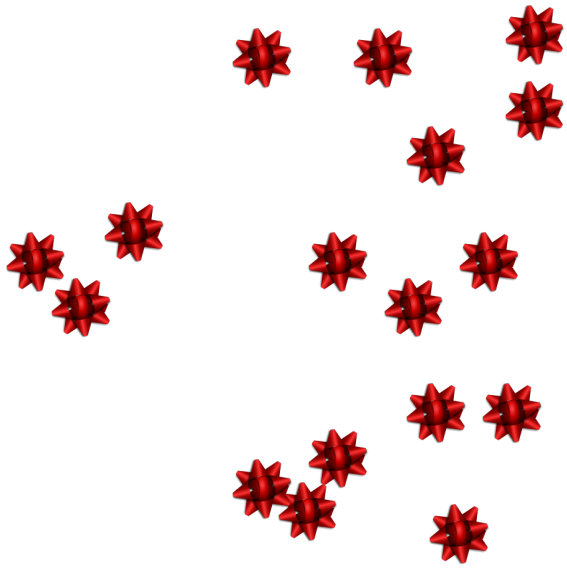

There are 17 bows in the group below.

4.

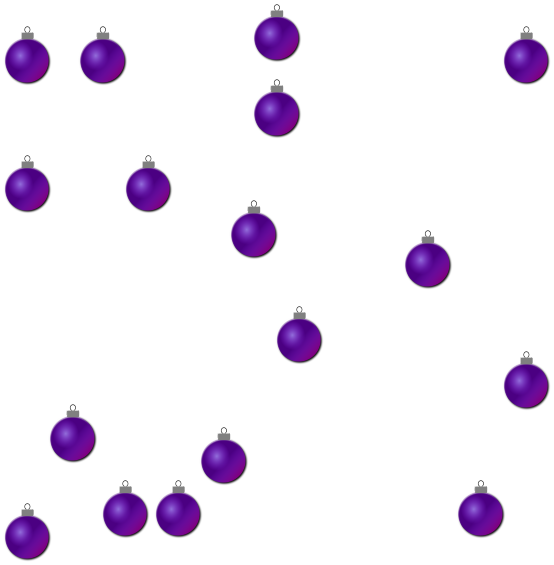

There are 17 baubles in the group below.

Counting Christmas Objects (D)

Name: _____ Date: _____

Count how many objects there are in each group.

1.

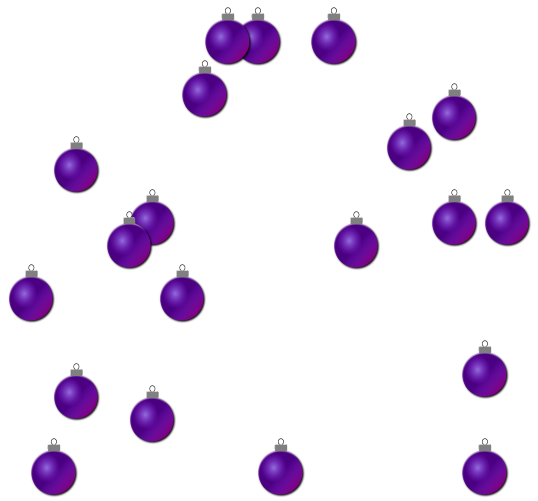

There are _____ baubles in the group below.

2.

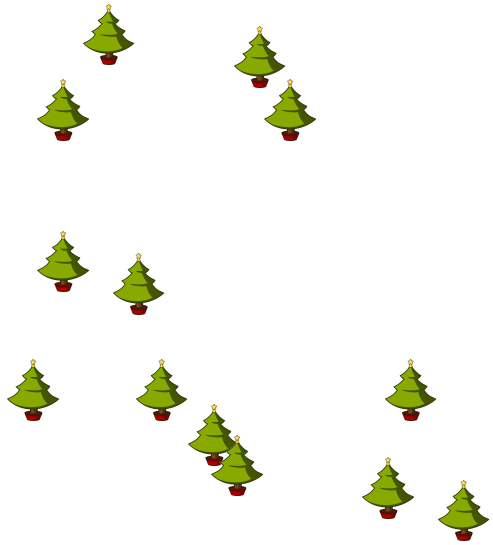

There are _____ Christmas trees in the group below.

3.

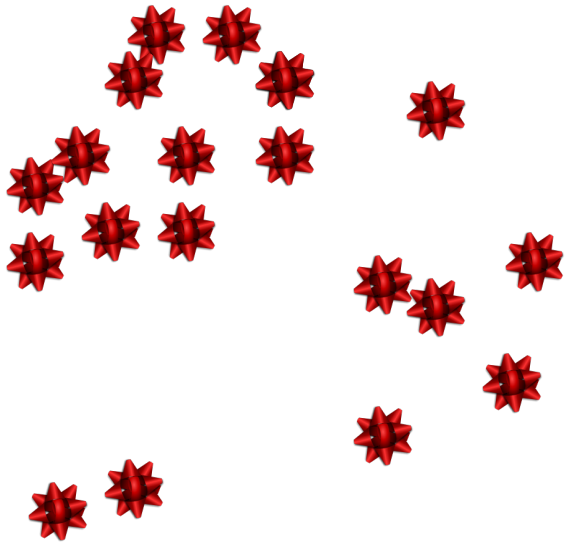

There are _____ bows in the group below.

4.

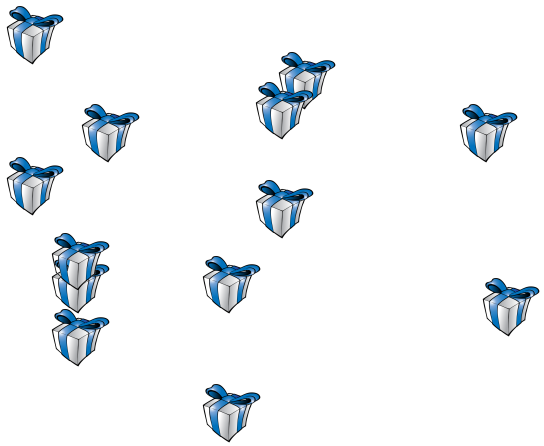

There are _____ presents in the group below.

Counting Christmas Objects (D) Answers

Name: _____ Date: _____

Count how many objects there are in each group.

1.

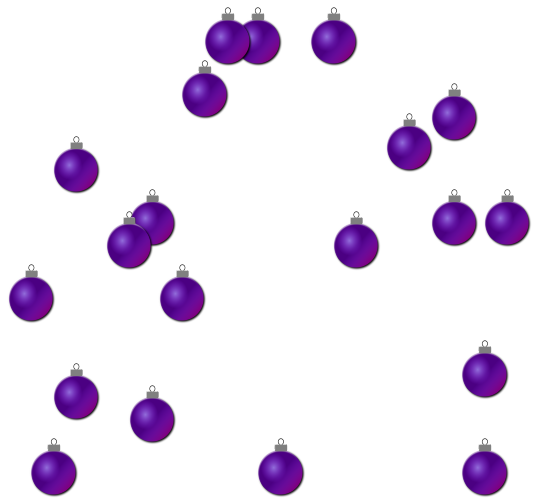

There are 20 baubles in the group below.

2.

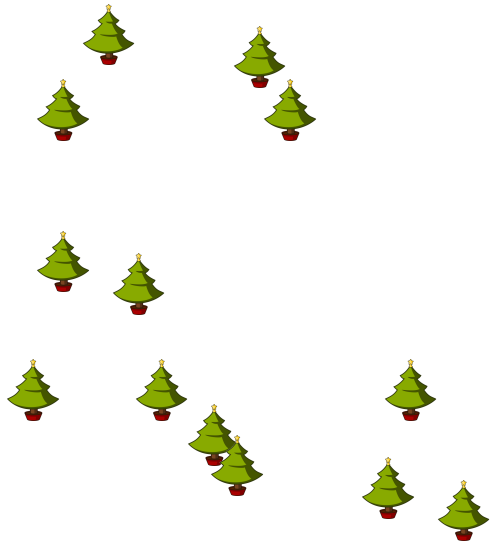

There are 13 Christmas trees in the group below.

3.

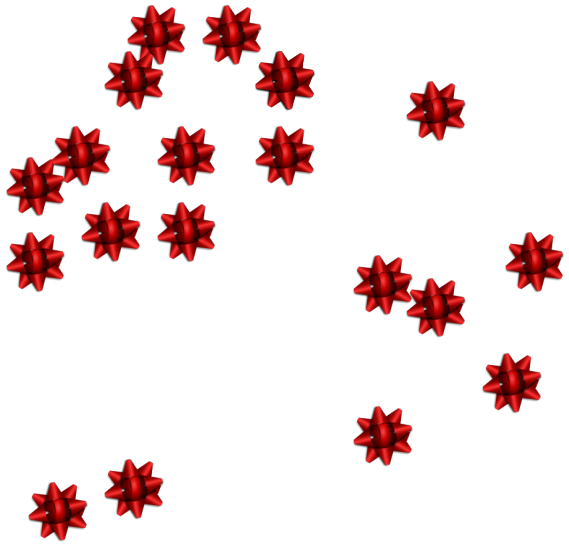

There are 19 bows in the group below.

4.

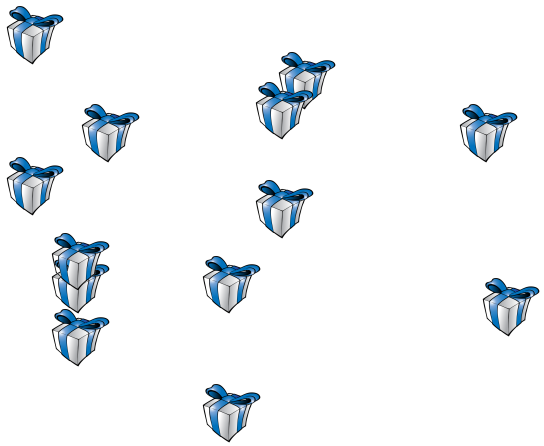

There are 13 presents in the group below.

Counting Christmas Objects (E)

Name: _____ Date: _____

Count how many objects there are in each group.

1.

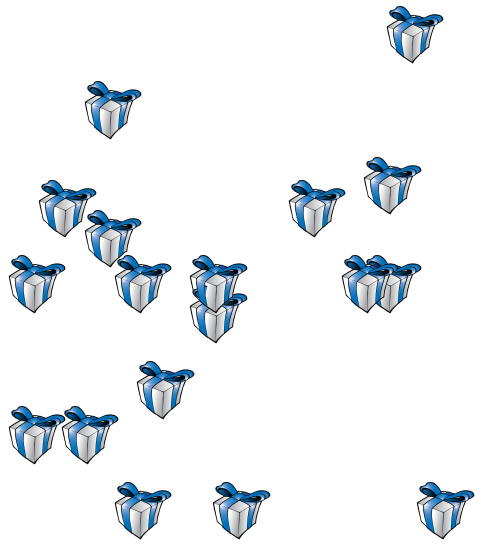

There are _____ presents in the group below.

2.

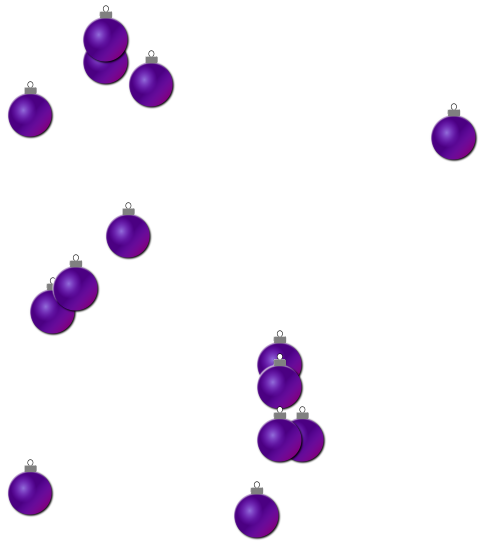

There are _____ baubles in the group below.

3.

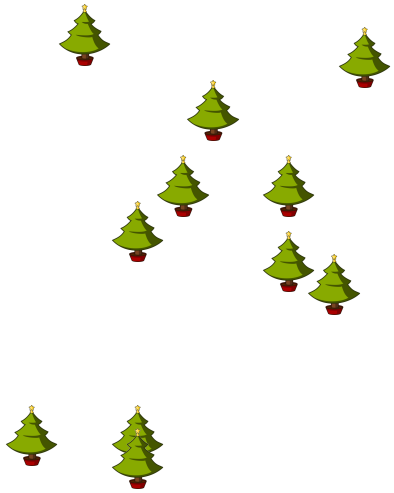

There are _____ Christmas trees in the group below.

4.

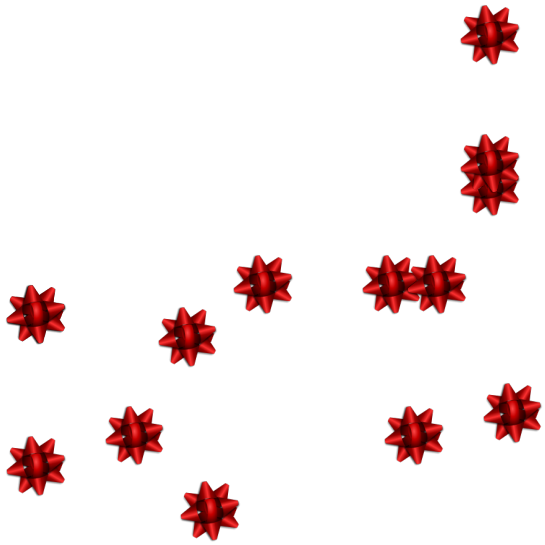

There are _____ bows in the group below.

Counting Christmas Objects (E) Answers

Name: _____ Date: _____

Count how many objects there are in each group.

1.

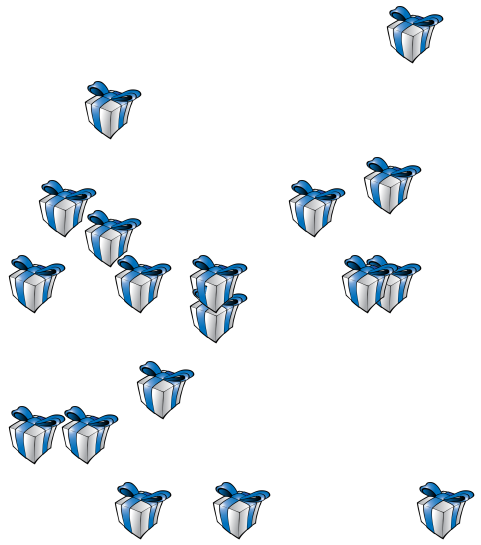

There are 18 presents in the group below.

2.

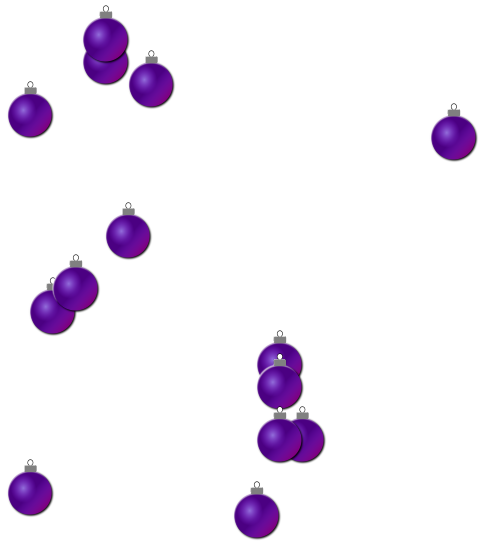

There are 14 baubles in the group below.

3.

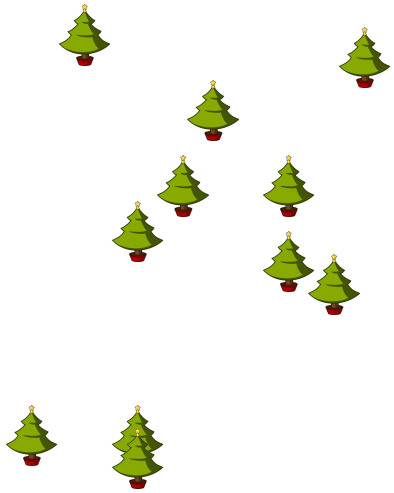

There are 11 Christmas trees in the group below.

4.

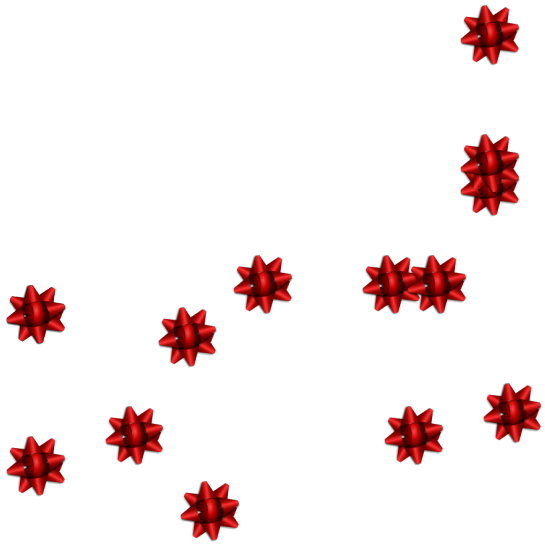

There are 13 bows in the group below.

Counting Christmas Objects (F)

Name: _____ Date: _____

Count how many objects there are in each group.

1.

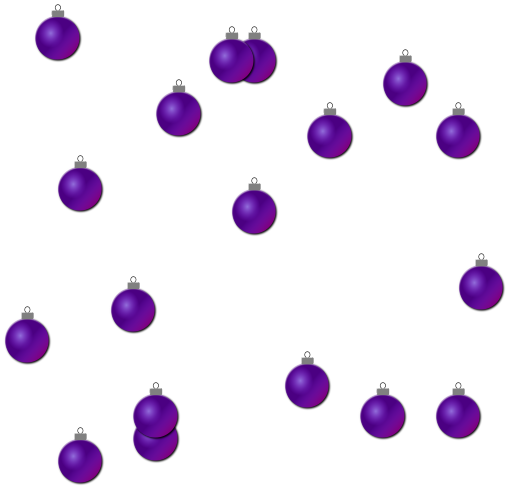

There are _____ baubles in the group below.

2.

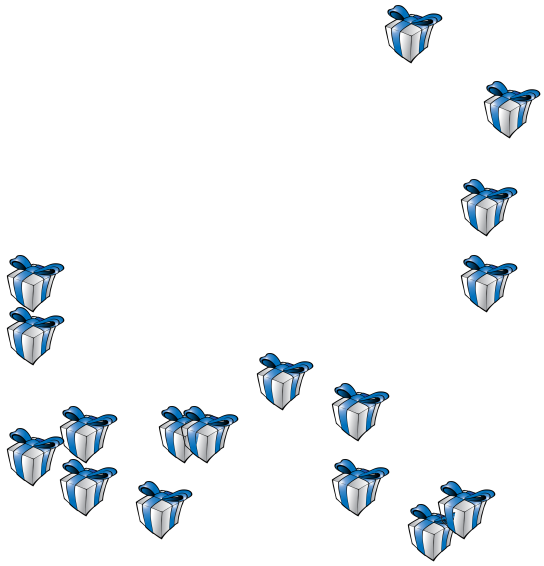

There are _____ presents in the group below.

3.

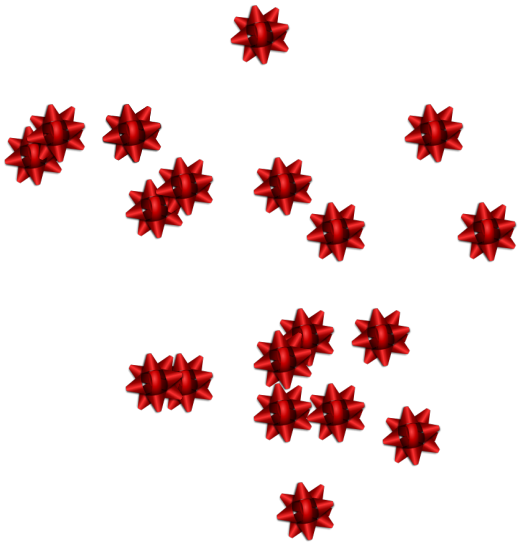

There are _____ bows in the group below.

4.

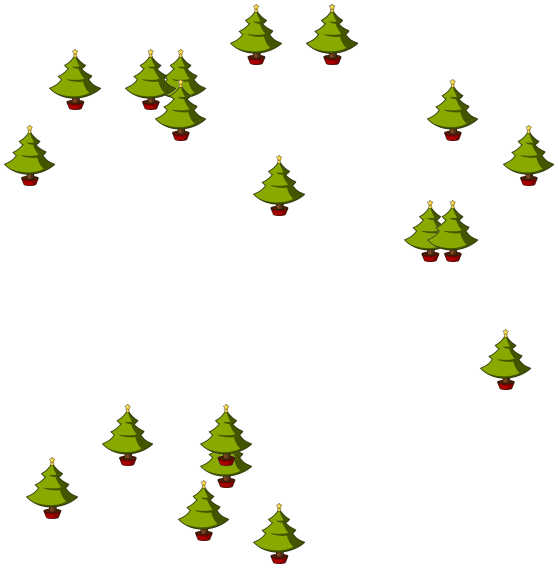

There are _____ Christmas trees in the group below.

Counting Christmas Objects (F) Answers

Name: _____ Date: _____

Count how many objects there are in each group.

1.

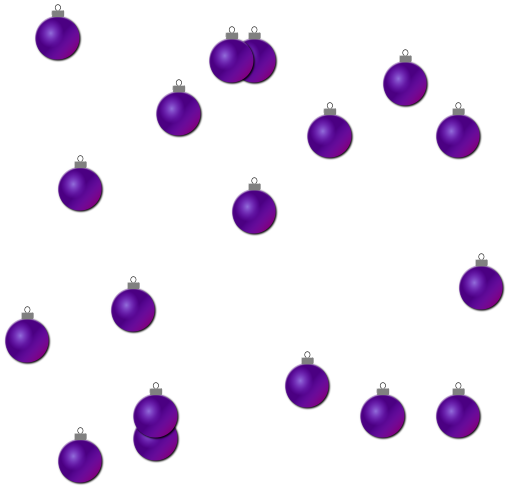

There are 18 baubles in the group below.

2.

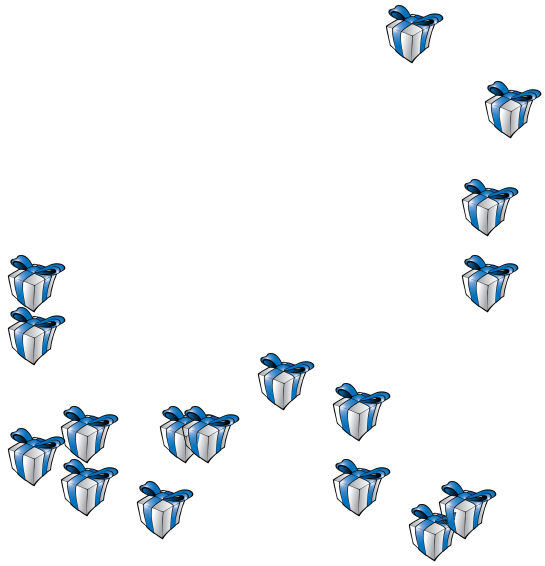

There are 17 presents in the group below.

3.

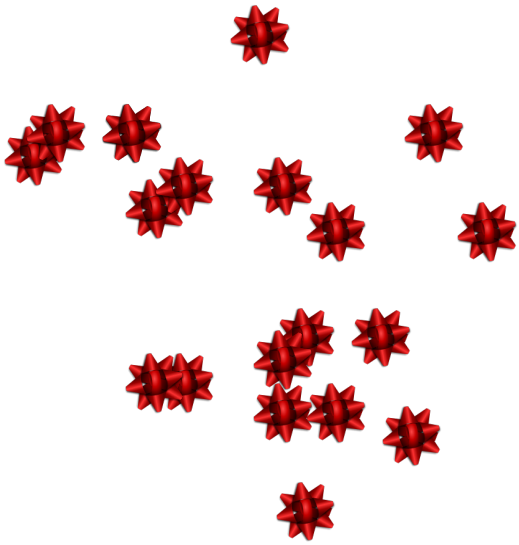

There are 19 bows in the group below.

4.

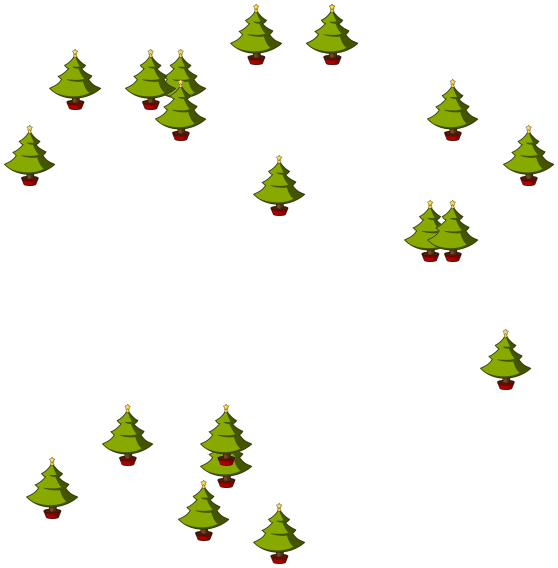

There are 19 Christmas trees in the group below.

Counting Christmas Objects (G)

Name: _____ Date: _____

Count how many objects there are in each group.

1.

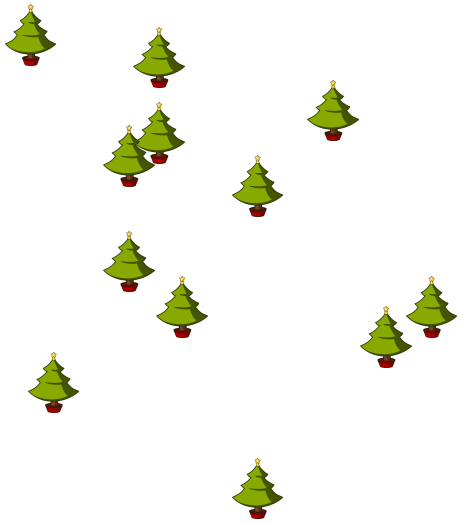

There are _____ Christmas trees in the group below.

2.

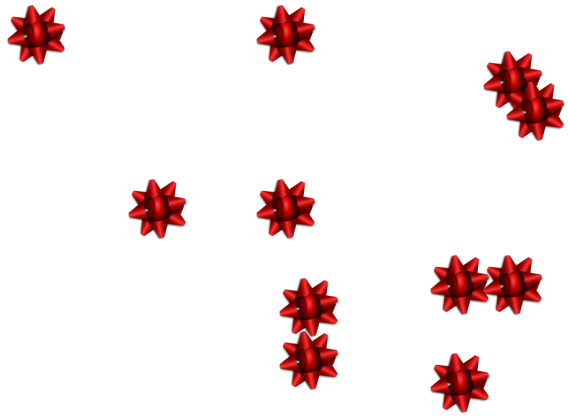

There are _____ bows in the group below.

3.

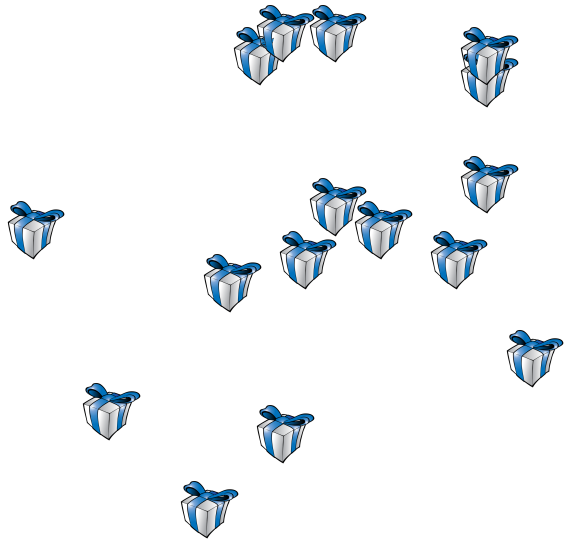

There are _____ presents in the group below.

4.

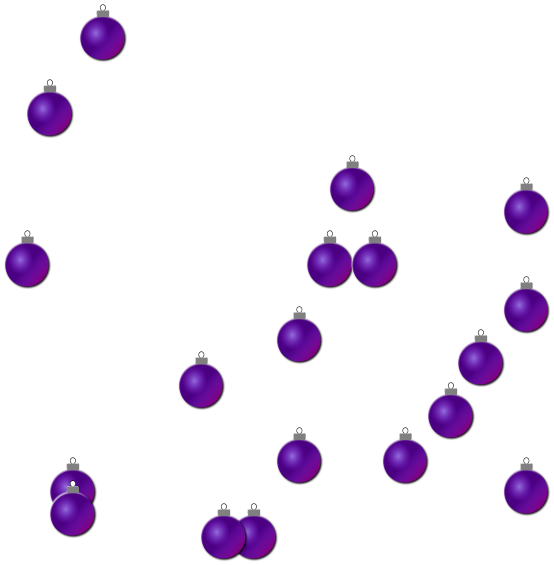

There are _____ baubles in the group below.

Counting Christmas Objects (G) Answers

Name: _____ Date: _____

Count how many objects there are in each group.

1.

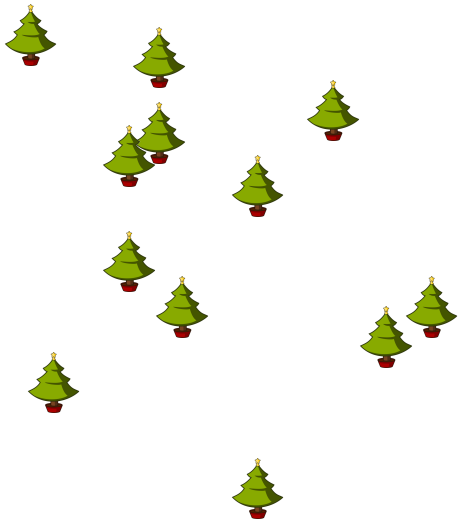

There are 12 Christmas trees in the group below.

2.

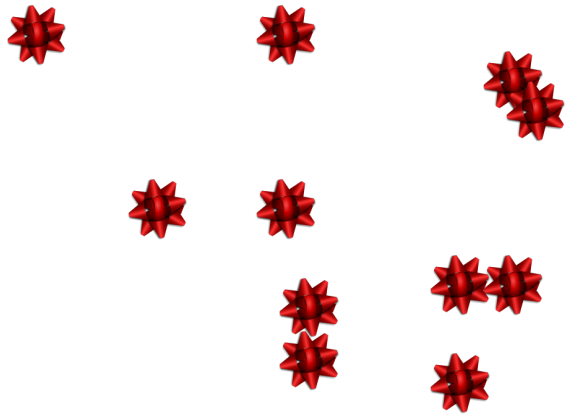

There are 11 bows in the group below.

3.

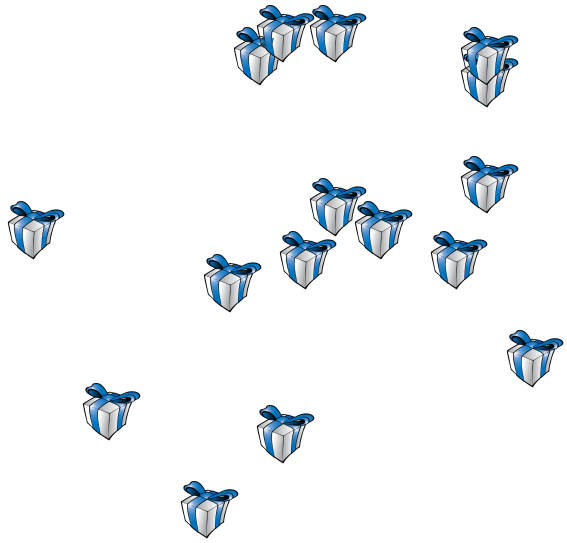

There are 16 presents in the group below.

4.

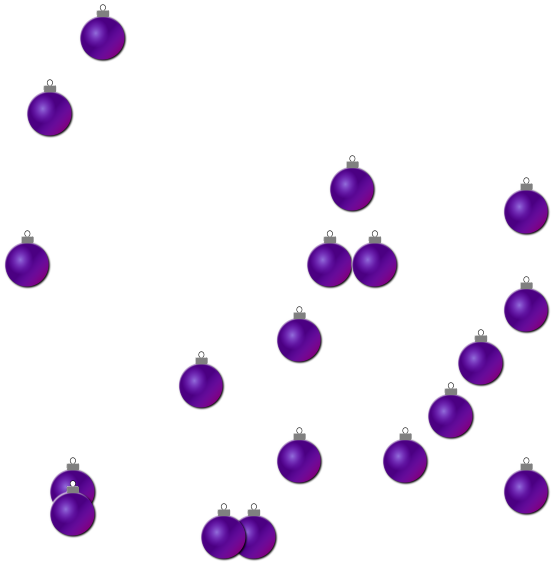

There are 19 baubles in the group below.

Counting Christmas Objects (H)

Name: _____ Date: _____

Count how many objects there are in each group.

1.

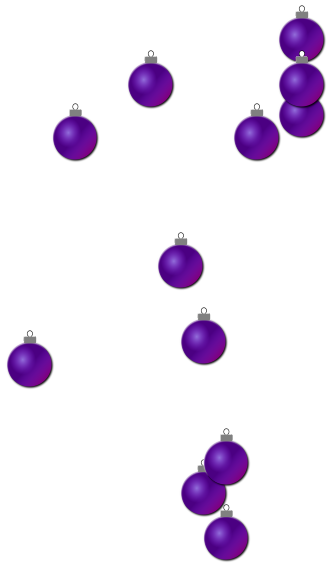

There are _____ baubles in the group below.

2.

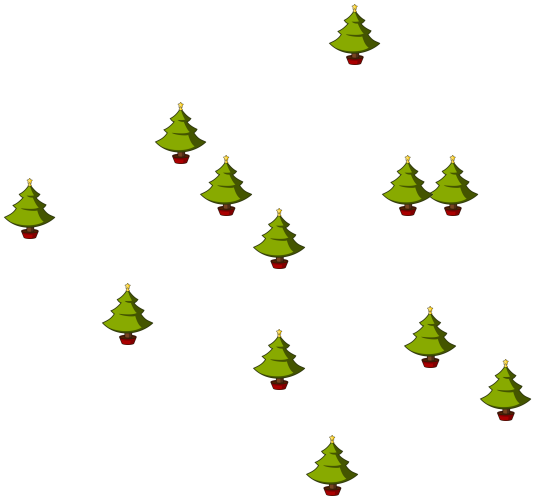

There are _____ Christmas trees in the group below.

3.

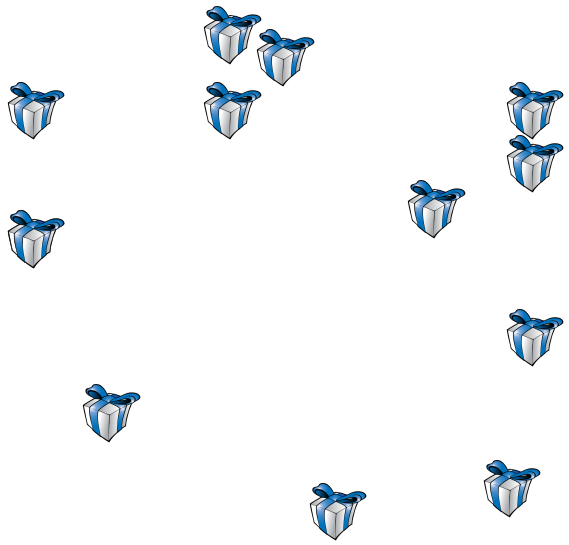

There are _____ presents in the group below.

4.

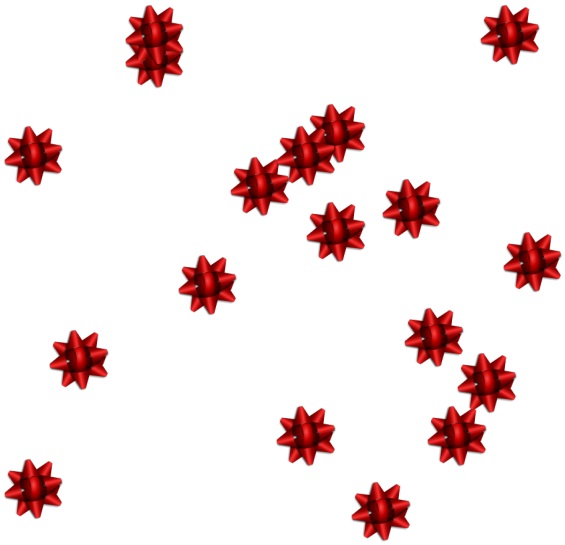

There are _____ bows in the group below.

Counting Christmas Objects (H) Answers

Name: _____ Date: _____

Count how many objects there are in each group.

1.

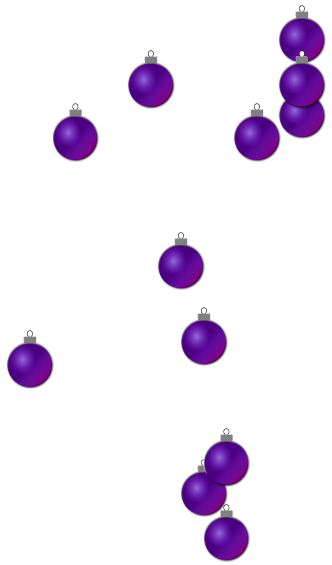

There are 12 baubles in the group below.

2.

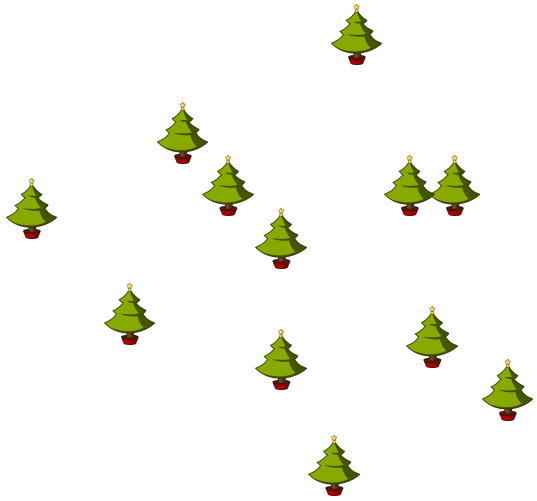

There are 12 Christmas trees in the group below.

3.

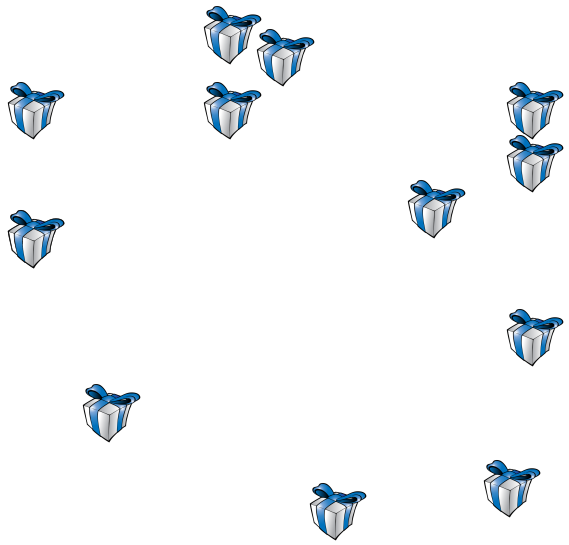

There are 12 presents in the group below.

4.

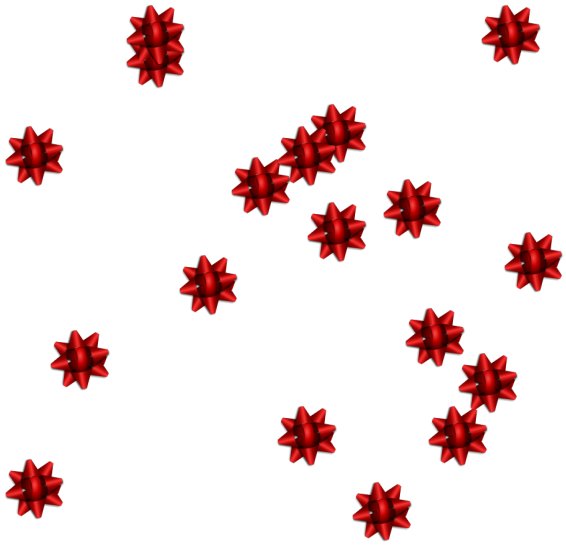

There are 18 bows in the group below.

Counting Christmas Objects (I)

Name: _____ Date: _____

Count how many objects there are in each group.

1.

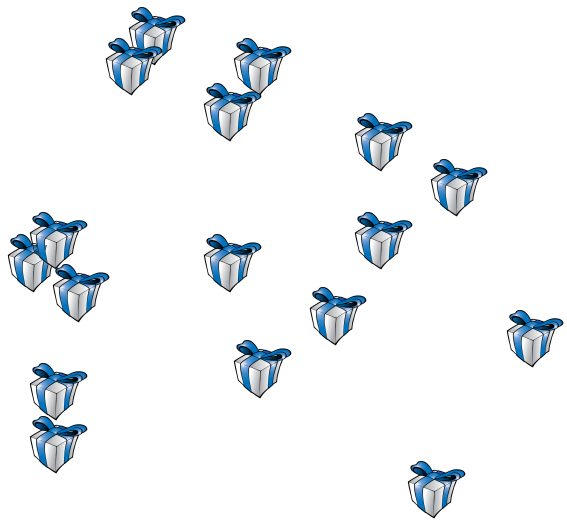

There are _____ presents in the group below.

2.

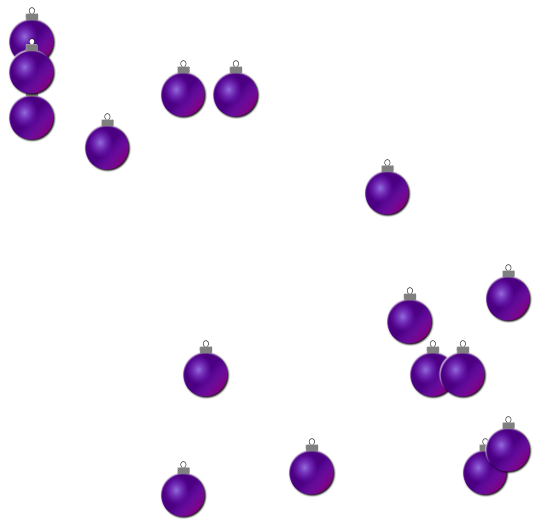

There are _____ baubles in the group below.

3.

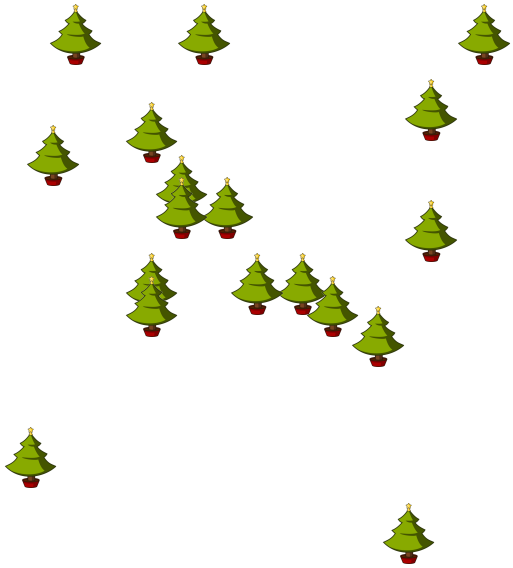

There are _____ Christmas trees in the group below.

4.

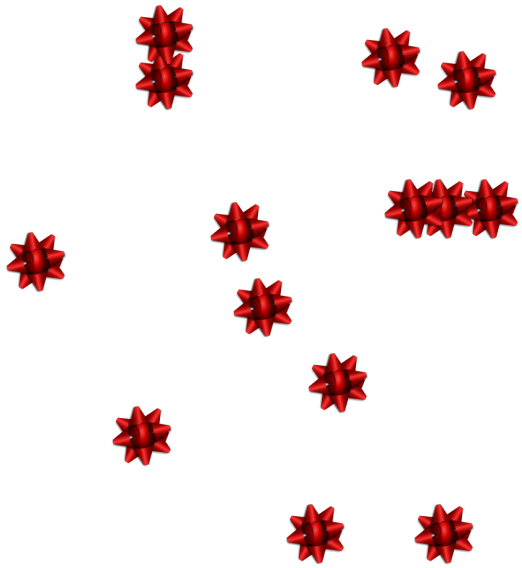

There are _____ bows in the group below.

Counting Christmas Objects (I) Answers

Name: _____ Date: _____

Count how many objects there are in each group.

1.

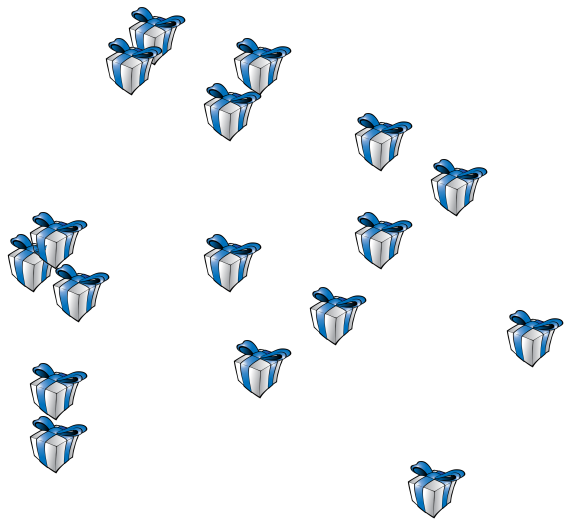

There are 17 presents in the group below.

2.

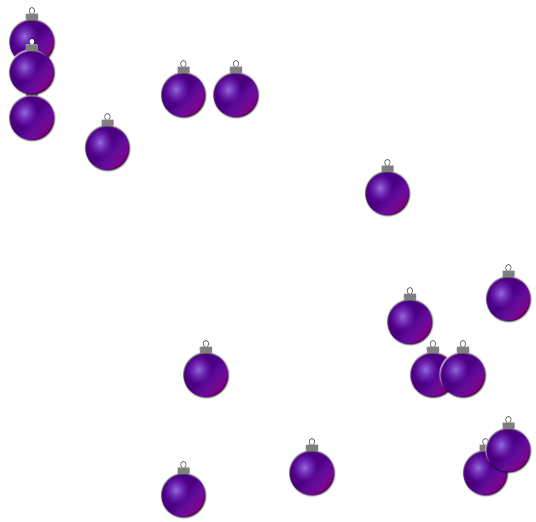

There are 16 baubles in the group below.

3.

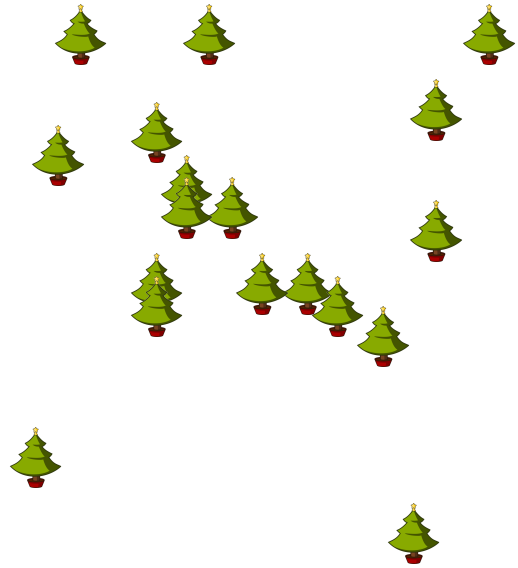

There are 18 Christmas trees in the group below.

4.

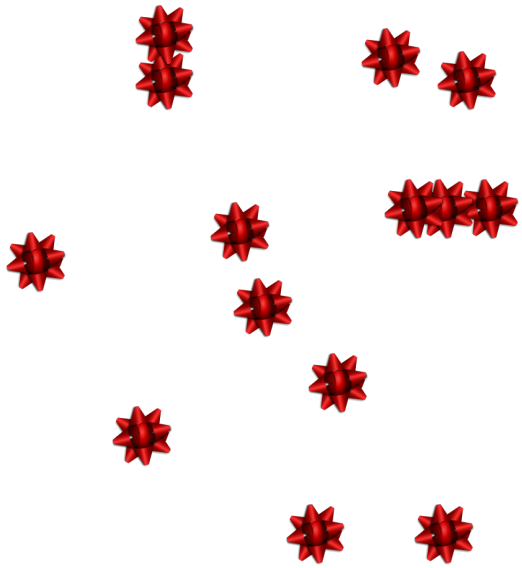

There are 14 bows in the group below.

Counting Christmas Objects (J)

Name: _____ Date: _____

Count how many objects there are in each group.

1.

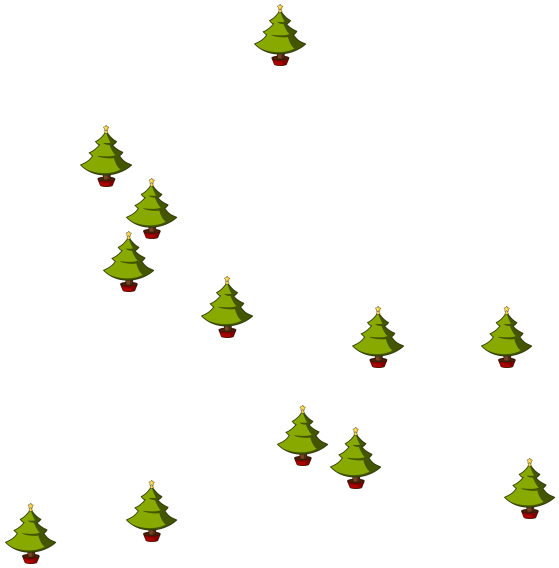

There are _____ Christmas trees in the group below.

2.

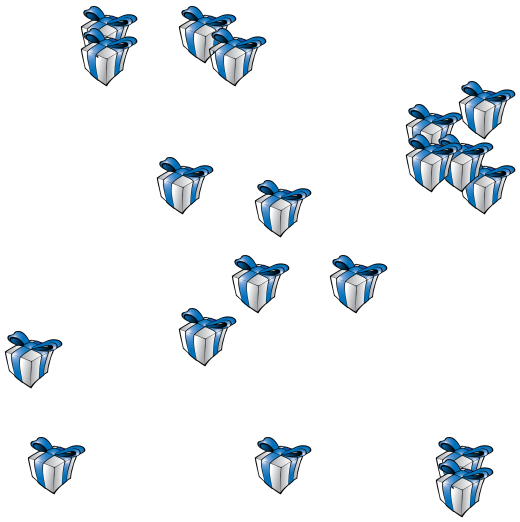

There are _____ presents in the group below.

3.

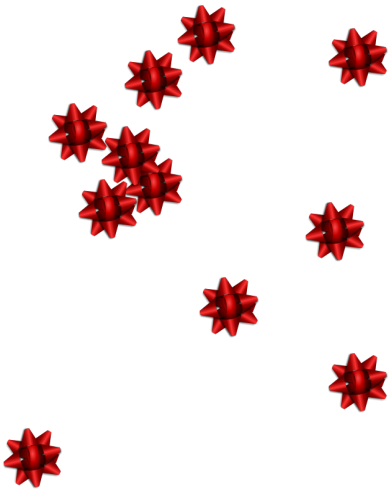

There are _____ bows in the group below.

4.

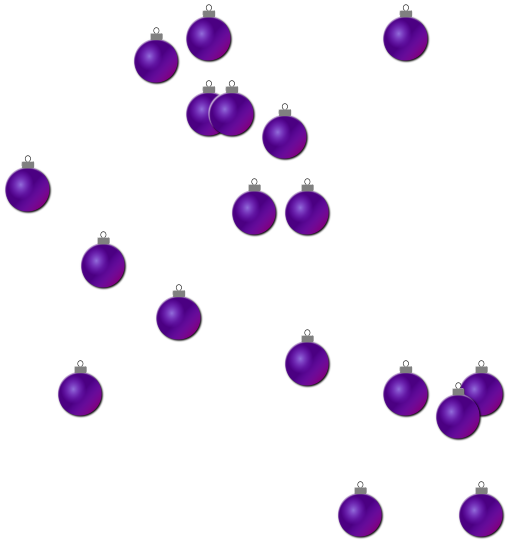

There are _____ baubles in the group below.

Counting Christmas Objects (J) Answers

Name: _____ Date: _____

Count how many objects there are in each group.

1.

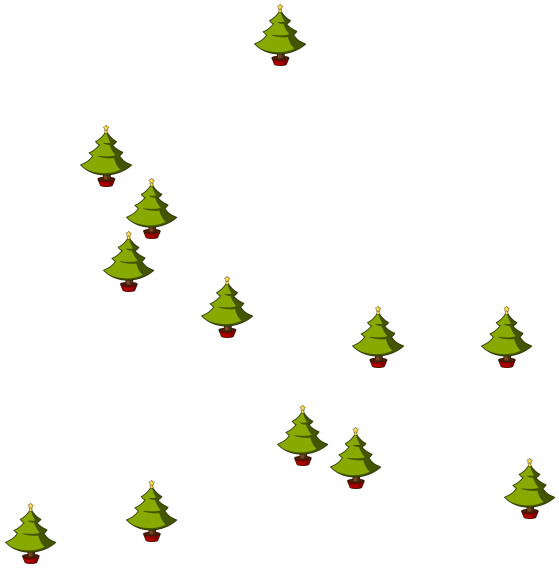

There are 12 Christmas trees in the group below.

2.

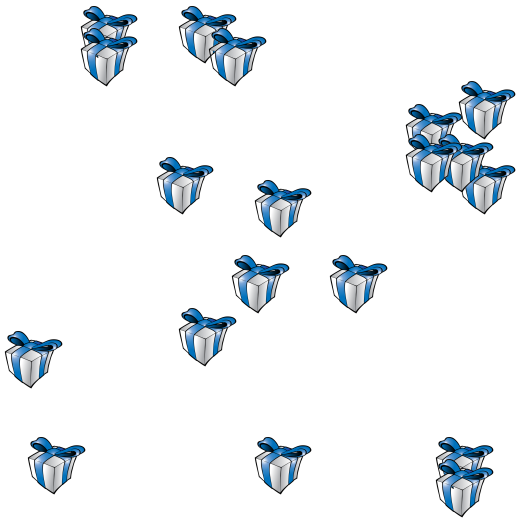

There are 19 presents in the group below.

3.

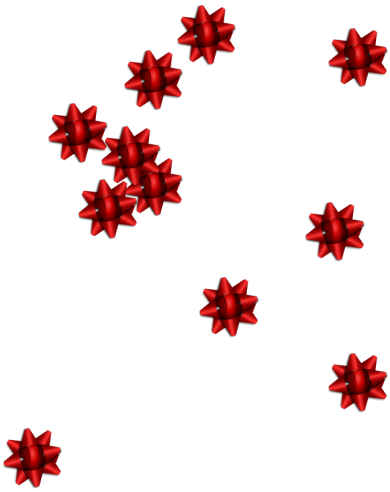

There are 11 bows in the group below.

4.

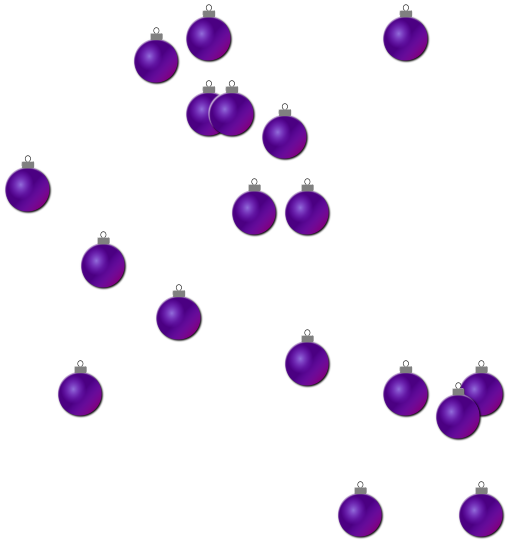

There are 18 baubles in the group below.