Counting Christmas Objects (H)

Name: _____ Date: _____

Count how many objects there are in each group.

1.

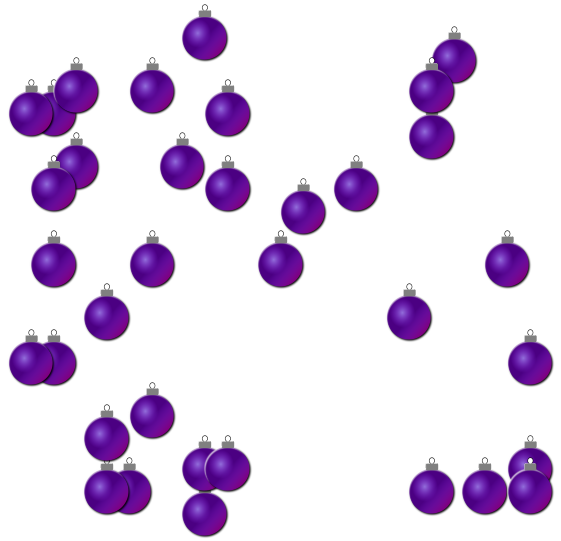

There are _____ baubles in the group below.

2.

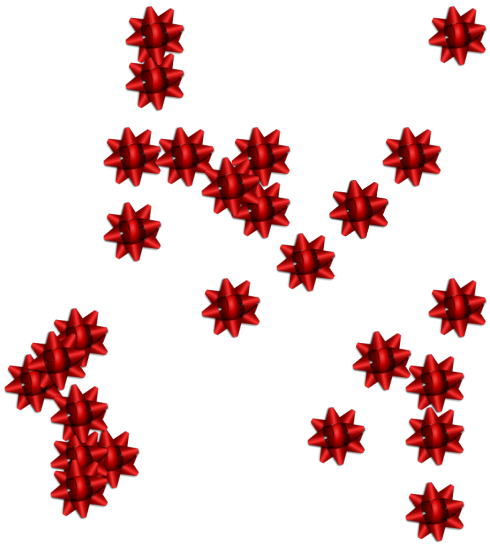

There are _____ bows in the group below.

3.

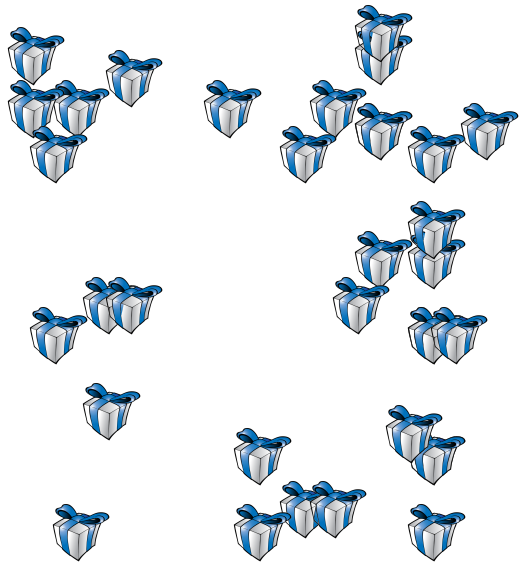

There are _____ presents in the group below.

4.

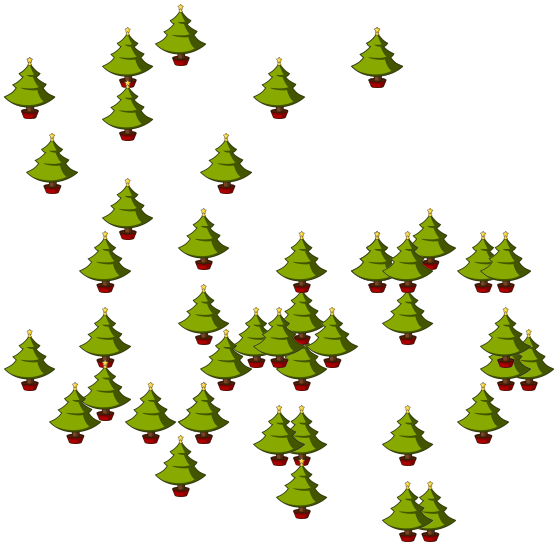

There are _____ Christmas trees in the group below.

Counting Christmas Objects (H) Answers

Name: _____ Date: _____

Count how many objects there are in each group.

1.

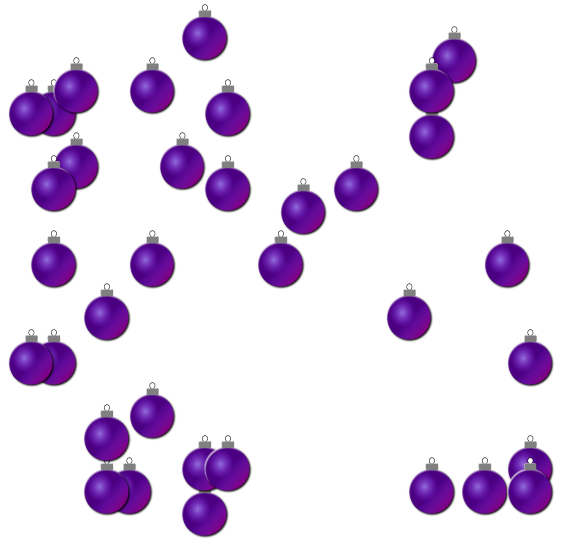

There are 35 baubles in the group below.

2.

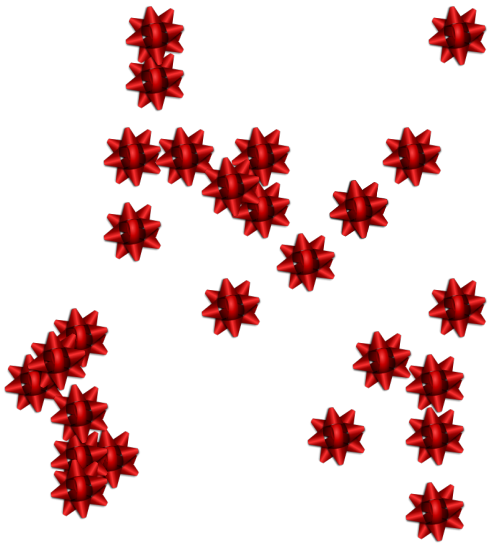

There are 26 bows in the group below.

3.

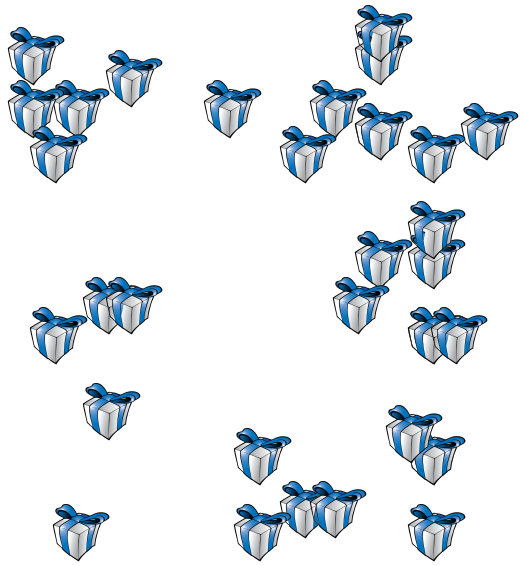

There are 31 presents in the group below.

4.

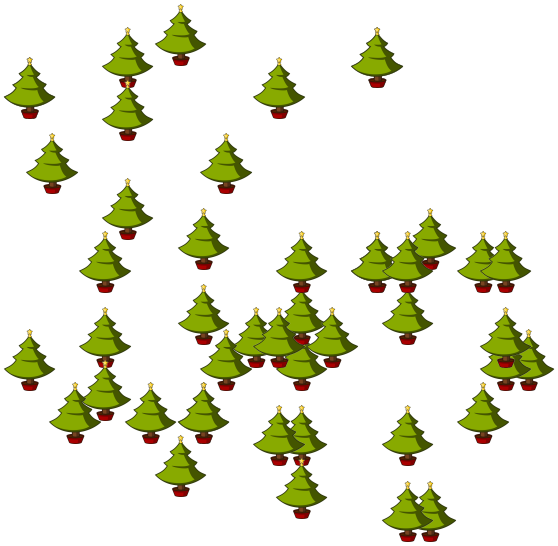

There are 43 Christmas trees in the group below.