Counting Easter Eggs (B)

Count how many Easter eggs there are in each group.

1.

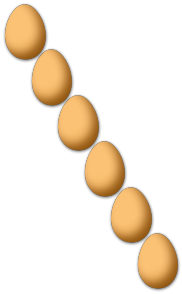

There are _____ Easter eggs in the group below.

2.

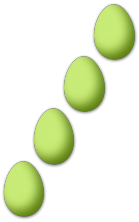

There are _____ Easter eggs in the group below.

3.

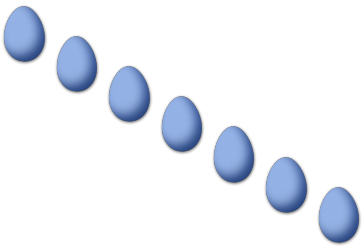

There are _____ Easter eggs in the group below.

4.

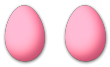

There are _____ Easter eggs in the group below.

5.

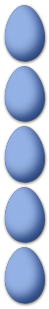

There are _____ Easter eggs in the group below.

6.

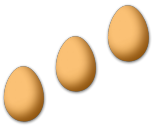

There are _____ Easter eggs in the group below.

Happy Easter from Math-Drills.com!

Counting Easter Eggs (B) Answers

Count how many Easter eggs there are in each group.

1.

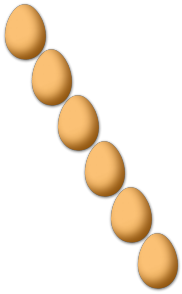

There are 6 Easter eggs in the group below.

2.

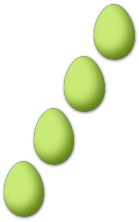

There are 4 Easter eggs in the group below.

3.

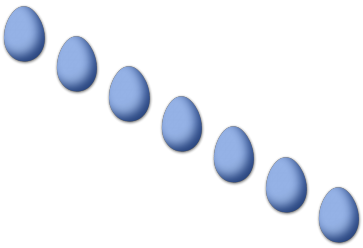

There are 7 Easter eggs in the group below.

4.

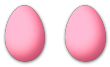

There are 2 Easter eggs in the group below.

5.

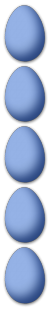

There are 5 Easter eggs in the group below.

6.

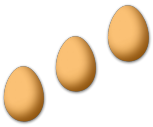

There are 3 Easter eggs in the group below.

Happy Easter from Math-Drills.com!