Counting Easter Eggs (G)

Count how many Easter eggs there are in each group.

1.

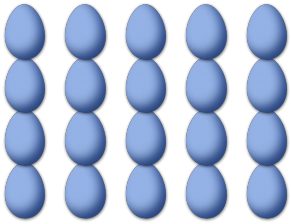

There are _____ Easter eggs in the group below.

2.

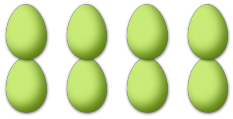

There are _____ Easter eggs in the group below.

3.

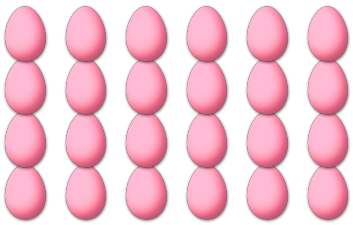

There are _____ Easter eggs in the group below.

4.

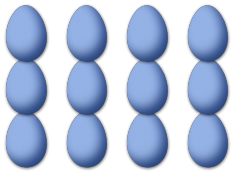

There are _____ Easter eggs in the group below.

5.

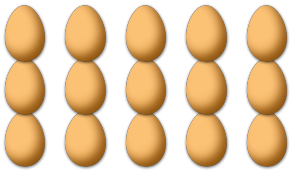

There are _____ Easter eggs in the group below.

6.

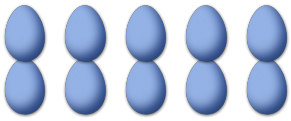

There are _____ Easter eggs in the group below.