Counting Easter Eggs (A)

Count how many Easter eggs there are in each group.

1.

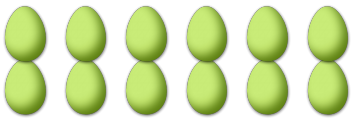

There are _____ Easter eggs in the group below.

2.

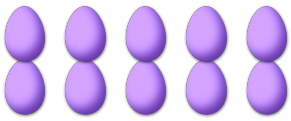

There are _____ Easter eggs in the group below.

3.

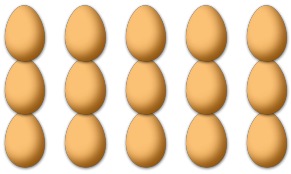

There are _____ Easter eggs in the group below.

4.

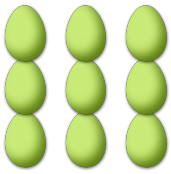

There are _____ Easter eggs in the group below.

5.

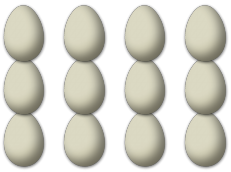

There are _____ Easter eggs in the group below.

6.

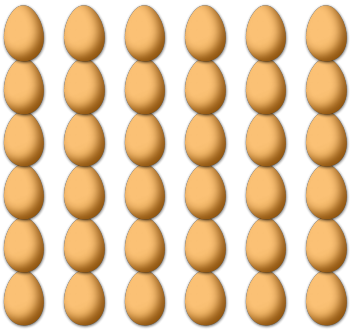

There are _____ Easter eggs in the group below.

Counting Easter Eggs (A) Answers

Count how many Easter eggs there are in each group.

1.

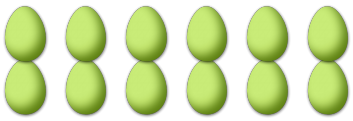

There are 12 Easter eggs in the group below.

2.

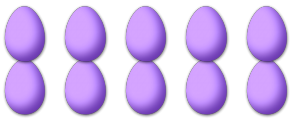

There are 10 Easter eggs in the group below.

3.

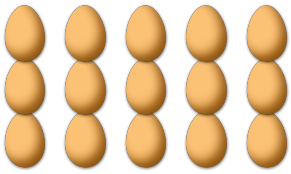

There are 15 Easter eggs in the group below.

4.

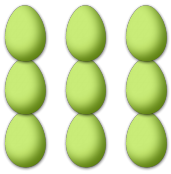

There are 9 Easter eggs in the group below.

5.

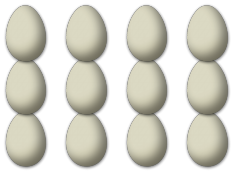

There are 12 Easter eggs in the group below.

6.

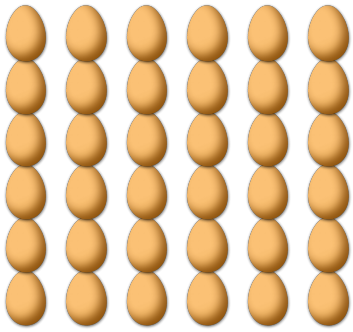

There are 36 Easter eggs in the group below.

Happy Easter from Math-Drills.com!

Counting Easter Eggs (B)

Count how many Easter eggs there are in each group.

1.

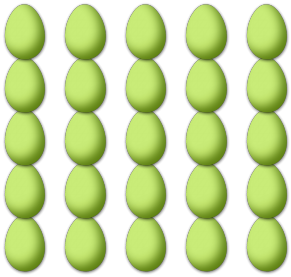

There are _____ Easter eggs in the group below.

2.

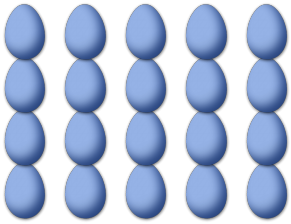

There are _____ Easter eggs in the group below.

3.

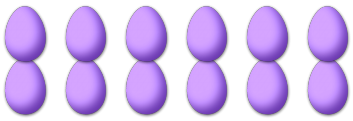

There are _____ Easter eggs in the group below.

4.

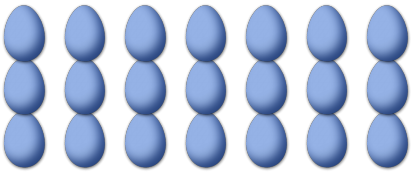

There are _____ Easter eggs in the group below.

5.

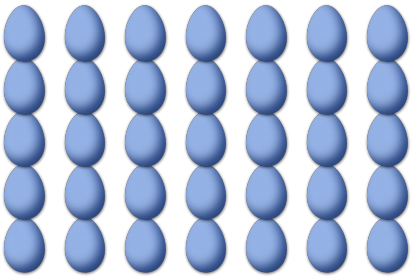

There are _____ Easter eggs in the group below.

6.

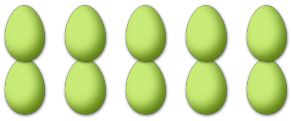

There are _____ Easter eggs in the group below.

Happy Easter from Math-Drills.com!

Counting Easter Eggs (B) Answers

Count how many Easter eggs there are in each group.

1.

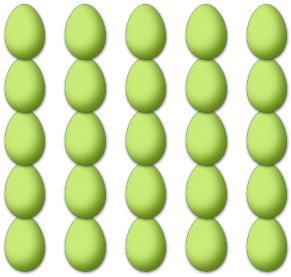

There are 25 Easter eggs in the group below.

2.

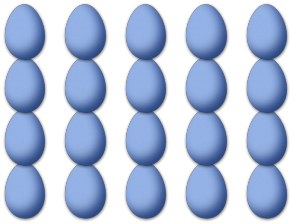

There are 20 Easter eggs in the group below.

3.

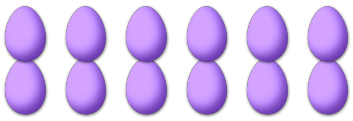

There are 12 Easter eggs in the group below.

4.

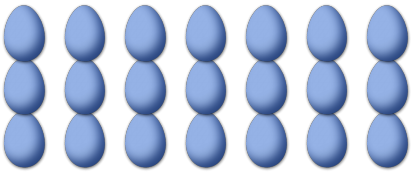

There are 21 Easter eggs in the group below.

5.

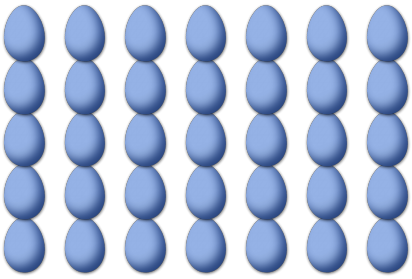

There are 35 Easter eggs in the group below.

6.

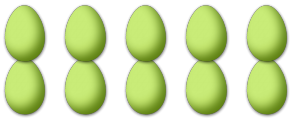

There are 10 Easter eggs in the group below.

Happy Easter from Math-Drills.com!

Counting Easter Eggs (C)

Count how many Easter eggs there are in each group.

1.

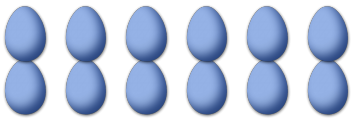

There are _____ Easter eggs in the group below.

2.

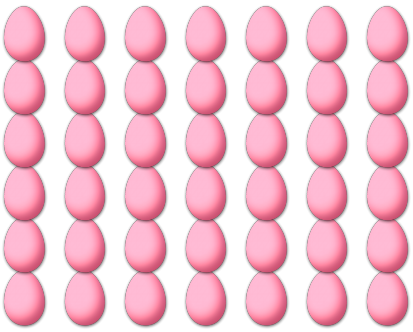

There are _____ Easter eggs in the group below.

3.

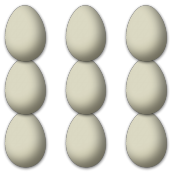

There are _____ Easter eggs in the group below.

4.

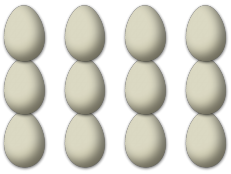

There are _____ Easter eggs in the group below.

5.

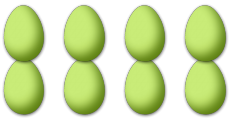

There are _____ Easter eggs in the group below.

6.

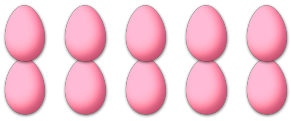

There are _____ Easter eggs in the group below.

Counting Easter Eggs (C) Answers

Count how many Easter eggs there are in each group.

1.

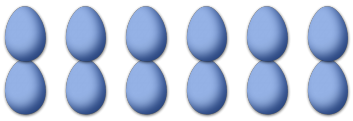

There are 12 Easter eggs in the group below.

2.

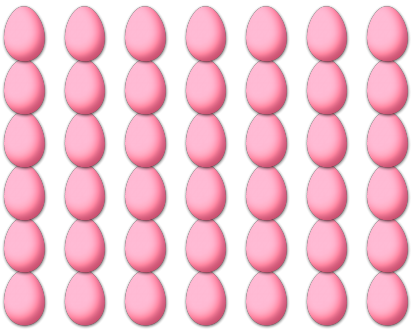

There are 42 Easter eggs in the group below.

3.

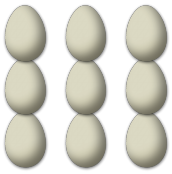

There are 9 Easter eggs in the group below.

4.

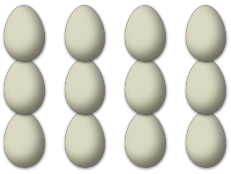

There are 12 Easter eggs in the group below.

5.

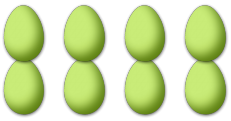

There are 8 Easter eggs in the group below.

6.

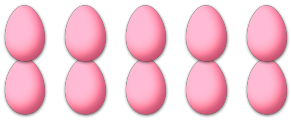

There are 10 Easter eggs in the group below.

Happy Easter from Math-Drills.com!

Counting Easter Eggs (D)

Count how many Easter eggs there are in each group.

1.

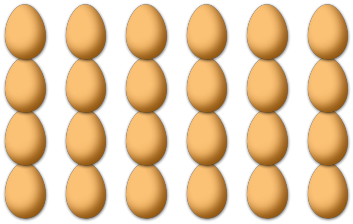

There are _____ Easter eggs in the group below.

2.

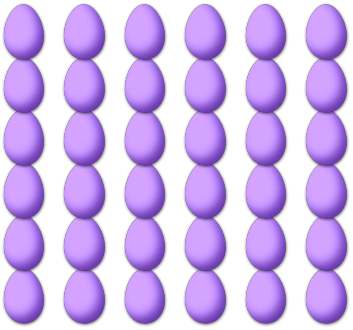

There are _____ Easter eggs in the group below.

3.

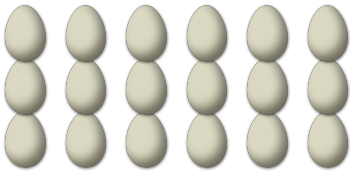

There are _____ Easter eggs in the group below.

4.

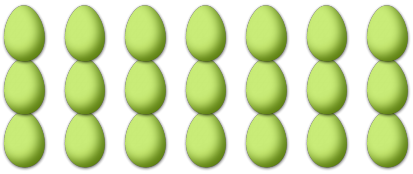

There are _____ Easter eggs in the group below.

5.

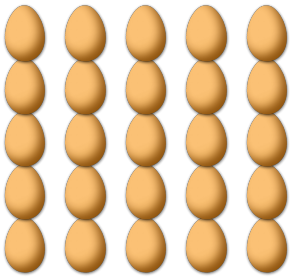

There are _____ Easter eggs in the group below.

6.

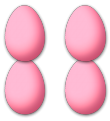

There are _____ Easter eggs in the group below.

Counting Easter Eggs (D) Answers

Count how many Easter eggs there are in each group.

1.

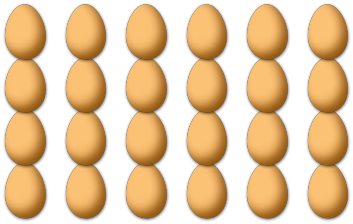

There are 24 Easter eggs in the group below.

2.

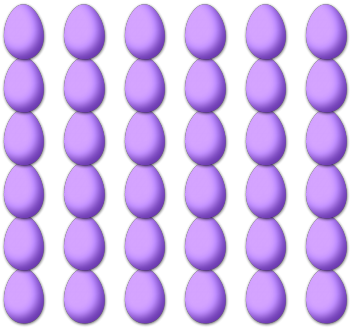

There are 36 Easter eggs in the group below.

3.

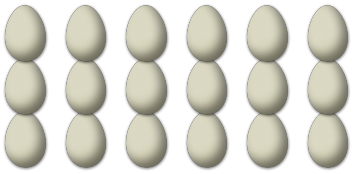

There are 18 Easter eggs in the group below.

4.

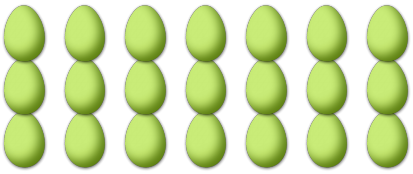

There are 21 Easter eggs in the group below.

5.

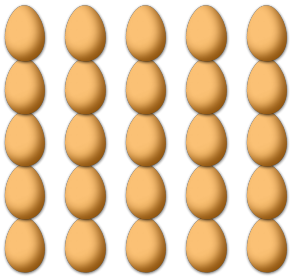

There are 25 Easter eggs in the group below.

6.

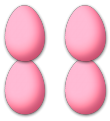

There are 4 Easter eggs in the group below.

Happy Easter from Math-Drills.com!

Counting Easter Eggs (E)

Count how many Easter eggs there are in each group.

1.

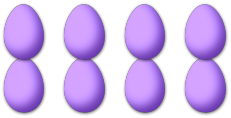

There are _____ Easter eggs in the group below.

2.

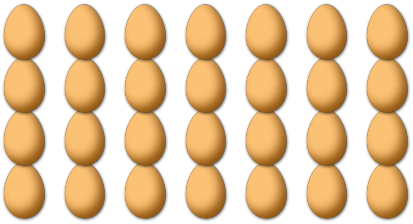

There are _____ Easter eggs in the group below.

3.

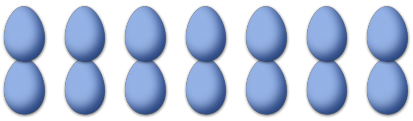

There are _____ Easter eggs in the group below.

4.

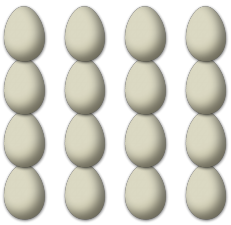

There are _____ Easter eggs in the group below.

5.

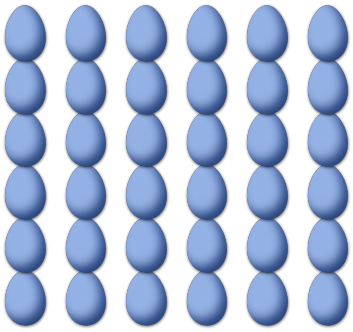

There are _____ Easter eggs in the group below.

6.

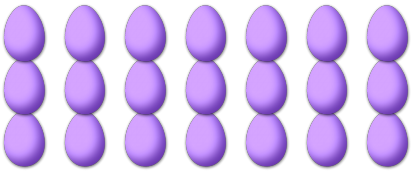

There are _____ Easter eggs in the group below.

Happy Easter from Math-Drills.com!

Counting Easter Eggs (E) Answers

Count how many Easter eggs there are in each group.

1.

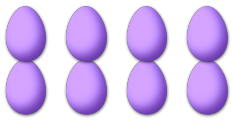

There are 8 Easter eggs in the group below.

2.

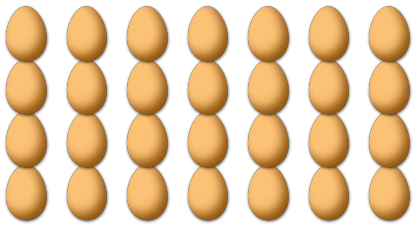

There are 28 Easter eggs in the group below.

3.

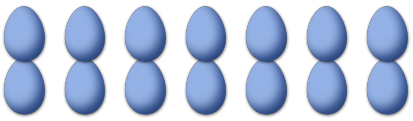

There are 14 Easter eggs in the group below.

4.

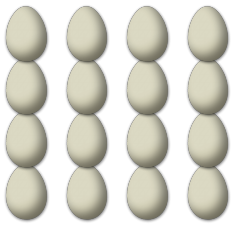

There are 16 Easter eggs in the group below.

5.

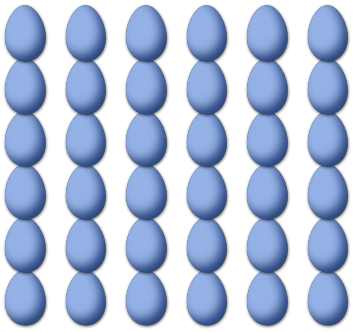

There are 36 Easter eggs in the group below.

6.

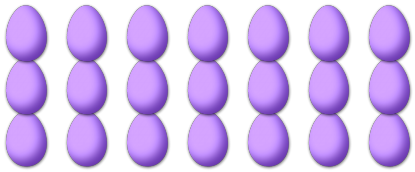

There are 21 Easter eggs in the group below.

Happy Easter from Math-Drills.com!

Counting Easter Eggs (F)

Count how many Easter eggs there are in each group.

1.

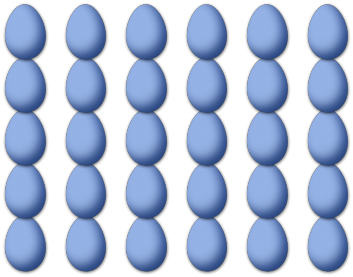

There are _____ Easter eggs in the group below.

2.

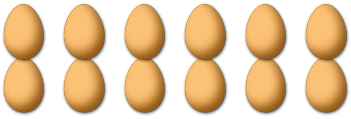

There are _____ Easter eggs in the group below.

3.

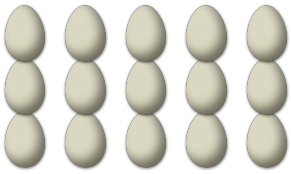

There are _____ Easter eggs in the group below.

4.

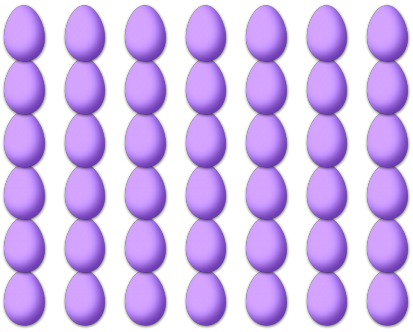

There are _____ Easter eggs in the group below.

5.

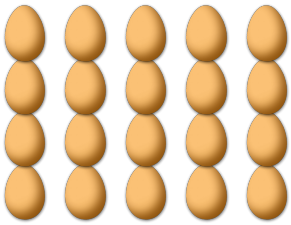

There are _____ Easter eggs in the group below.

6.

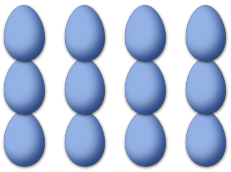

There are _____ Easter eggs in the group below.

Counting Easter Eggs (F) Answers

Count how many Easter eggs there are in each group.

1.

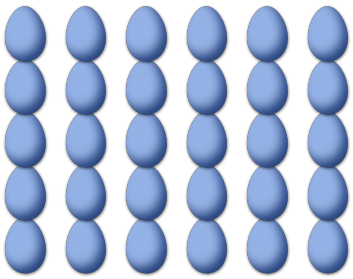

There are 30 Easter eggs in the group below.

2.

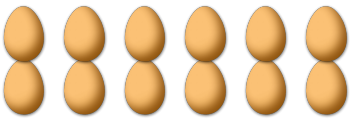

There are 12 Easter eggs in the group below.

3.

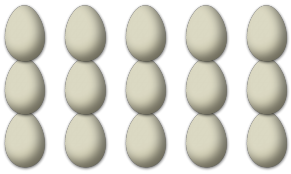

There are 15 Easter eggs in the group below.

4.

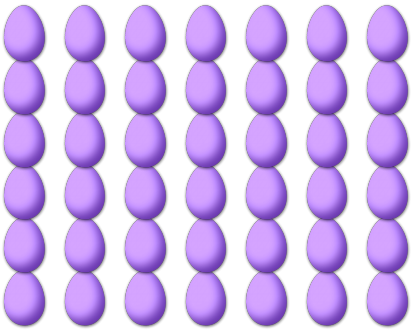

There are 42 Easter eggs in the group below.

5.

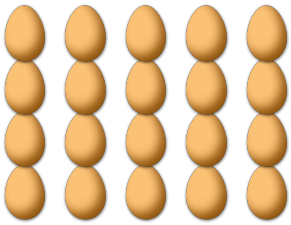

There are 20 Easter eggs in the group below.

6.

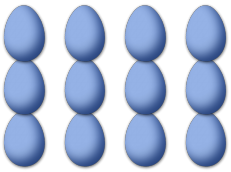

There are 12 Easter eggs in the group below.

Happy Easter from Math-Drills.com!

Counting Easter Eggs (G)

Count how many Easter eggs there are in each group.

1.

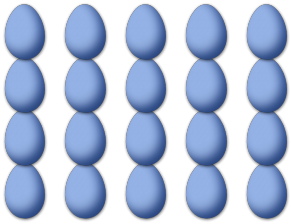

There are _____ Easter eggs in the group below.

2.

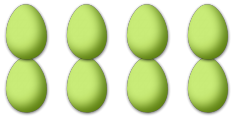

There are _____ Easter eggs in the group below.

3.

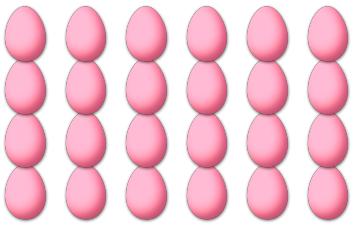

There are _____ Easter eggs in the group below.

4.

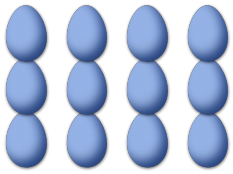

There are _____ Easter eggs in the group below.

5.

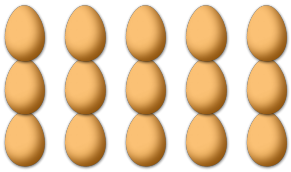

There are _____ Easter eggs in the group below.

6.

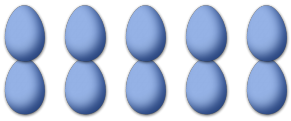

There are _____ Easter eggs in the group below.

Counting Easter Eggs (G) Answers

Count how many Easter eggs there are in each group.

1.

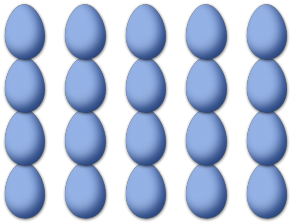

There are 20 Easter eggs in the group below.

2.

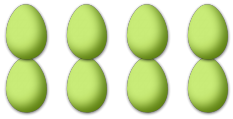

There are 8 Easter eggs in the group below.

3.

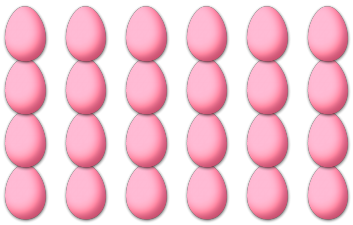

There are 24 Easter eggs in the group below.

4.

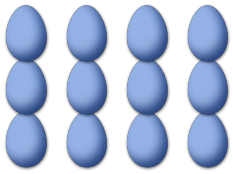

There are 12 Easter eggs in the group below.

5.

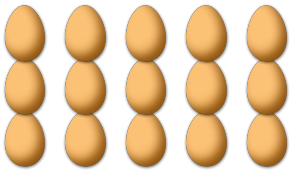

There are 15 Easter eggs in the group below.

6.

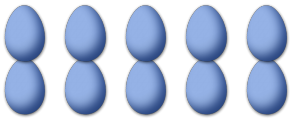

There are 10 Easter eggs in the group below.

Happy Easter from Math-Drills.com!

Counting Easter Eggs (H)

Count how many Easter eggs there are in each group.

1.

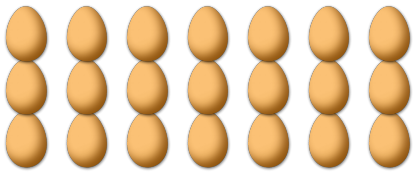

There are _____ Easter eggs in the group below.

2.

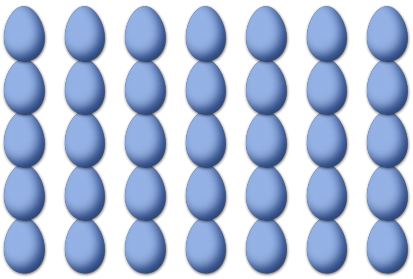

There are _____ Easter eggs in the group below.

3.

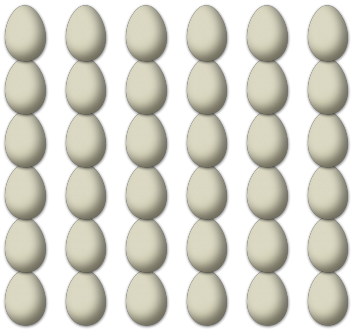

There are _____ Easter eggs in the group below.

4.

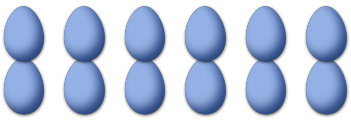

There are _____ Easter eggs in the group below.

5.

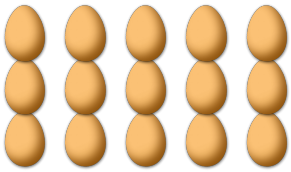

There are _____ Easter eggs in the group below.

6.

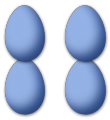

There are _____ Easter eggs in the group below.

Counting Easter Eggs (H) Answers

Count how many Easter eggs there are in each group.

1.

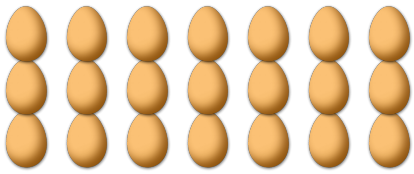

There are 21 Easter eggs in the group below.

2.

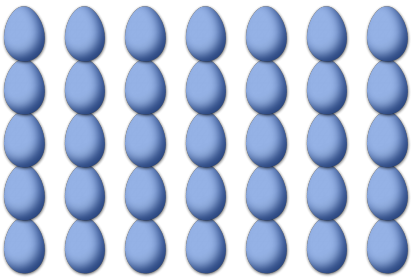

There are 35 Easter eggs in the group below.

3.

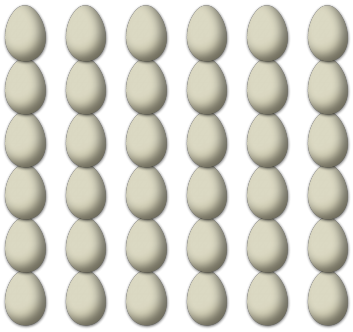

There are 36 Easter eggs in the group below.

4.

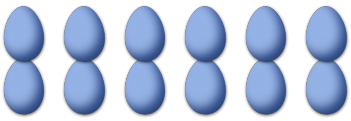

There are 12 Easter eggs in the group below.

5.

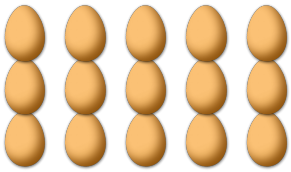

There are 15 Easter eggs in the group below.

6.

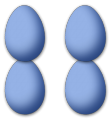

There are 4 Easter eggs in the group below.

Happy Easter from Math-Drills.com!

Counting Easter Eggs (I)

Count how many Easter eggs there are in each group.

1.

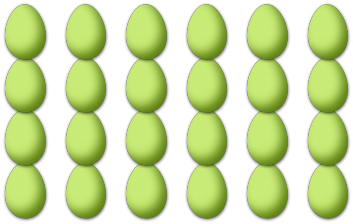

There are _____ Easter eggs in the group below.

2.

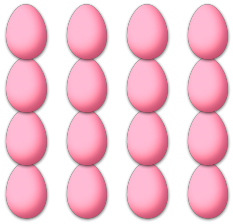

There are _____ Easter eggs in the group below.

3.

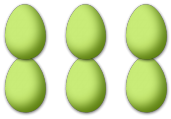

There are _____ Easter eggs in the group below.

4.

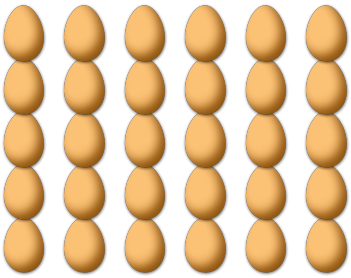

There are _____ Easter eggs in the group below.

5.

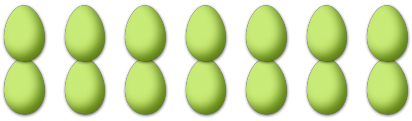

There are _____ Easter eggs in the group below.

6.

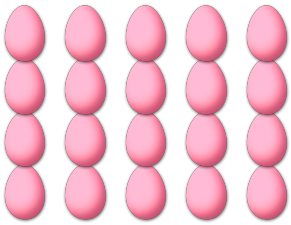

There are _____ Easter eggs in the group below.

Happy Easter from Math-Drills.com!

Counting Easter Eggs (I) Answers

Count how many Easter eggs there are in each group.

1.

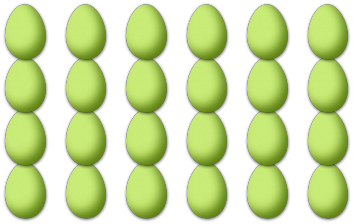

There are __24__ Easter eggs in the group below.

2.

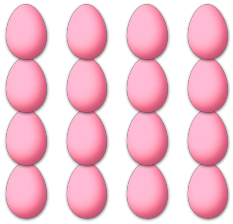

There are __16__ Easter eggs in the group below.

3.

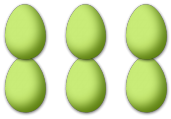

There are __6__ Easter eggs in the group below.

4.

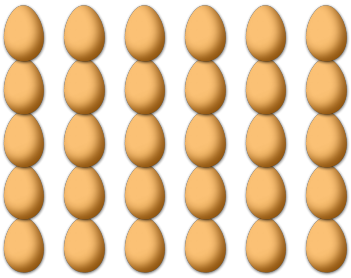

There are __30__ Easter eggs in the group below.

5.

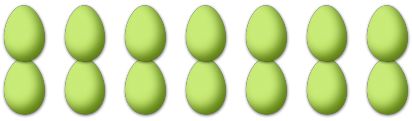

There are __14__ Easter eggs in the group below.

6.

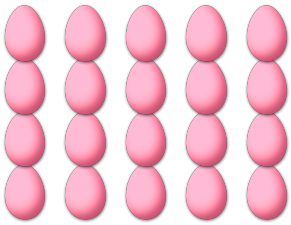

There are __20__ Easter eggs in the group below.

Happy Easter from Math-Drills.com!

Counting Easter Eggs (J)

Count how many Easter eggs there are in each group.

1.

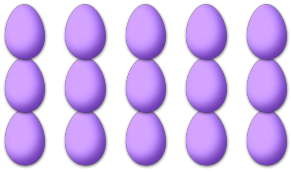

There are _____ Easter eggs in the group below.

2.

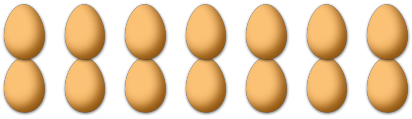

There are _____ Easter eggs in the group below.

3.

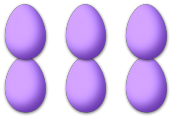

There are _____ Easter eggs in the group below.

4.

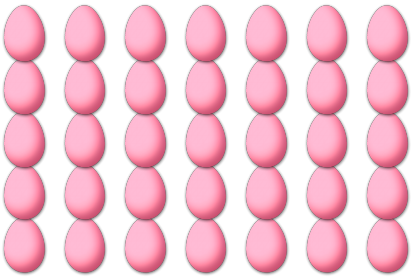

There are _____ Easter eggs in the group below.

5.

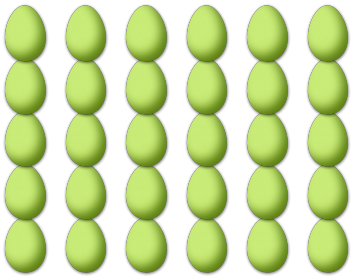

There are _____ Easter eggs in the group below.

6.

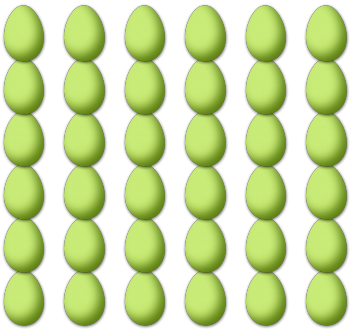

There are _____ Easter eggs in the group below.

Counting Easter Eggs (J) Answers

Count how many Easter eggs there are in each group.

1.

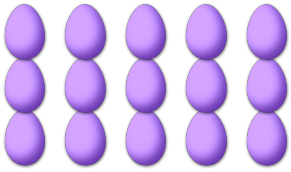

There are 15 Easter eggs in the group below.

2.

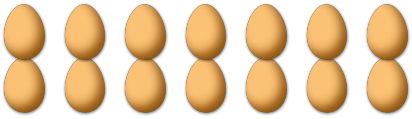

There are 14 Easter eggs in the group below.

3.

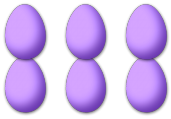

There are 6 Easter eggs in the group below.

4.

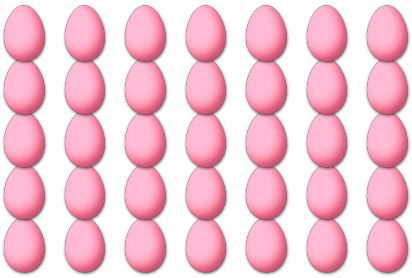

There are 35 Easter eggs in the group below.

5.

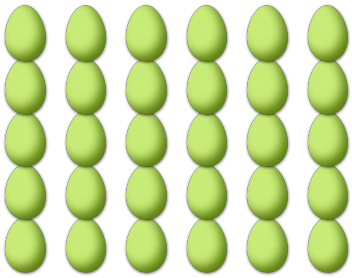

There are 30 Easter eggs in the group below.

6.

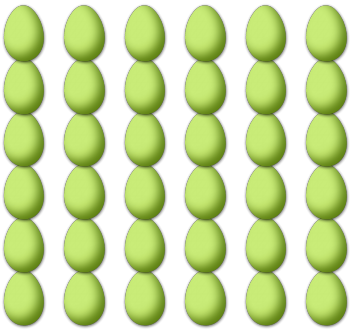

There are 36 Easter eggs in the group below.

Happy Easter from Math-Drills.com!