Easter Egg Ratios (A)

Find the Easter egg ratio for each set of eggs.

1. 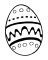 : 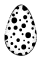 = :

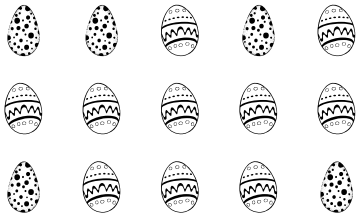

2. 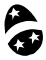 : 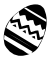 = :

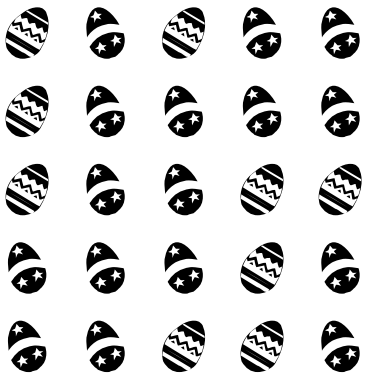

3. 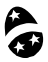 : 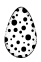 = :

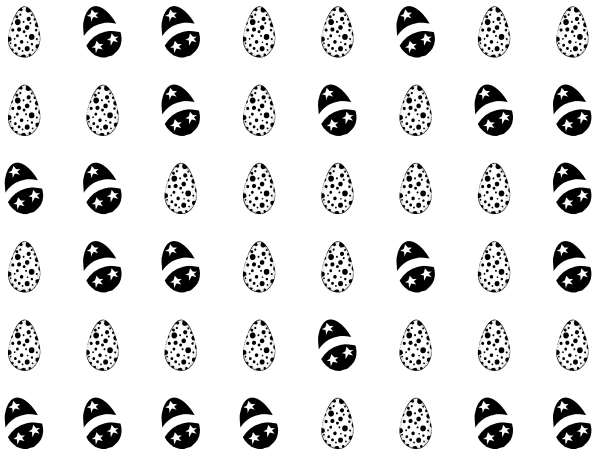

4. 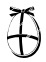 : 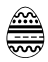 = :

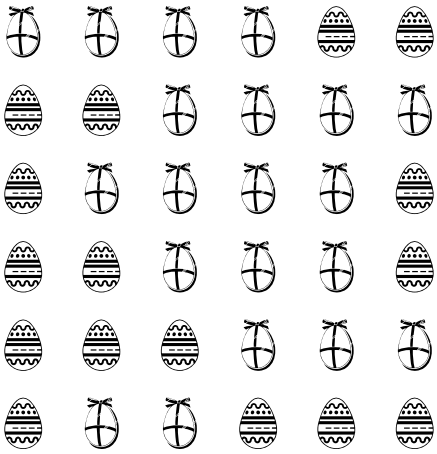

Bonus: Simplify each ratio if necessary.

Happy Easter from Math-Drills.Com!