# Easter Egg Frequencies (B)

Name: _____ Date: _____ Score: _____

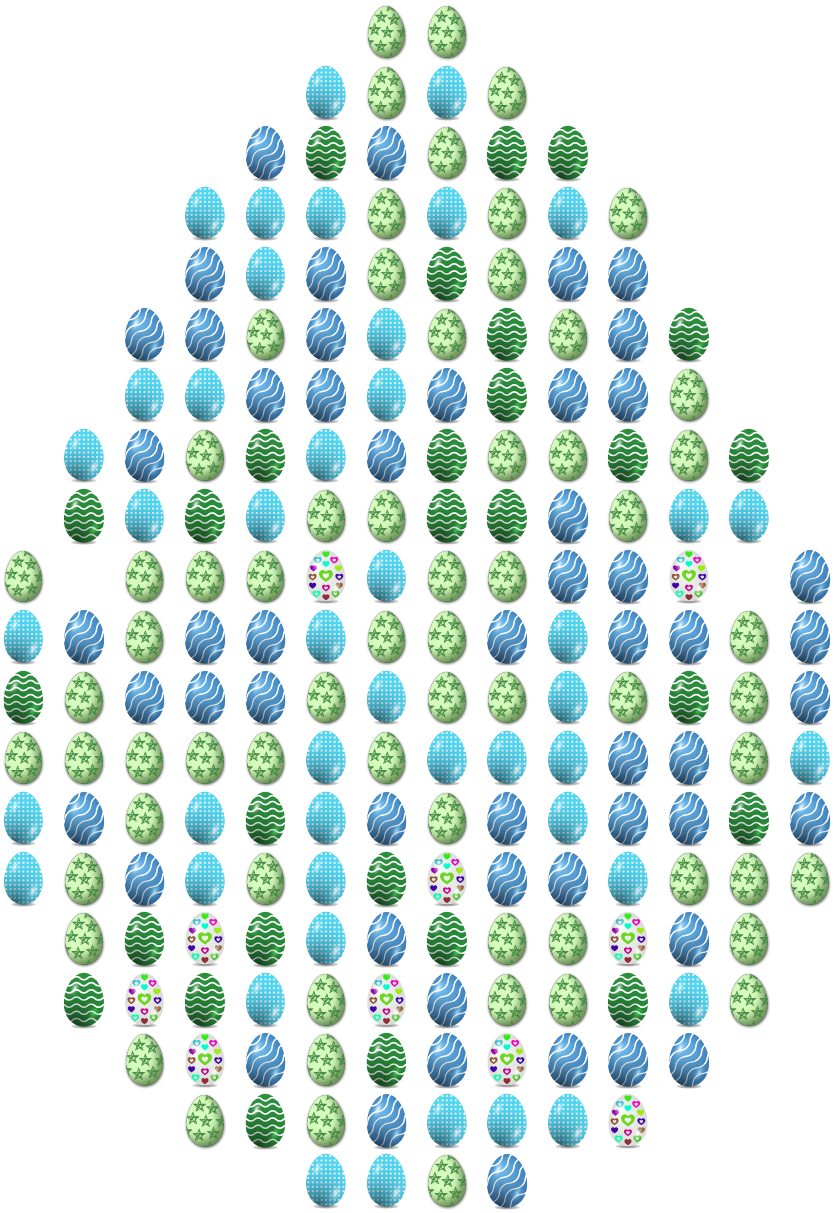

Determine the frequency, relative frequency and percentage (one place) of each item.

| Item | Frequency | Relative Frequency | Percentage |
|---|---|---|---|
| | | | |
| | | | |
| | | | |
| | | | |
| | | | |

**Happy Easter from Math-Drills.com!**

# Easter Egg Frequencies (B) Answers

Name: _____ Date: _____ Score: _____

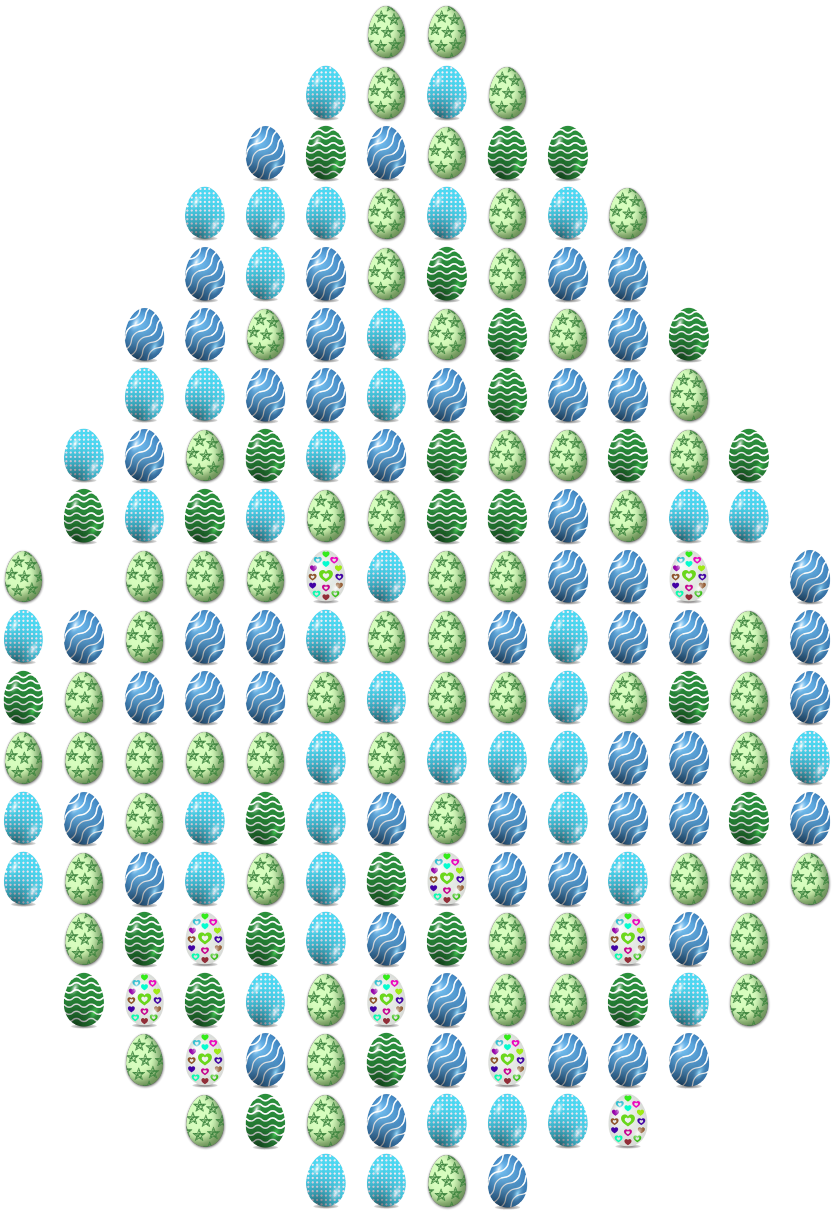

Determine the frequency, relative frequency and percentage (one place) of each item.

| Item | Frequency | Relative Frequency | Percentage |
|---|---|---|---|
| | 64 | $64/200 = 8/25$ | 32% |
| | 28 | $28/200 = 7/50$ | 14% |
| | 53 | $53/200$ | 26.5% |
| | 45 | $45/200 = 9/40$ | 22.5% |
| | 10 | $10/200 = 1/20$ | 5% |