Easter Egg Frequencies (C)

Name: _____ Date: _____ Score: _____

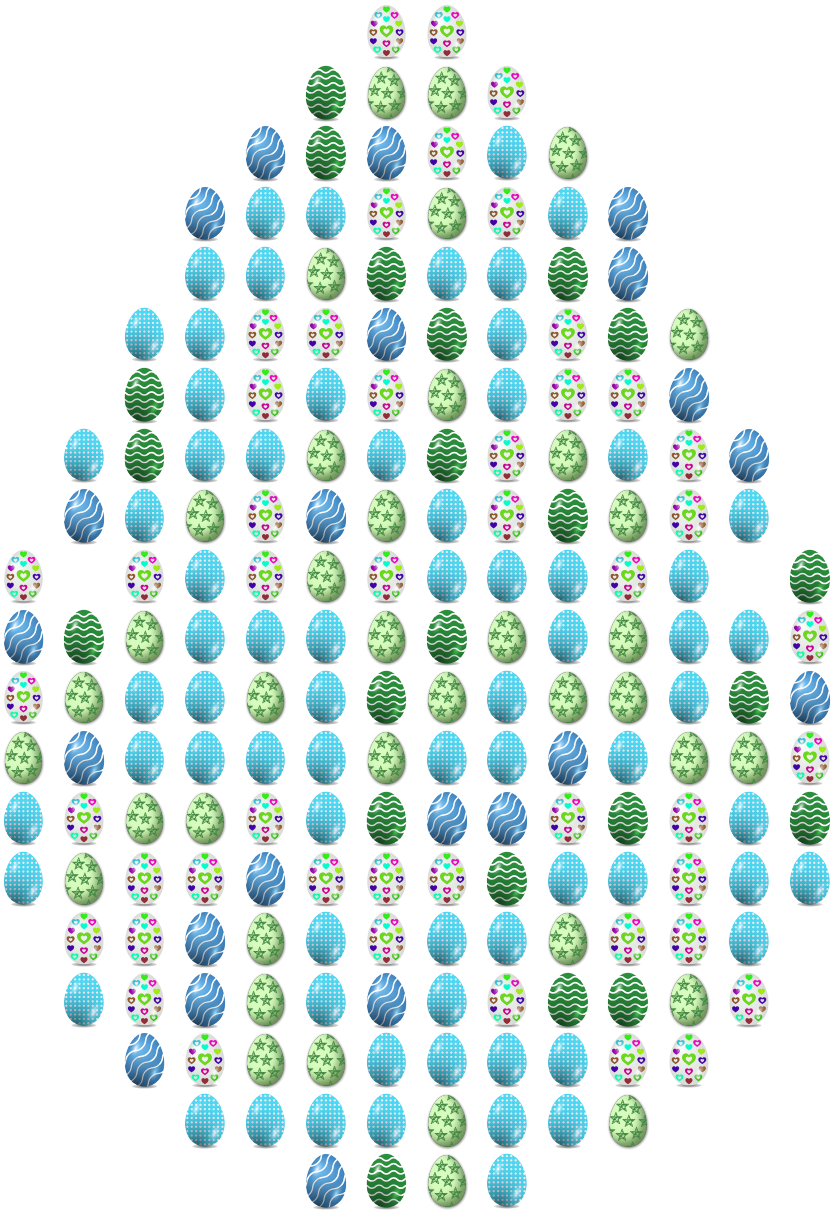

Determine the frequency, relative frequency and percentage (one place) of each item.

Item	Frequency	Relative Frequency	Percentage
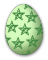			
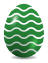			
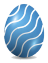			
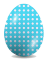			
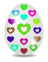			

Easter Egg Frequencies (C) Answers

Name: _____ Date: _____ Score: _____

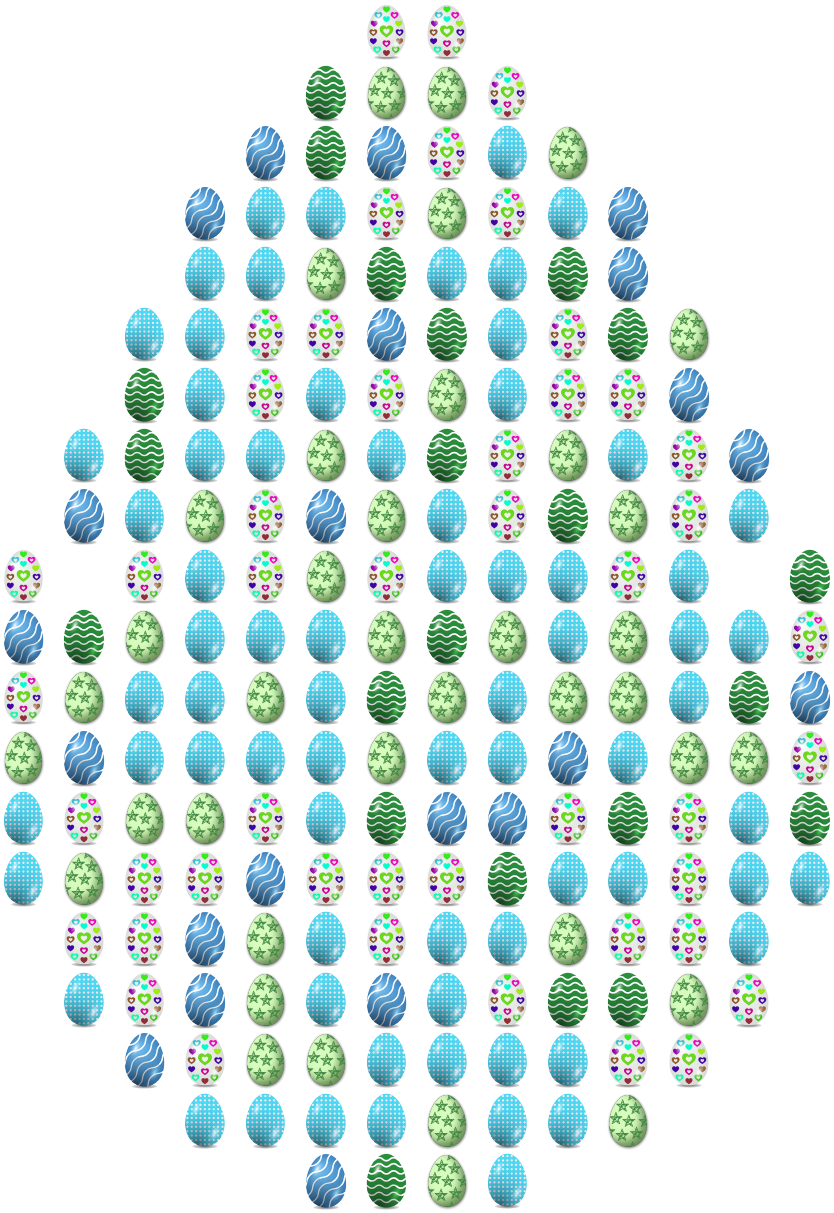

Determine the frequency, relative frequency and percentage (one place) of each item.

Item	Frequency	Relative Frequency	Percentage
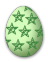	38	$^{38}/_{200} = {}^{19}/_{100}$	19%
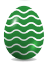	22	$^{22}/_{200} = {}^{11}/_{100}$	11%
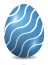	22	$^{22}/_{200} = {}^{11}/_{100}$	11%
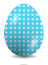	71	$^{71}/_{200}$	35.5%
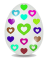	47	$^{47}/_{200}$	23.5%

Happy Easter from Math-Drills.com!