Easter Egg Frequencies (D)

Name: _____ Date: _____ Score: _____

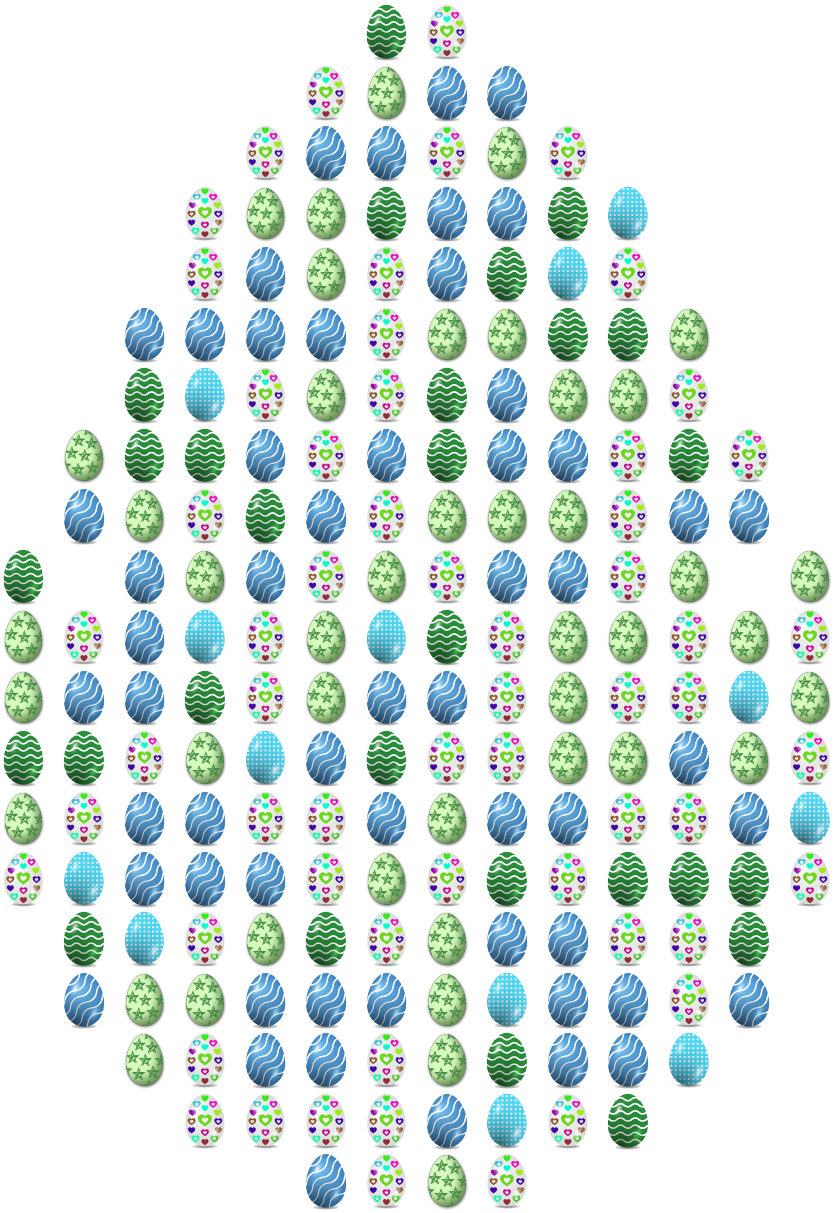

Determine the frequency, relative frequency and percentage (one place) of each item.

Item	Frequency	Relative Frequency	Percentage

Easter Egg Frequencies (D) Answers

Name: _____ Date: _____ Score: _____

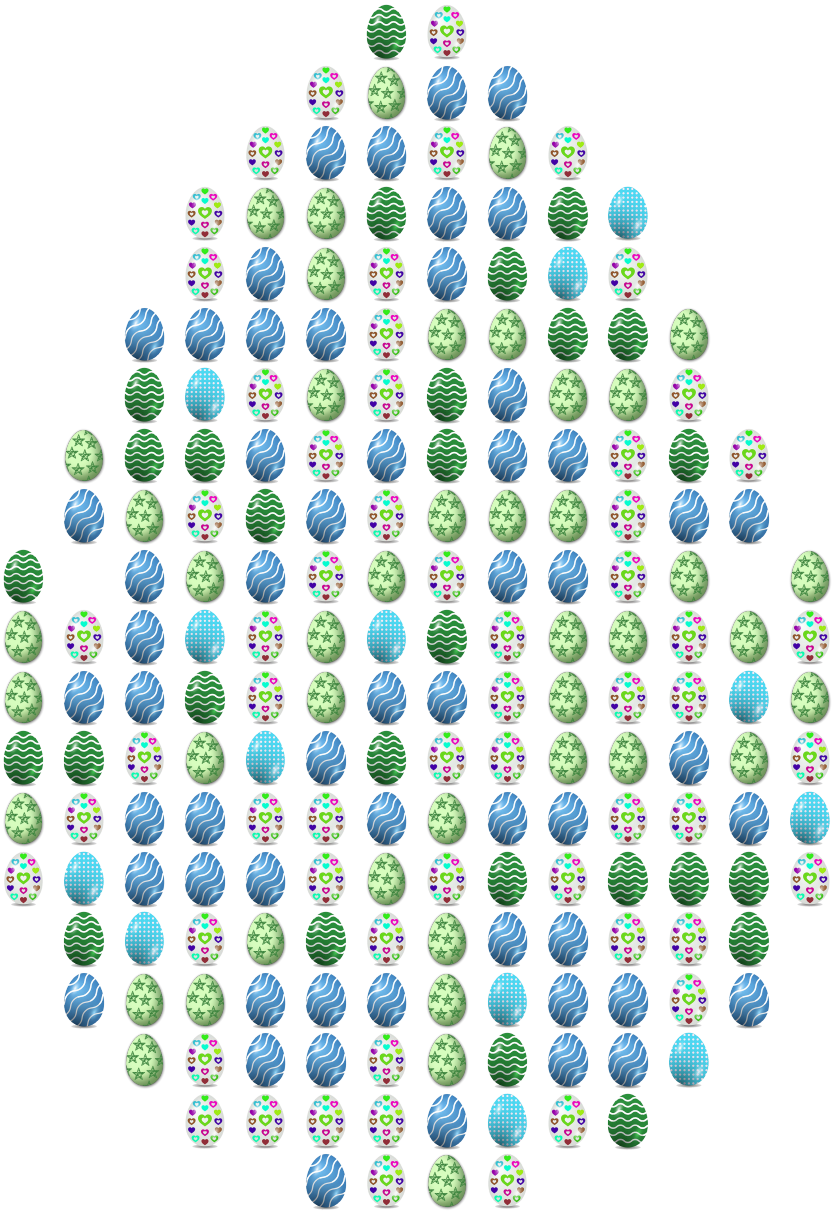

Determine the frequency, relative frequency and percentage (one place) of each item.

Item	Frequency	Relative Frequency	Percentage
	44	$44/200 = 11/50$	22%
	28	$28/200 = 7/50$	14%
	56	$56/200 = 7/25$	28%
	13	$13/200$	6.5%
	59	$59/200$	29.5%