Easter Egg Frequencies (A)

Name: _____ Date: _____ Score: _____

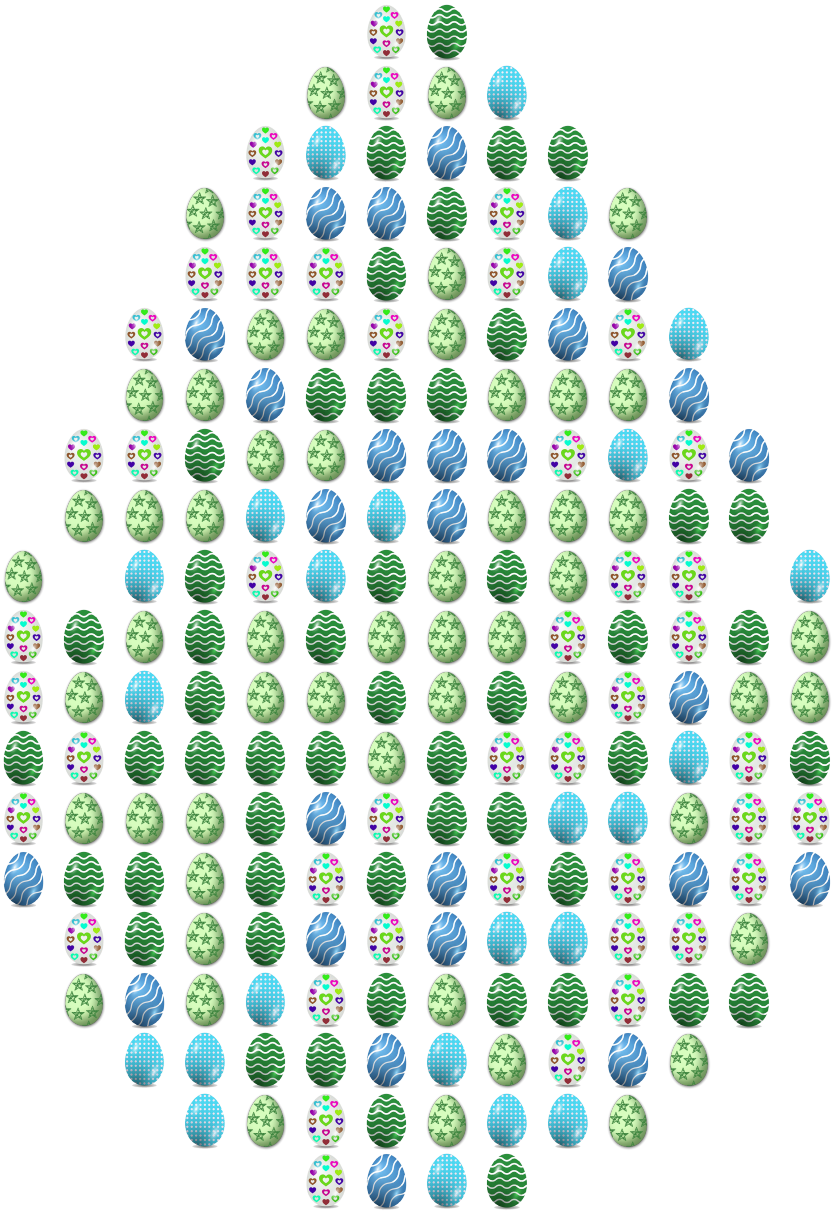

Determine the frequency, relative frequency and percentage (one place) of each item.

Item	Frequency	Relative Frequency	Percentage
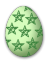			
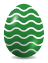			
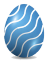			
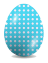			
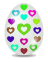			

Easter Egg Frequencies (A) Answers

Name: _____ Date: _____ Score: _____

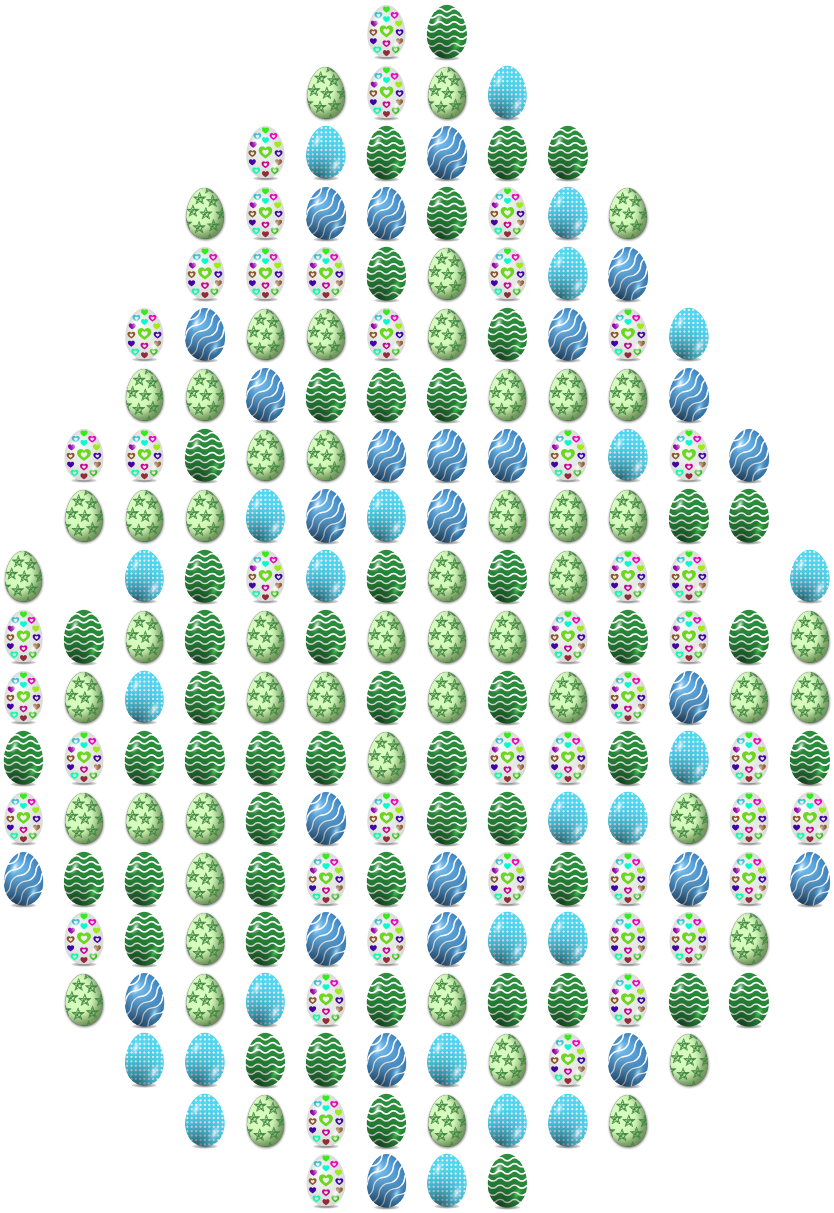

Determine the frequency, relative frequency and percentage (one place) of each item.

Item	Frequency	Relative Frequency	Percentage
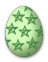	53	$53/200$	26.5%
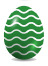	51	$51/200$	25.5%
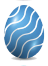	26	$26/200 = 13/100$	13%
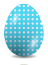	25	$25/200 = 1/8$	12.5%
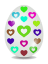	45	$45/200 = 9/40$	22.5%

Happy Easter from Math-Drills.com!

Easter Egg Frequencies (B)

Name: _____ Date: _____ Score: _____

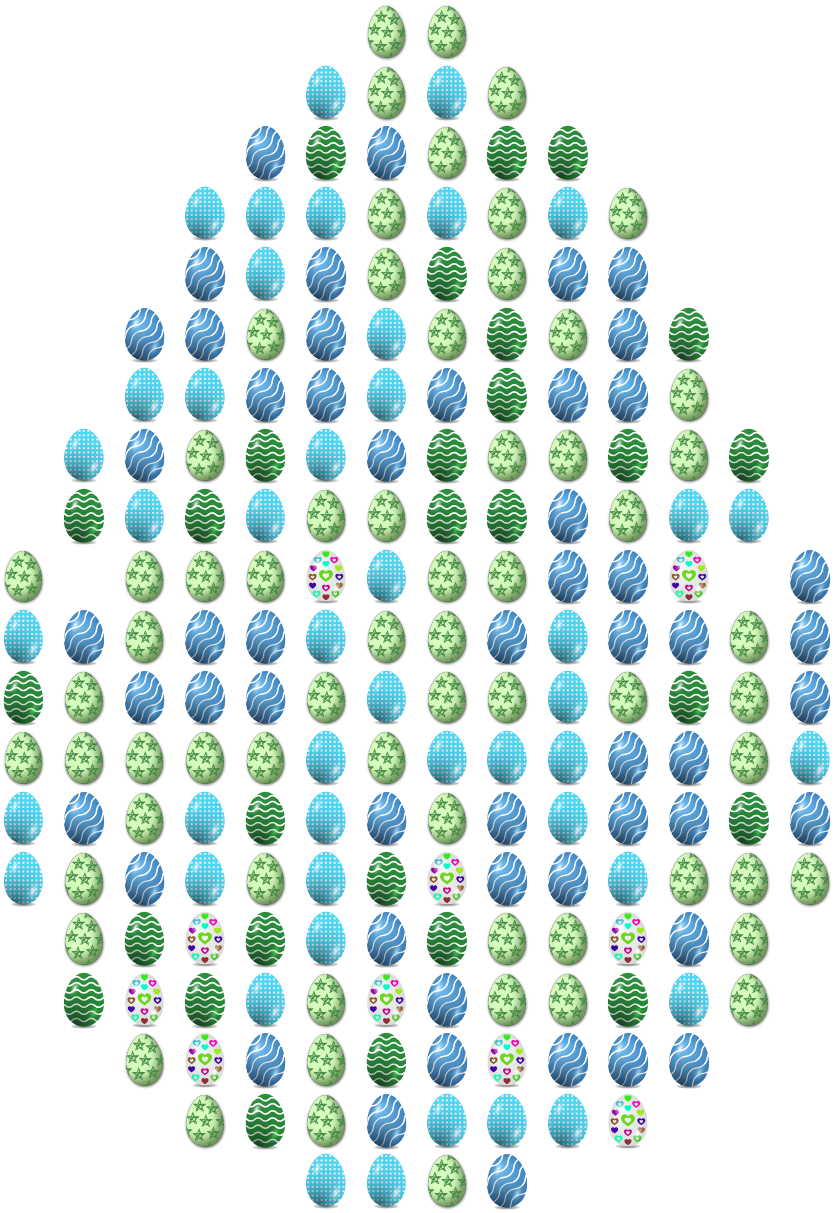

Determine the frequency, relative frequency and percentage (one place) of each item.

Item	Frequency	Relative Frequency	Percentage

Happy Easter from Math-Drills.com!

Easter Egg Frequencies (B) Answers

Name: _____ Date: _____ Score: _____

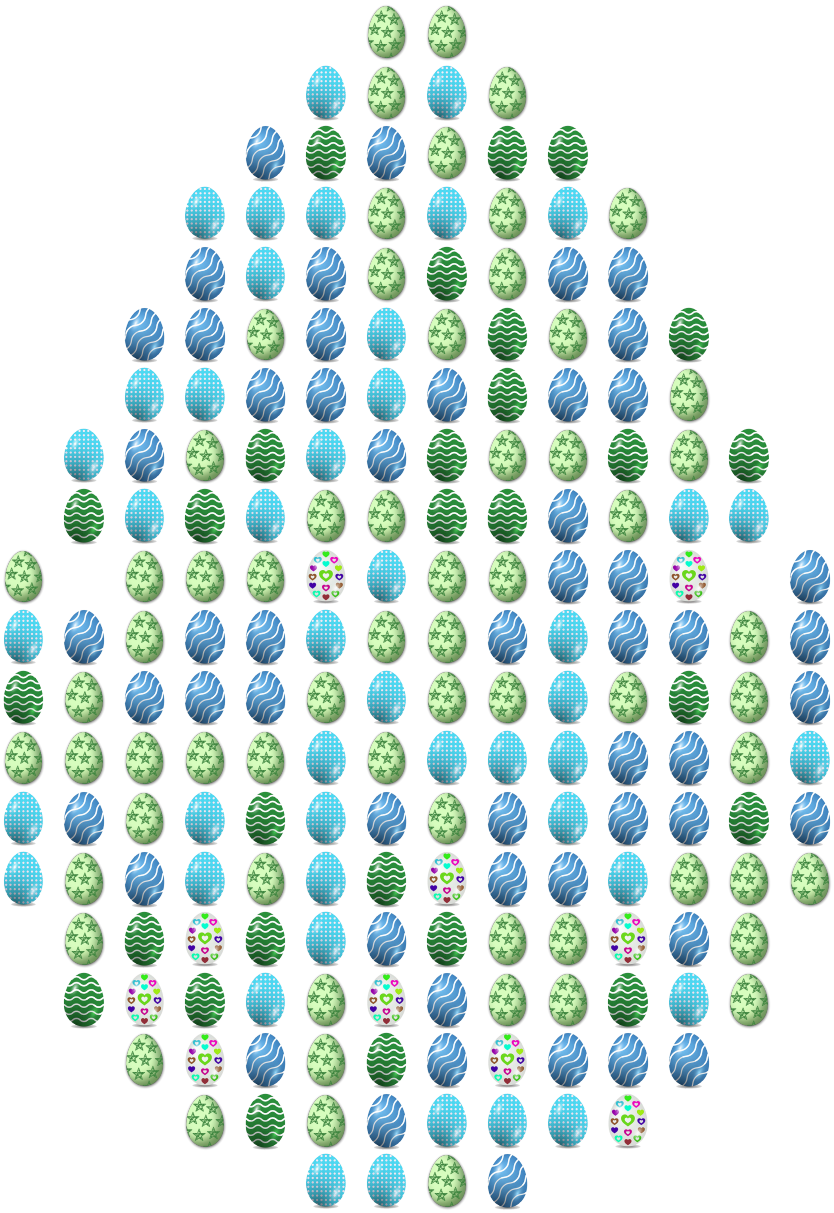

Determine the frequency, relative frequency and percentage (one place) of each item.

Item	Frequency	Relative Frequency	Percentage
	64	$64/200 = 8/25$	32%
	28	$28/200 = 7/50$	14%
	53	$53/200$	26.5%
	45	$45/200 = 9/40$	22.5%
	10	$10/200 = 1/20$	5%

Easter Egg Frequencies (C)

Name: _____ Date: _____ Score: _____

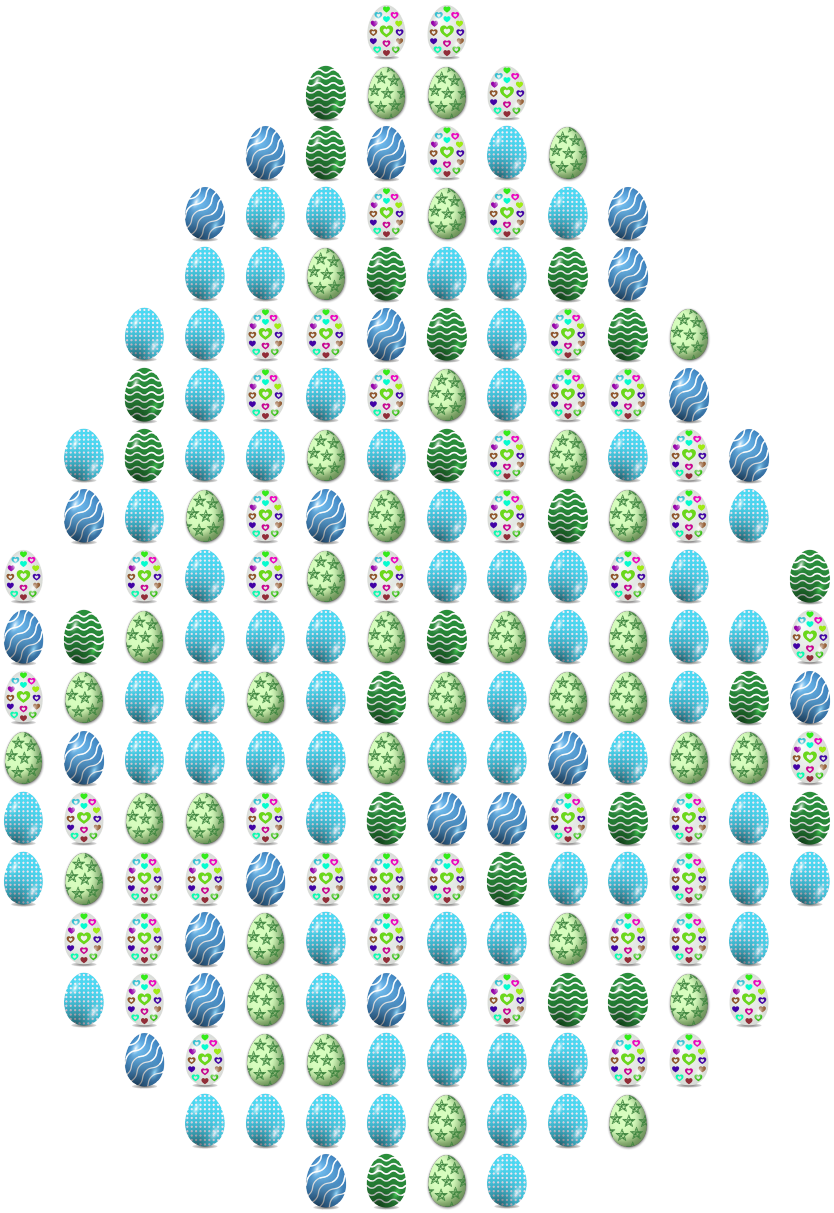

Determine the frequency, relative frequency and percentage (one place) of each item.

Item	Frequency	Relative Frequency	Percentage
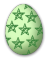			
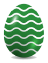			
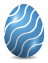			
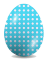			
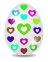			

Easter Egg Frequencies (C) Answers

Name: _____ Date: _____ Score: _____

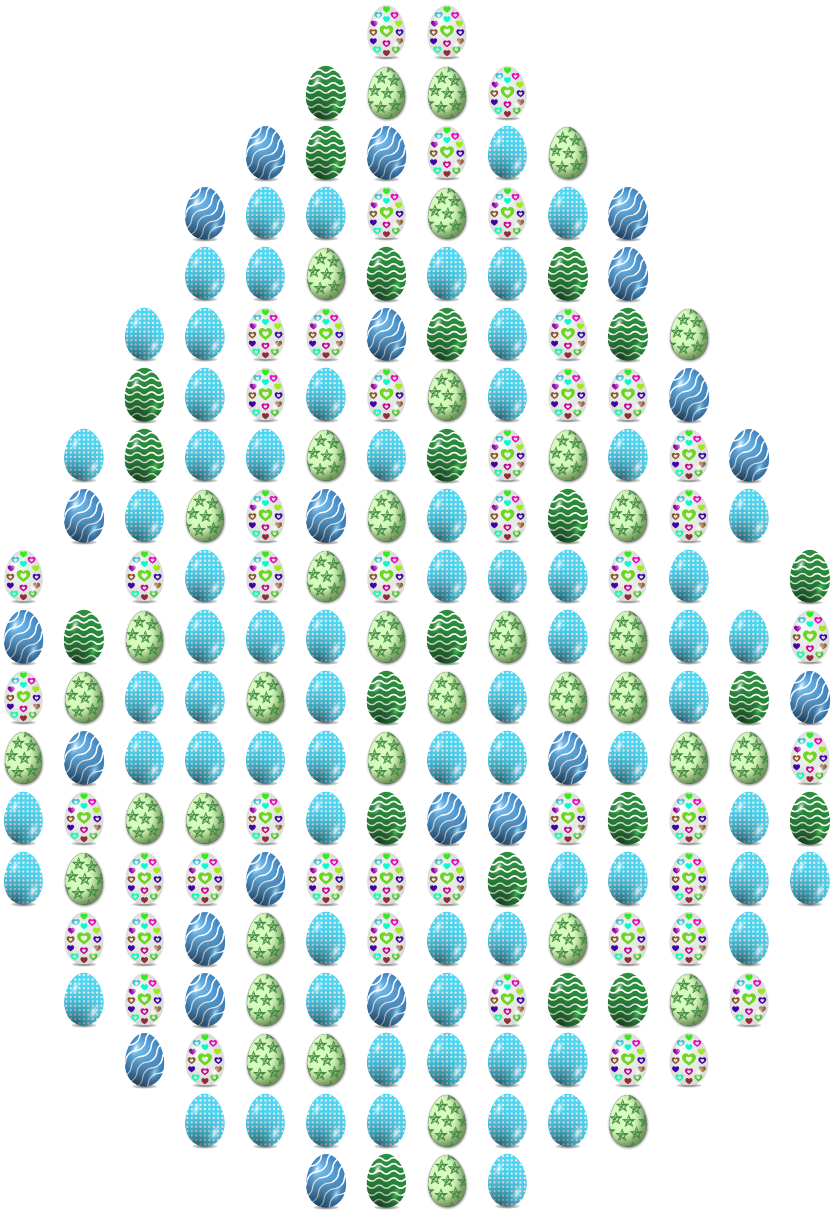

Determine the frequency, relative frequency and percentage (one place) of each item.

Item	Frequency	Relative Frequency	Percentage
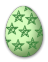	38	$^{38}/_{200} = {}^{19}/_{100}$	19%
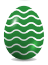	22	$^{22}/_{200} = {}^{11}/_{100}$	11%
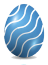	22	$^{22}/_{200} = {}^{11}/_{100}$	11%
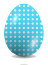	71	$^{71}/_{200}$	35.5%
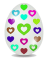	47	$^{47}/_{200}$	23.5%

Happy Easter from Math-Drills.com!

Easter Egg Frequencies (D)

Name: _____ Date: _____ Score: _____

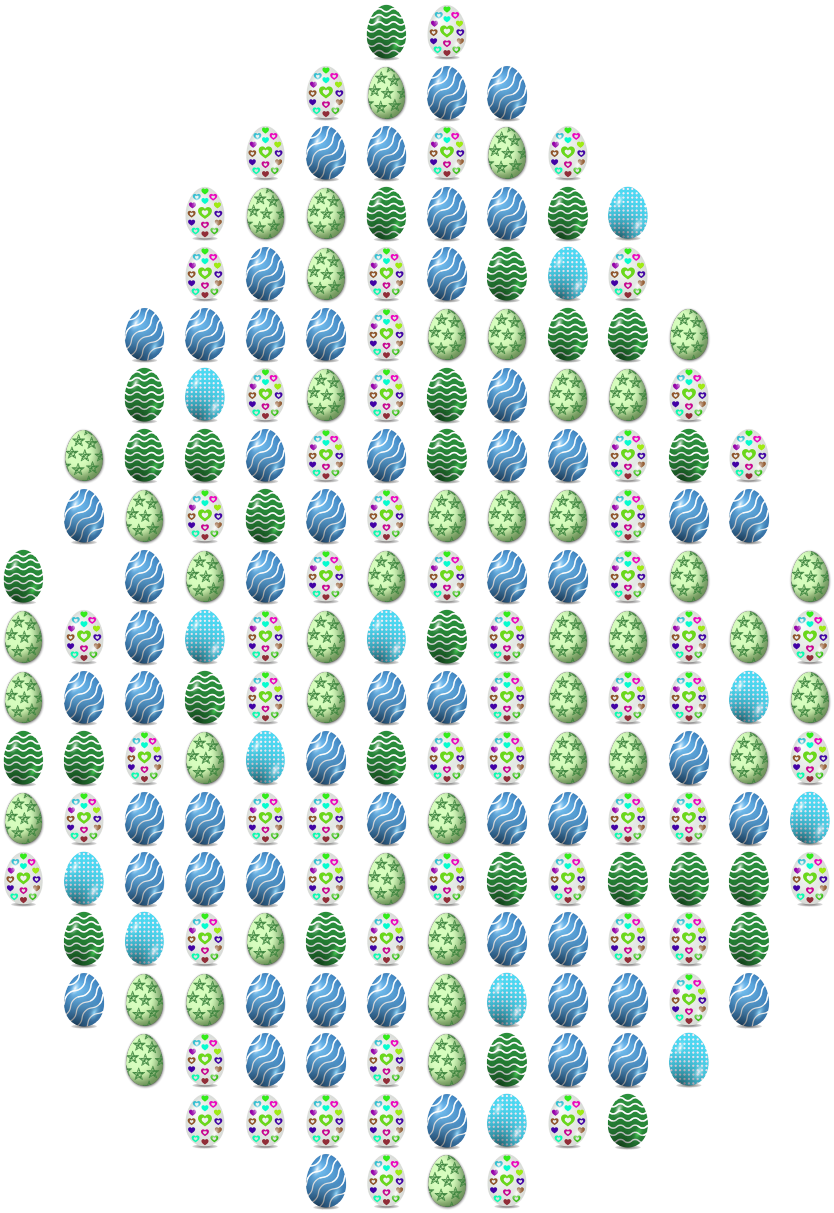

Determine the frequency, relative frequency and percentage (one place) of each item.

Item	Frequency	Relative Frequency	Percentage

Easter Egg Frequencies (D) Answers

Name: _____ Date: _____ Score: _____

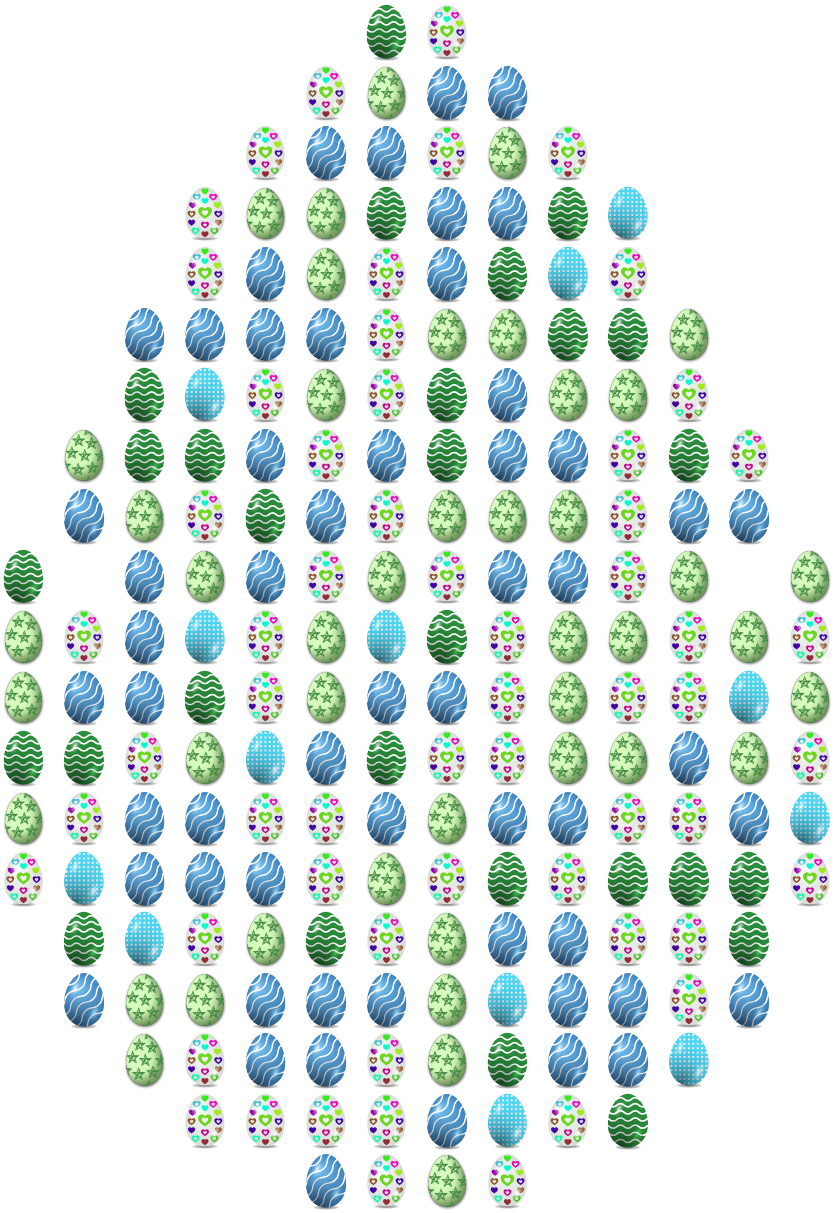

Determine the frequency, relative frequency and percentage (one place) of each item.

Item	Frequency	Relative Frequency	Percentage
	44	$44/200 = 11/50$	22%
	28	$28/200 = 7/50$	14%
	56	$56/200 = 7/25$	28%
	13	$13/200$	6.5%
	59	$59/200$	29.5%

Easter Egg Frequencies (E)

Name: _____ Date: _____ Score: _____

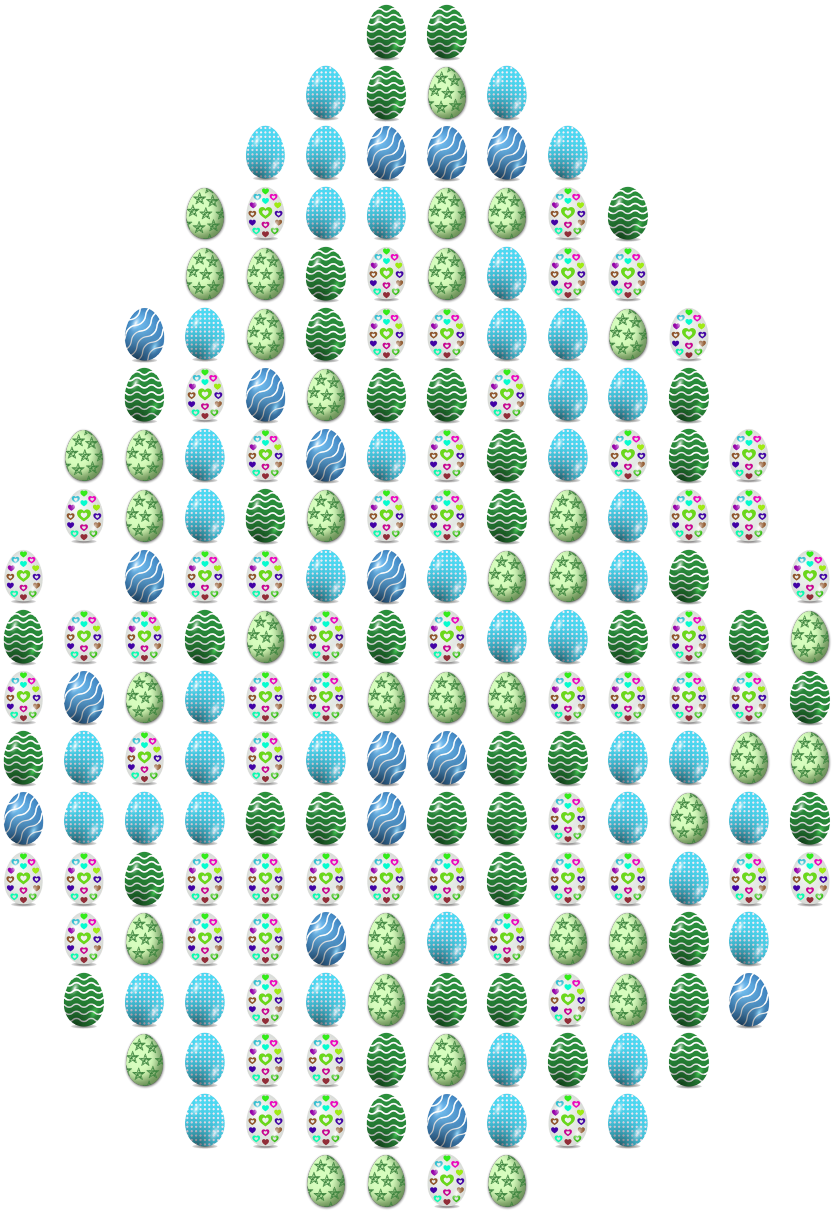

Determine the frequency, relative frequency and percentage (one place) of each item.

Item	Frequency	Relative Frequency	Percentage
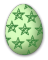			
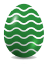			
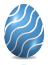			
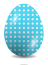			
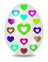			

Easter Egg Frequencies (E) Answers

Name: _____ Date: _____ Score: _____

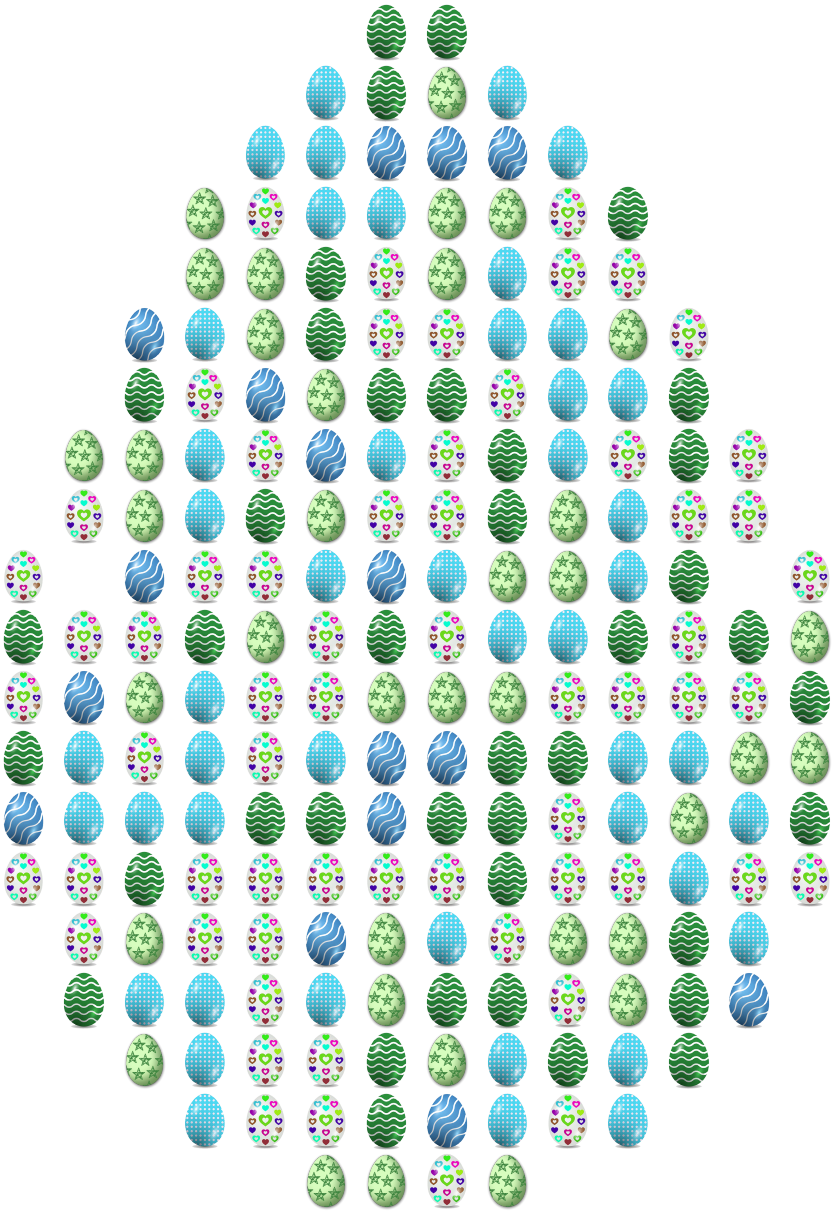

Determine the frequency, relative frequency and percentage (one place) of each item.

Item	Frequency	Relative Frequency	Percentage
	37	$37/200$	18.5%
	40	$40/200 = 1/5$	20%
	16	$16/200 = 2/25$	8%
	46	$46/200 = 23/100$	23%
	61	$61/200$	30.5%

Easter Egg Frequencies (F)

Name: _____ Date: _____ Score: _____

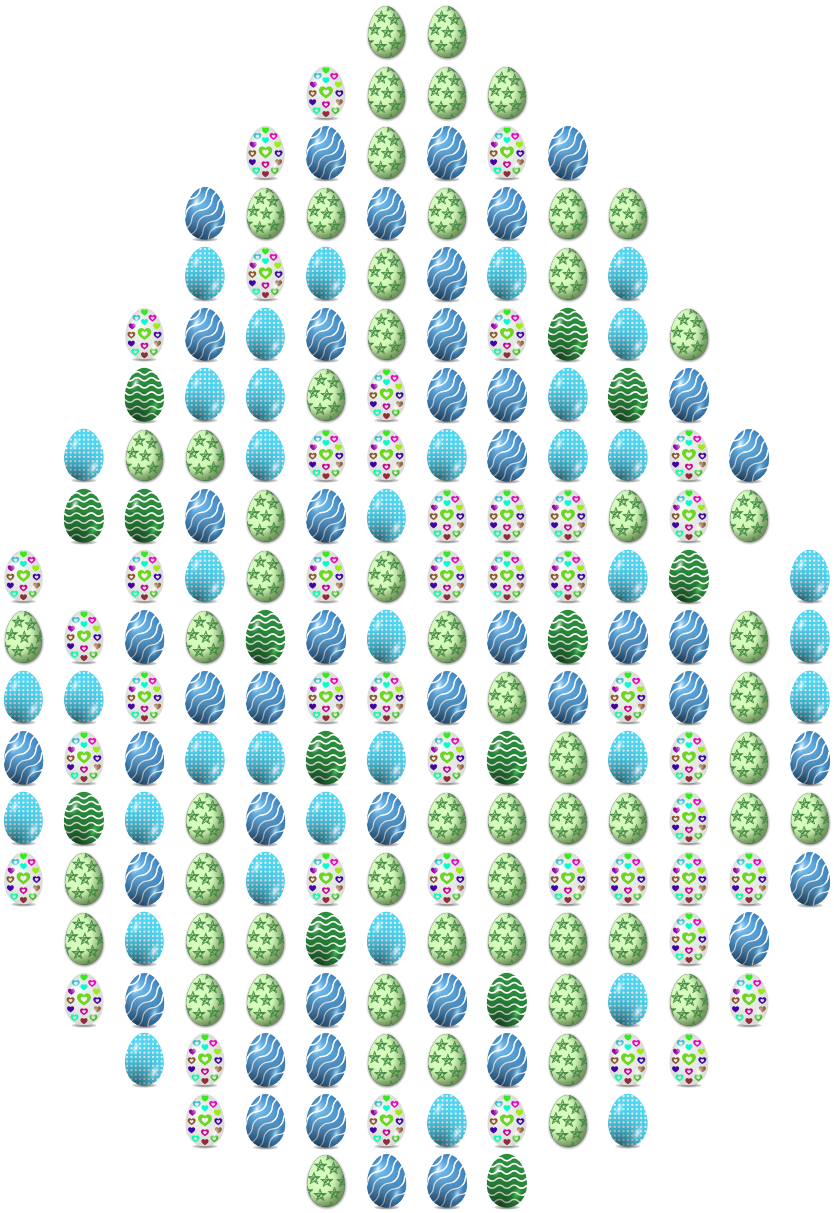

Determine the frequency, relative frequency and percentage (one place) of each item.

Item	Frequency	Relative Frequency	Percentage
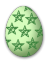			
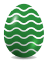			
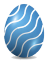			
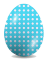			
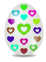			

Easter Egg Frequencies (F) Answers

Name: _____ Date: _____ Score: _____

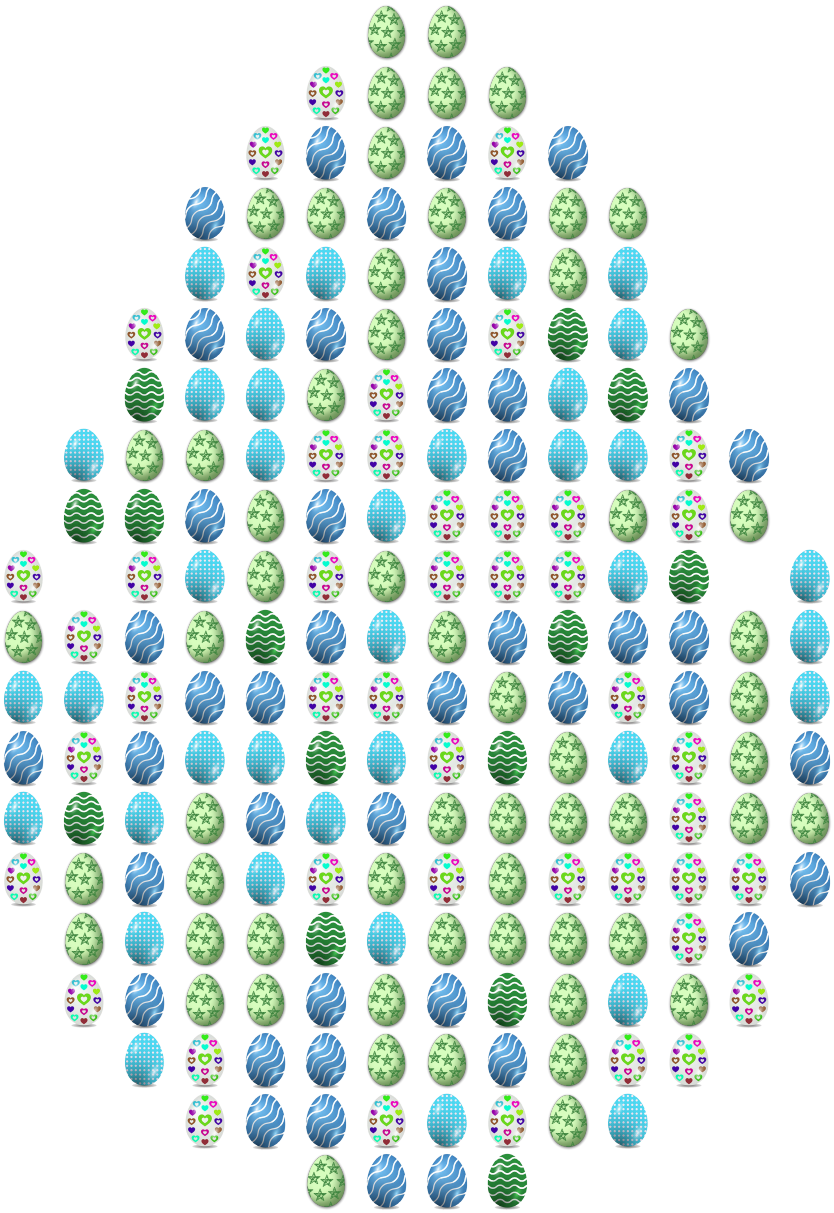

Determine the frequency, relative frequency and percentage (one place) of each item.

Item	Frequency	Relative Frequency	Percentage
	59	$59/200$	29.5%
	14	$14/200 = 7/100$	7%
	45	$45/200 = 9/40$	22.5%
	37	$37/200$	18.5%
	45	$45/200 = 9/40$	22.5%

Easter Egg Frequencies (G)

Name: _____ Date: _____ Score: _____

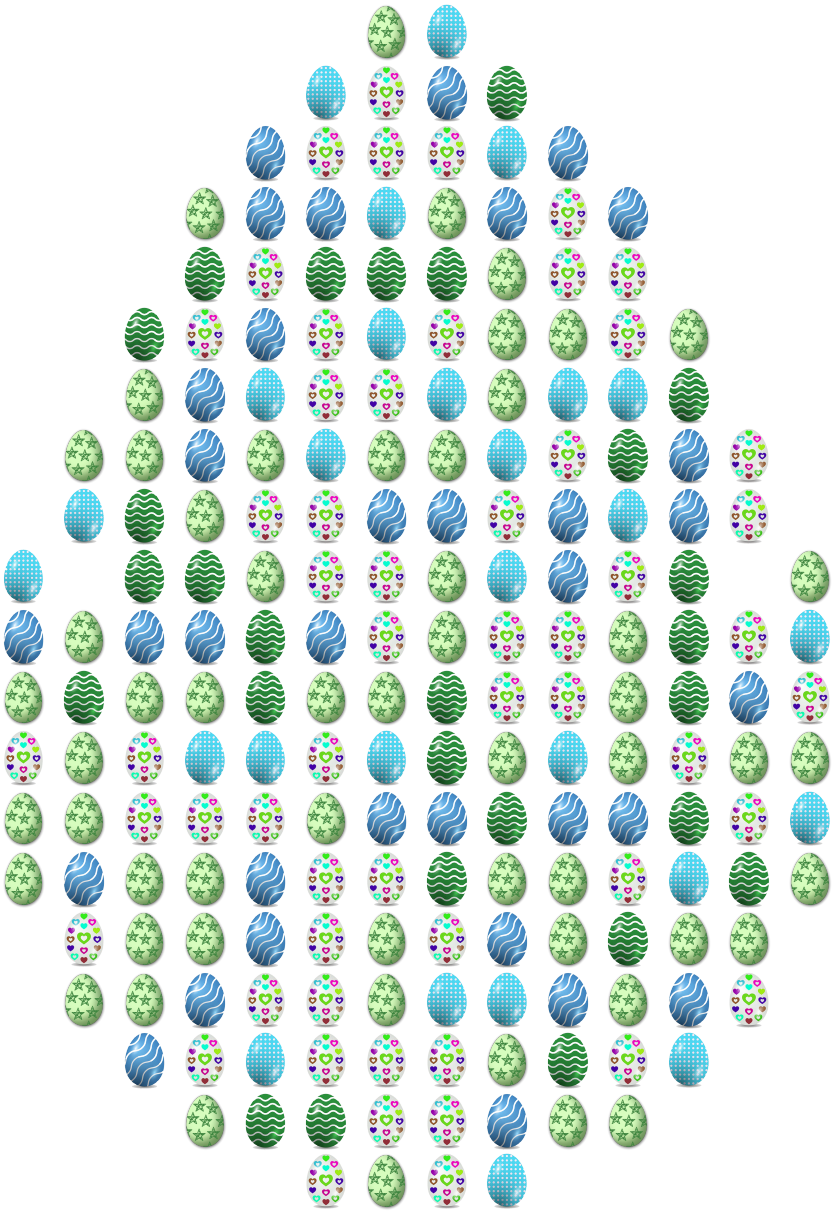

Determine the frequency, relative frequency and percentage (one place) of each item.

Item	Frequency	Relative Frequency	Percentage

Happy Easter from Math-Drills.com!

Easter Egg Frequencies (G) Answers

Name: _____ Date: _____ Score: _____

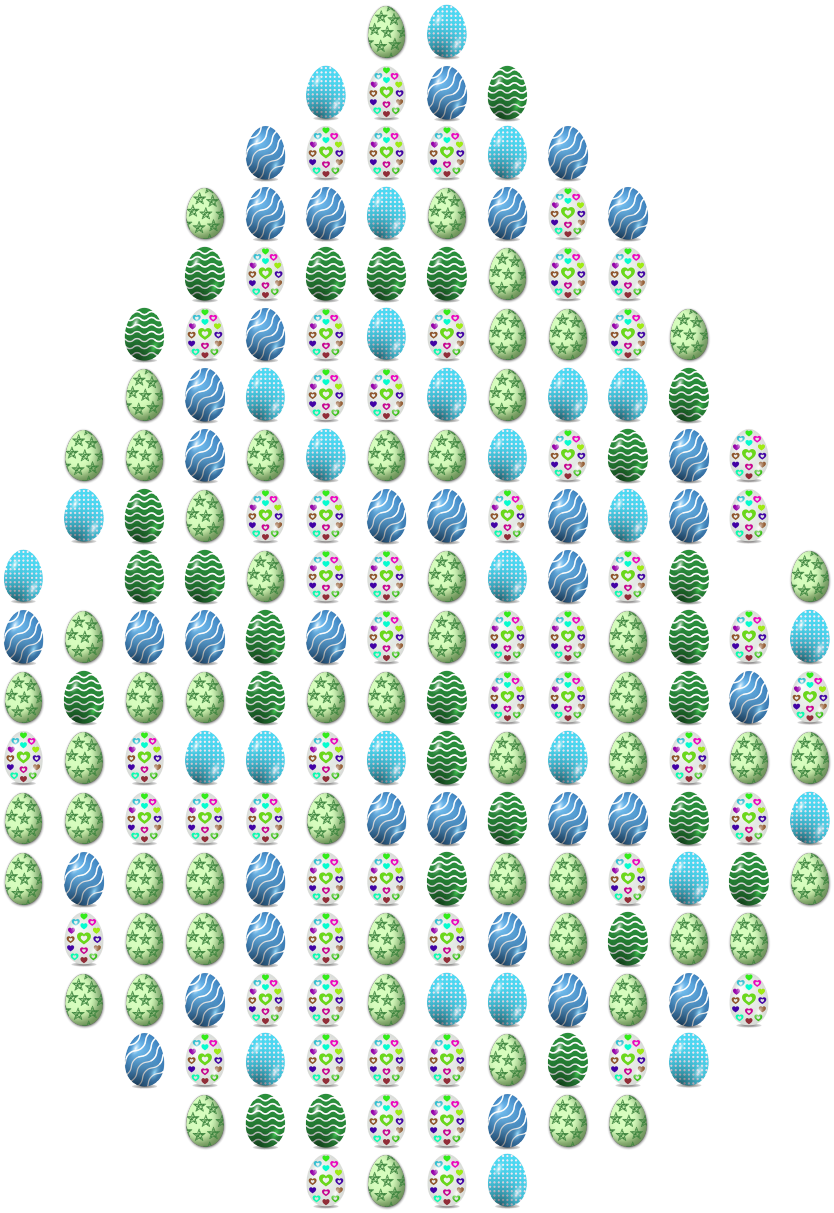

Determine the frequency, relative frequency and percentage (one place) of each item.

Item	Frequency	Relative Frequency	Percentage
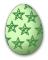	56	$56/200 = 7/25$	28%
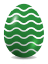	27	$27/200$	13.5%
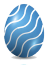	34	$34/200 = 17/100$	17%
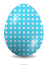	27	$27/200$	13.5%
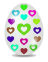	56	$56/200 = 7/25$	28%

Easter Egg Frequencies (H)

Name: _____ Date: _____ Score: _____

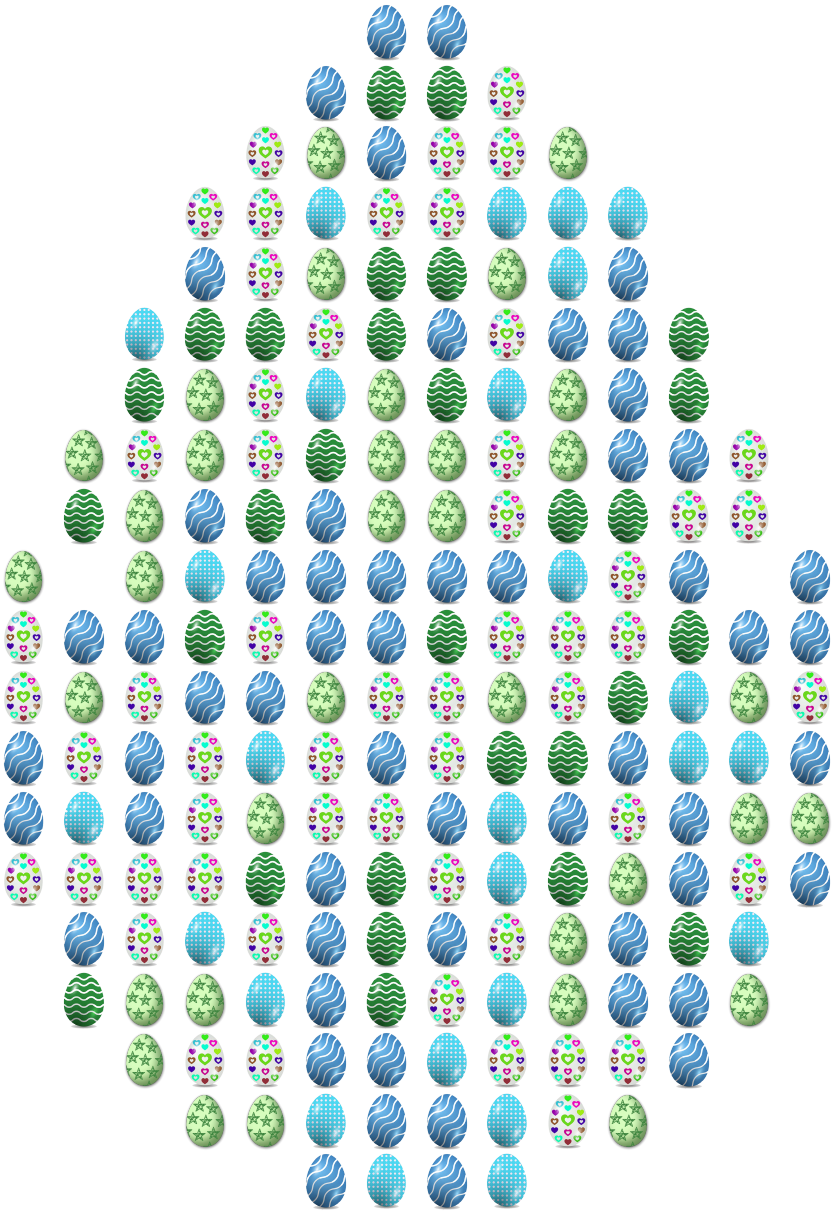

Determine the frequency, relative frequency and percentage (one place) of each item.

Item	Frequency	Relative Frequency	Percentage
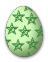			
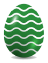			
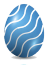			
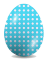			
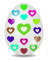			

Easter Egg Frequencies (H) Answers

Name: _____ Date: _____ Score: _____

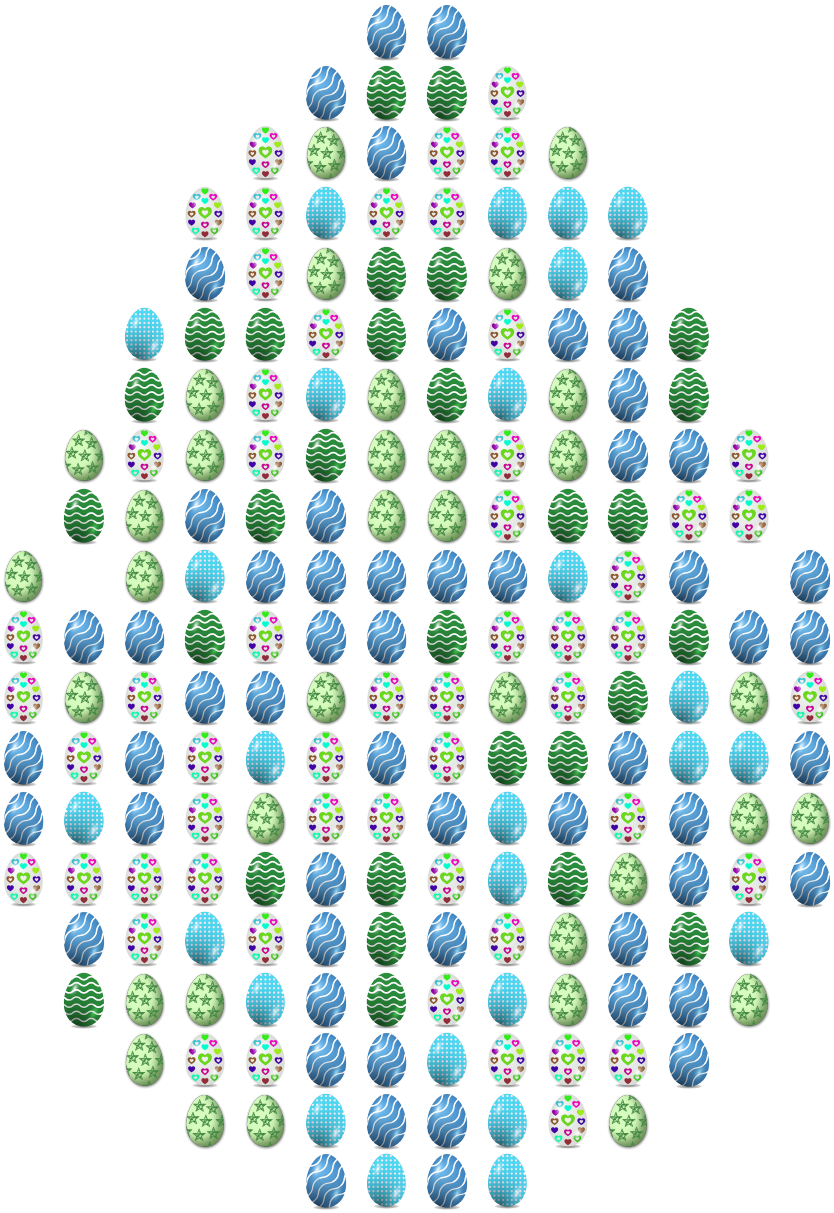

Determine the frequency, relative frequency and percentage (one place) of each item.

Item	Frequency	Relative Frequency	Percentage
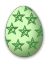	34	$34/200 = 17/100$	17%
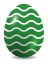	29	$29/200$	14.5%
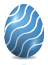	56	$56/200 = 7/25$	28%
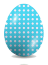	26	$26/200 = 13/100$	13%
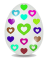	55	$55/200 = 11/40$	27.5%

Easter Egg Frequencies (I)

Name: _____ Date: _____ Score: _____

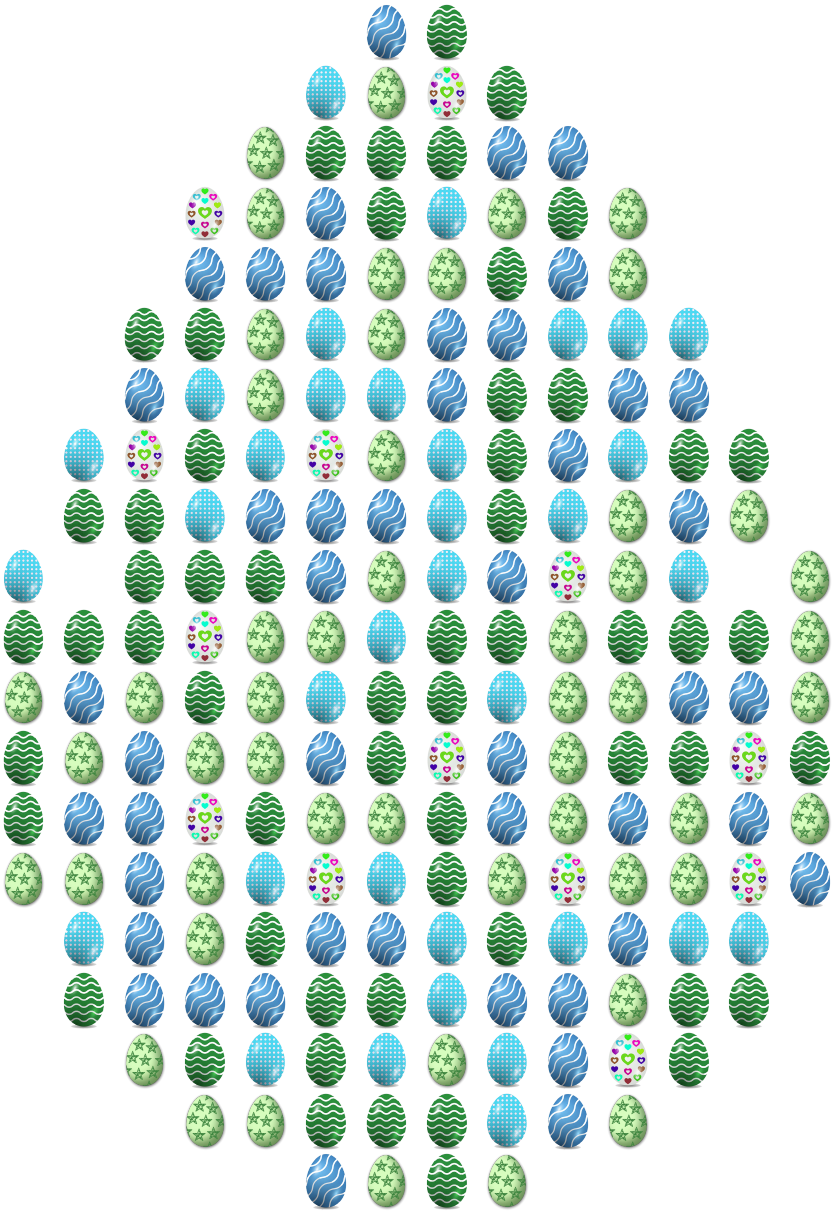

Determine the frequency, relative frequency and percentage (one place) of each item.

Item	Frequency	Relative Frequency	Percentage
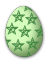			
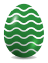			
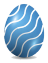			
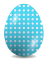			
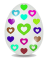			

Easter Egg Frequencies (I) Answers

Name: _____ Date: _____ Score: _____

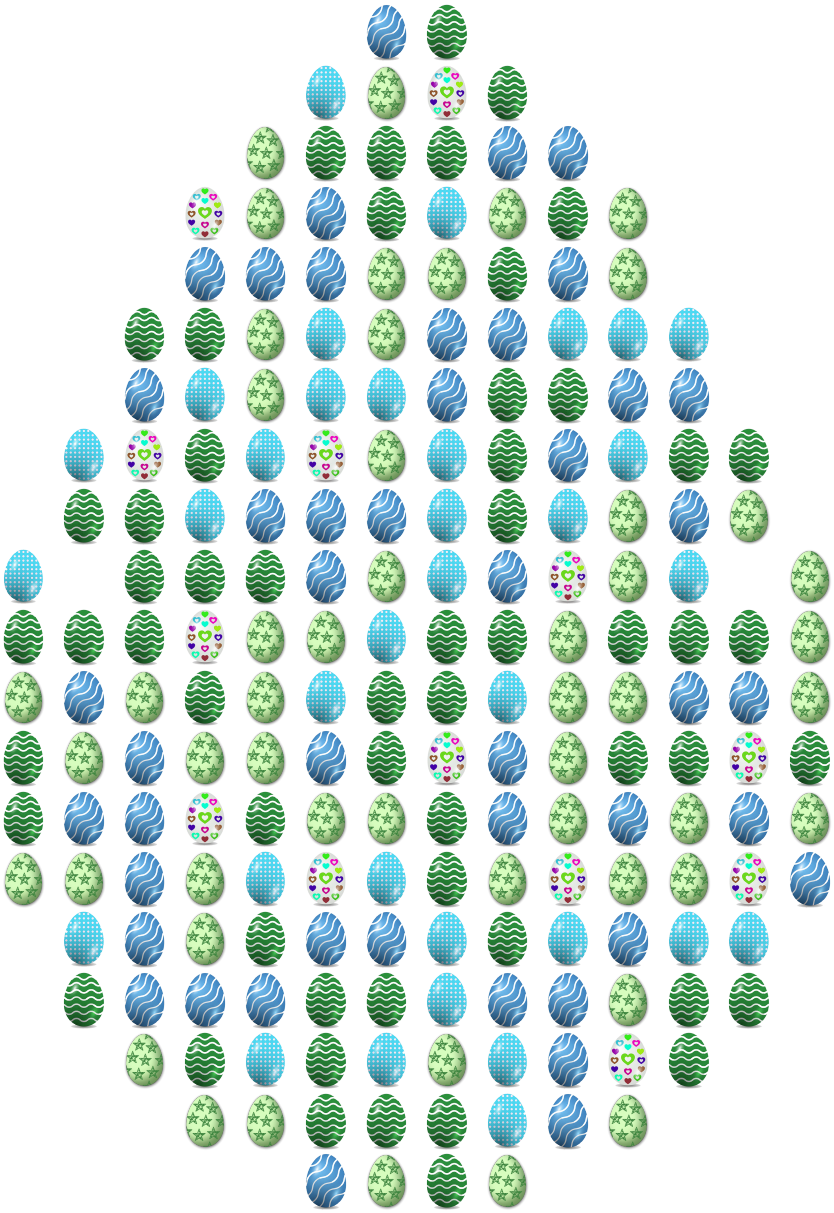

Determine the frequency, relative frequency and percentage (one place) of each item.

Item	Frequency	Relative Frequency	Percentage
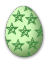	51	$51/200$	25.5%
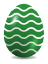	56	$56/200 = 7/25$	28%
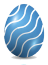	46	$46/200 = 23/100$	23%
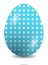	34	$34/200 = 17/100$	17%
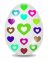	13	$13/200$	6.5%

Easter Egg Frequencies (J)

Name: _____ Date: _____ Score: _____

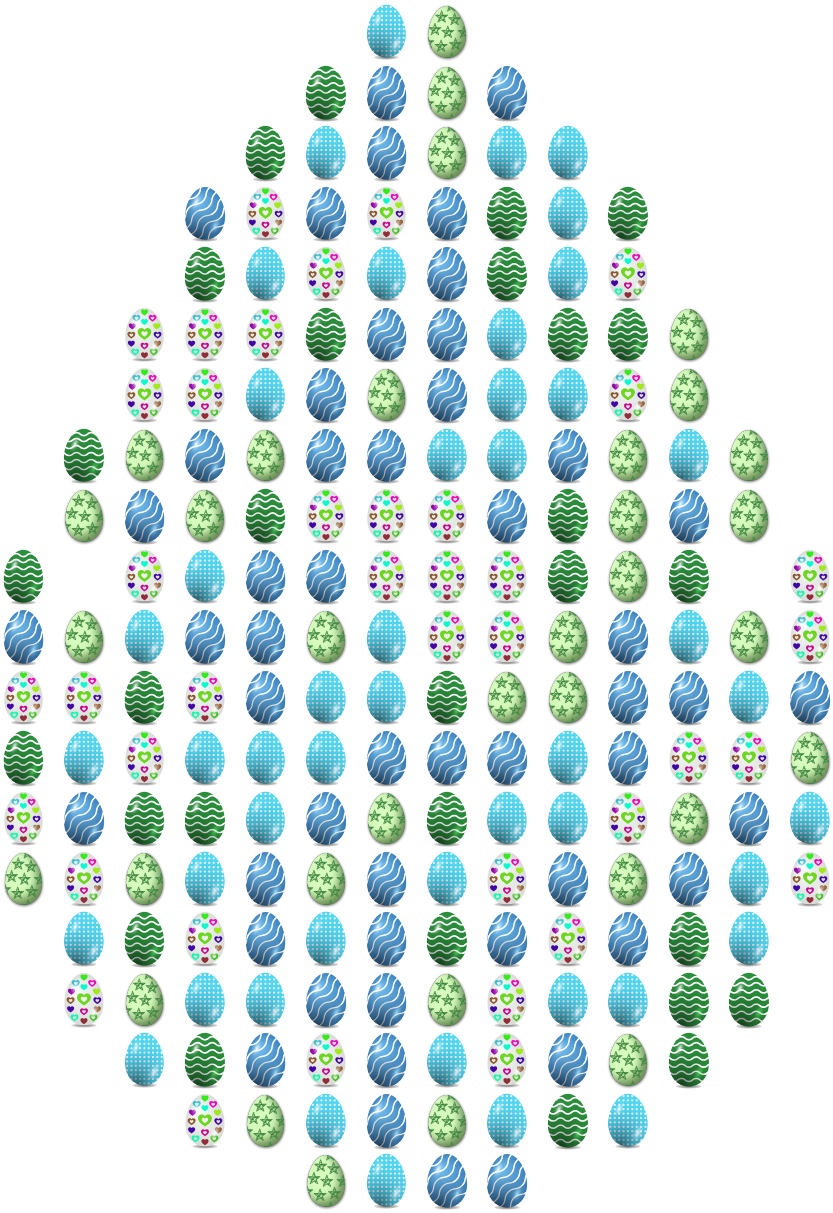

Determine the frequency, relative frequency and percentage (one place) of each item.

Item	Frequency	Relative Frequency	Percentage

Happy Easter from Math-Drills.com!

Easter Egg Frequencies (J) Answers

Name: _____ Date: _____ Score: _____

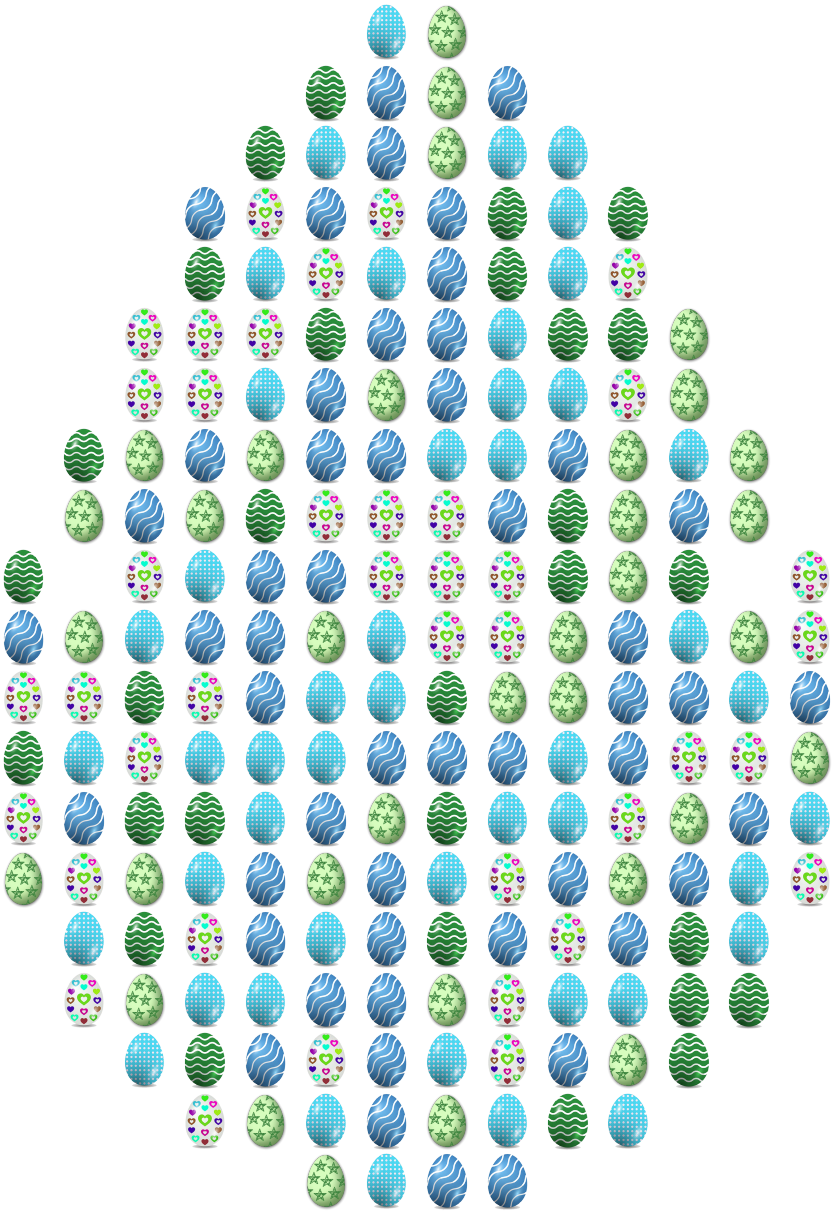

Determine the frequency, relative frequency and percentage (one place) of each item.

Item	Frequency	Relative Frequency	Percentage
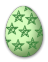	34	$^{34}/_{200} = {}^{17}/_{100}$	17%
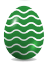	29	$^{29}/_{200}$	14.5%
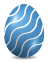	51	$^{51}/_{200}$	25.5%
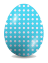	47	$^{47}/_{200}$	23.5%
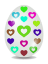	39	$^{39}/_{200}$	19.5%