Easter Item Frequencies (A)

Name: _____ Date: _____ Score: _____

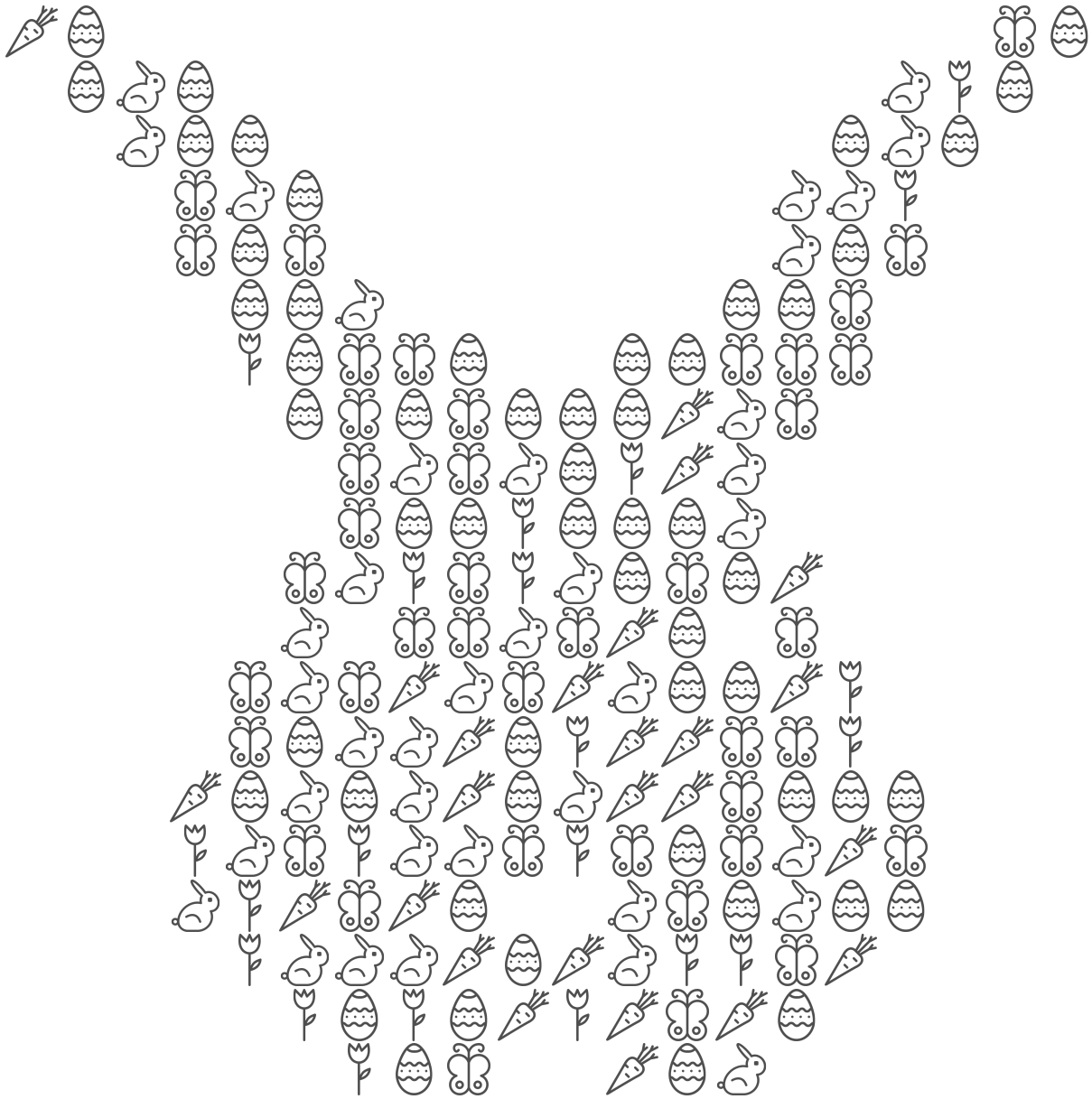

Determine the frequency, relative frequency and percentage (one place) of each item.

Item	Frequency	Relative Frequency	Percentage

Happy Easter from Math-Drills.com!

Easter Item Frequencies (A) Answers

Name: _____ Date: _____ Score: _____

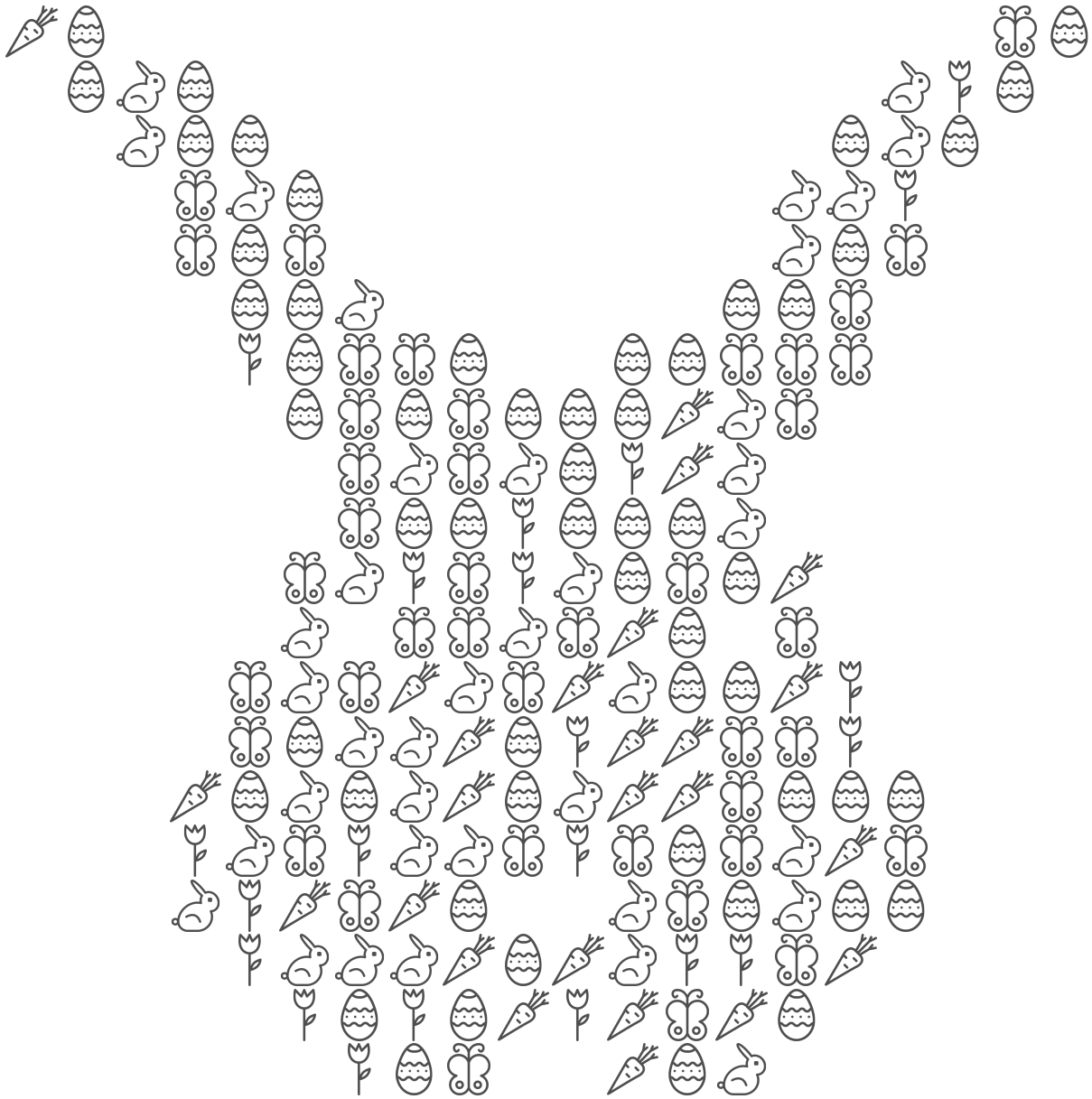

Determine the frequency, relative frequency and percentage (one place) of each item.

Item	Frequency	Relative Frequency	Percentage
	41	$41/180$	22.8%
	25	$25/180 = 5/36$	13.9%
	55	$55/180 = 11/36$	30.6%
	38	$38/180 = 19/90$	21.1%
	21	$21/180 = 7/60$	11.7%