Easter Item Frequencies (B)

Name: _____ Date: _____ Score: _____

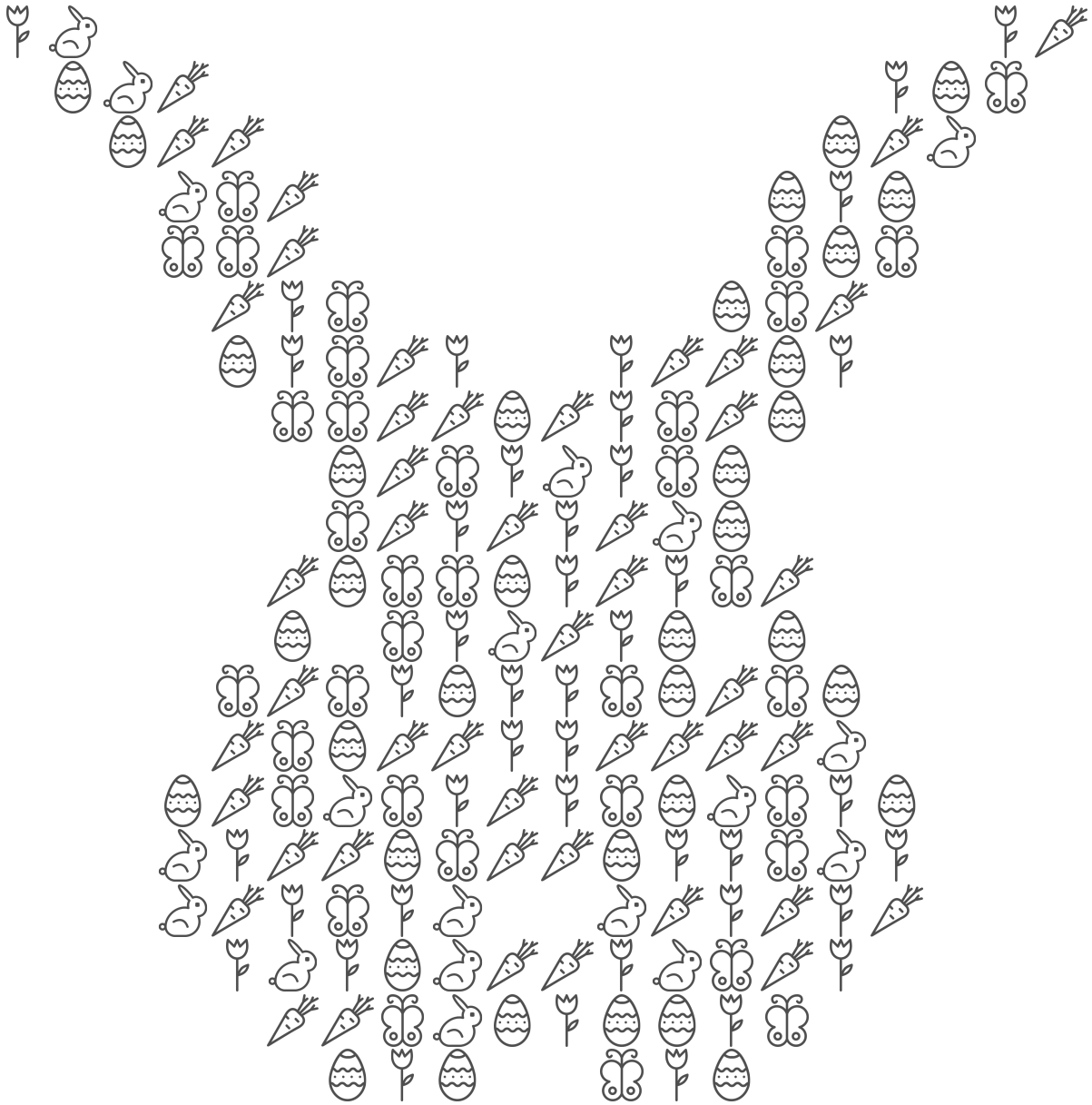

Determine the frequency, relative frequency and percentage (one place) of each item.

Item	Frequency	Relative Frequency	Percentage

Happy Easter from Math-Drills.com!

Easter Item Frequencies (B) Answers

Name: _____ Date: _____ Score: _____

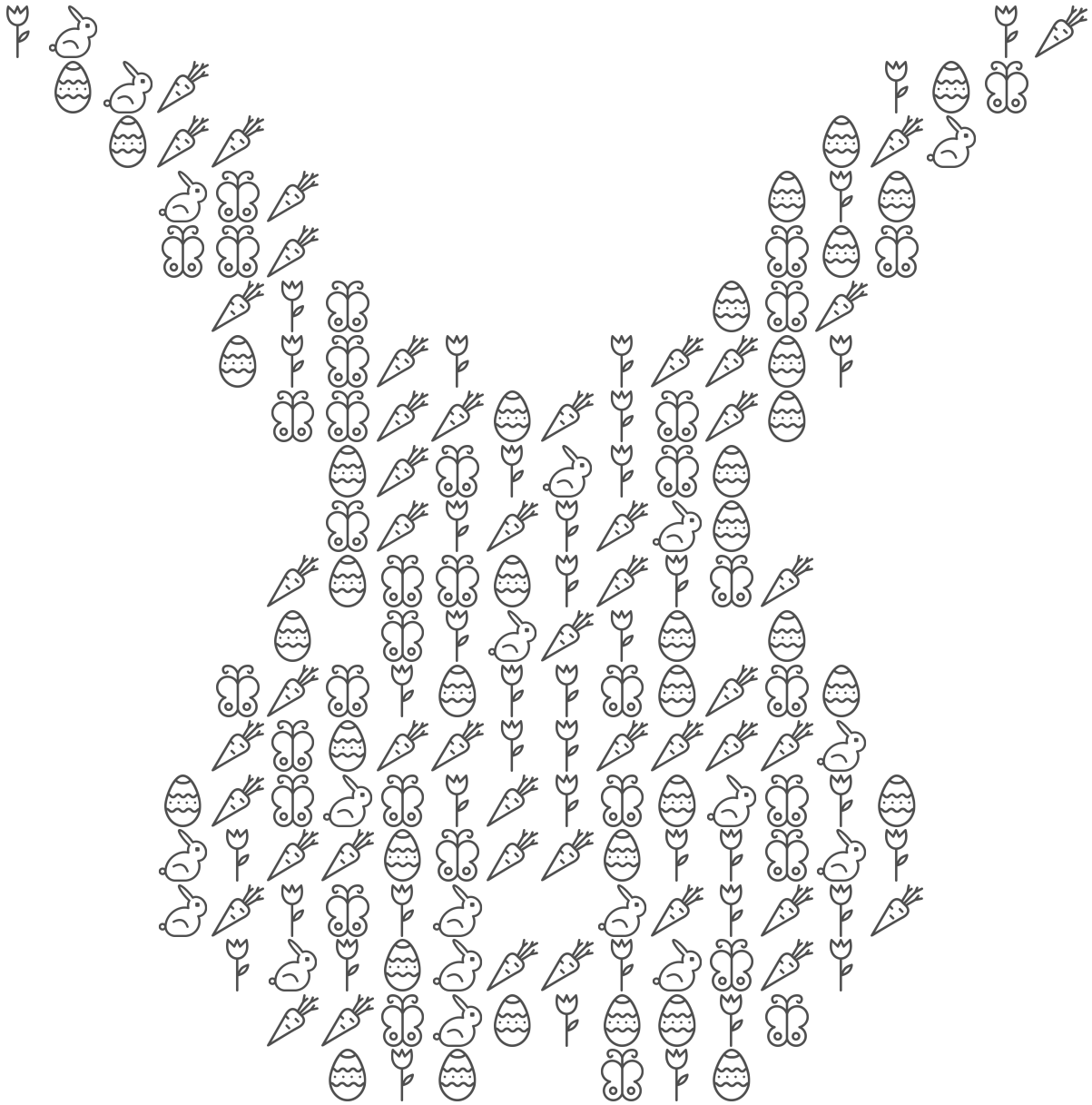

Determine the frequency, relative frequency and percentage (one place) of each item.

Item	Frequency	Relative Frequency	Percentage
	35	$35/180 = 7/36$	19.4%
	48	$48/180 = 4/15$	26.7%
	36	$36/180 = 1/5$	20%
	19	$19/180$	10.6%
	42	$42/180 = 7/30$	23.3%