Easter Item Frequencies (C)

Name: _____ Date: _____ Score: _____

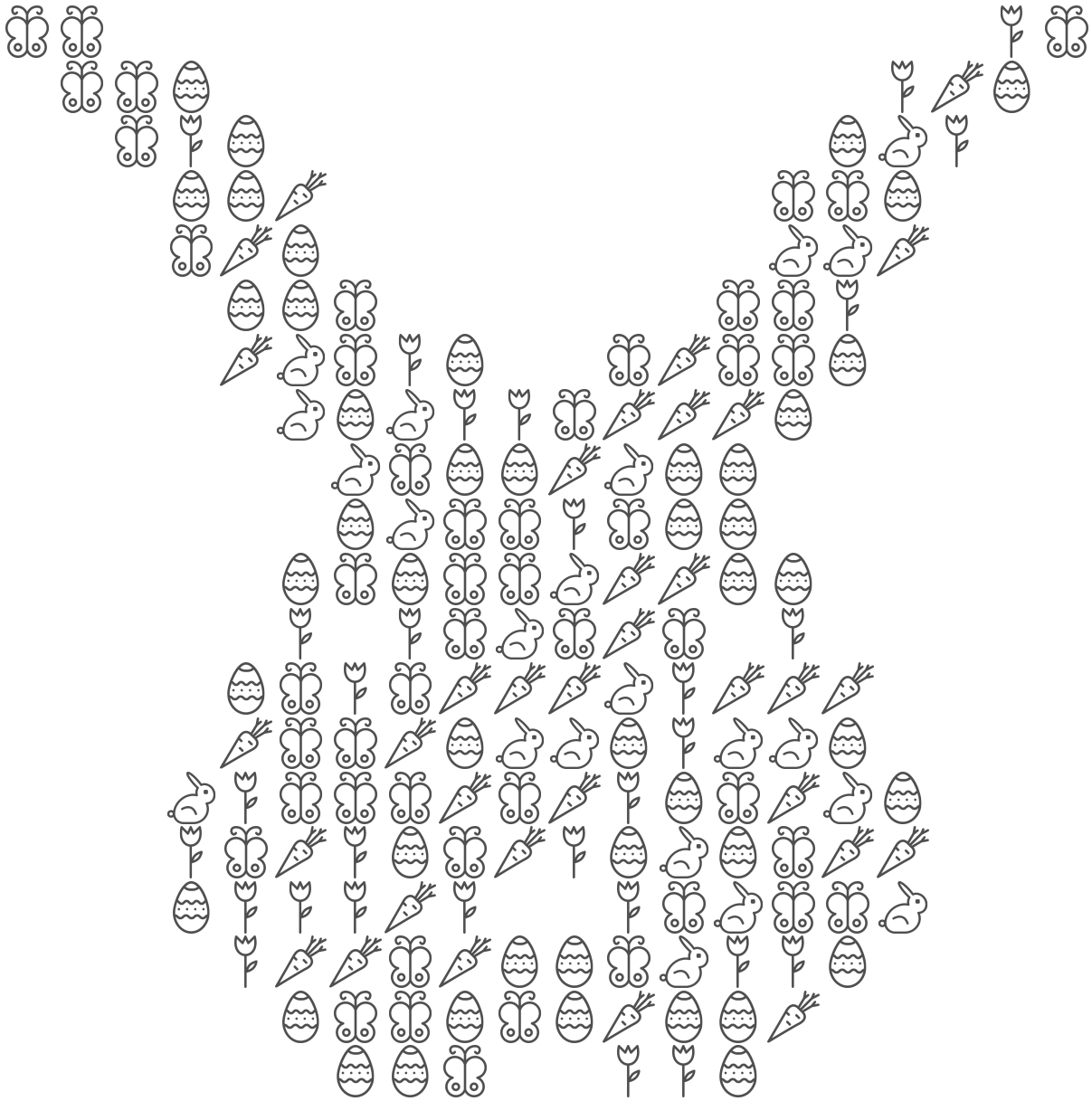

Determine the frequency, relative frequency and percentage (one place) of each item.

Item	Frequency	Relative Frequency	Percentage

Happy Easter from Math-Drills.com!

Easter Item Frequencies (C) Answers

Name: _____ Date: _____ Score: _____

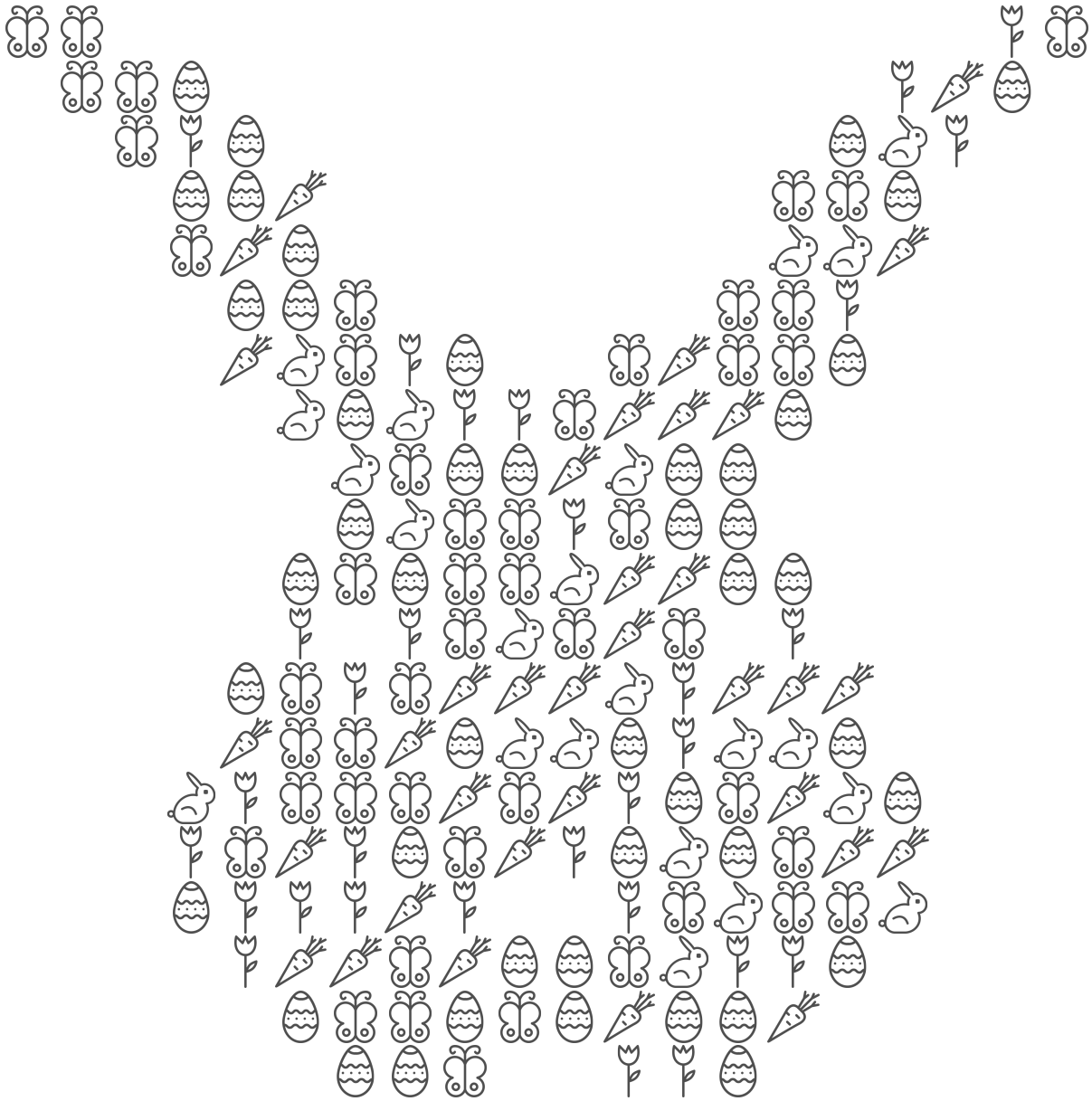

Determine the frequency, relative frequency and percentage (one place) of each item.

Item	Frequency	Relative Frequency	Percentage
	48	$48/180 = 4/15$	26.7%
	34	$34/180 = 17/90$	18.9%
	46	$46/180 = 23/90$	25.6%
	22	$22/180 = 11/90$	12.2%
	30	$30/180 = 1/6$	16.7%