Easter Item Frequencies (D)

Name: _____ Date: _____ Score: _____

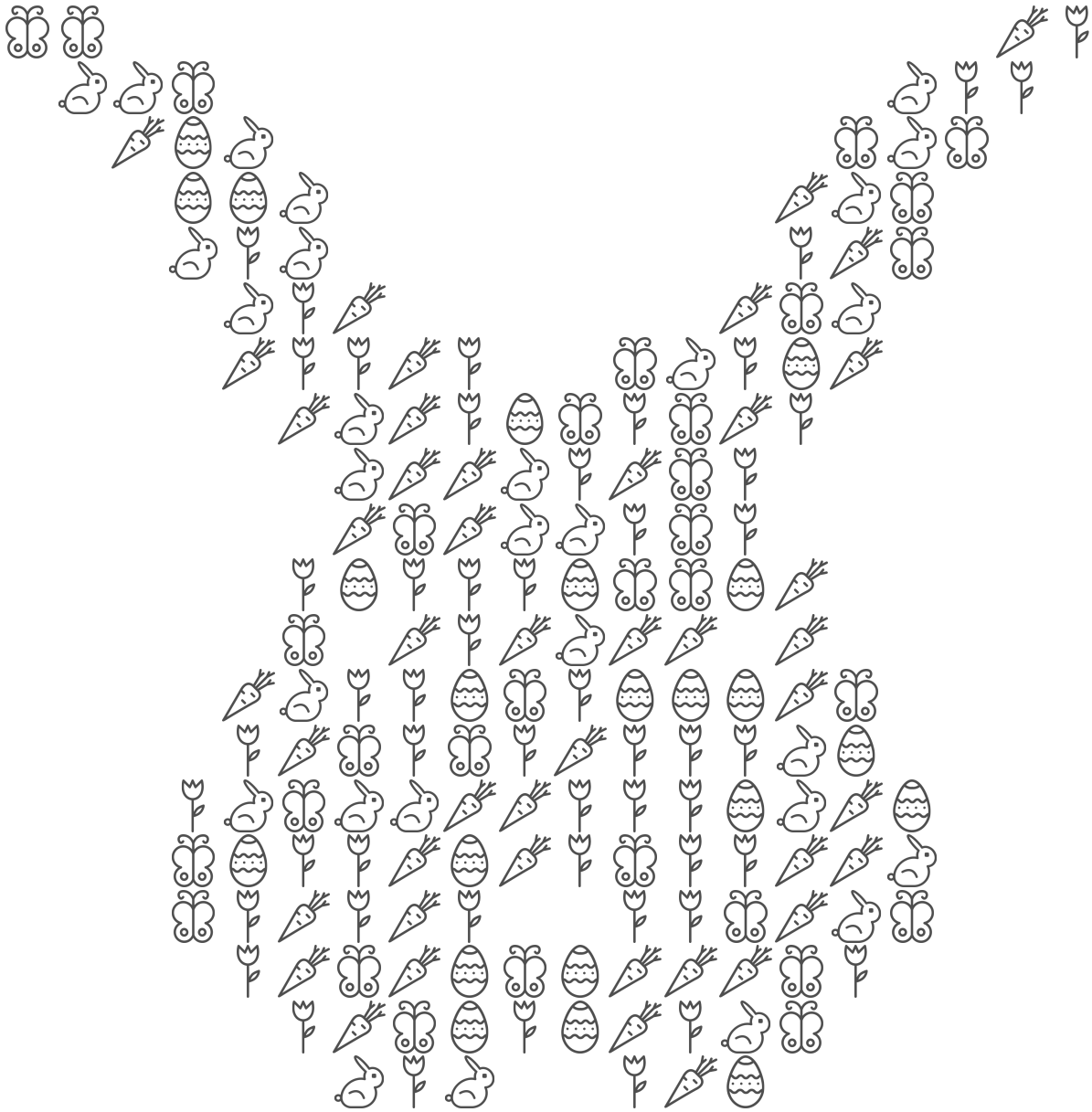

Determine the frequency, relative frequency and percentage (one place) of each item.

Item	Frequency	Relative Frequency	Percentage

Happy Easter from Math-Drills.com!

Easter Item Frequencies (D) Answers

Name: _____ Date: _____ Score: _____

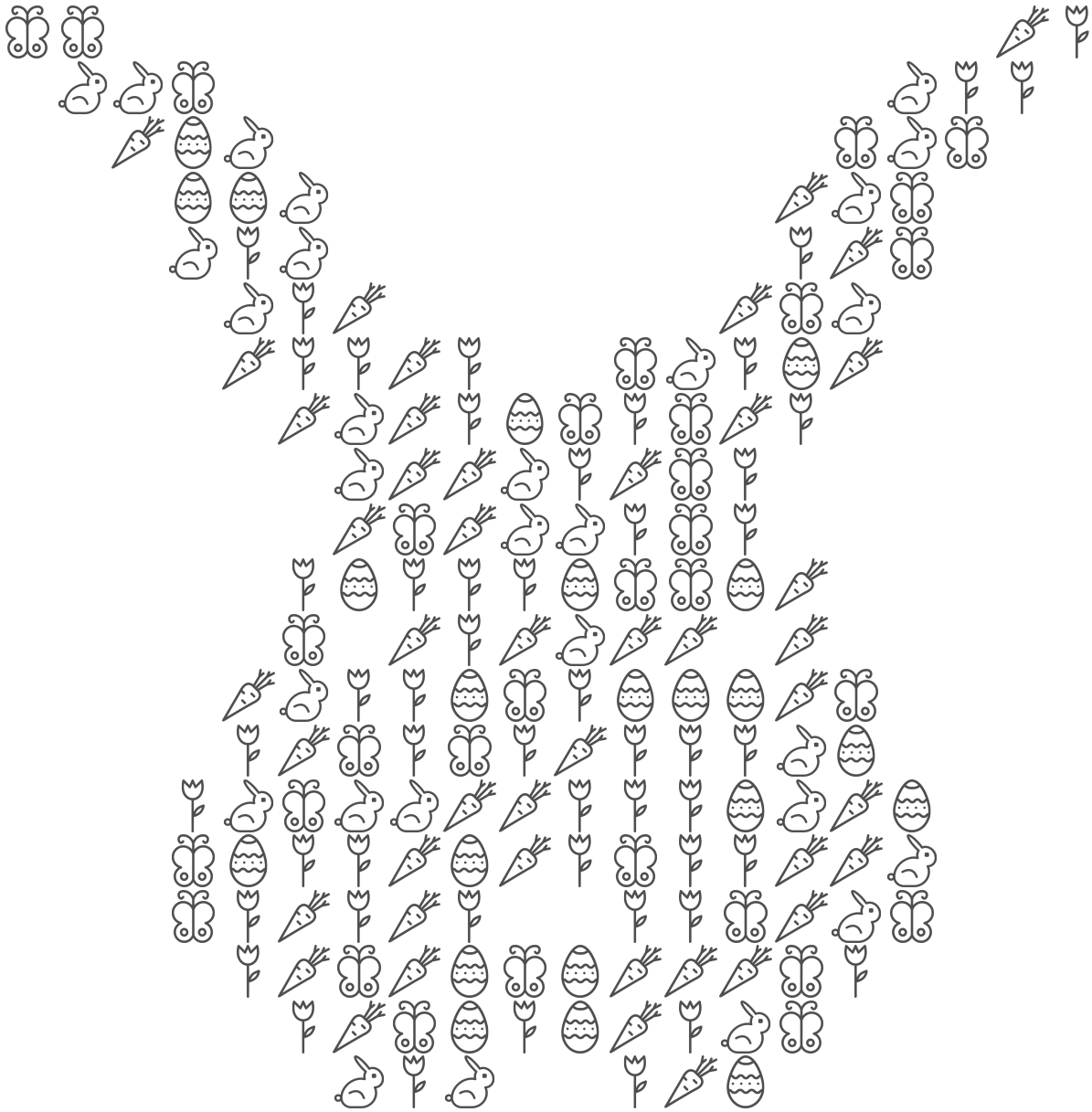

Determine the frequency, relative frequency and percentage (one place) of each item.

Item	Frequency	Relative Frequency	Percentage
	32	$32/180 = 8/45$	17.8%
	45	$45/180 = 1/4$	25%
	22	$22/180 = 11/90$	12.2%
	29	$29/180$	16.1%
	52	$52/180 = 13/45$	28.9%