# Easter Item Frequencies (E)

Name: _____ Date: _____ Score: _____

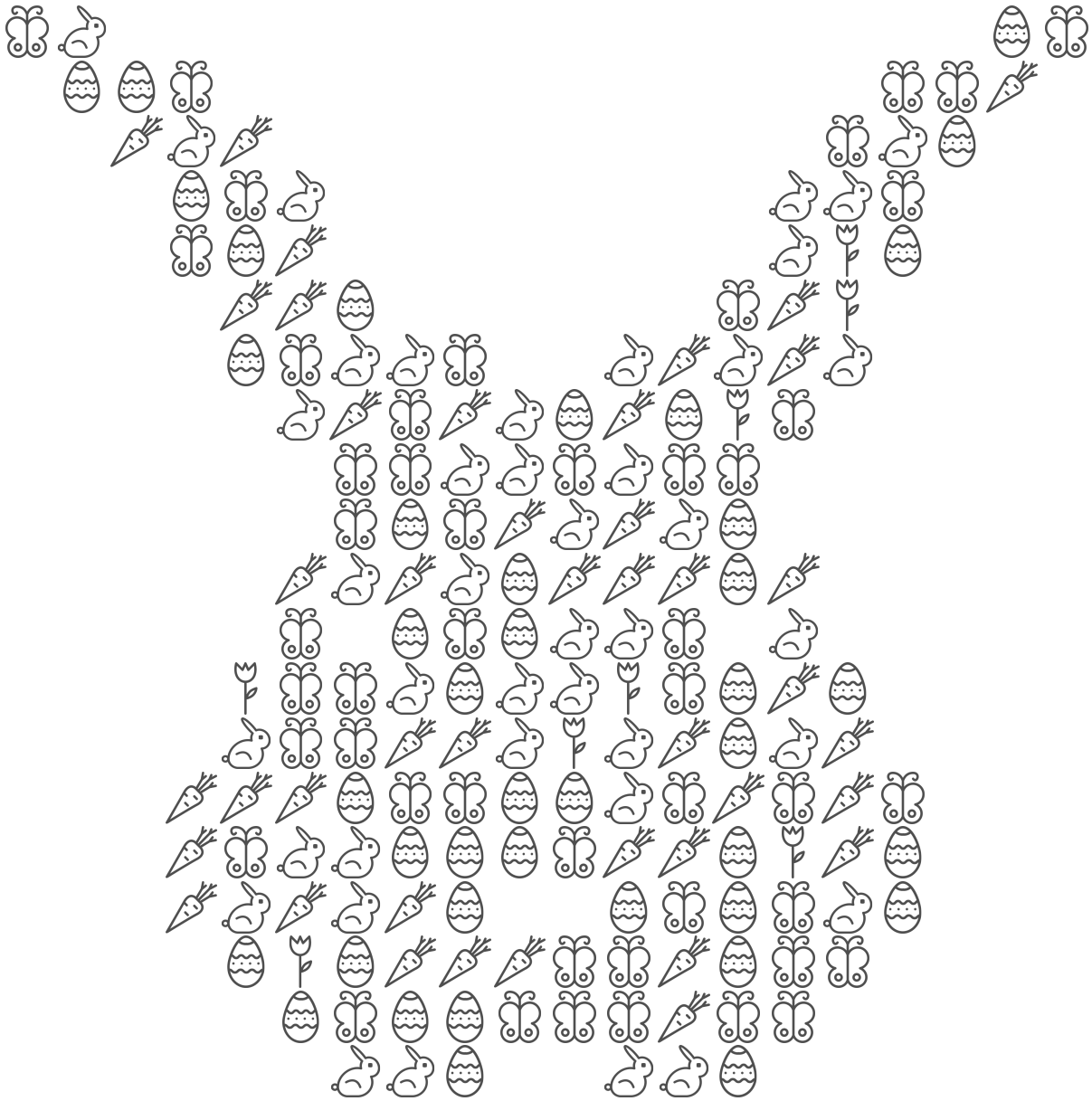

Determine the frequency, relative frequency and percentage (one place) of each item.

| Item | Frequency | Relative Frequency | Percentage |
|---|---|---|---|
| | | | |
| | | | |
| | | | |
| | | | |
| | | | |

**Happy Easter from Math-Drills.com!**

# Easter Item Frequencies (E) Answers

Name: _____ Date: _____ Score: _____

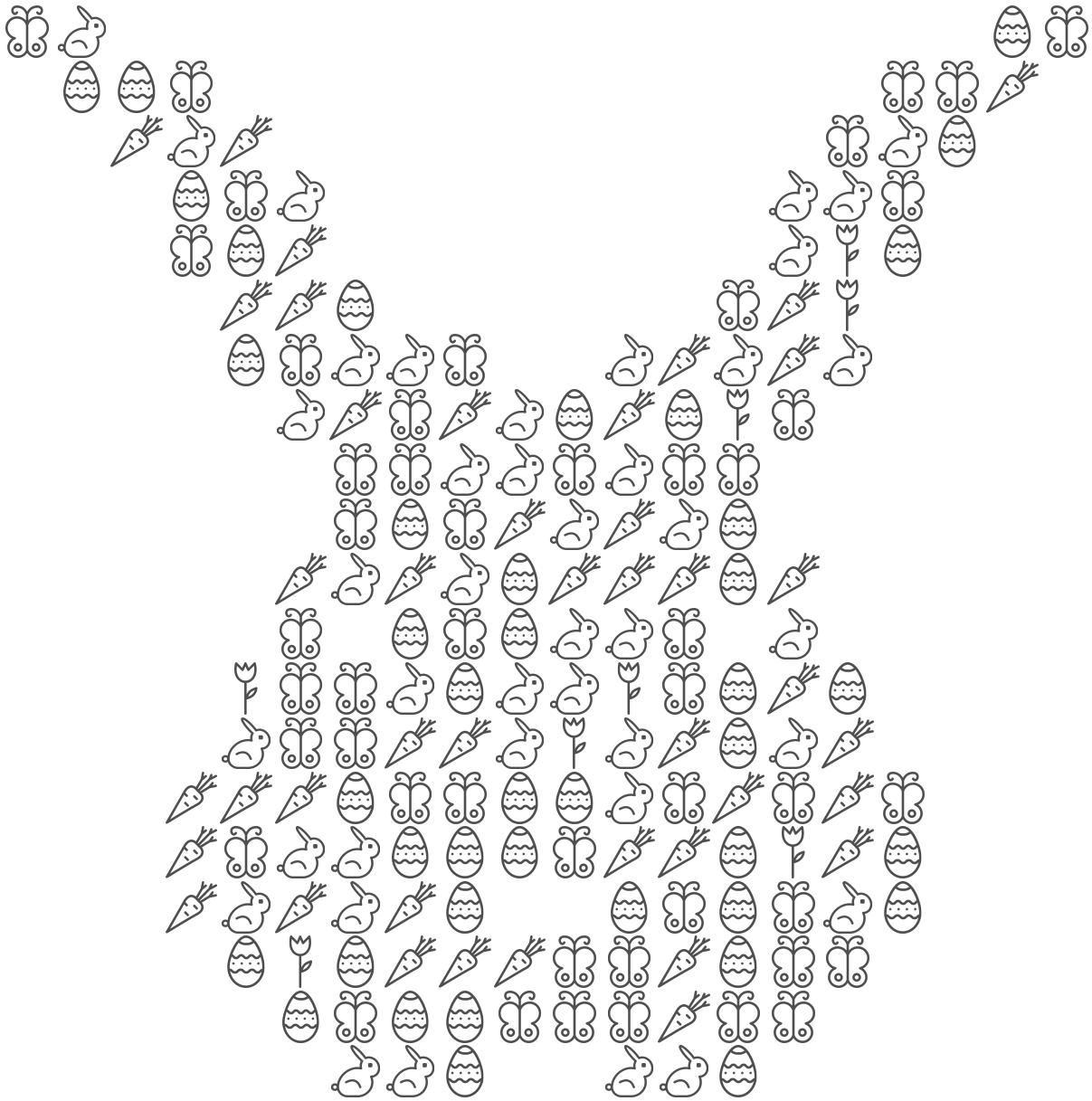

Determine the frequency, relative frequency and percentage (one place) of each item.

| Item | Frequency | Relative Frequency | Percentage |
|---|---|---|---|
| | 48 | $48/180 = 4/15$ | 26.7% |
| | 42 | $42/180 = 7/30$ | 23.3% |
| | 41 | $41/180$ | 22.8% |
| | 41 | $41/180$ | 22.8% |
| | 8 | $8/180 = 2/45$ | 4.4% |

**Happy Easter from Math-Drills.com!**