Easter Item Frequencies (E)

Name: _____ Date: _____ Score: _____

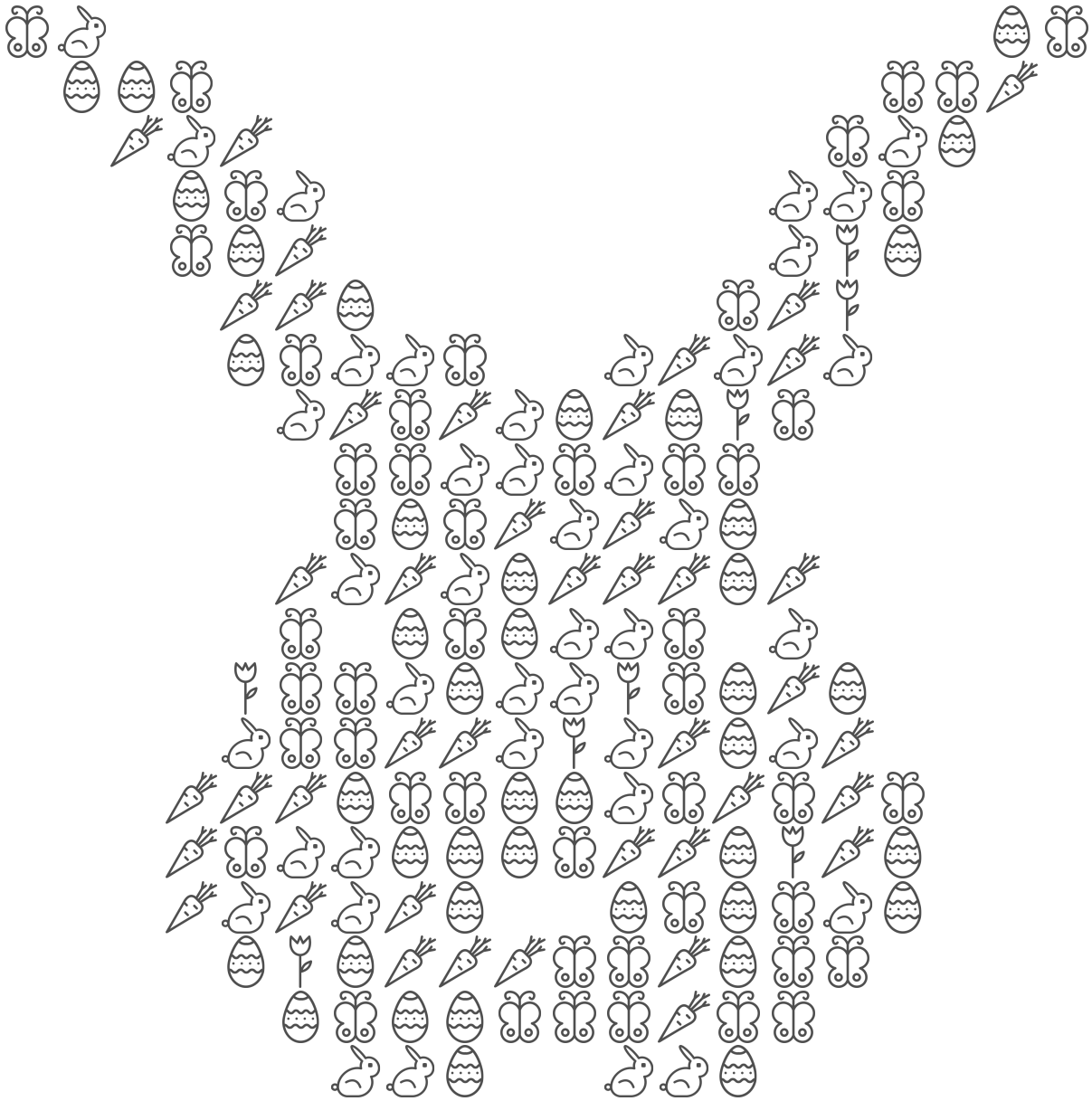

Determine the frequency, relative frequency and percentage (one place) of each item.

Item	Frequency	Relative Frequency	Percentage

Happy Easter from Math-Drills.com!