Easter Item Frequencies (F)

Name: _____ Date: _____ Score: _____

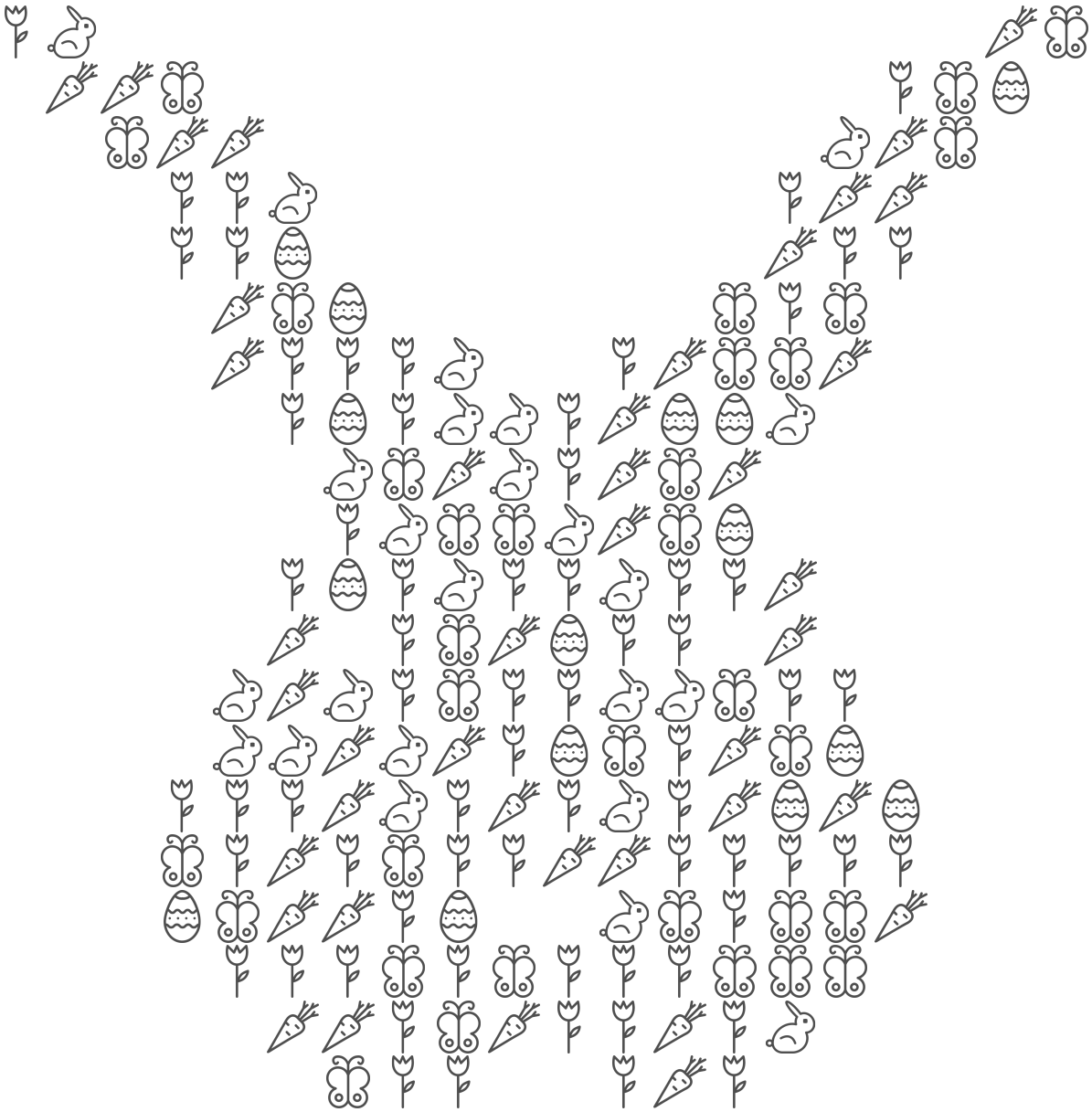

Determine the frequency, relative frequency and percentage (one place) of each item.

Item	Frequency	Relative Frequency	Percentage

Happy Easter from Math-Drills.com!

Easter Item Frequencies (F) Answers

Name: _____ Date: _____ Score: _____

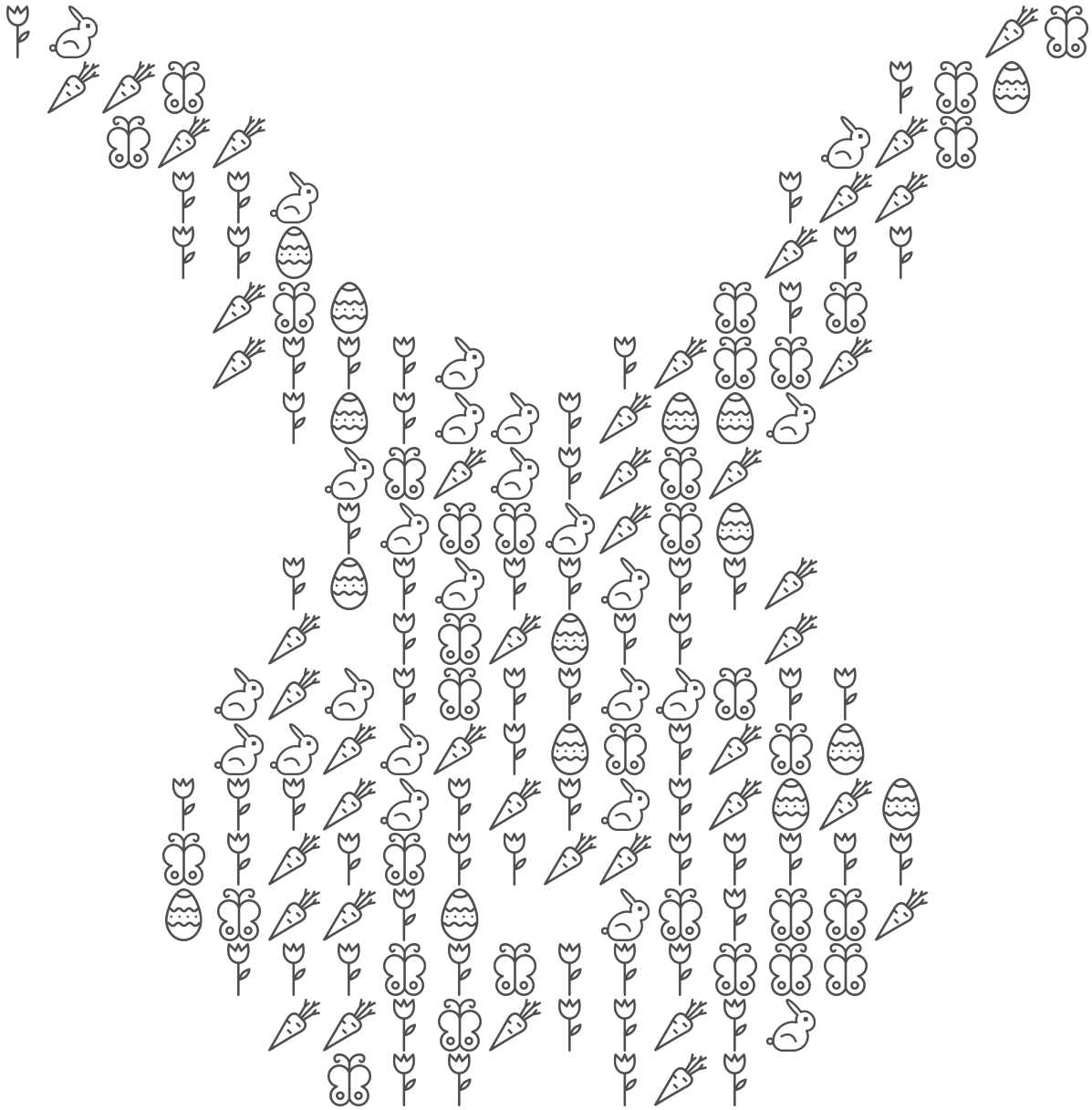

Determine the frequency, relative frequency and percentage (one place) of each item.

Item	Frequency	Relative Frequency	Percentage
	33	$33/180 = 11/60$	18.3%
	41	$41/180$	22.8%
	15	$15/180 = 1/12$	8.3%
	24	$24/180 = 2/15$	13.3%
	67	$67/180$	37.2%