Easter Item Frequencies (G)

Name: _____ Date: _____ Score: _____

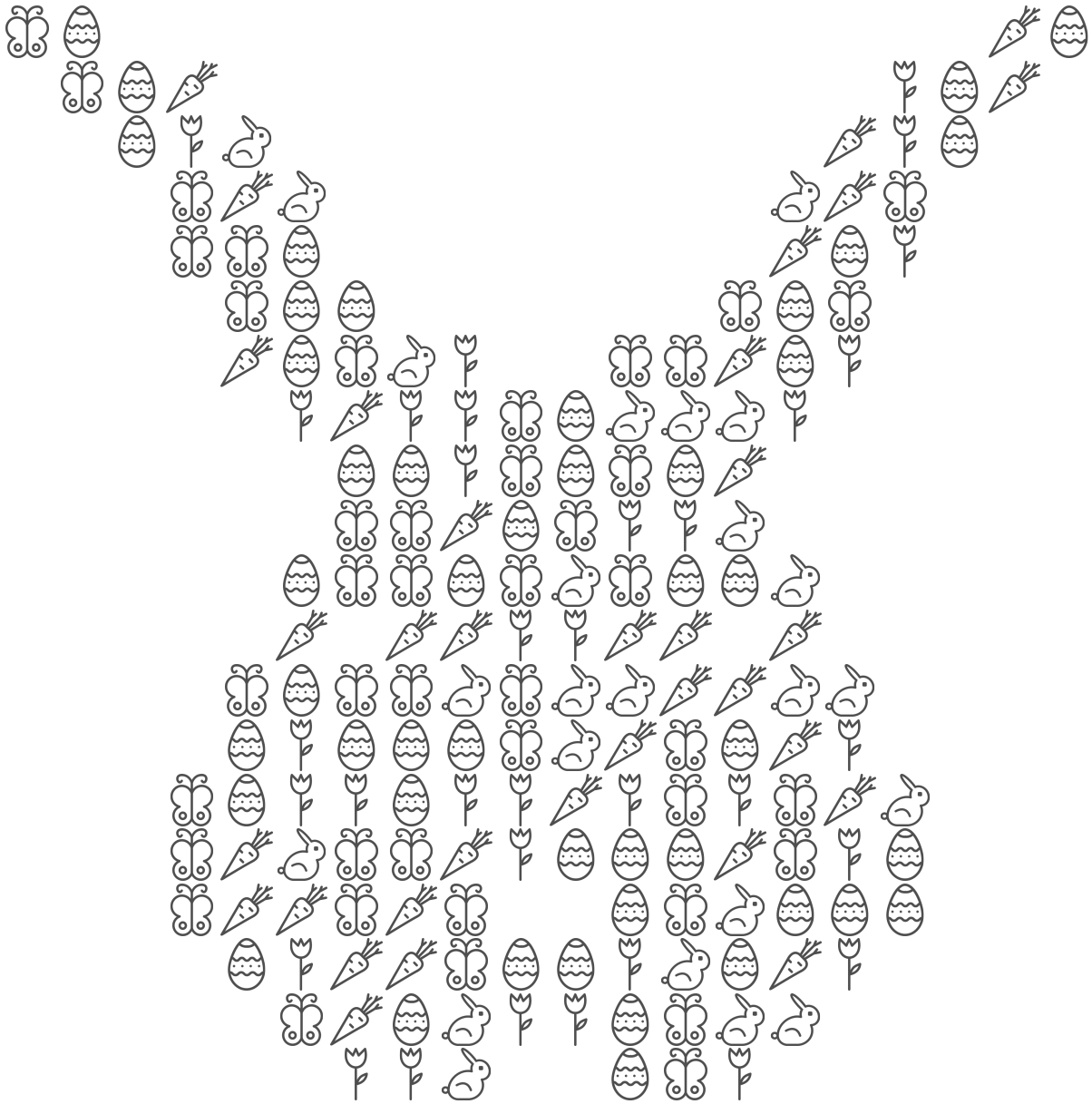

Determine the frequency, relative frequency and percentage (one place) of each item.

Item	Frequency	Relative Frequency	Percentage

Happy Easter from Math-Drills.com!

Easter Item Frequencies (G) Answers

Name: _____ Date: _____ Score: _____

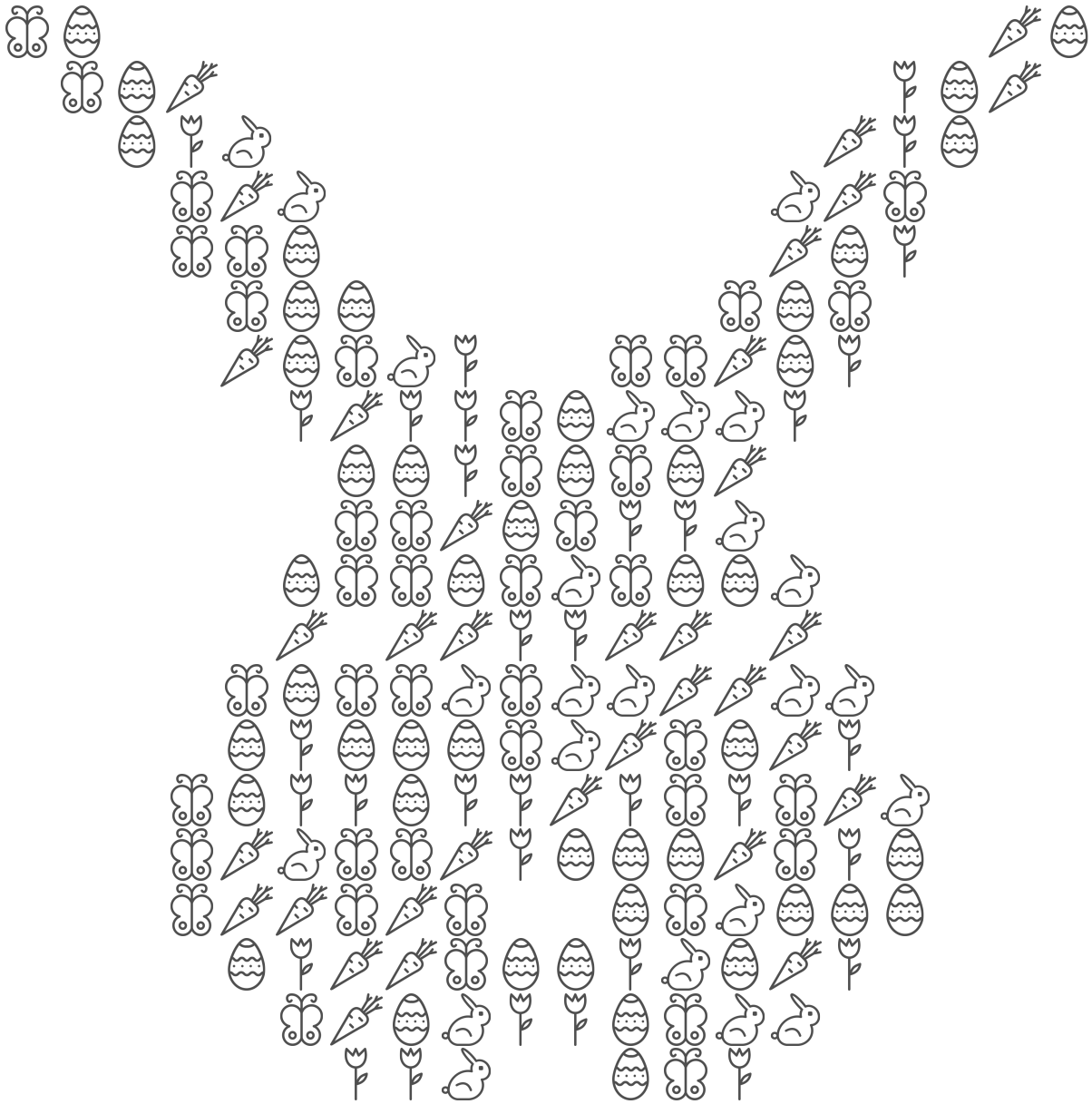

Determine the frequency, relative frequency and percentage (one place) of each item.

Item	Frequency	Relative Frequency	Percentage
	43	$43/180$	23.9%
	34	$34/180 = 17/90$	18.9%
	46	$46/180 = 23/90$	25.6%
	24	$24/180 = 2/15$	13.3%
	33	$33/180 = 11/60$	18.3%