Easter Item Frequencies (H)

Name: _____ Date: _____ Score: _____

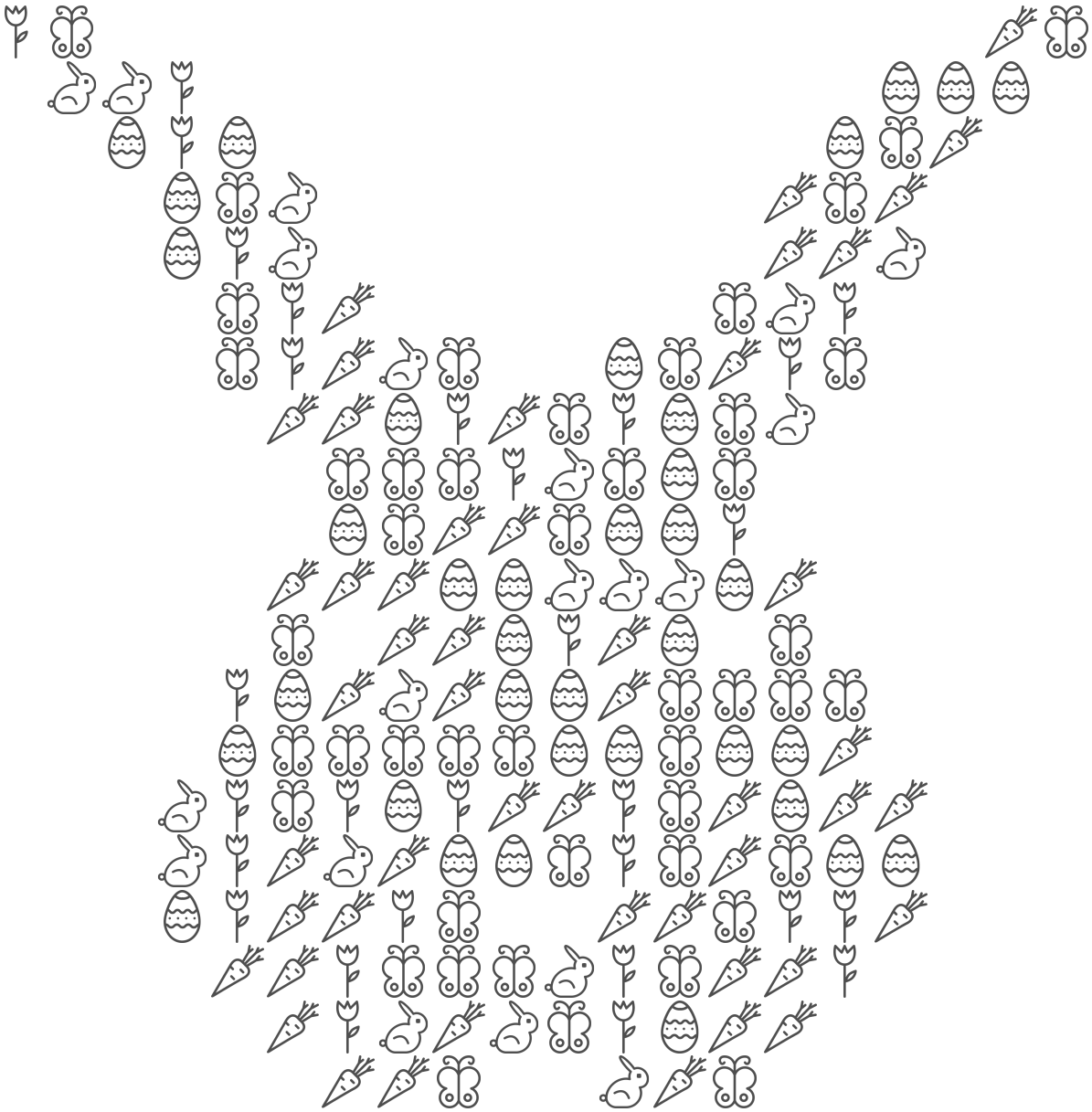

Determine the frequency, relative frequency and percentage (one place) of each item.

Item	Frequency	Relative Frequency	Percentage

Happy Easter from Math-Drills.com!

Easter Item Frequencies (H) Answers

Name: _____ Date: _____ Score: _____

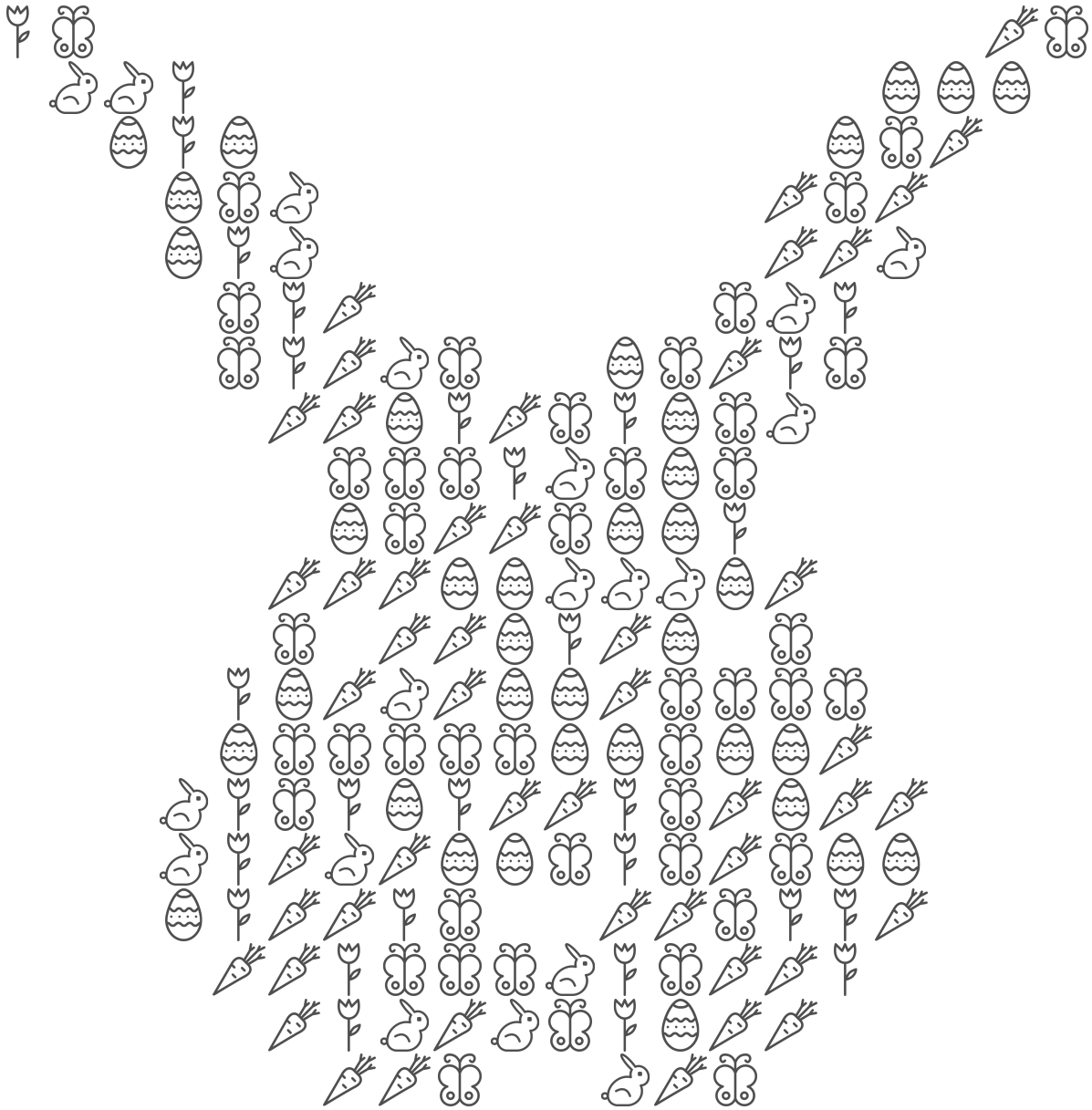

Determine the frequency, relative frequency and percentage (one place) of each item.

Item	Frequency	Relative Frequency	Percentage
	46	$46/180 = 23/90$	25.6%
	49	$49/180$	27.2%
	36	$36/180 = 1/5$	20%
	20	$20/180 = 1/9$	11.1%
	29	$29/180$	16.1%