Easter Item Frequencies (J)

Name: _____ Date: _____ Score: _____

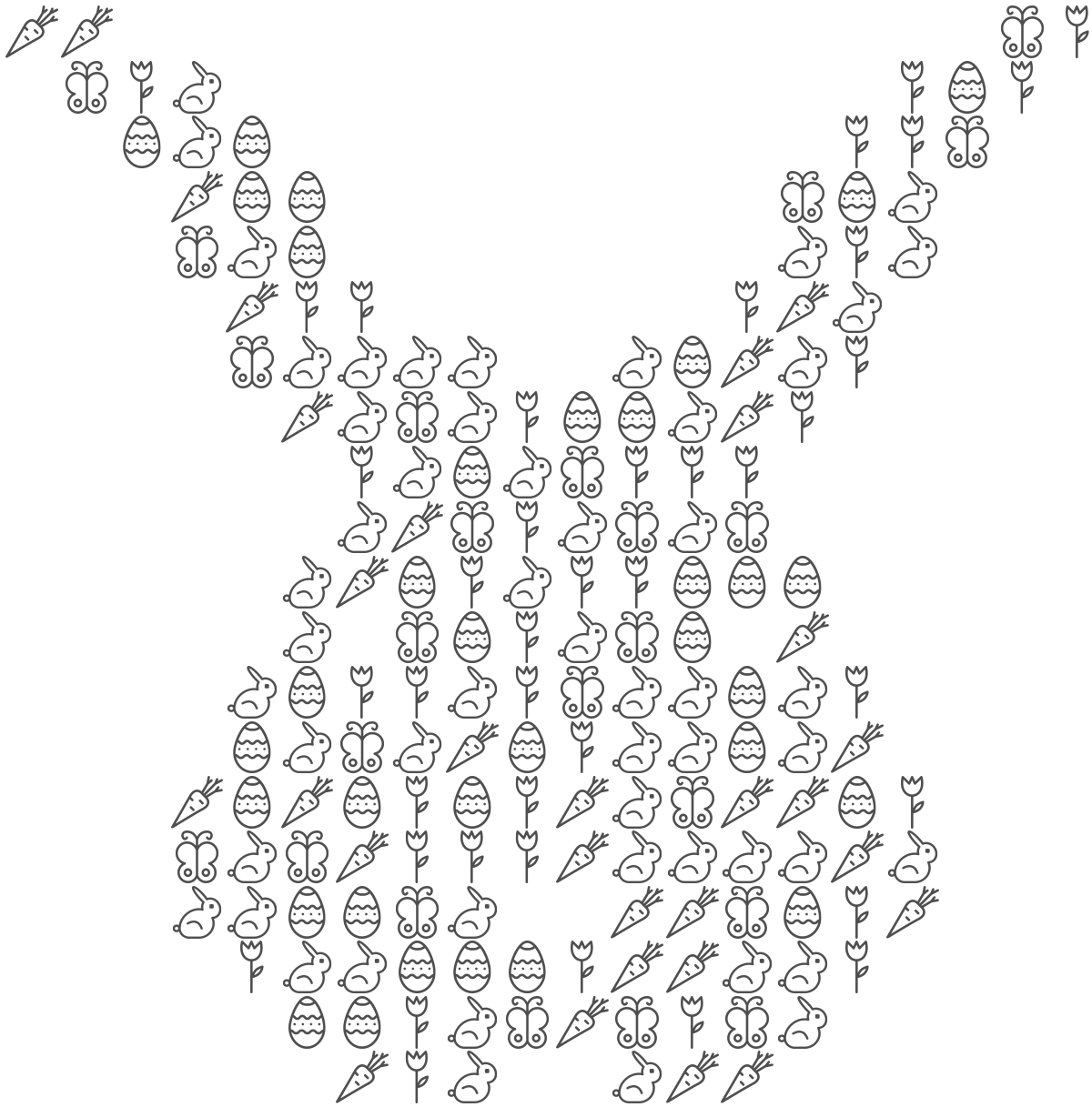

Determine the frequency, relative frequency and percentage (one place) of each item.

Item	Frequency	Relative Frequency	Percentage

Happy Easter from Math-Drills.com!

Easter Item Frequencies (J) Answers

Name: _____ Date: _____ Score: _____

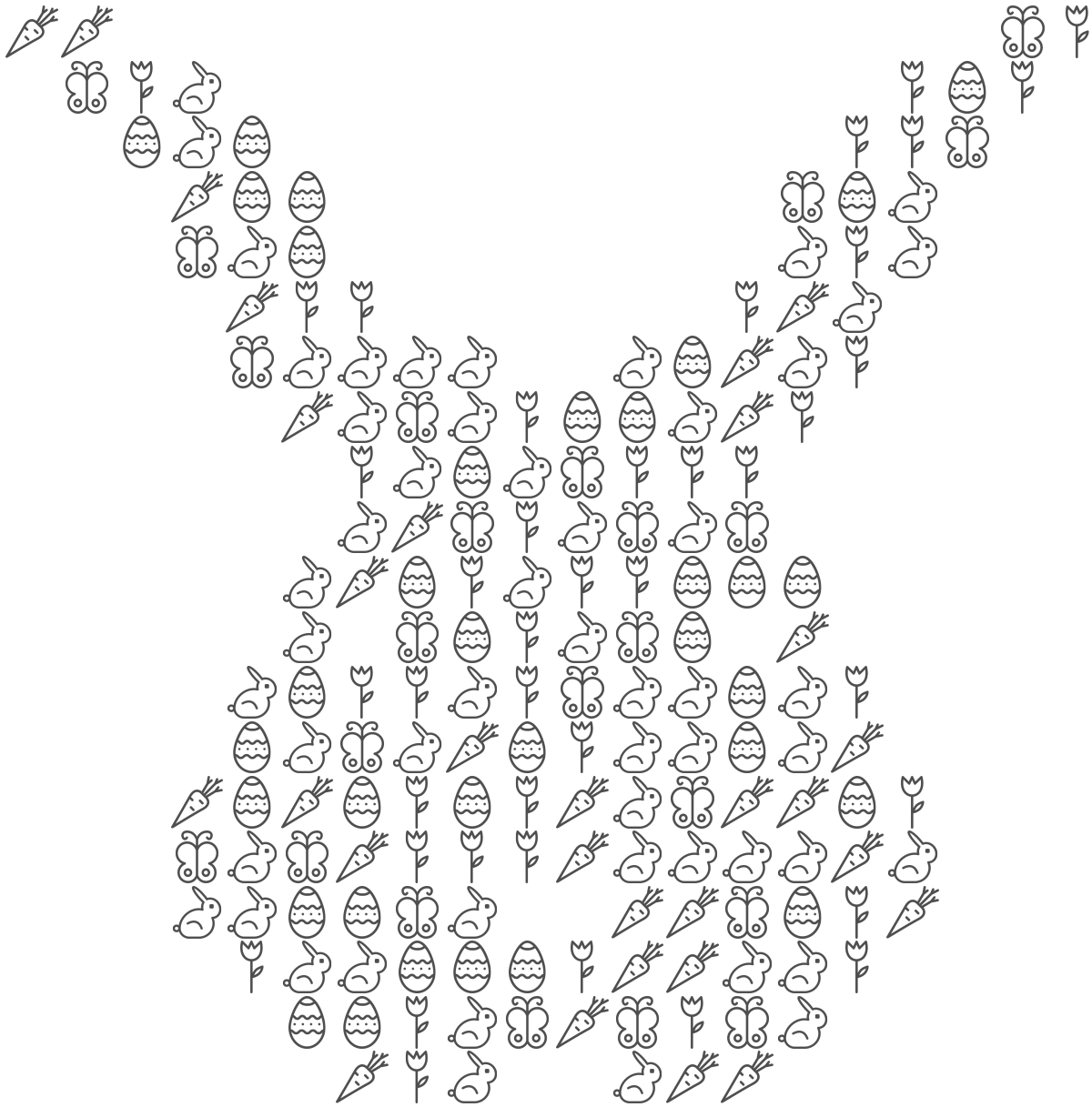

Determine the frequency, relative frequency and percentage (one place) of each item.

Item	Frequency	Relative Frequency	Percentage
	23	$23/180$	12.8%
	30	$30/180 = 1/6$	16.7%
	34	$34/180 = 17/90$	18.9%
	53	$53/180$	29.4%
	40	$40/180 = 2/9$	22.2%