Easter Item Frequencies (A)

Name: _____ Date: _____ Score: _____

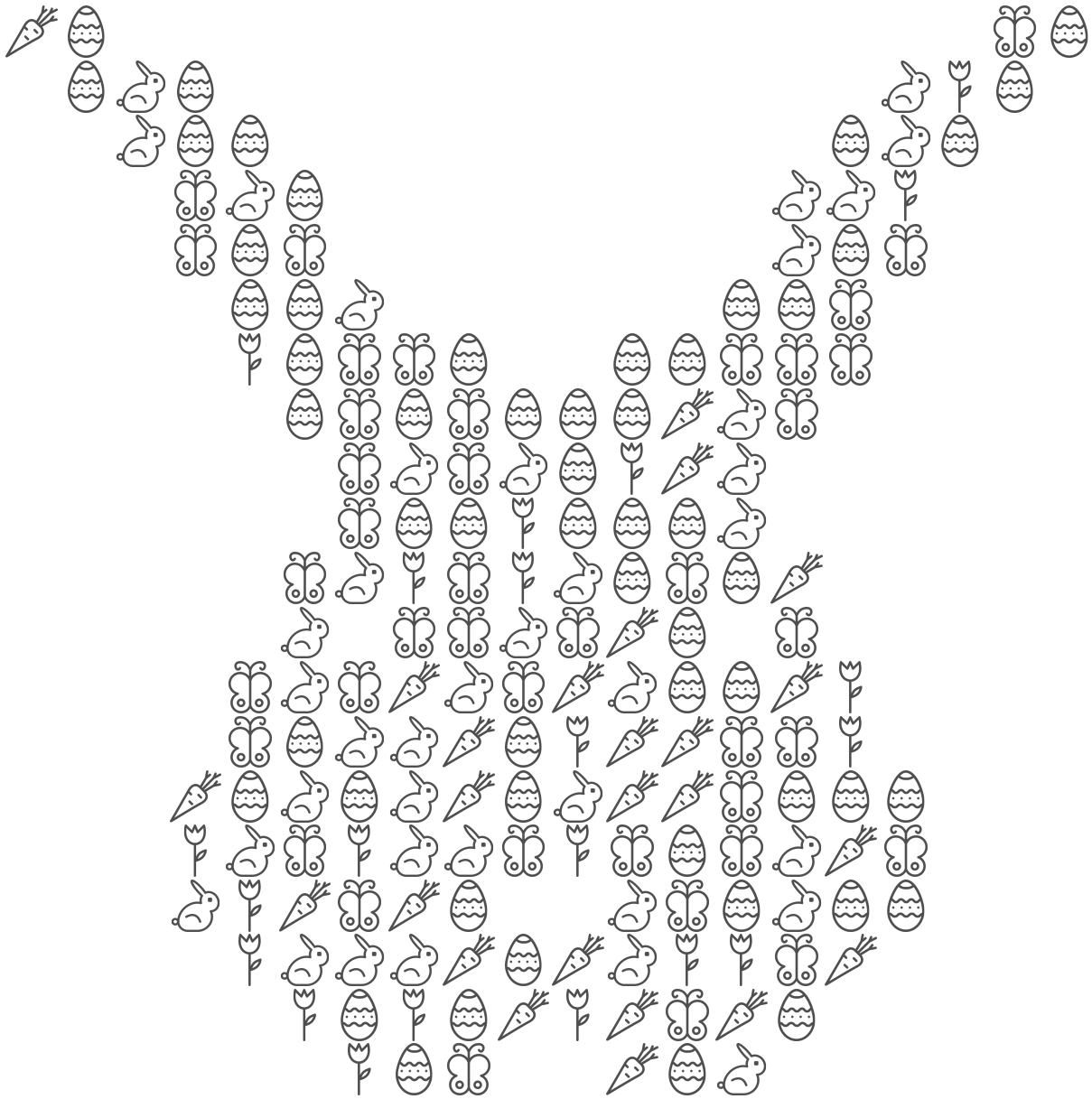

Determine the frequency, relative frequency and percentage (one place) of each item.

Item	Frequency	Relative Frequency	Percentage

Happy Easter from Math-Drills.com!

Easter Item Frequencies (A) Answers

Name: _____ Date: _____ Score: _____

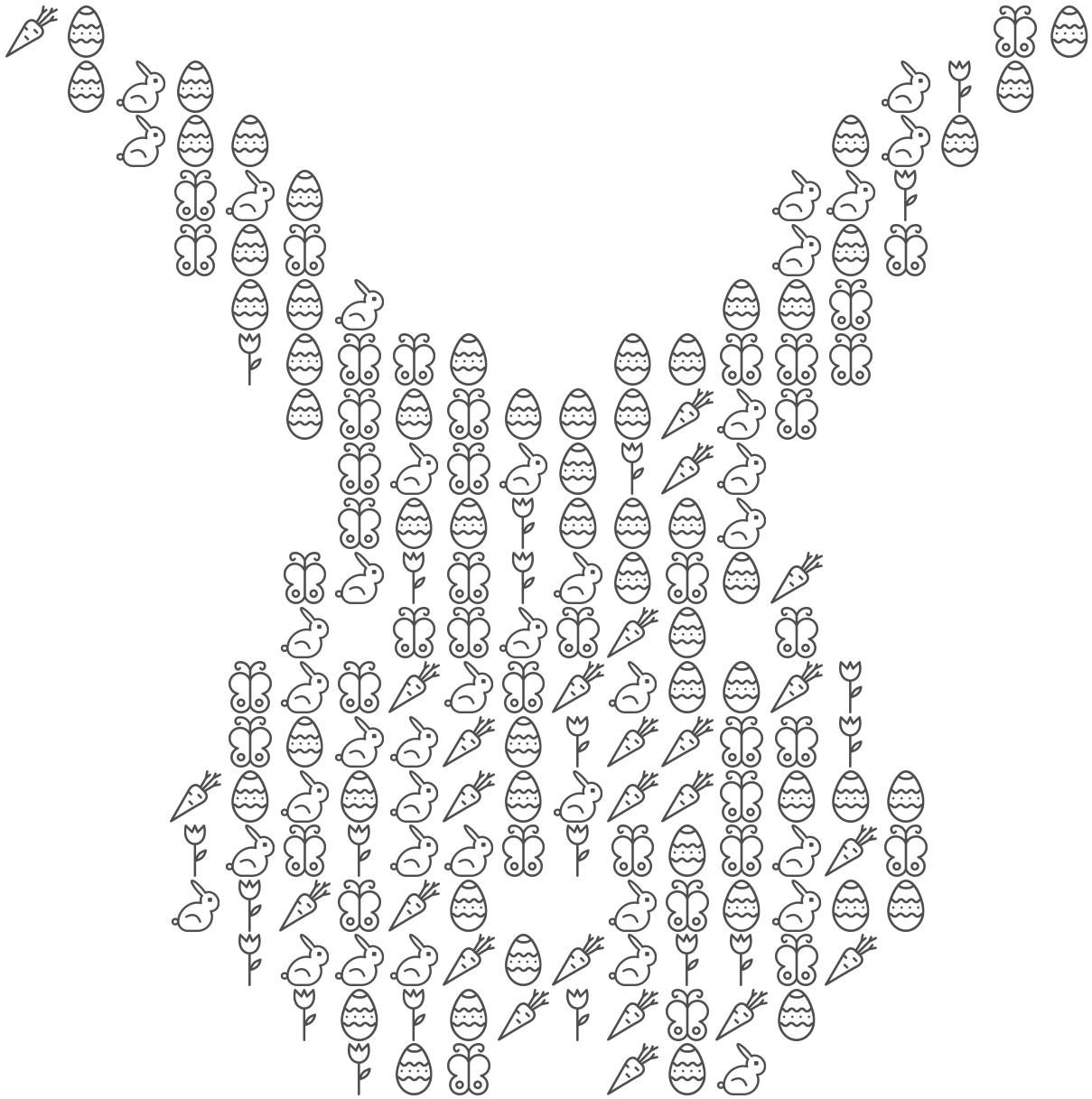

Determine the frequency, relative frequency and percentage (one place) of each item.

Item	Frequency	Relative Frequency	Percentage
	41	$41/180$	22.8%
	25	$25/180 = 5/36$	13.9%
	55	$55/180 = 11/36$	30.6%
	38	$38/180 = 19/90$	21.1%
	21	$21/180 = 7/60$	11.7%

Easter Item Frequencies (B)

Name: _____ Date: _____ Score: _____

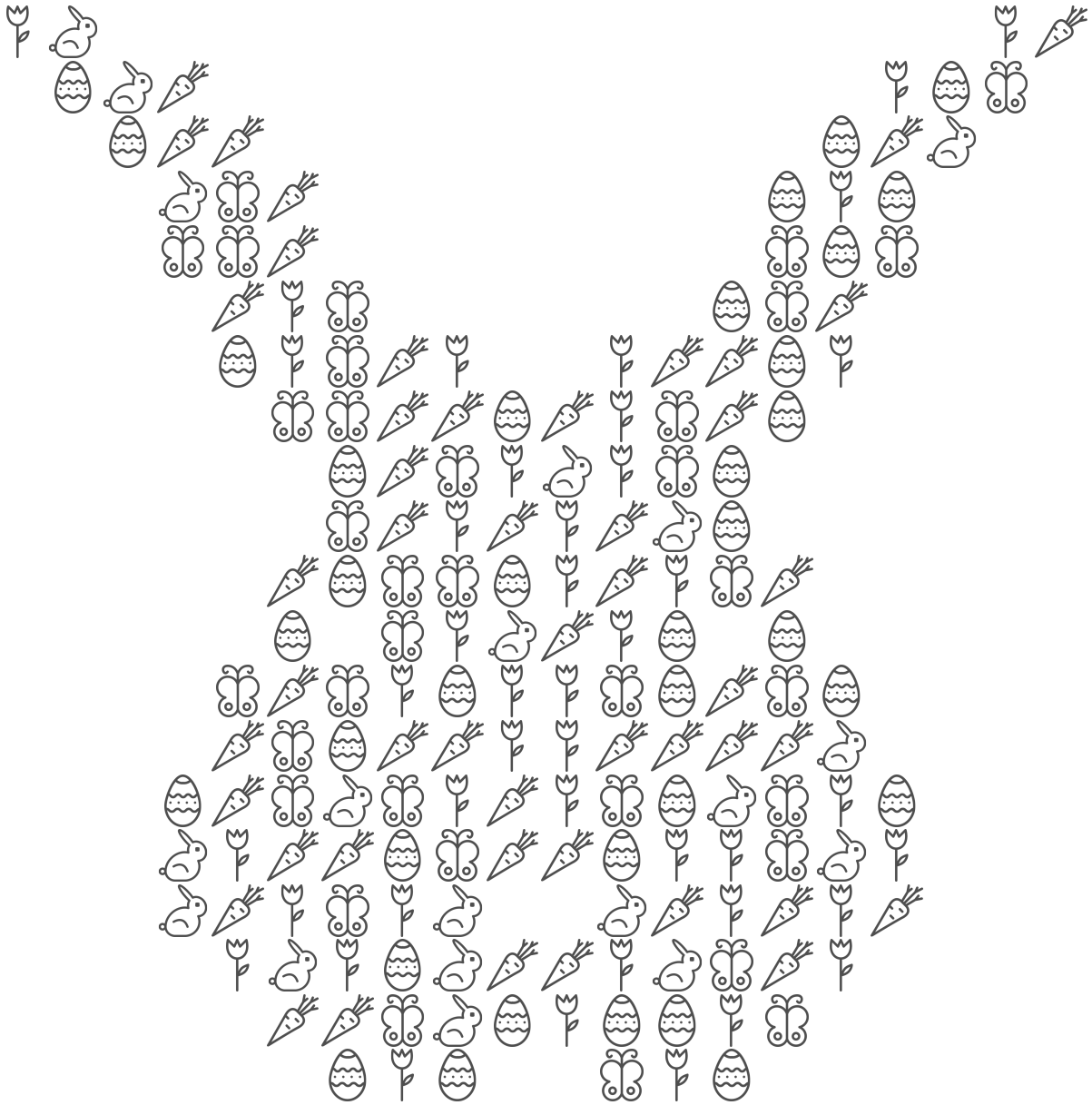

Determine the frequency, relative frequency and percentage (one place) of each item.

Item	Frequency	Relative Frequency	Percentage

Happy Easter from Math-Drills.com!

Easter Item Frequencies (B) Answers

Name: _____ Date: _____ Score: _____

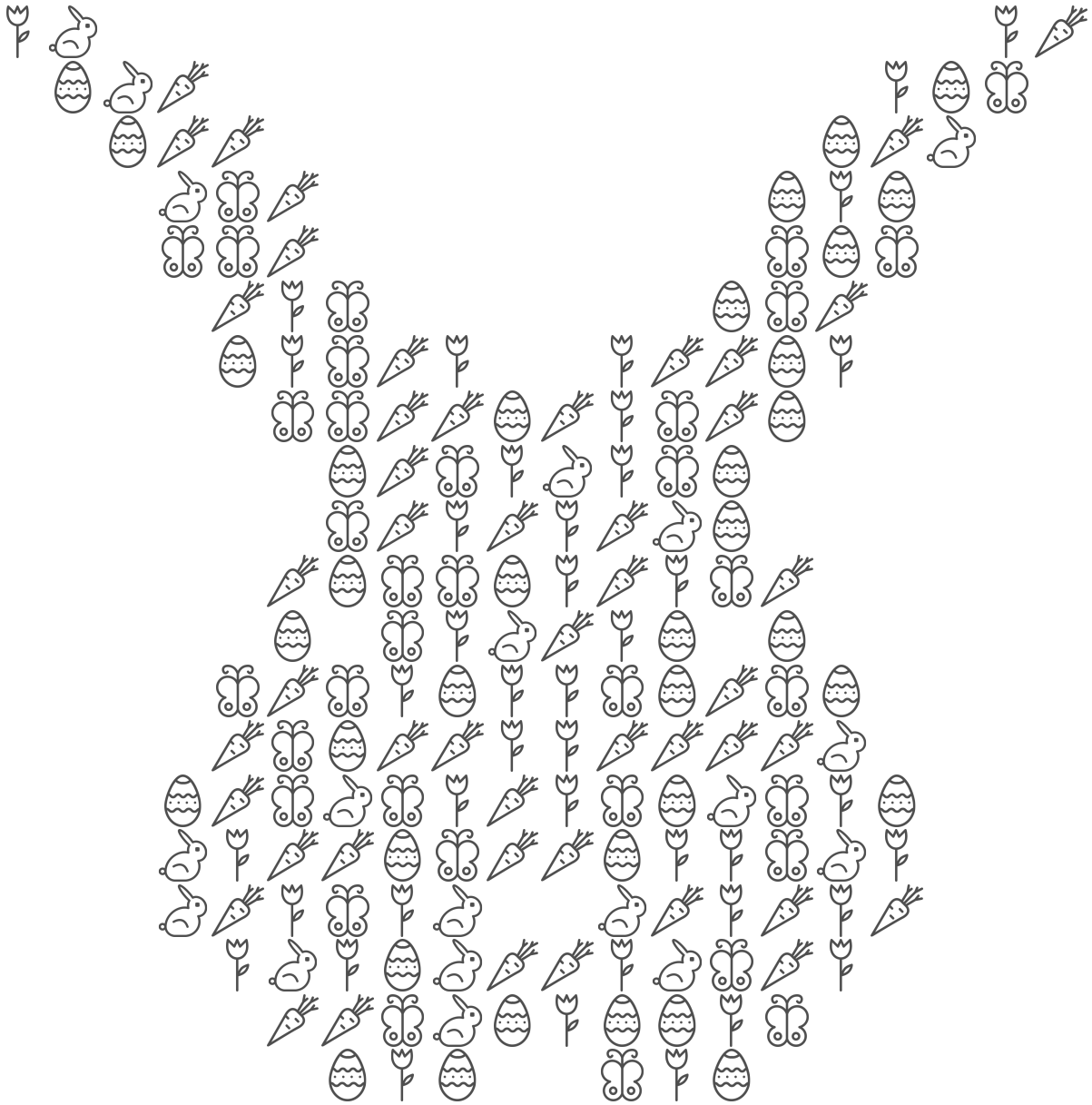

Determine the frequency, relative frequency and percentage (one place) of each item.

Item	Frequency	Relative Frequency	Percentage
	35	$35/180 = 7/36$	19.4%
	48	$48/180 = 4/15$	26.7%
	36	$36/180 = 1/5$	20%
	19	$19/180$	10.6%
	42	$42/180 = 7/30$	23.3%

Easter Item Frequencies (C)

Name: _____ Date: _____ Score: _____

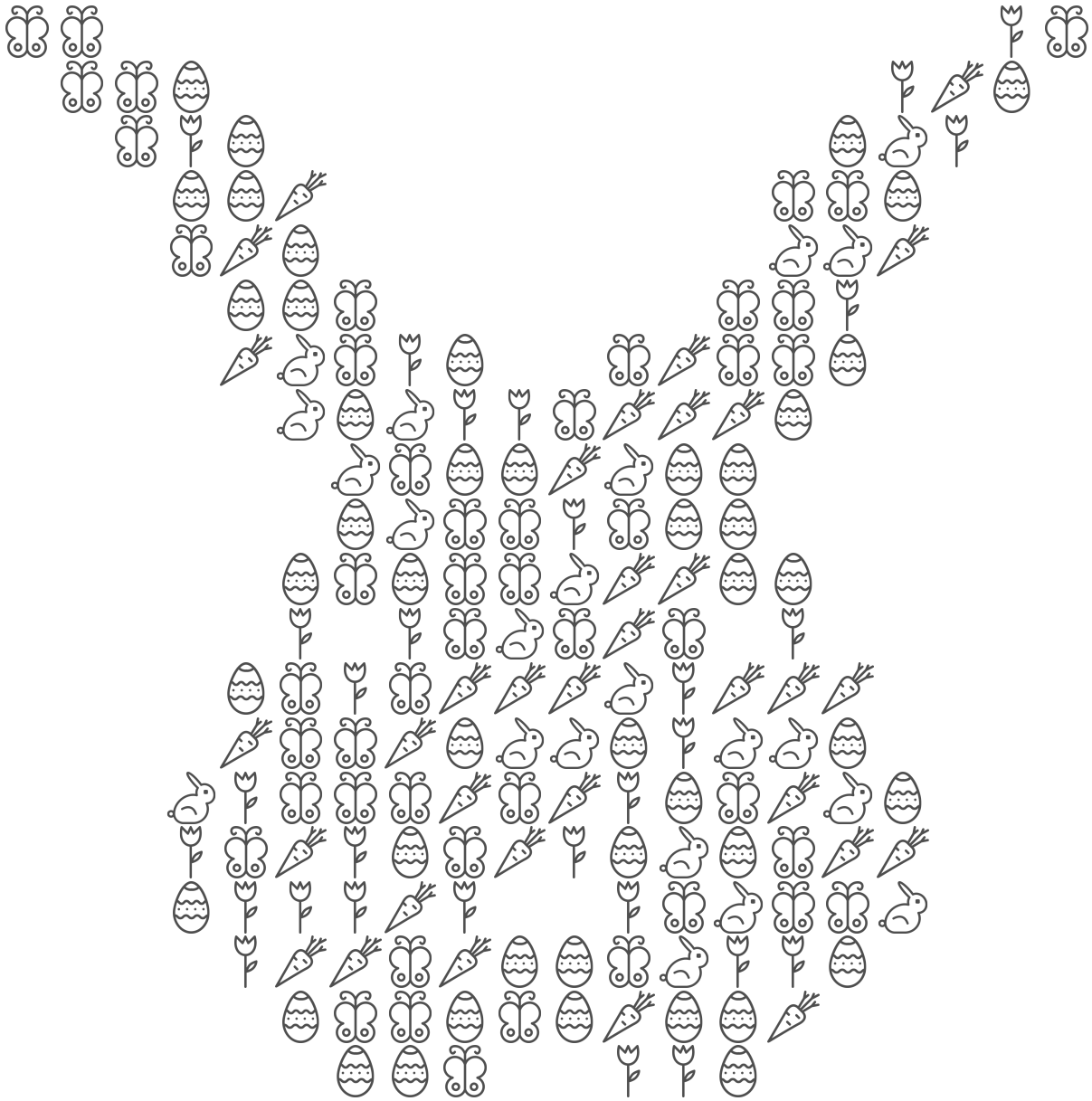

Determine the frequency, relative frequency and percentage (one place) of each item.

Item	Frequency	Relative Frequency	Percentage

Happy Easter from Math-Drills.com!

Easter Item Frequencies (C) Answers

Name: _____ Date: _____ Score: _____

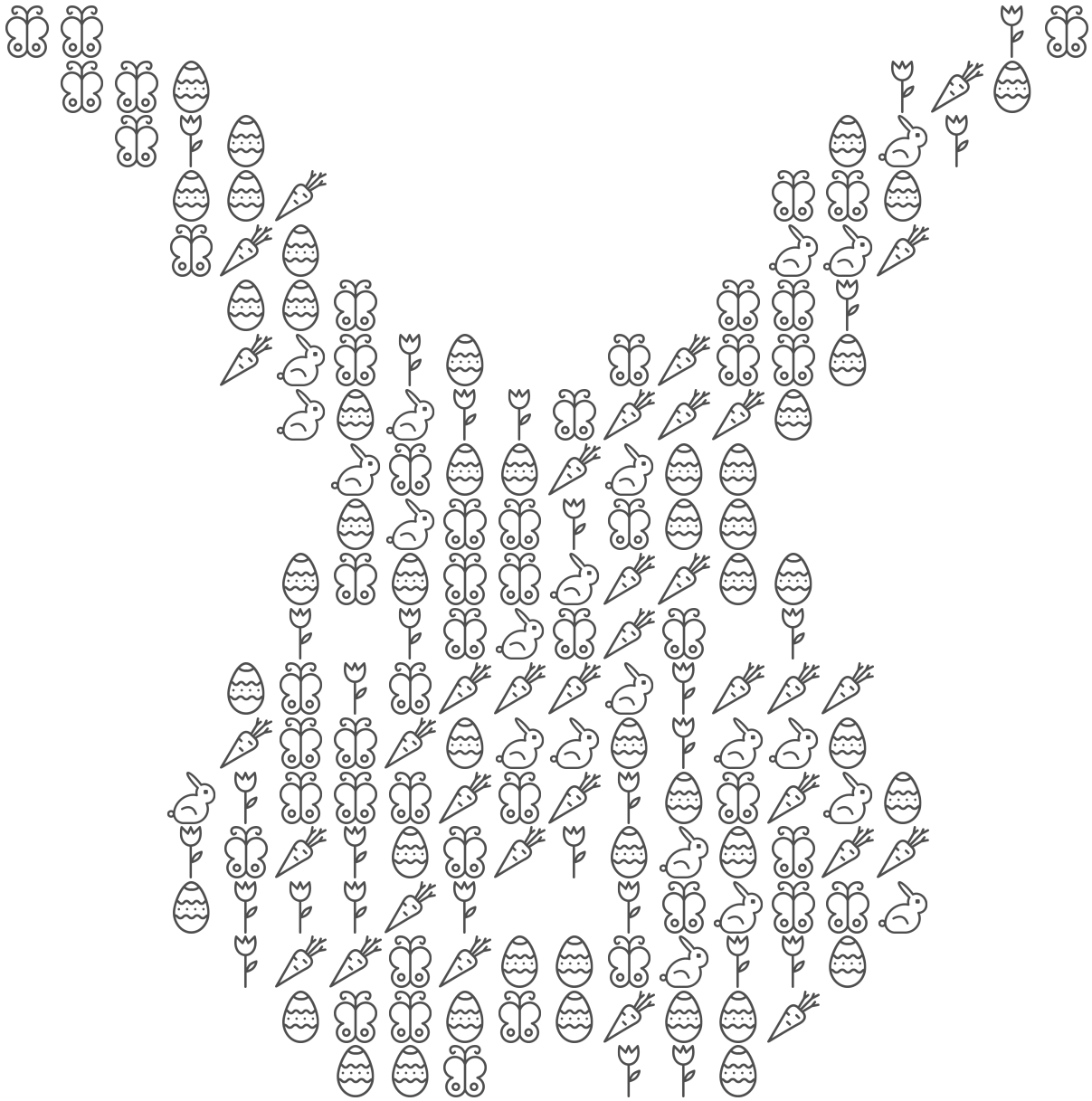

Determine the frequency, relative frequency and percentage (one place) of each item.

Item	Frequency	Relative Frequency	Percentage
	48	$48/180 = 4/15$	26.7%
	34	$34/180 = 17/90$	18.9%
	46	$46/180 = 23/90$	25.6%
	22	$22/180 = 11/90$	12.2%
	30	$30/180 = 1/6$	16.7%

Easter Item Frequencies (D)

Name: _____ Date: _____ Score: _____

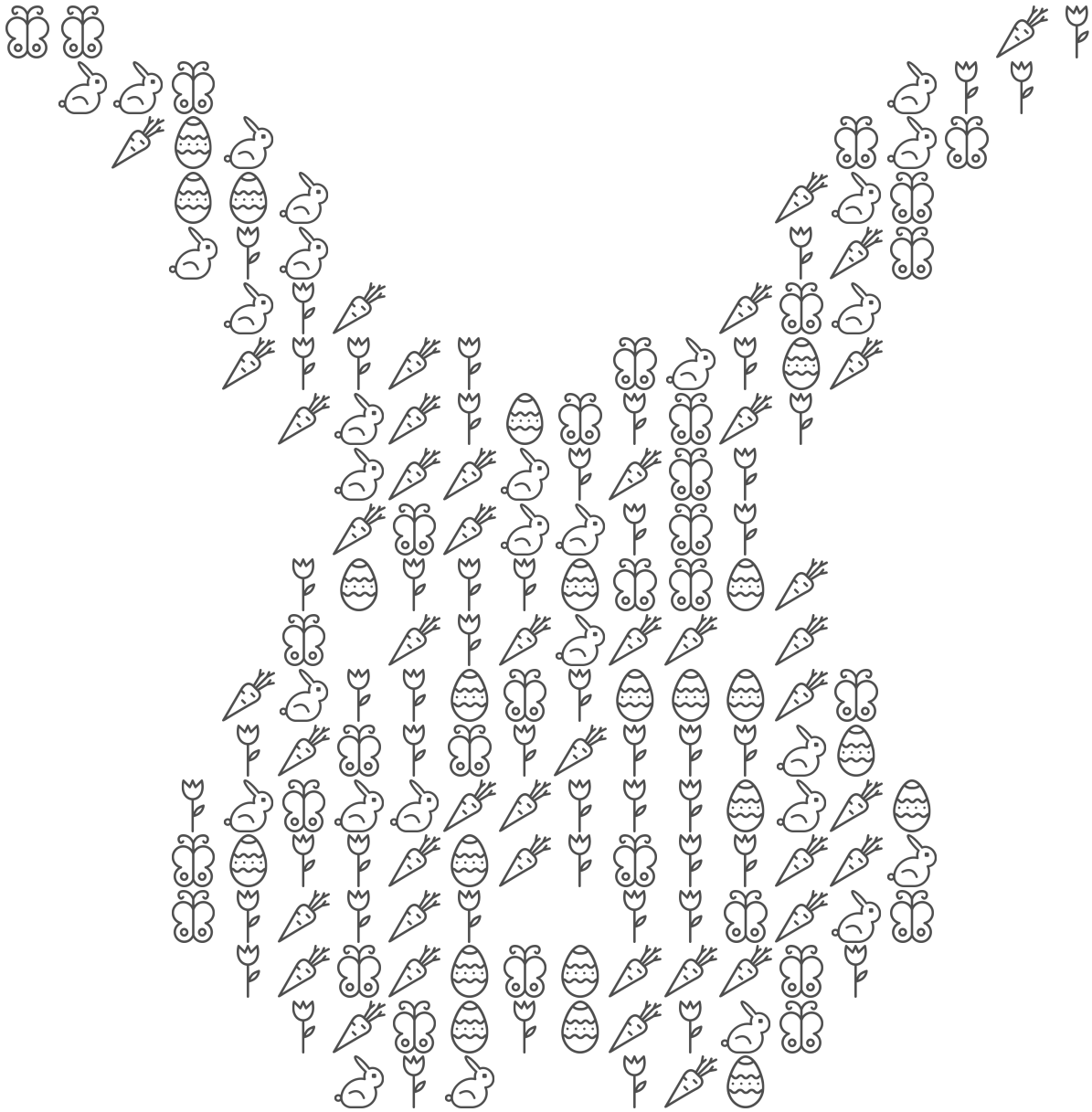

Determine the frequency, relative frequency and percentage (one place) of each item.

Item	Frequency	Relative Frequency	Percentage

Happy Easter from Math-Drills.com!

Easter Item Frequencies (D) Answers

Name: _____ Date: _____ Score: _____

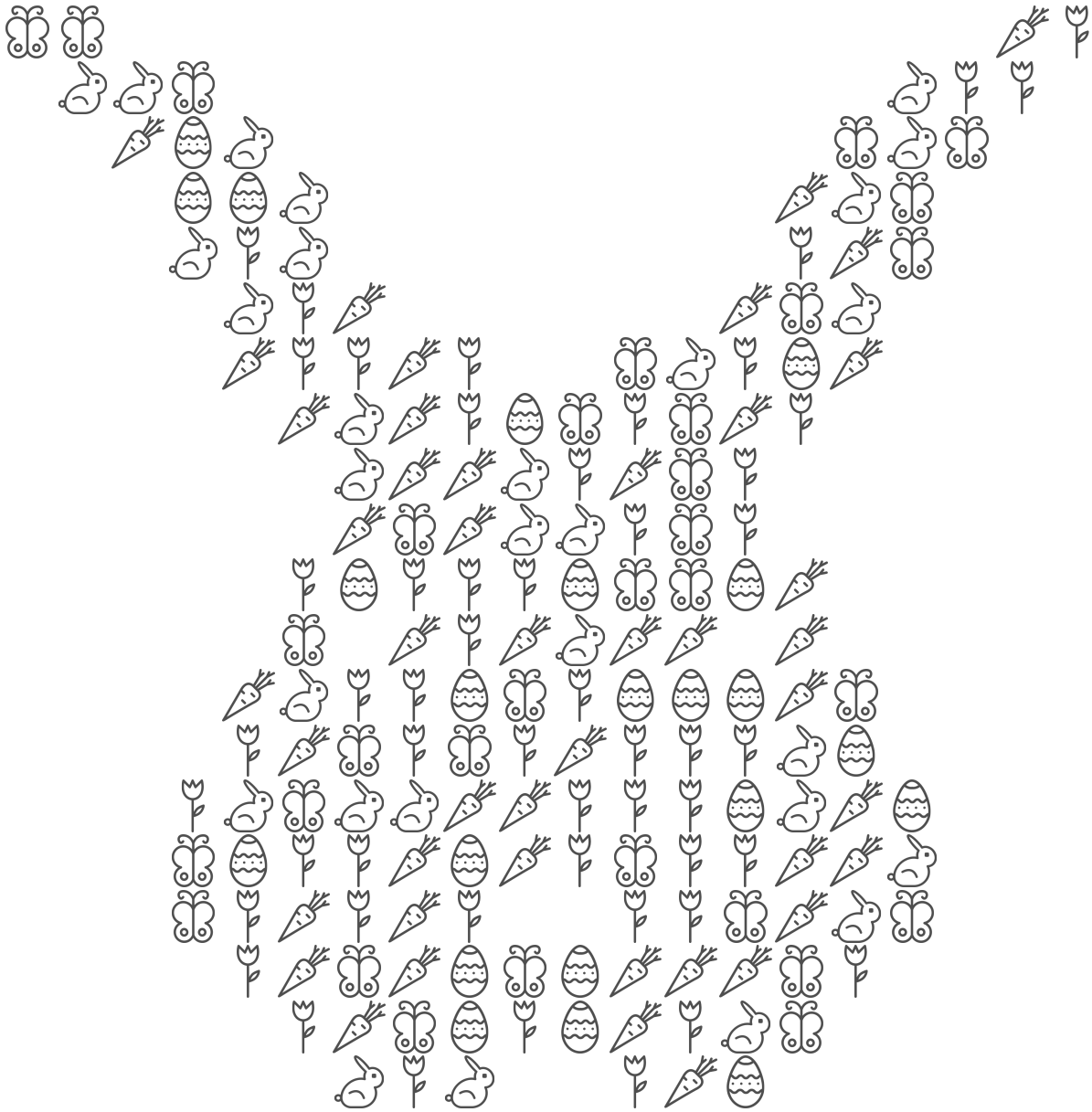

Determine the frequency, relative frequency and percentage (one place) of each item.

Item	Frequency	Relative Frequency	Percentage
	32	$32/180 = 8/45$	17.8%
	45	$45/180 = 1/4$	25%
	22	$22/180 = 11/90$	12.2%
	29	$29/180$	16.1%
	52	$52/180 = 13/45$	28.9%

Easter Item Frequencies (E)

Name: _____ Date: _____ Score: _____

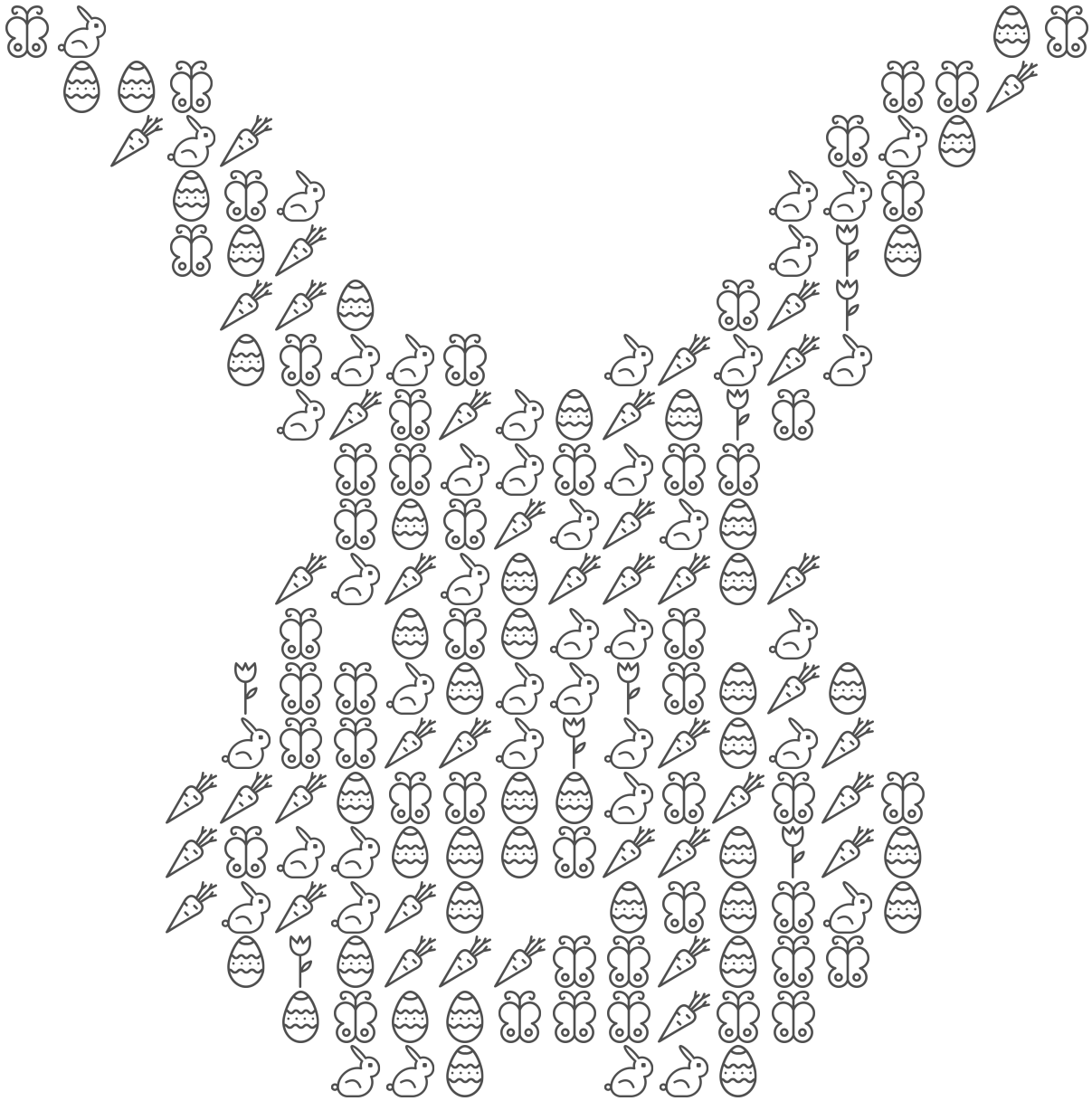

Determine the frequency, relative frequency and percentage (one place) of each item.

Item	Frequency	Relative Frequency	Percentage

Happy Easter from Math-Drills.com!

Easter Item Frequencies (E) Answers

Name: _____ Date: _____ Score: _____

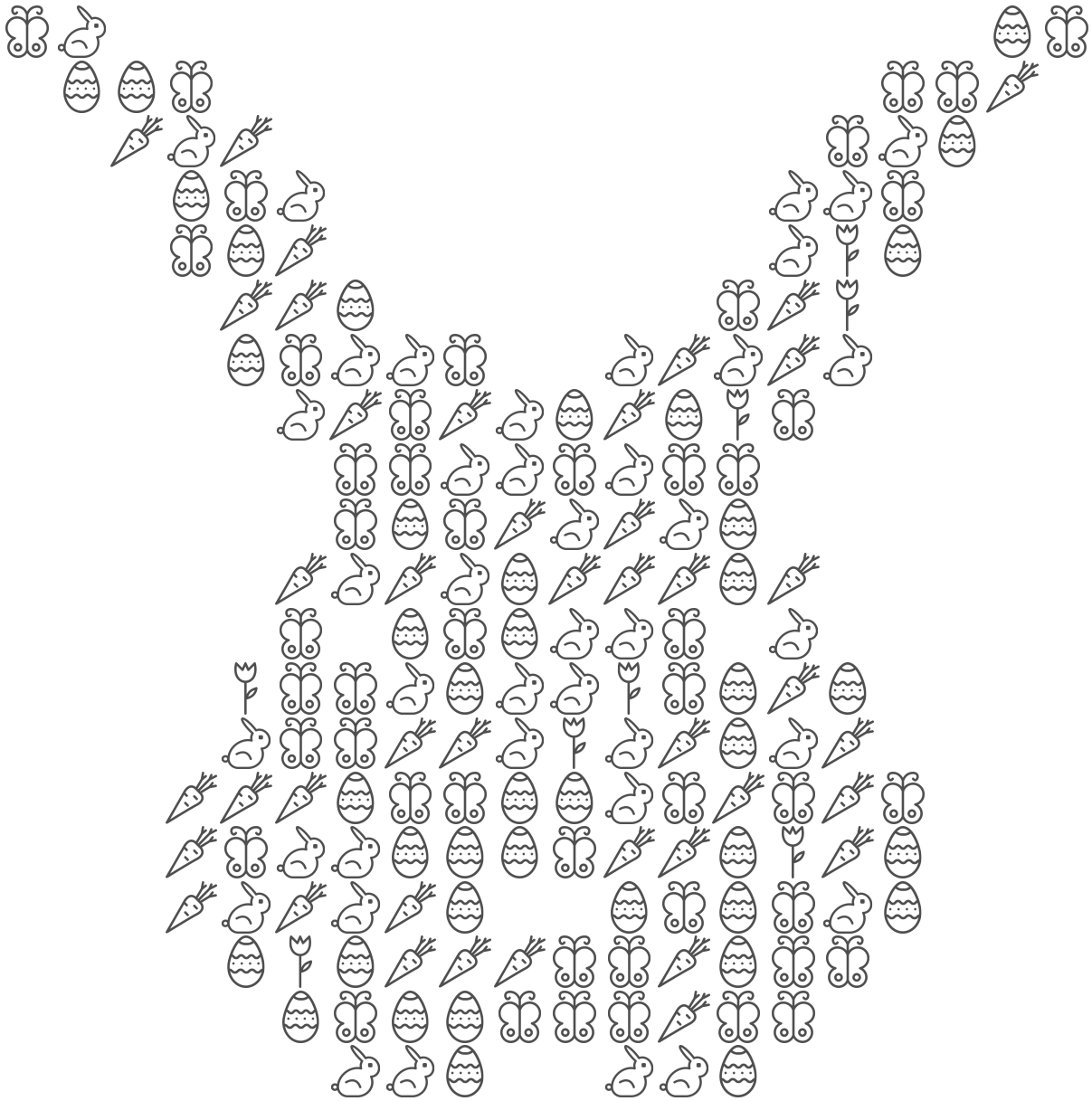

Determine the frequency, relative frequency and percentage (one place) of each item.

Item	Frequency	Relative Frequency	Percentage
	48	$48/180 = 4/15$	26.7%
	42	$42/180 = 7/30$	23.3%
	41	$41/180$	22.8%
	41	$41/180$	22.8%
	8	$8/180 = 2/45$	4.4%

Happy Easter from Math-Drills.com!

Easter Item Frequencies (F)

Name: _____ Date: _____ Score: _____

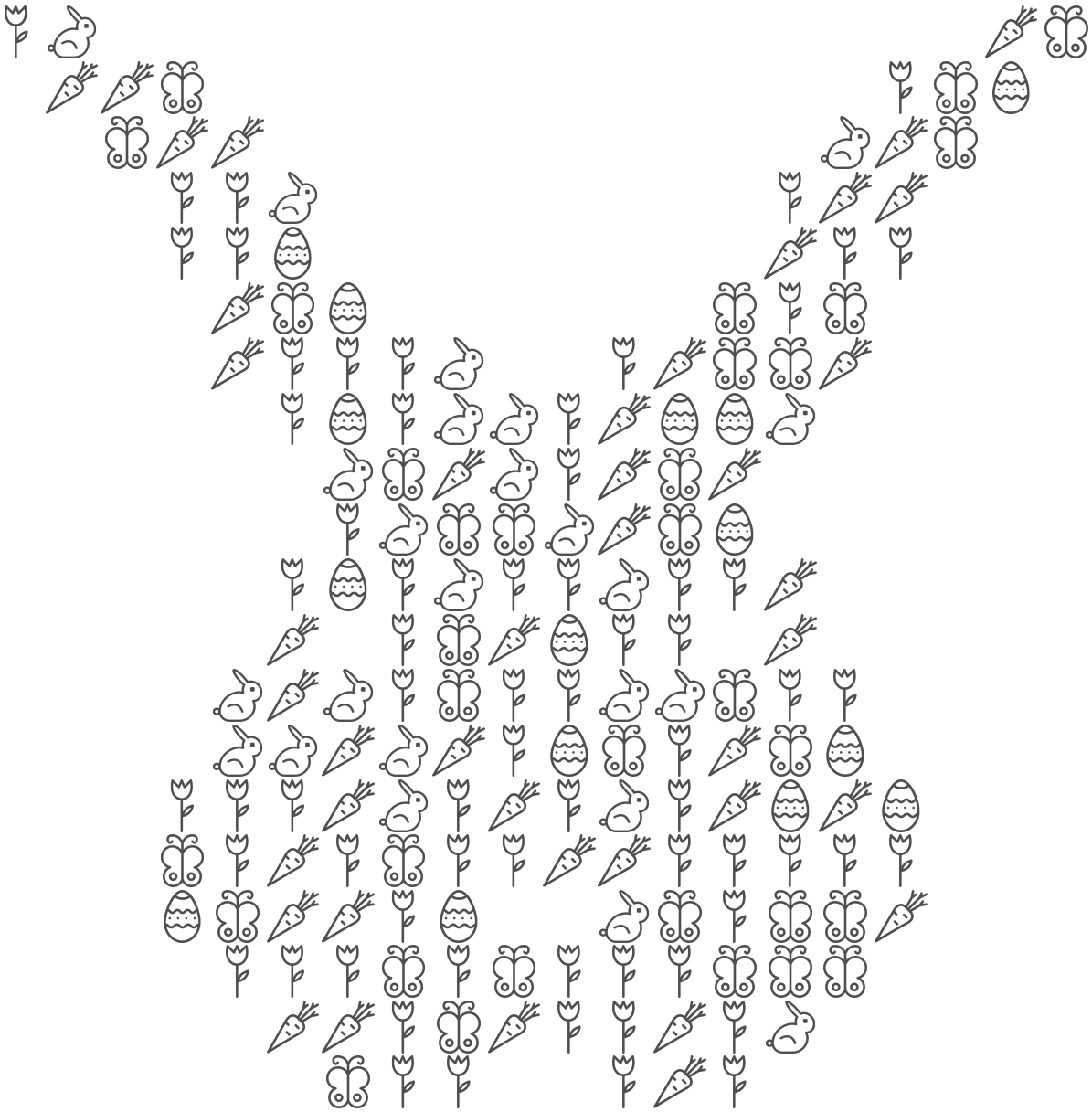

Determine the frequency, relative frequency and percentage (one place) of each item.

Item	Frequency	Relative Frequency	Percentage

Happy Easter from Math-Drills.com!

Easter Item Frequencies (F) Answers

Name: _____ Date: _____ Score: _____

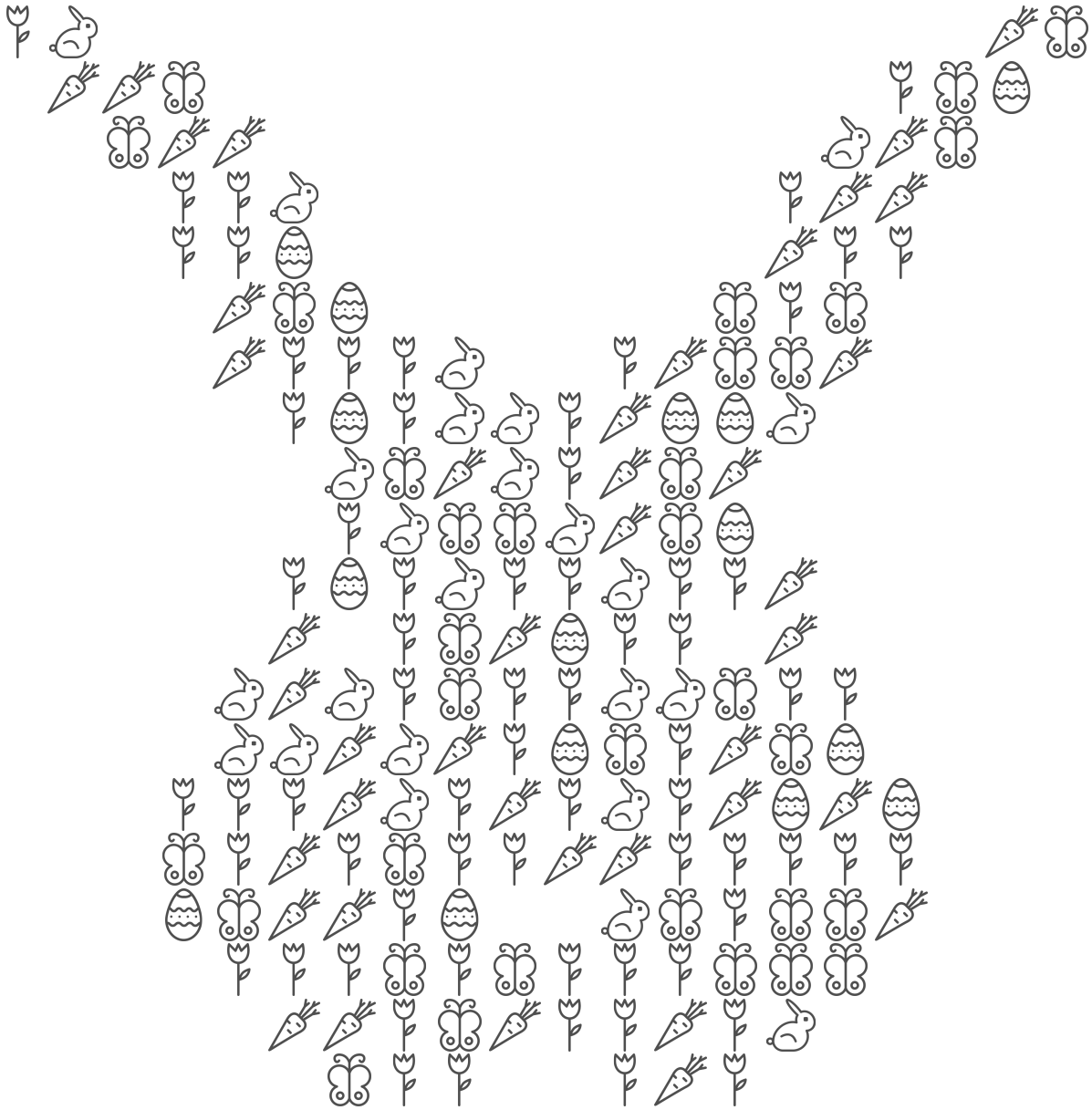

Determine the frequency, relative frequency and percentage (one place) of each item.

Item	Frequency	Relative Frequency	Percentage
	33	$33/180 = 11/60$	18.3%
	41	$41/180$	22.8%
	15	$15/180 = 1/12$	8.3%
	24	$24/180 = 2/15$	13.3%
	67	$67/180$	37.2%

Easter Item Frequencies (G)

Name: _____ Date: _____ Score: _____

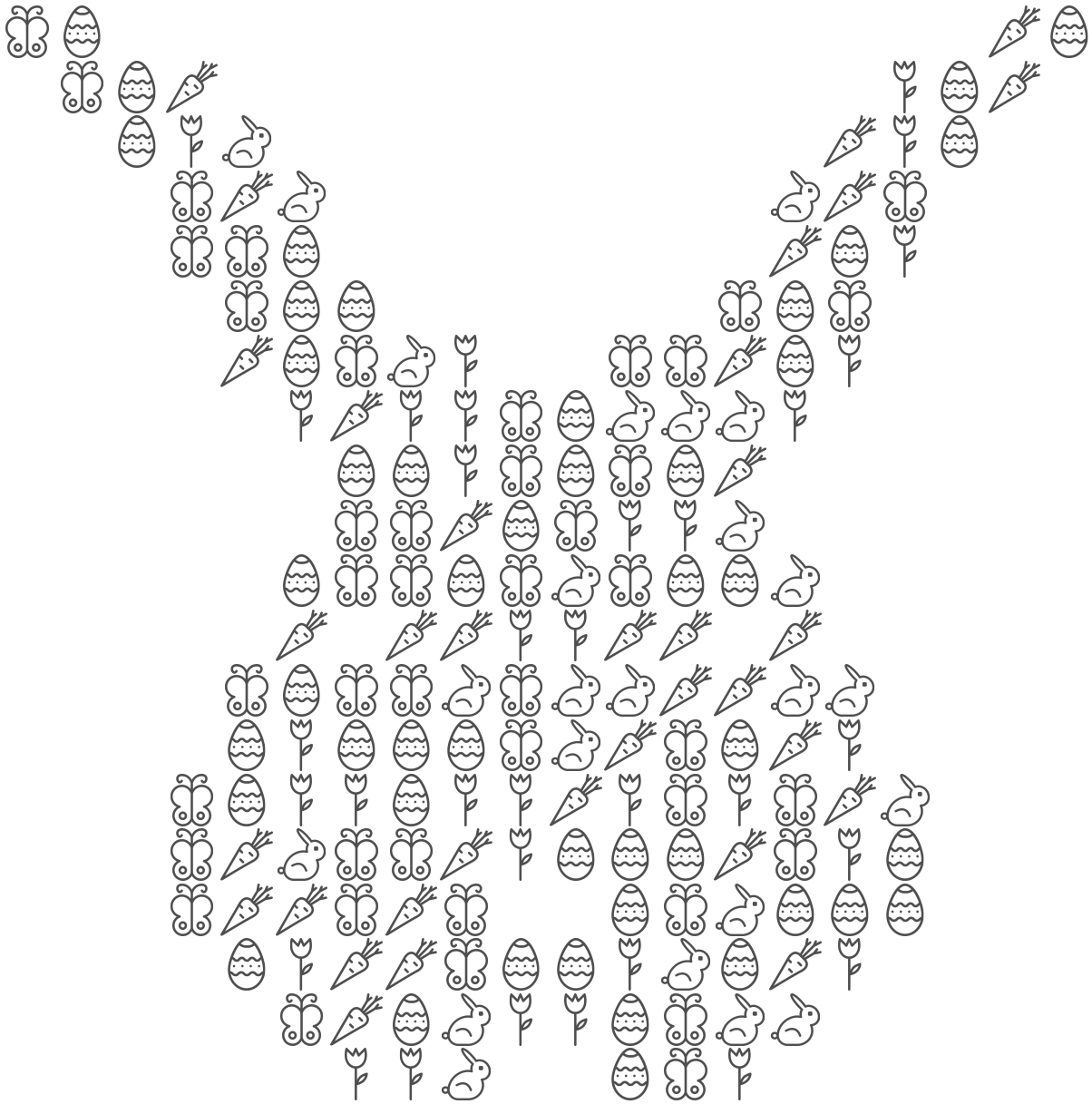

Determine the frequency, relative frequency and percentage (one place) of each item.

Item	Frequency	Relative Frequency	Percentage

Happy Easter from Math-Drills.com!

Easter Item Frequencies (G) Answers

Name: _____ Date: _____ Score: _____

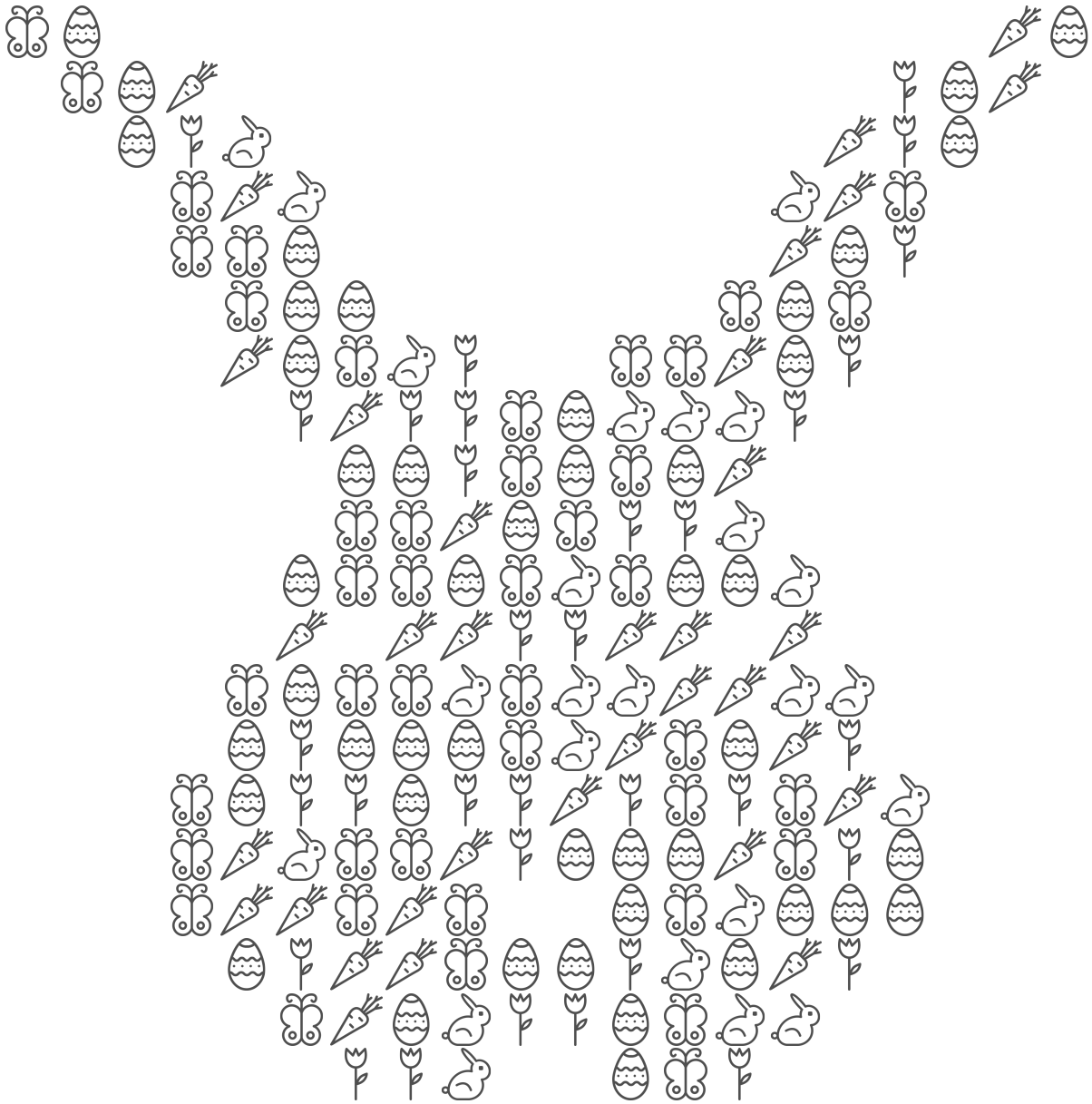

Determine the frequency, relative frequency and percentage (one place) of each item.

Item	Frequency	Relative Frequency	Percentage
	43	$43/180$	23.9%
	34	$34/180 = 17/90$	18.9%
	46	$46/180 = 23/90$	25.6%
	24	$24/180 = 2/15$	13.3%
	33	$33/180 = 11/60$	18.3%

Easter Item Frequencies (H)

Name: _____ Date: _____ Score: _____

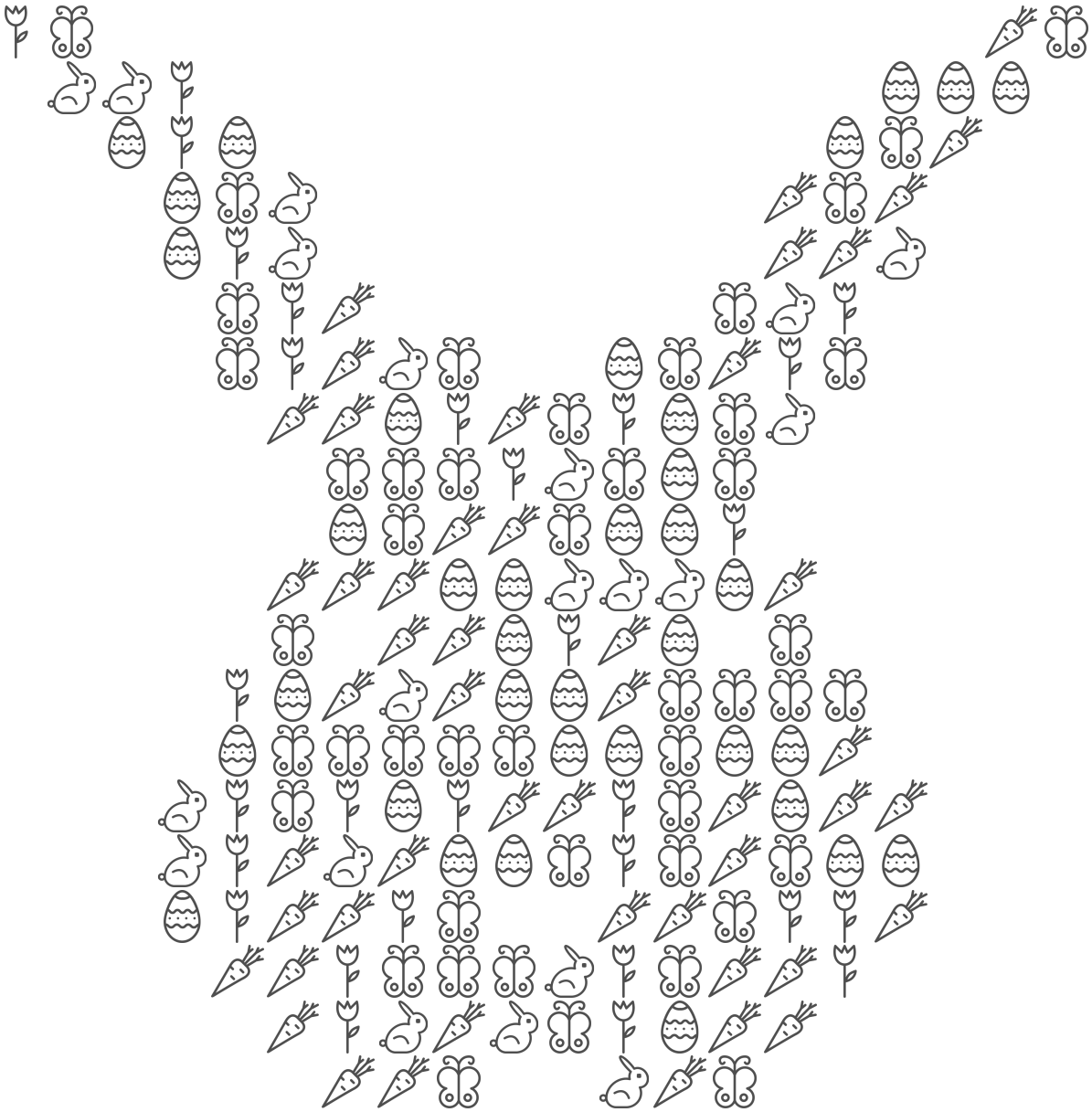

Determine the frequency, relative frequency and percentage (one place) of each item.

Item	Frequency	Relative Frequency	Percentage

Happy Easter from Math-Drills.com!

Easter Item Frequencies (H) Answers

Name: _____ Date: _____ Score: _____

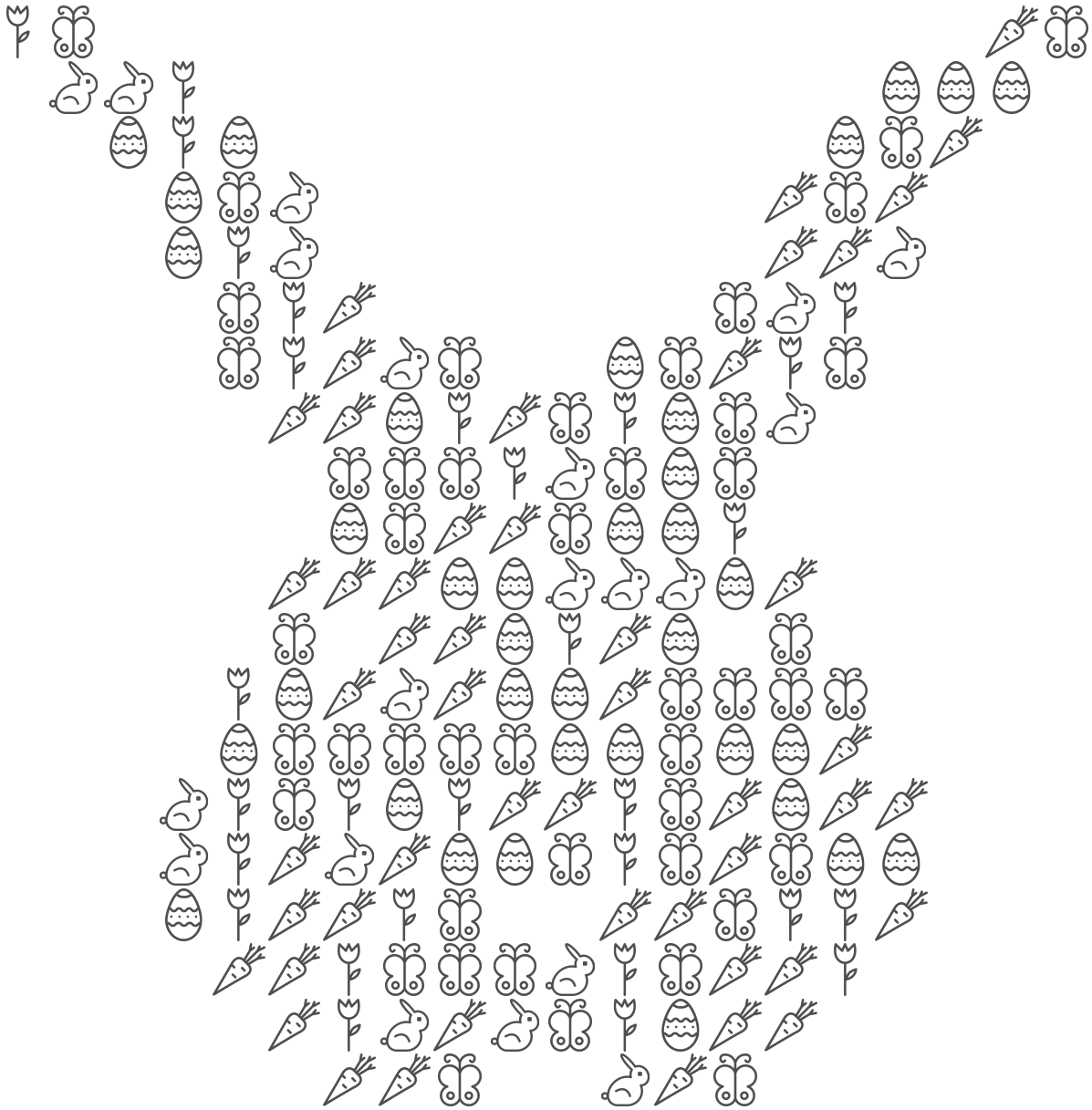

Determine the frequency, relative frequency and percentage (one place) of each item.

Item	Frequency	Relative Frequency	Percentage
	46	$46/180 = 23/90$	25.6%
	49	$49/180$	27.2%
	36	$36/180 = 1/5$	20%
	20	$20/180 = 1/9$	11.1%
	29	$29/180$	16.1%

Easter Item Frequencies (I)

Name: _____ Date: _____ Score: _____

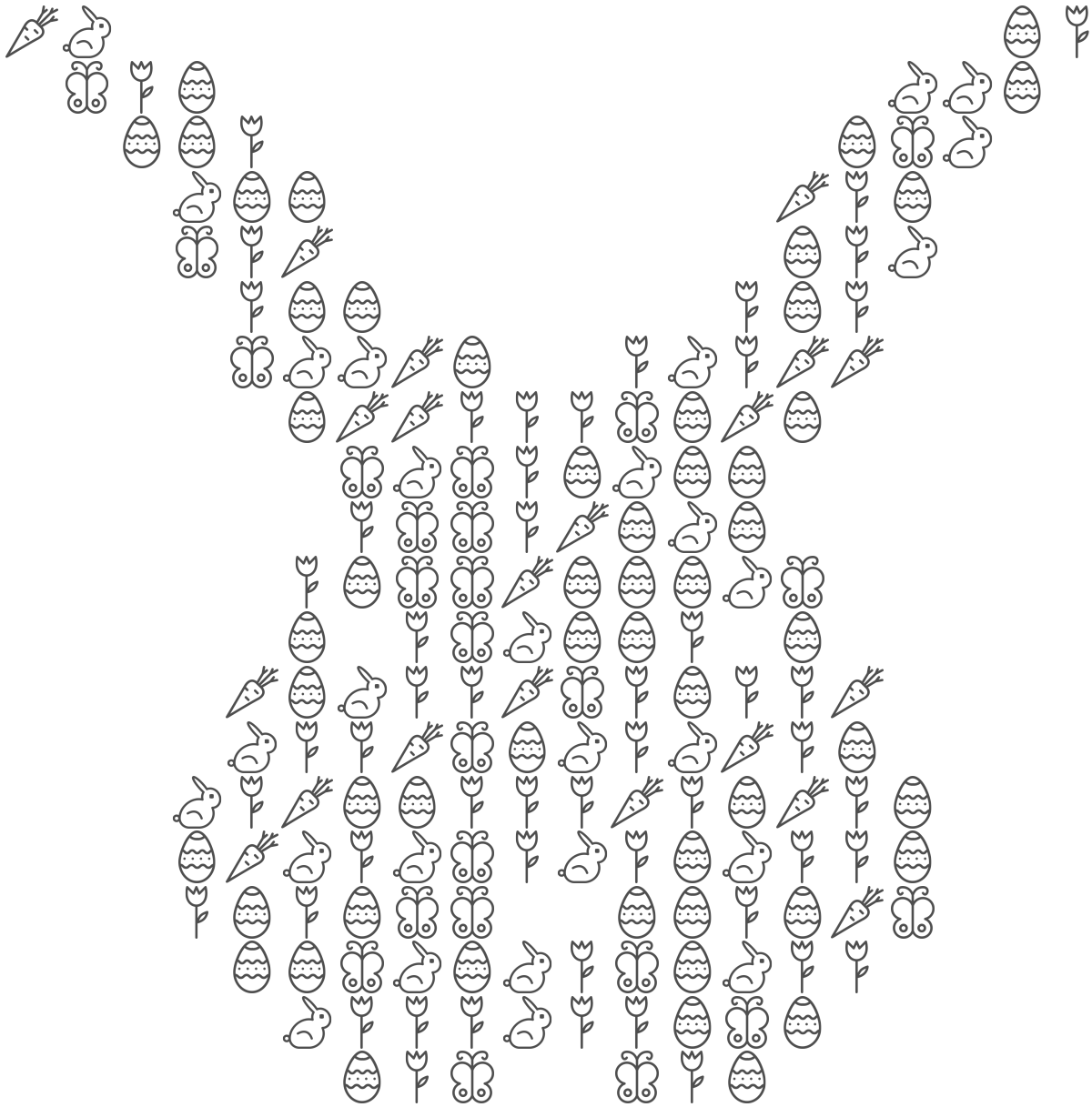

Determine the frequency, relative frequency and percentage (one place) of each item.

Item	Frequency	Relative Frequency	Percentage

Happy Easter from Math-Drills.com!

Easter Item Frequencies (I) Answers

Name: _____ Date: _____ Score: _____

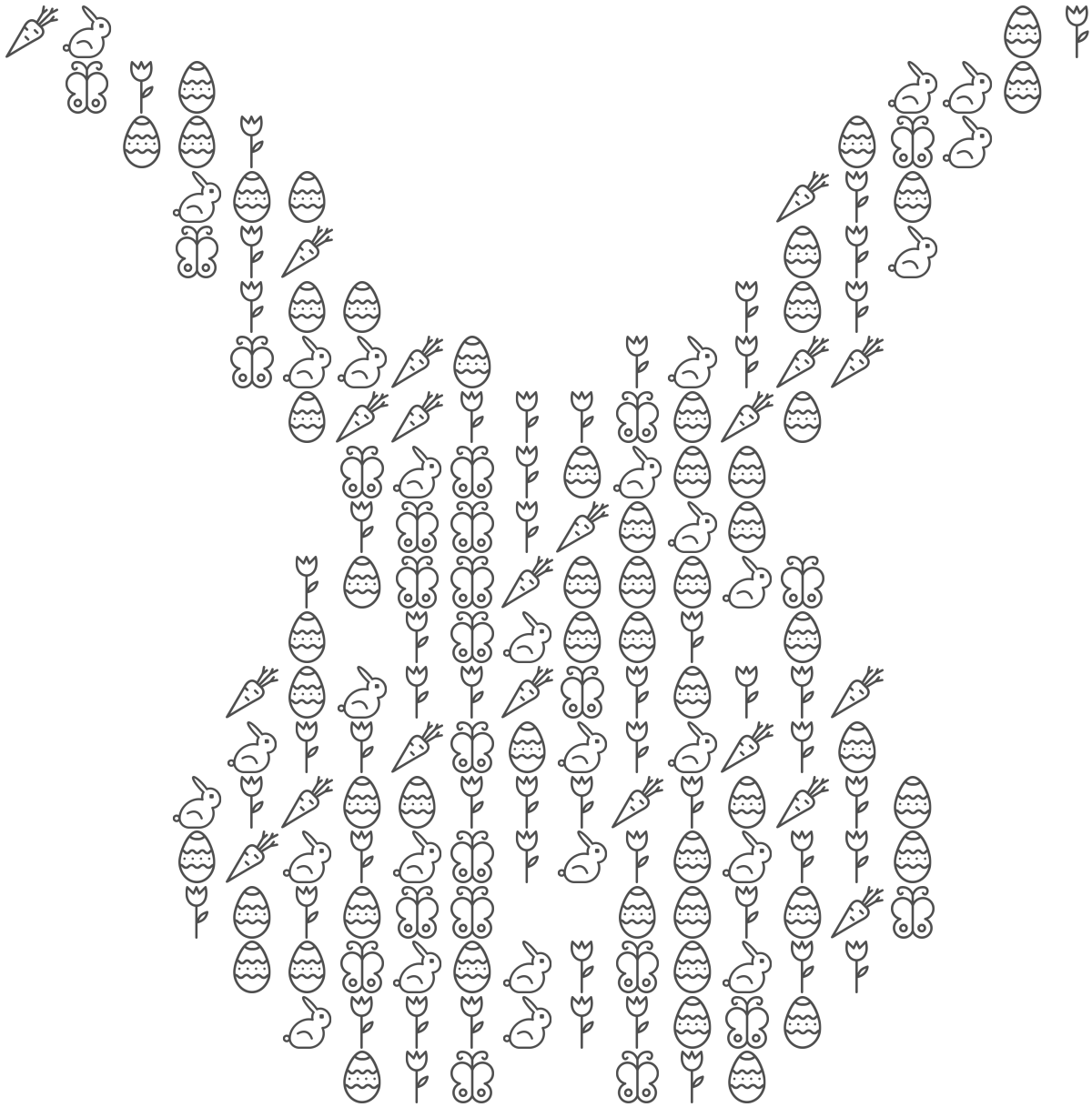

Determine the frequency, relative frequency and percentage (one place) of each item.

Item	Frequency	Relative Frequency	Percentage
	24	$24/180 = 2/15$	13.3%
	21	$21/180 = 7/60$	11.7%
	54	$54/180 = 3/10$	30%
	28	$28/180 = 7/45$	15.6%
	53	$53/180$	29.4%

Easter Item Frequencies (J)

Name: _____ Date: _____ Score: _____

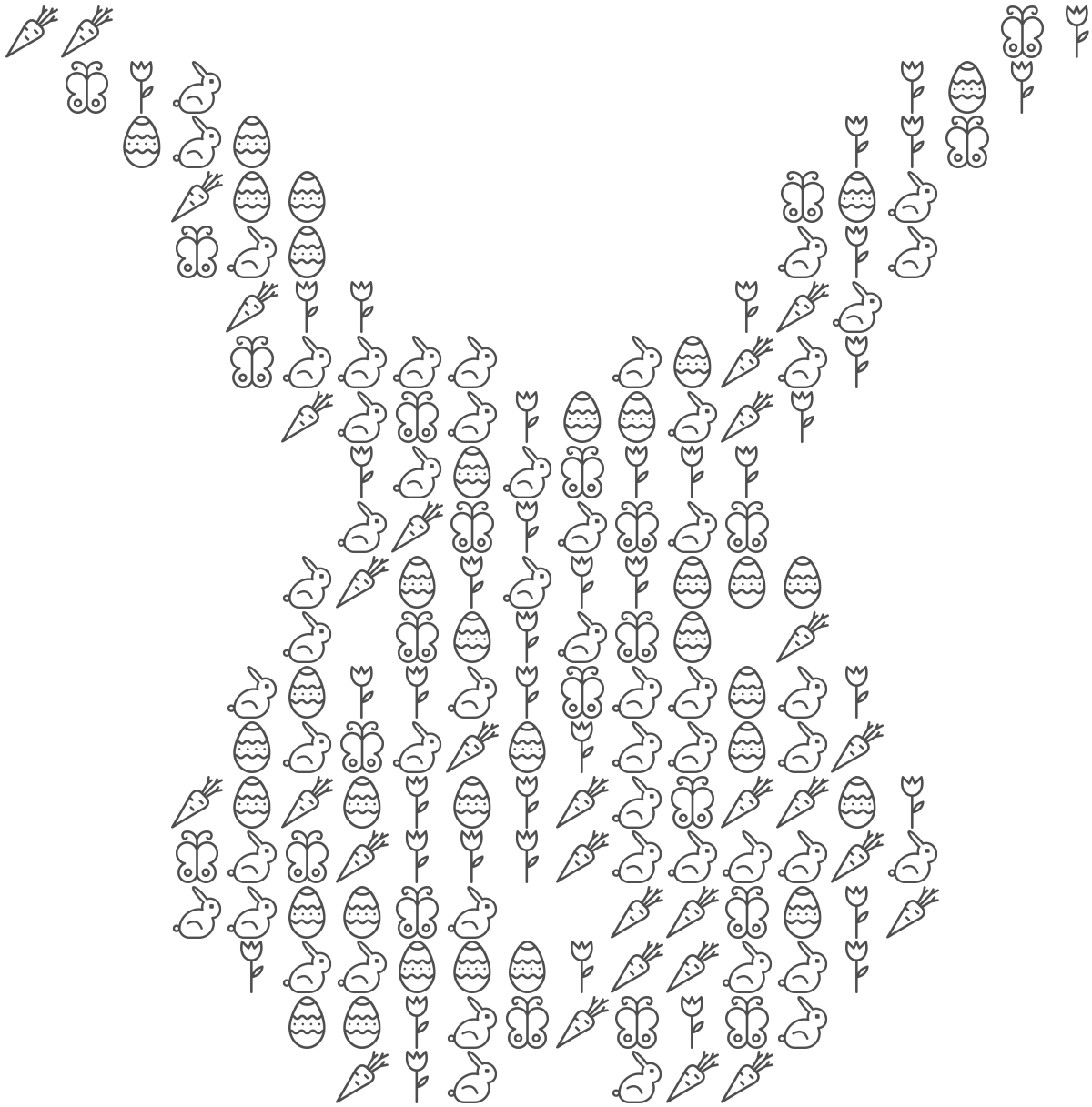

Determine the frequency, relative frequency and percentage (one place) of each item.

Item	Frequency	Relative Frequency	Percentage

Happy Easter from Math-Drills.com!

Easter Item Frequencies (J) Answers

Name: _____ Date: _____ Score: _____

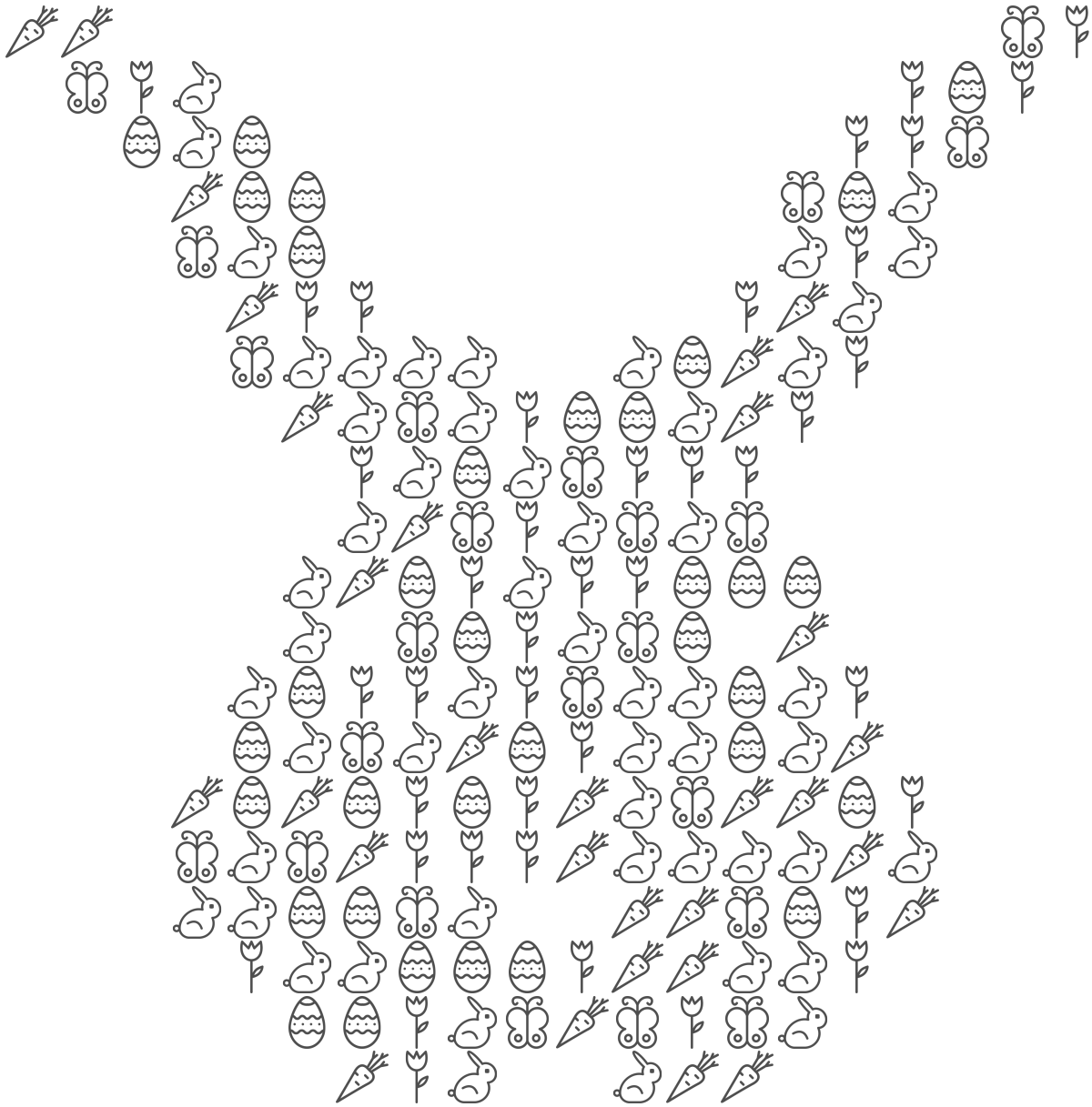

Determine the frequency, relative frequency and percentage (one place) of each item.

Item	Frequency	Relative Frequency	Percentage
	23	$23/180$	12.8%
	30	$30/180 = 1/6$	16.7%
	34	$34/180 = 17/90$	18.9%
	53	$53/180$	29.4%
	40	$40/180 = 2/9$	22.2%