Easter Rabbit Frequencies (A)

Name: _____ Date: _____ Score: _____

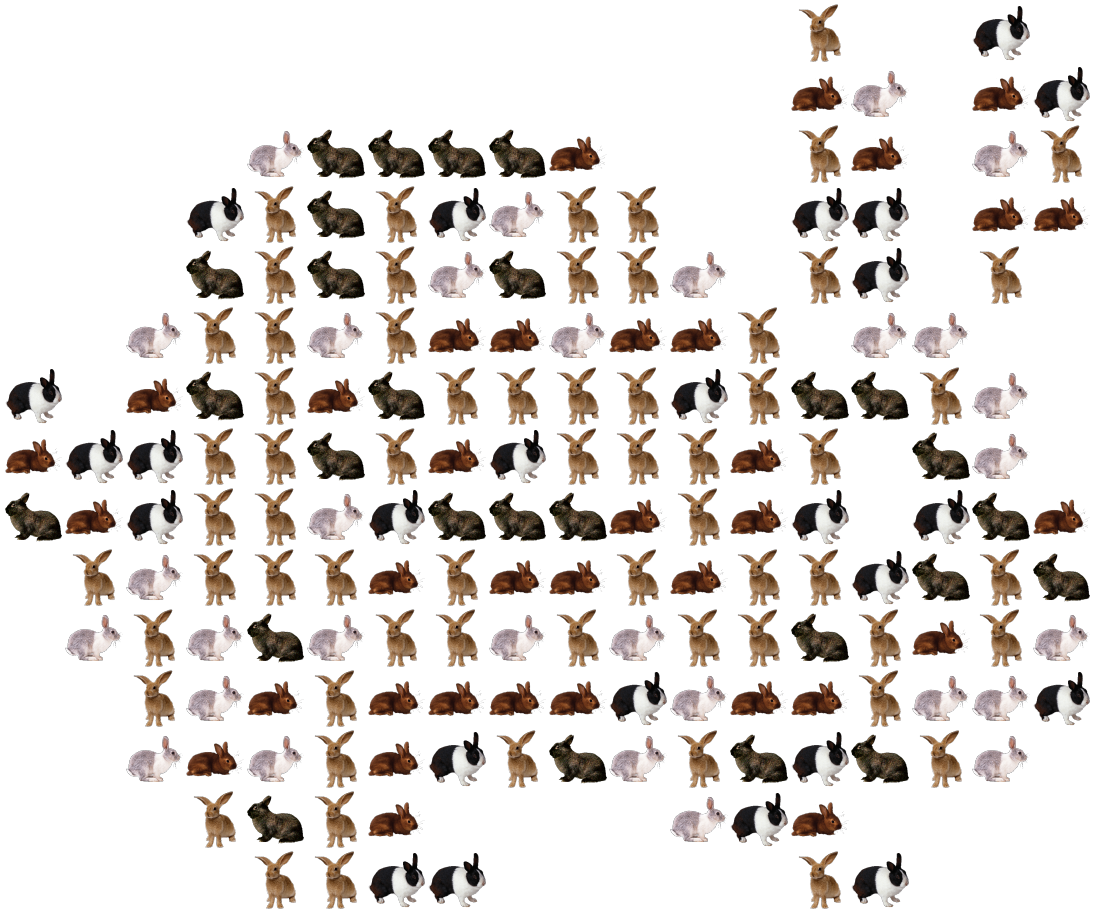

Determine the frequency, relative frequency and percentage (one place) of each item.

Item	Frequency	Relative Frequency	Percentage
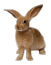			
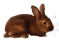			
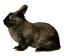			
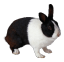			
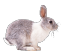			

Easter Rabbit Frequencies (A) Answers

Name: _____ Date: _____ Score: _____

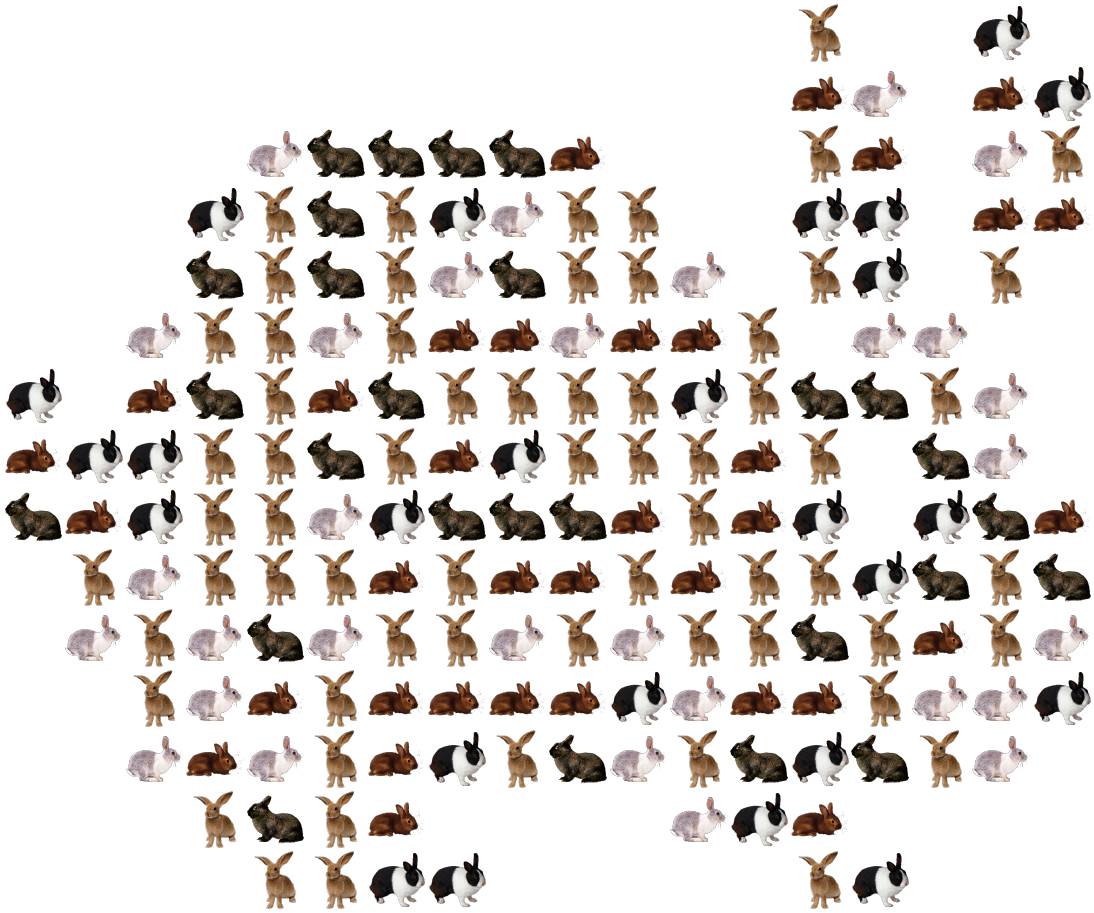

Determine the frequency, relative frequency and percentage (one place) of each item.

Item	Frequency	Relative Frequency	Percentage
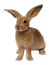	63	$63/180 = 7/20$	35%
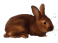	35	$35/180 = 7/36$	19.4%
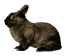	27	$27/180 = 3/20$	15%
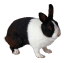	25	$25/180 = 5/36$	13.9%
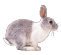	30	$30/180 = 1/6$	16.7%