Easter Eggs in a Basket (A)

Put Easter eggs with sums greater than 99 in the basket.

95 + 90

22 + 55

14 + 83

91 + 41

84 + 80

62 + 48

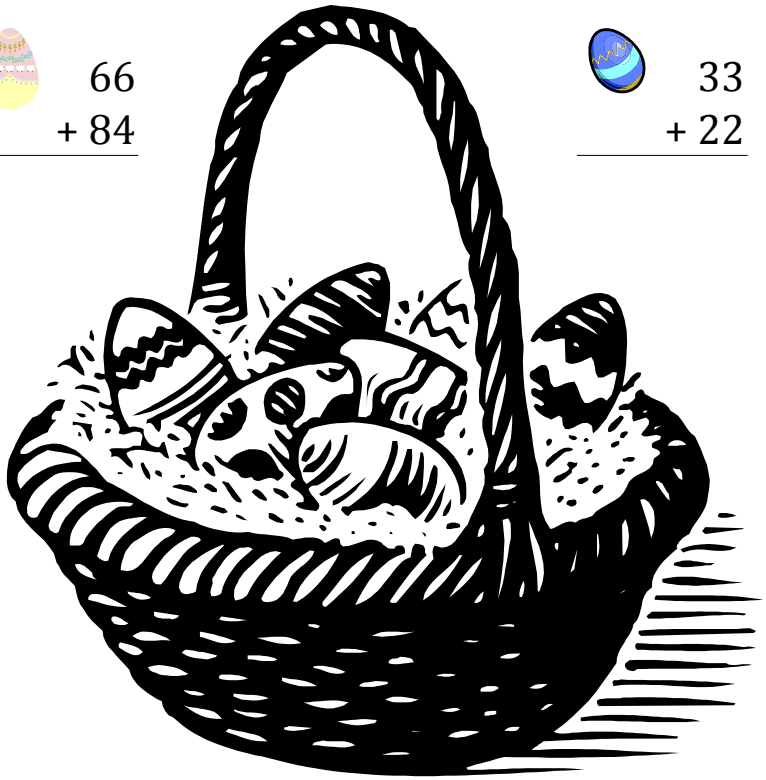

90 + 84

17 + 48

90 + 47

91 + 89

25 + 40

66 + 84

33 + 22

33 + 30

86 + 67

97 + 39

78 + 48

43 + 24

75 + 33

24 + 54

How many Easter eggs go in the basket?

Happy Easter from Math-Drills.Com!

Easter Eggs in a Basket (A) Answers

Put Easter eggs with sums greater than 99 in the basket.

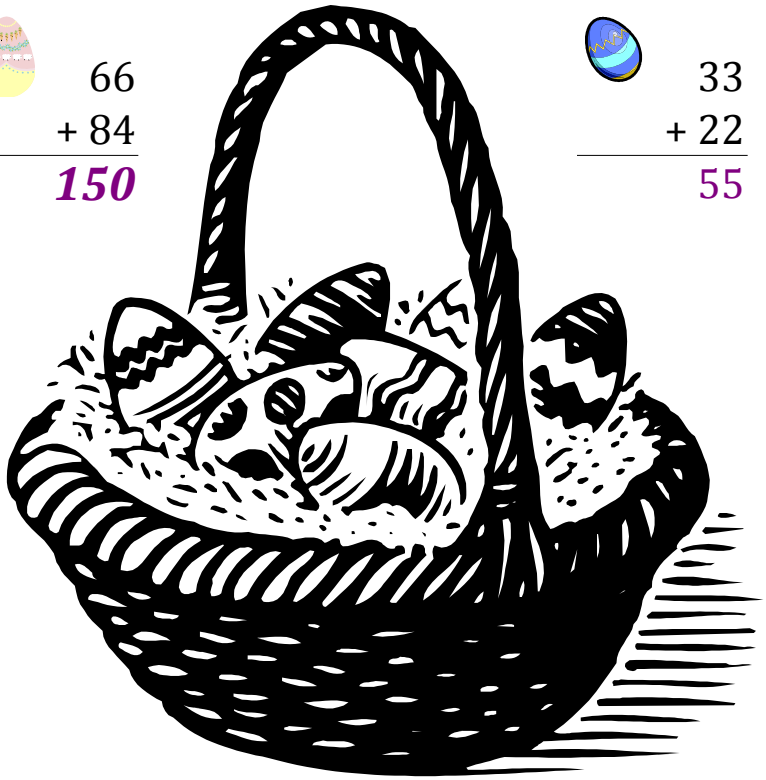

95 + 90 = ***185***	22 + 55 = 77	14 + 83 = 97	91 + 41 = ***132***	84 + 80 = ***164***
62 + 48 = ***110***	90 + 84 = ***174***	17 + 48 = 65	90 + 47 = ***137***	91 + 89 = ***180***
25 + 40 = 65	66 + 84 = ***150***		33 + 22 = 55	33 + 30 = 63
86 + 67 = ***153***				97 + 39 = ***136***
78 + 48 = ***126***				43 + 24 = 67
75 + 33 = ***108***				24 + 54 = 78

How many Easter eggs go in the basket?

12

Happy Easter from Math-Drills.Com!

Easter Eggs in a Basket (B)

Put Easter eggs with sums greater than 99 in the basket.

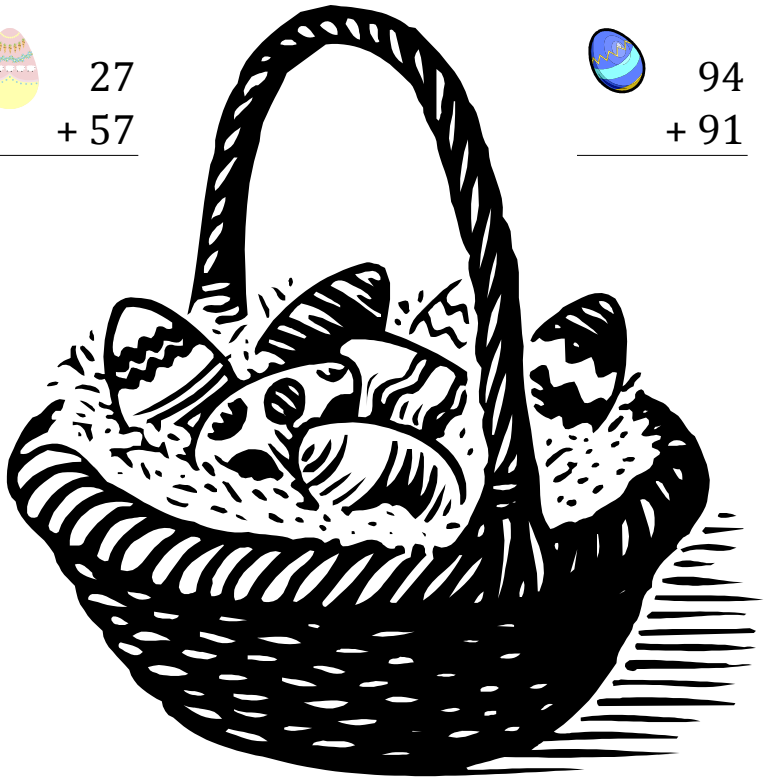

84 + 30

55 + 87

47 + 31

50 + 31

34 + 43

72 + 87

34 + 62

28 + 32

78 + 44

69 + 13

24 + 11

27 + 57

94 + 91

71 + 46

89 + 43

44 + 90

29 + 59

19 + 53

66 + 14

78 + 56

How many Easter eggs go in the basket?

Happy Easter from Math-Drills.Com!

Easter Eggs in a Basket (B) Answers

Put Easter eggs with sums greater than 99 in the basket.

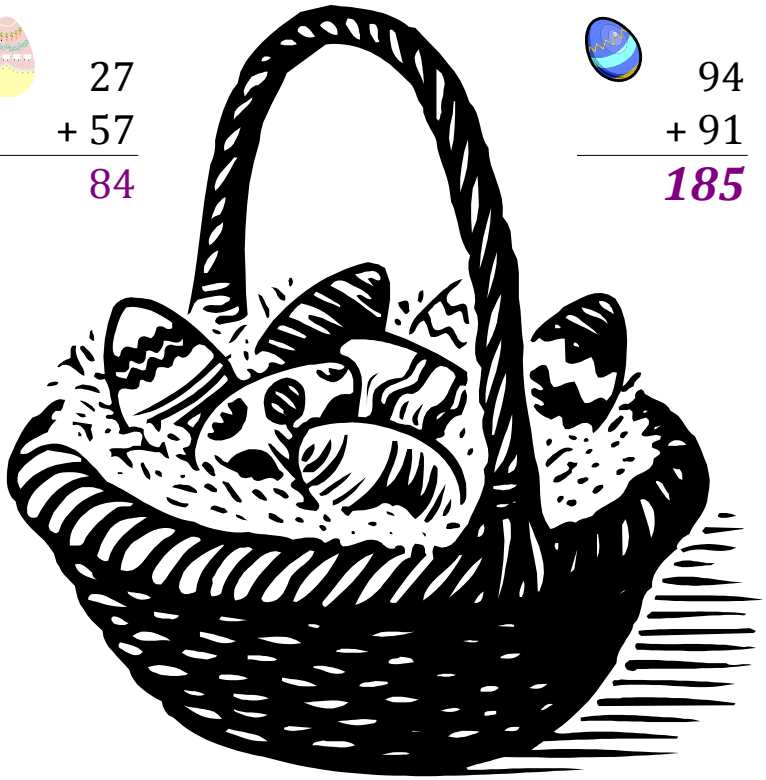

84 + 30 = ***114***	55 + 87 = ***142***	47 + 31 = 78	50 + 31 = 81	34 + 43 = 77
72 + 87 = ***159***	34 + 62 = 96	28 + 32 = 60	78 + 44 = ***122***	69 + 13 = 82
24 + 11 = 35	27 + 57 = 84		94 + 91 = ***185***	71 + 46 = ***117***
89 + 43 = ***132***				44 + 90 = ***134***
29 + 59 = 88				19 + 53 = 72
66 + 14 = 80				78 + 56 = ***134***

How many Easter eggs go in the basket?

9

Happy Easter from Math-Drills.Com!

Easter Eggs in a Basket (C)

Put Easter eggs with sums greater than 99 in the basket.

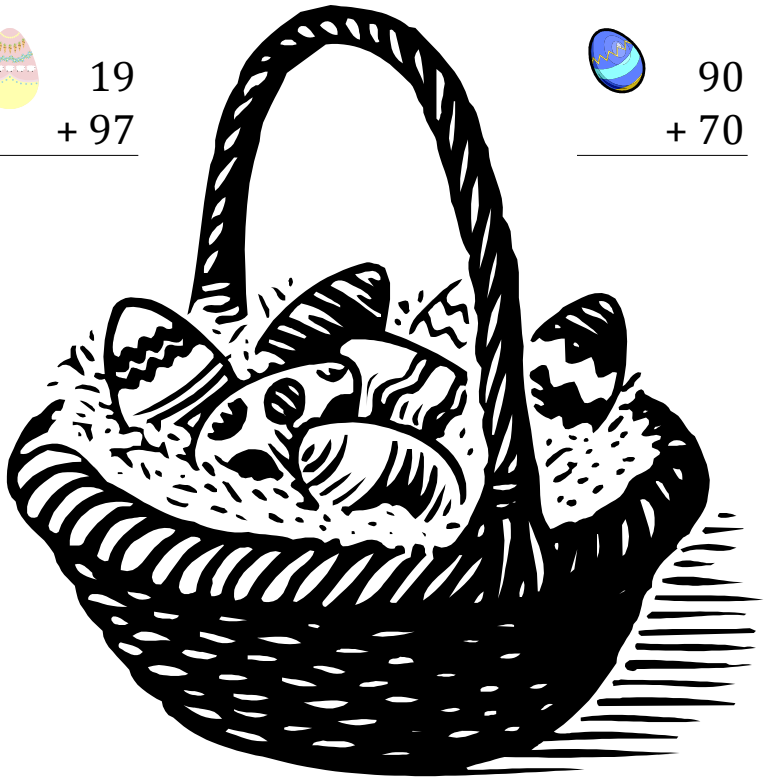

98 + 54

10 + 59

76 + 18

55 + 16

69 + 64

73 + 56

28 + 44

21 + 57

38 + 39

53 + 50

42 + 35

19 + 97

90 + 70

95 + 98

90 + 86

99 + 97

61 + 21

51 + 22

88 + 49

43 + 39

How many Easter eggs go in the basket?

Happy Easter from Math-Drills.Com!

Easter Eggs in a Basket (C) Answers

Put Easter eggs with sums greater than 99 in the basket.

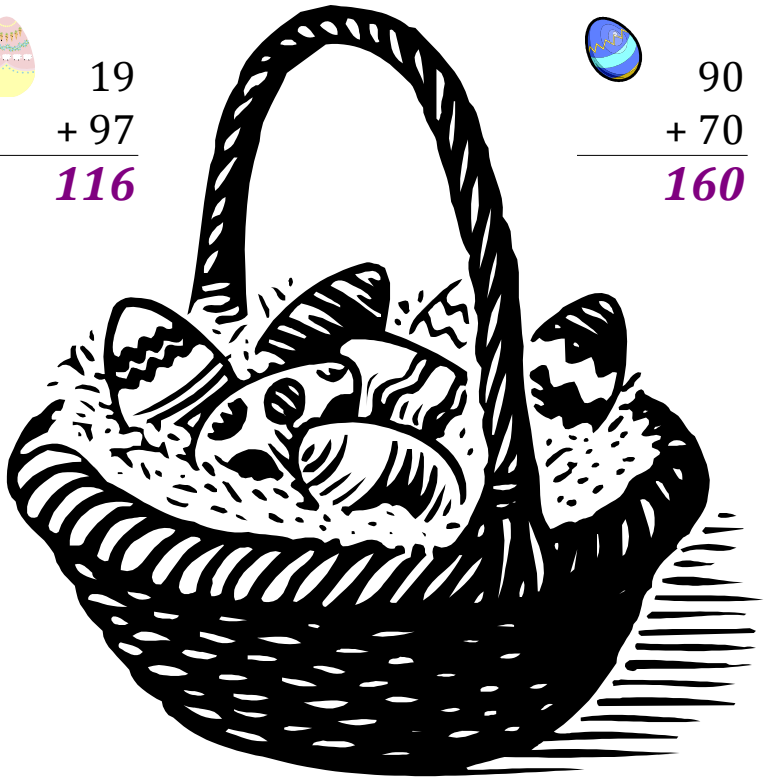

98 + 54 = ***152***	10 + 59 = 69	76 + 18 = 94	55 + 16 = 71	69 + 64 = ***133***
73 + 56 = ***129***	28 + 44 = 72	21 + 57 = 78	38 + 39 = 77	53 + 50 = ***103***
42 + 35 = 77	19 + 97 = ***116***		90 + 70 = ***160***	95 + 98 = ***193***
90 + 86 = ***176***				99 + 97 = ***196***
61 + 21 = 82				51 + 22 = 73
88 + 49 = ***137***				43 + 39 = 82

How many Easter eggs go in the basket?

10

Happy Easter from Math-Drills.Com!

Easter Eggs in a Basket (D)

Put Easter eggs with sums greater than 99 in the basket.

64 + 79

70 + 98

57 + 22

57 + 41

32 + 75

85 + 74

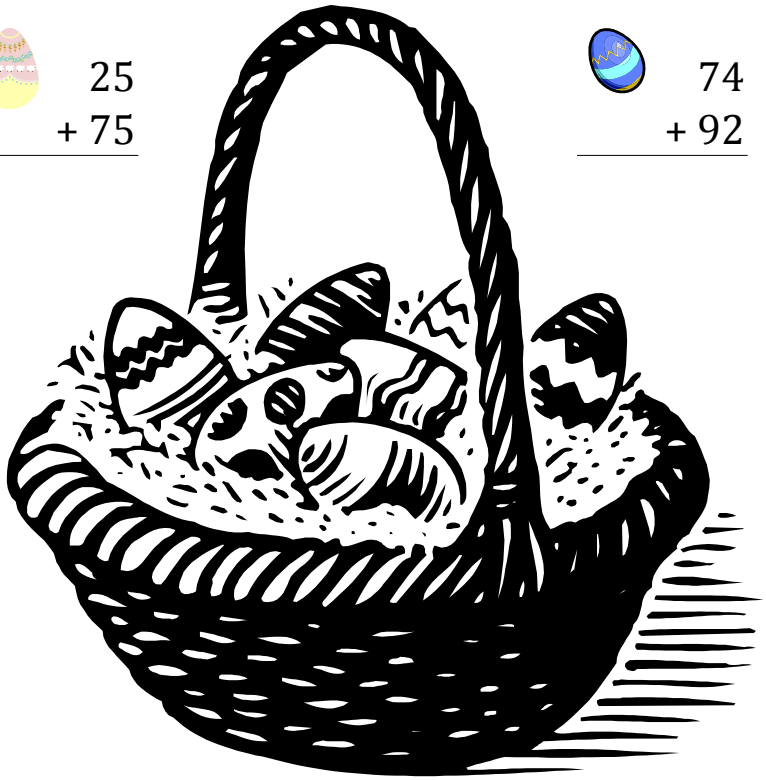

97 + 39

32 + 23

64 + 20

24 + 12

90 + 69

25 + 75

74 + 92

48 + 94

64 + 46

78 + 90

73 + 83

22 + 91

78 + 37

13 + 43

How many Easter eggs go in the basket?

Happy Easter from Math-Drills.Com!

Easter Eggs in a Basket (D) Answers

Put Easter eggs with sums greater than 99 in the basket.

64 + 79 = ***143***	70 + 98 = ***168***	57 + 22 = 79	57 + 41 = 98	32 + 75 = ***107***
85 + 74 = ***159***	97 + 39 = ***136***	32 + 23 = 55	64 + 20 = 84	24 + 12 = 36
90 + 69 = ***159***	25 + 75 = ***100***		74 + 92 = ***166***	48 + 94 = ***142***
64 + 46 = ***110***				78 + 90 = ***168***
73 + 83 = ***156***				22 + 91 = ***113***
78 + 37 = ***115***				13 + 43 = 56

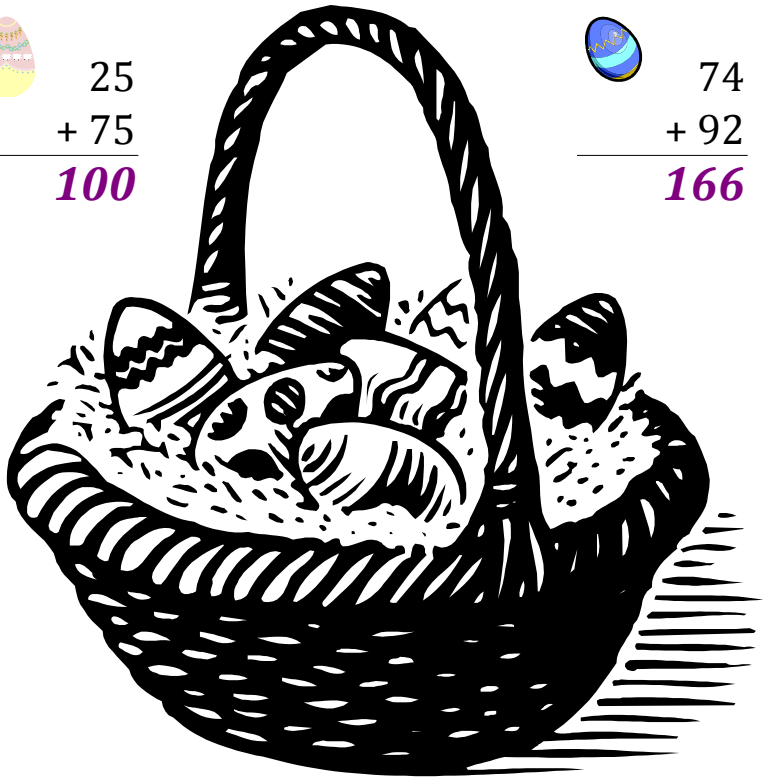

How many Easter eggs go in the basket?

14

Happy Easter from Math-Drills.Com!

Easter Eggs in a Basket (E)

Put Easter eggs with sums greater than 99 in the basket.

15 + 44

41 + 65

84 + 23

44 + 43

10 + 24

64 + 95

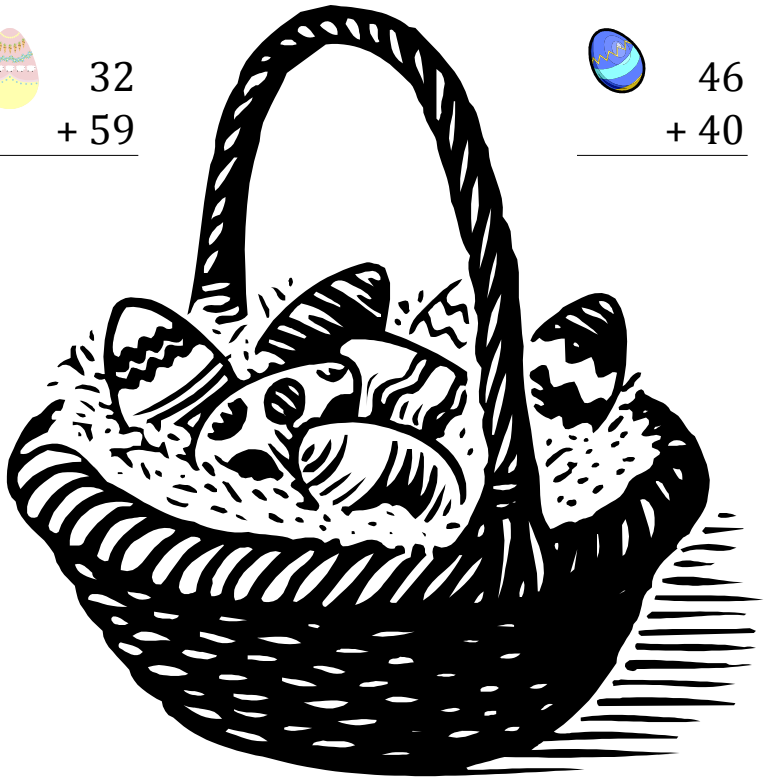

35 + 93

92 + 35

55 + 25

63 + 83

98 + 11

32 + 59

46 + 40

93 + 87

67 + 88

88 + 62

17 + 53

13 + 70

46 + 23

46 + 61

How many Easter eggs go in the basket?

Happy Easter from Math-Drills.Com!

Easter Eggs in a Basket (E) Answers

Put Easter eggs with sums greater than 99 in the basket.

15 + 44 = 59	41 + 65 = ***106***	84 + 23 = ***107***	44 + 43 = 87	10 + 24 = 34
64 + 95 = ***159***	35 + 93 = ***128***	92 + 35 = ***127***	55 + 25 = 80	63 + 83 = ***146***
98 + 11 = ***109***	32 + 59 = 91		46 + 40 = 86	93 + 87 = ***180***
67 + 88 = ***155***				88 + 62 = ***150***
17 + 53 = 70				13 + 70 = 83
46 + 23 = 69				46 + 61 = ***107***

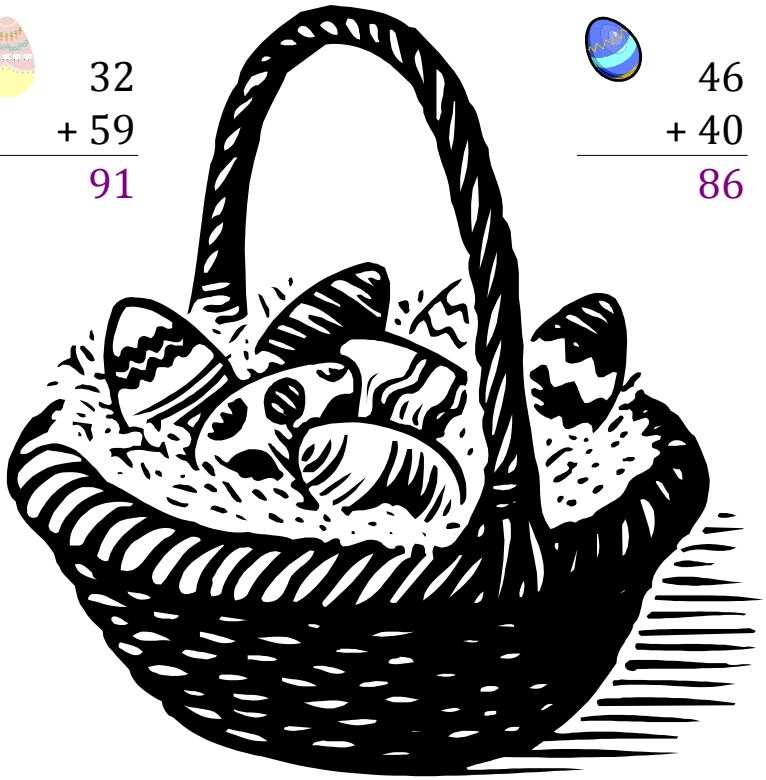

How many Easter eggs go in the basket?

11

Happy Easter from Math-Drills.Com!

Easter Eggs in a Basket (F)

Put Easter eggs with sums greater than 99 in the basket.

35 + 56

49 + 95

92 + 64

91 + 61

22 + 59

10 + 82

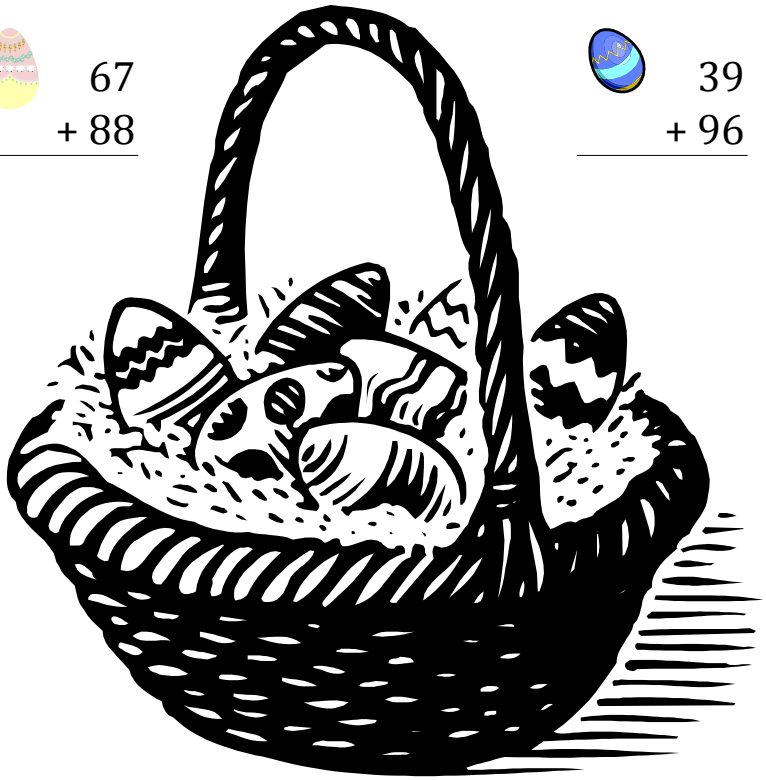

67 + 44

99 + 41

20 + 72

27 + 74

26 + 90

67 + 88

39 + 96

96 + 53

53 + 92

44 + 92

23 + 53

11 + 45

49 + 31

93 + 37

How many Easter eggs go in the basket?

Happy Easter from Math-Drills.Com!

Easter Eggs in a Basket (F) Answers

Put Easter eggs with sums greater than 99 in the basket.

35 + 56 = 91	49 + 95 = ***144***	92 + 64 = ***156***	91 + 61 = ***152***	22 + 59 = 81
10 + 82 = 92	67 + 44 = ***111***	99 + 41 = ***140***	20 + 72 = 92	27 + 74 = ***101***
26 + 90 = ***116***	67 + 88 = ***155***		39 + 96 = ***135***	96 + 53 = ***149***
53 + 92 = ***145***				44 + 92 = ***136***
23 + 53 = 76				11 + 45 = 56
49 + 31 = 80				93 + 37 = ***130***

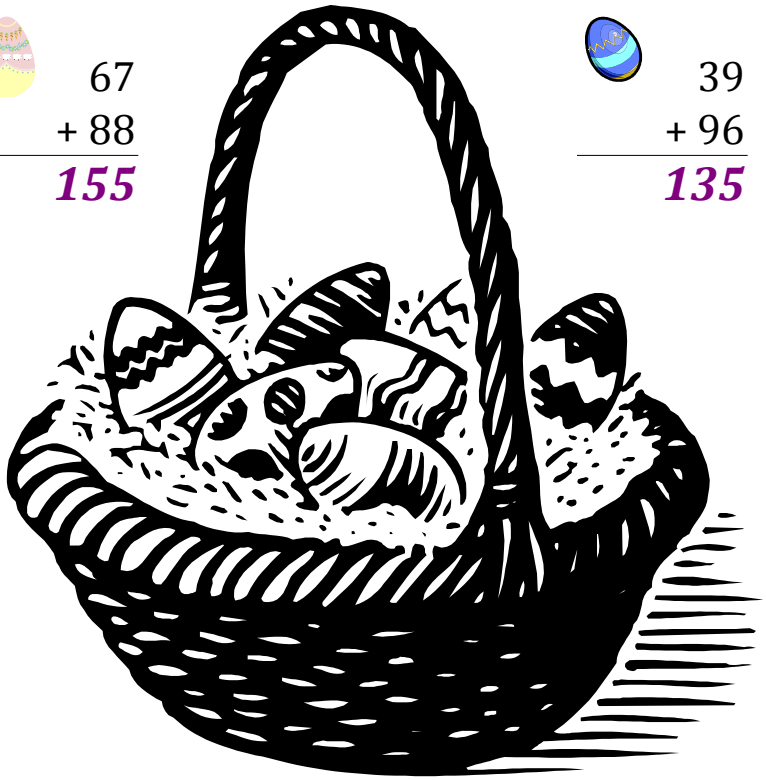

How many Easter eggs go in the basket?

13

Happy Easter from Math-Drills.Com!

Easter Eggs in a Basket (G)

Put Easter eggs with sums greater than 99 in the basket.

51 + 44

61 + 13

31 + 14

31 + 98

34 + 94

59 + 39

85 + 61

48 + 36

57 + 63

60 + 29

33 + 49

92 + 84

97 + 55

48 + 20

90 + 55

22 + 88

12 + 62

78 + 47

52 + 26

55 + 59

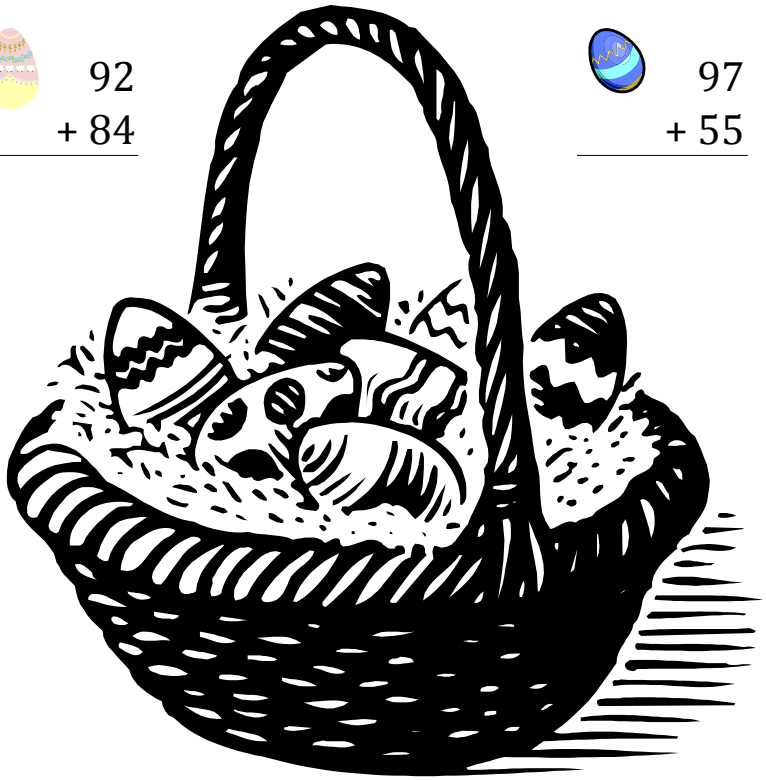

How many Easter eggs go in the basket?

Happy Easter from Math-Drills.Com!

Easter Eggs in a Basket (G) Answers

Put Easter eggs with sums greater than 99 in the basket.

51 + 44 = 95	61 + 13 = 74	31 + 14 = 45	31 + 98 = ***129***	34 + 94 = ***128***
59 + 39 = 98	85 + 61 = ***146***	48 + 36 = 84	57 + 63 = ***120***	60 + 29 = 89
33 + 49 = 82	92 + 84 = ***176***		97 + 55 = ***152***	48 + 20 = 68
90 + 55 = ***145***				22 + 88 = ***110***
12 + 62 = 74				78 + 47 = ***125***
52 + 26 = 78				55 + 59 = ***114***

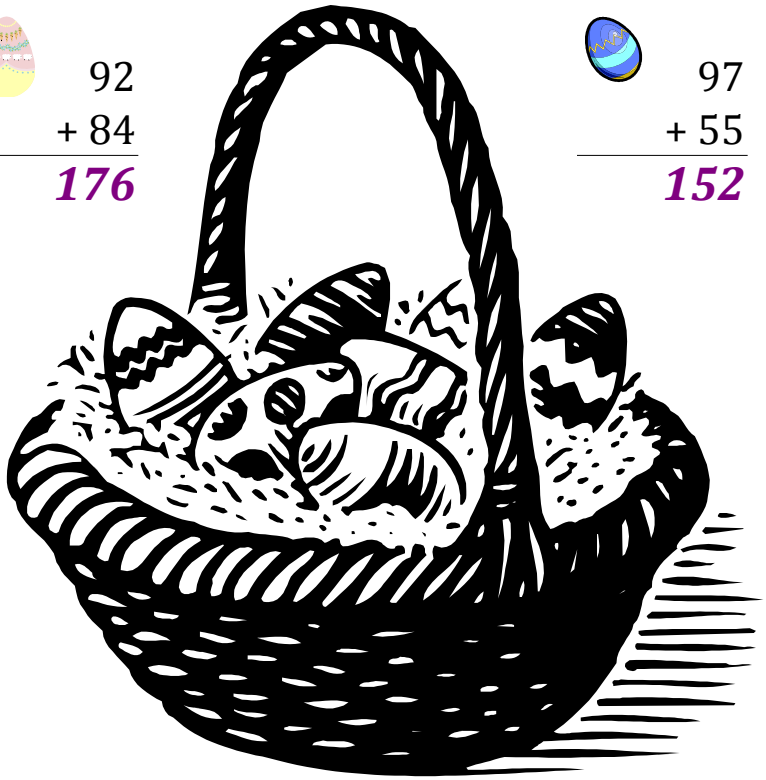

How many Easter eggs go in the basket?

10

Happy Easter from Math-Drills.Com!

Easter Eggs in a Basket (H)

Put Easter eggs with sums greater than 99 in the basket.

48 + 12

67 + 73

47 + 15

55 + 66

86 + 77

57 + 90

65 + 21

54 + 33

31 + 10

86 + 59

74 + 95

80 + 70

70 + 89

73 + 79

57 + 76

15 + 35

75 + 35

85 + 29

75 + 33

93 + 21

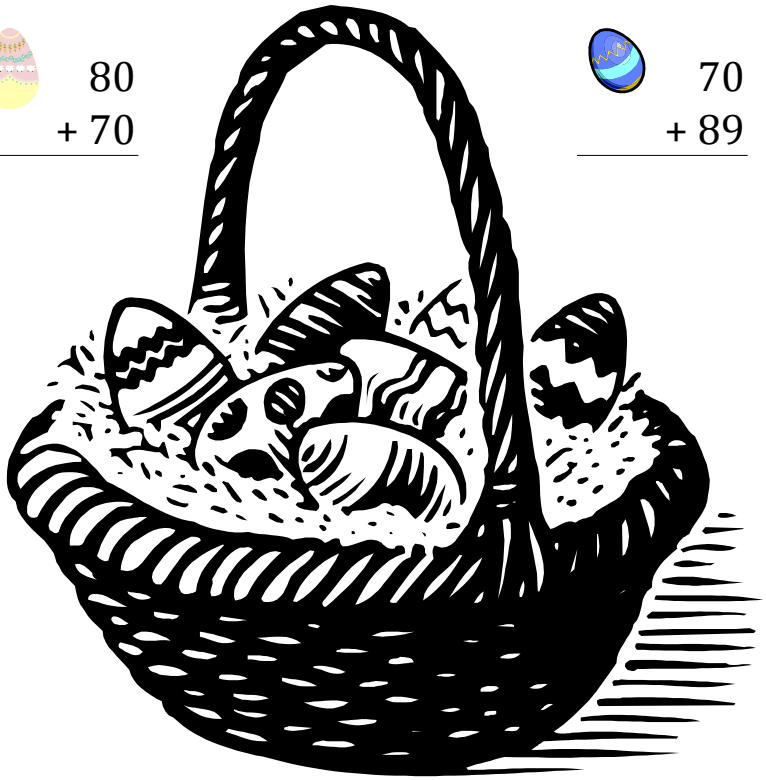

How many Easter eggs go in the basket?

Happy Easter from Math-Drills.Com!

Easter Eggs in a Basket (H) Answers

Put Easter eggs with sums greater than 99 in the basket.

48 + 12 = 60	67 + 73 = ***140***	47 + 15 = 62	55 + 66 = ***121***	86 + 77 = ***163***
57 + 90 = ***147***	65 + 21 = 86	54 + 33 = 87	31 + 10 = 41	86 + 59 = ***145***
74 + 95 = ***169***	80 + 70 = ***150***		70 + 89 = ***159***	73 + 79 = ***152***
57 + 76 = ***133***				15 + 35 = 50
75 + 35 = ***110***				85 + 29 = ***114***
75 + 33 = ***108***				93 + 21 = ***114***

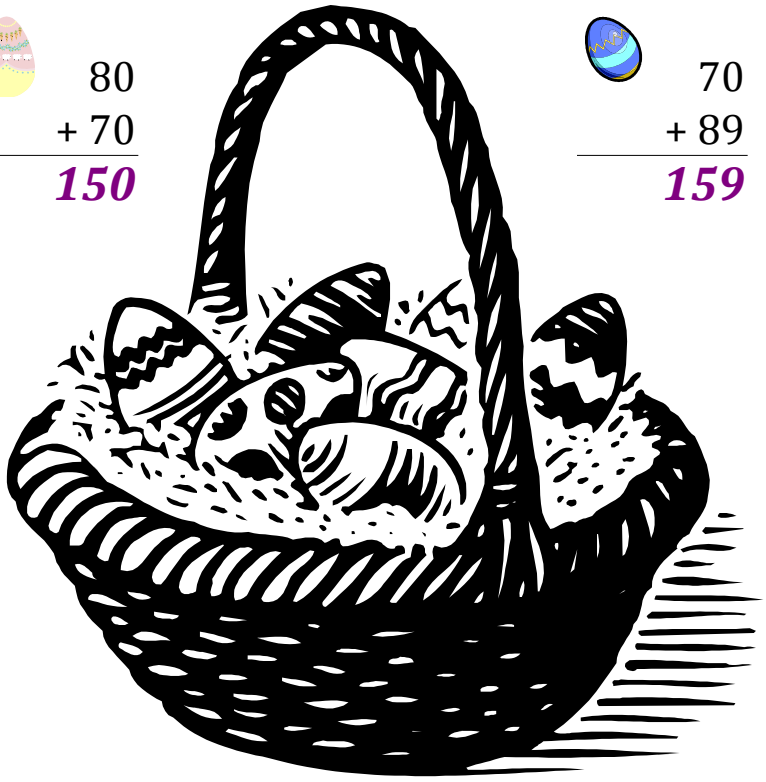

How many Easter eggs go in the basket?

14

Happy Easter from Math-Drills.Com!

Easter Eggs in a Basket (I)

Put Easter eggs with sums greater than 99 in the basket.

77 + 12

29 + 18

36 + 95

11 + 21

53 + 19

29 + 59

37 + 42

80 + 14

75 + 47

83 + 44

69 + 98

94 + 87

32 + 10

43 + 24

15 + 99

52 + 16

56 + 37

38 + 38

12 + 53

70 + 26

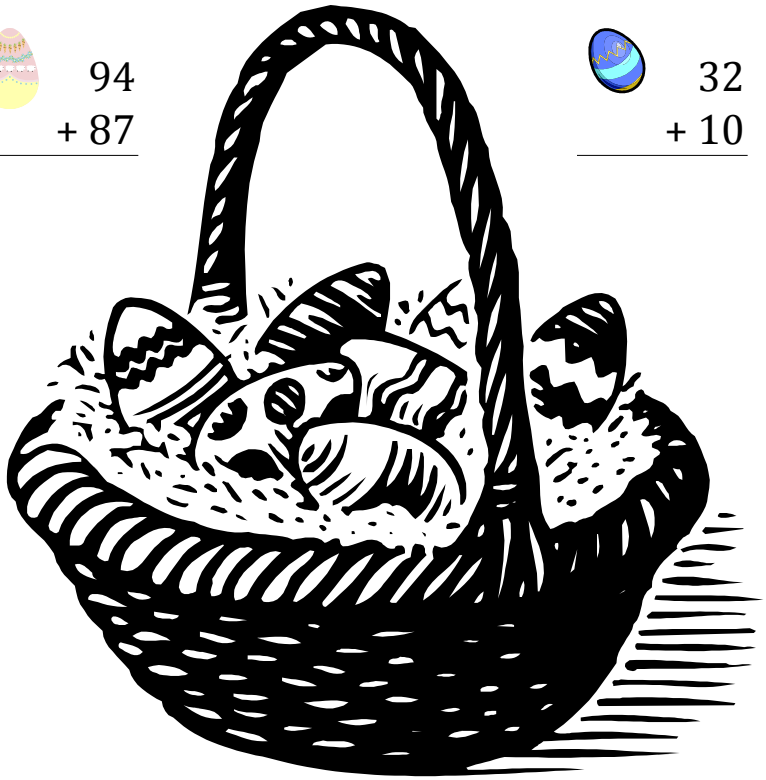

How many Easter eggs go in the basket?

Happy Easter from Math-Drills.Com!

Easter Eggs in a Basket (I) Answers

Put Easter eggs with sums greater than 99 in the basket.

77 + 12 = 89	29 + 18 = 47	36 + 95 = ***131***	11 + 21 = 32	53 + 19 = 72
29 + 59 = 88	37 + 42 = 79	80 + 14 = 94	75 + 47 = ***122***	83 + 44 = ***127***
69 + 98 = ***167***	94 + 87 = ***181***		32 + 10 = 42	43 + 24 = 67
15 + 99 = ***114***				52 + 16 = 68
56 + 37 = 93				38 + 38 = 76
12 + 53 = 65				70 + 26 = 96

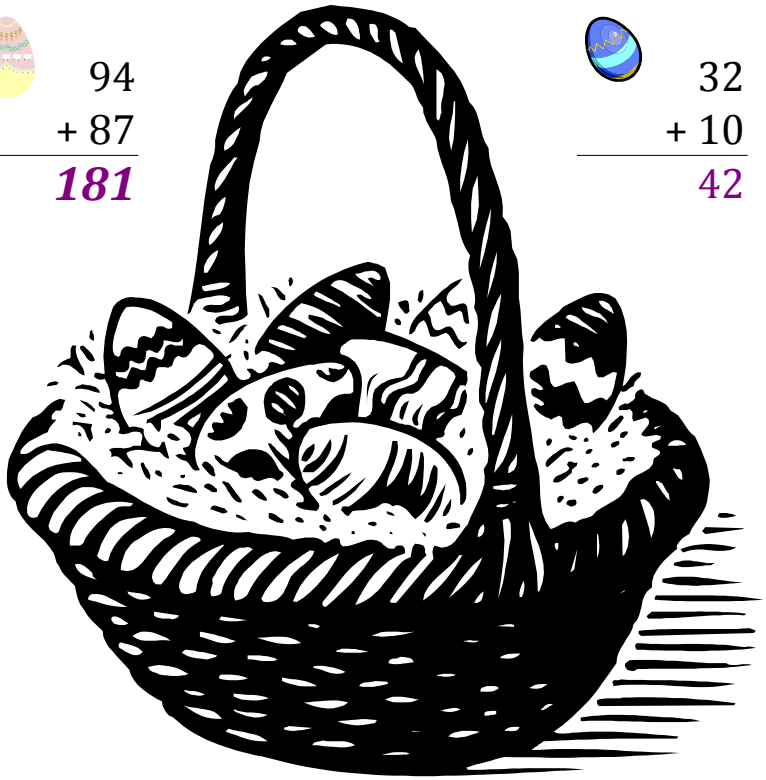

How many Easter eggs go in the basket?

6

Happy Easter from Math-Drills.Com!

Easter Eggs in a Basket (J)

Put Easter eggs with sums greater than 99 in the basket.

72 + 90

20 + 91

49 + 28

62 + 61

33 + 57

58 + 45

94 + 33

79 + 88

73 + 41

52 + 65

87 + 20

57 + 20

22 + 60

80 + 67

56 + 75

61 + 95

39 + 97

12 + 79

78 + 95

51 + 49

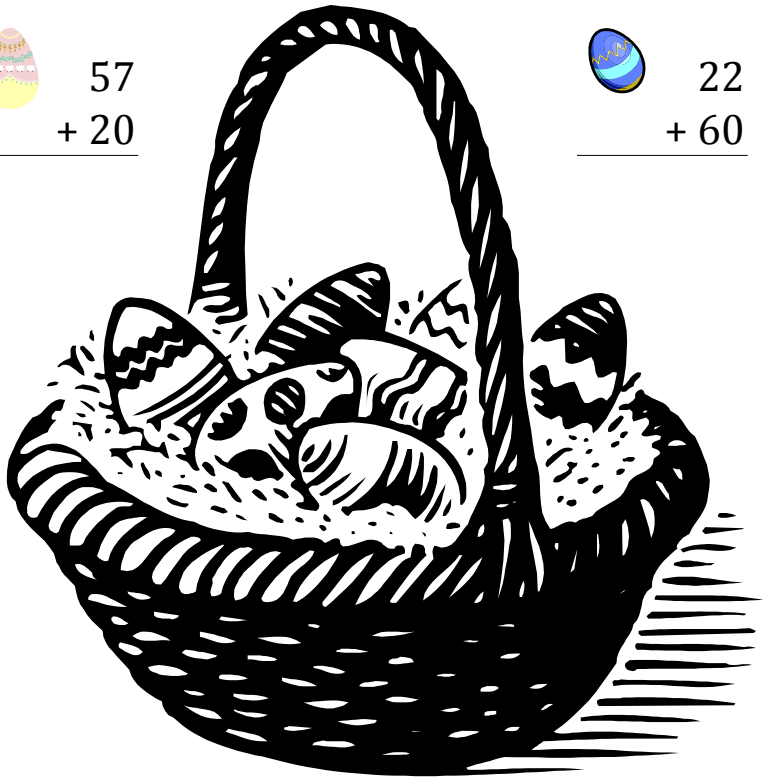

How many Easter eggs go in the basket?

Happy Easter from Math-Drills.Com!

Easter Eggs in a Basket (J) Answers

Put Easter eggs with sums greater than 99 in the basket.

72 + 90 = ***162***	20 + 91 = ***111***	49 + 28 = 77	62 + 61 = ***123***	33 + 57 = 90
58 + 45 = ***103***	94 + 33 = ***127***	79 + 88 = ***167***	73 + 41 = ***114***	52 + 65 = ***117***
87 + 20 = ***107***	57 + 20 = 77		22 + 60 = 82	80 + 67 = ***147***
56 + 75 = ***131***				61 + 95 = ***156***
39 + 97 = ***136***				12 + 79 = 91
78 + 95 = ***173***				51 + 49 = ***100***

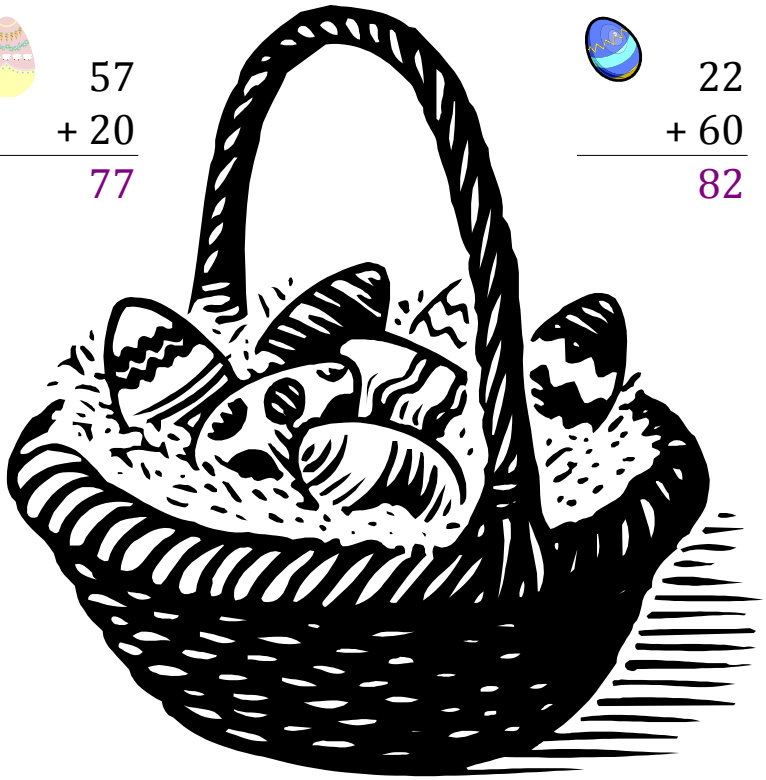

How many Easter eggs go in the basket?

15

Happy Easter from Math-Drills.Com!