Easter Eggs in a Basket (B)

Put Easter eggs with sums greater than 25 in the basket.

4 + 6

2 + 15

18 + 17

14 + 2

19 + 22

4 + 3

8 + 20

9 + 22

4 + 24

12 + 15

17 + 2

15 + 24

18 + 5

5 + 4

25 + 24

21 + 7

11 + 20

22 + 14

15 + 5

12 + 11

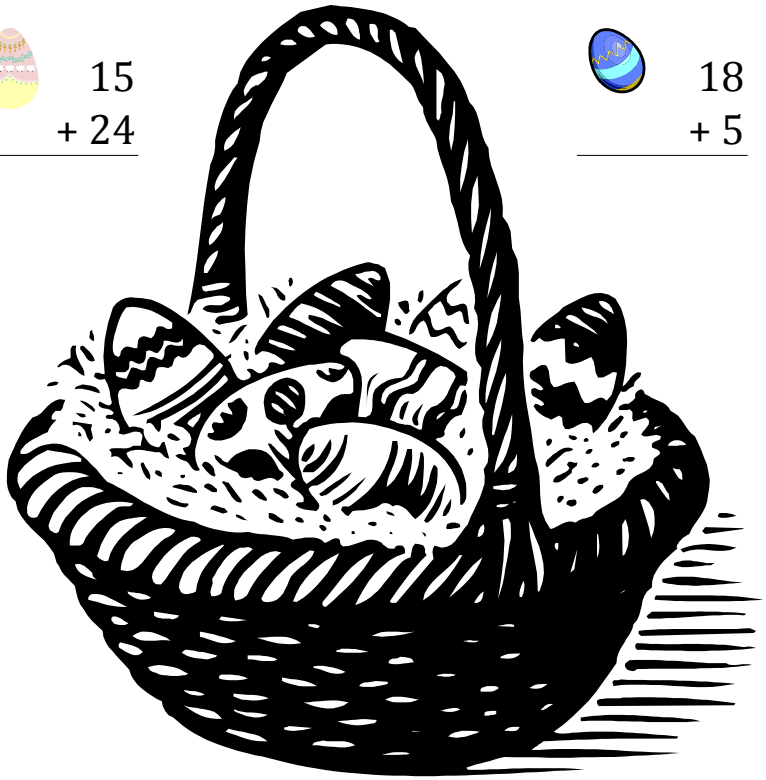

How many Easter eggs go in the basket?

Happy Easter from Math-Drills.Com!

Easter Eggs in a Basket (B) Answers

Put Easter eggs with sums greater than 25 in the basket.

4 + 6 = 10	2 + 15 = 17	18 + 17 = ***35***	14 + 2 = 16	19 + 22 = ***41***
4 + 3 = 7	8 + 20 = ***28***	9 + 22 = ***31***	4 + 24 = ***28***	12 + 15 = ***27***
17 + 2 = 19	15 + 24 = ***39***		18 + 5 = 23	5 + 4 = 9
25 + 24 = ***49***				21 + 7 = ***28***
11 + 20 = ***31***				22 + 14 = ***36***
15 + 5 = 20				12 + 11 = 23

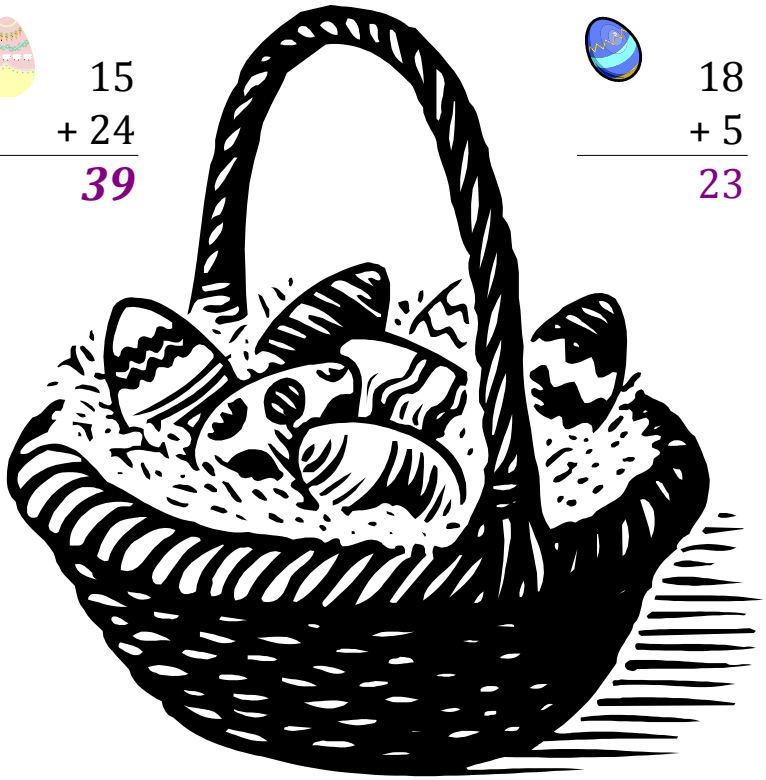

How many Easter eggs go in the basket?

11

Happy Easter from Math-Drills.Com!