Easter Eggs in a Basket (H)

Put Easter eggs with sums greater than 25 in the basket.

11 + 7

3 + 21

11 + 16

7 + 9

7 + 2

9 + 19

20 + 18

16 + 2

16 + 13

11 + 25

6 + 22

8 + 7

14 + 10

3 + 24

10 + 21

23 + 14

6 + 17

12 + 2

20 + 20

10 + 23

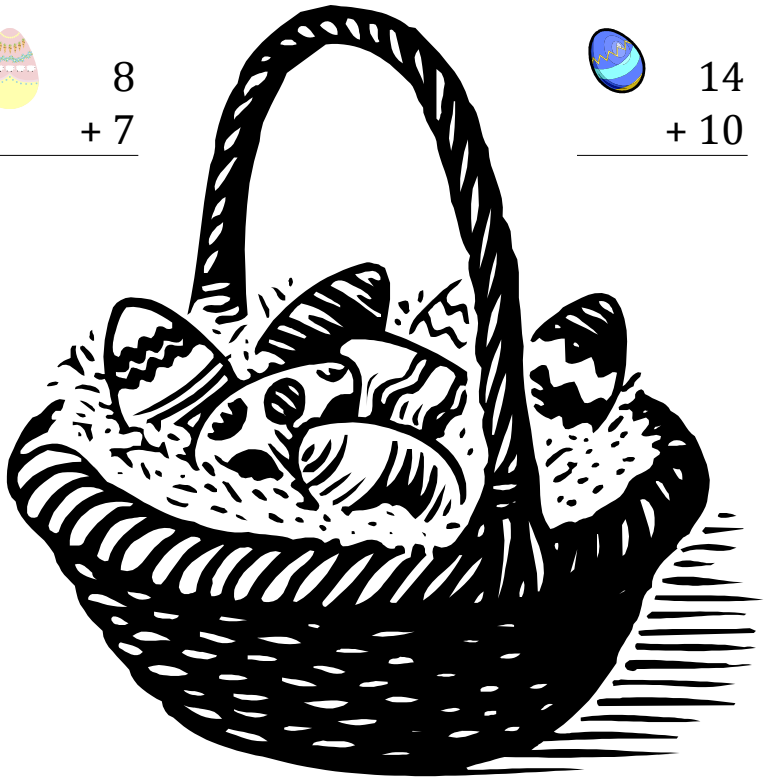

How many Easter eggs go in the basket?

Happy Easter from Math-Drills.Com!

Easter Eggs in a Basket (H) Answers

Put Easter eggs with sums greater than 25 in the basket.

11 + 7 = 18	3 + 21 = 24	11 + 16 = ***27***	7 + 9 = 16	7 + 2 = 9
9 + 19 = ***28***	20 + 18 = ***38***	16 + 2 = 18	16 + 13 = ***29***	11 + 25 = ***36***
6 + 22 = ***28***	8 + 7 = 15		14 + 10 = 24	3 + 24 = ***27***
10 + 21 = ***31***				23 + 14 = ***37***
6 + 17 = 23				12 + 2 = 14
20 + 20 = ***40***				10 + 23 = ***33***

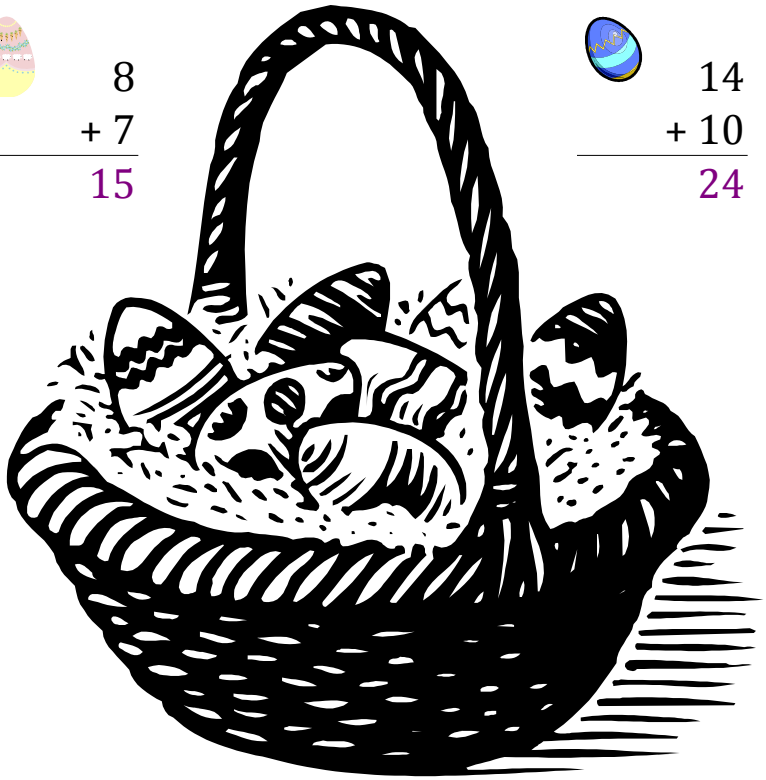

How many Easter eggs go in the basket?

11

Happy Easter from Math-Drills.Com!