Easter Eggs in a Basket (I)

Put Easter eggs with sums greater than 25 in the basket.

25 + 4

13 + 12

14 + 21

3 + 3

23 + 24

13 + 19

8 + 19

6 + 4

6 + 18

17 + 14

16 + 3

19 + 17

24 + 3

5 + 18

14 + 13

21 + 24

8 + 20

18 + 4

10 + 8

14 + 8

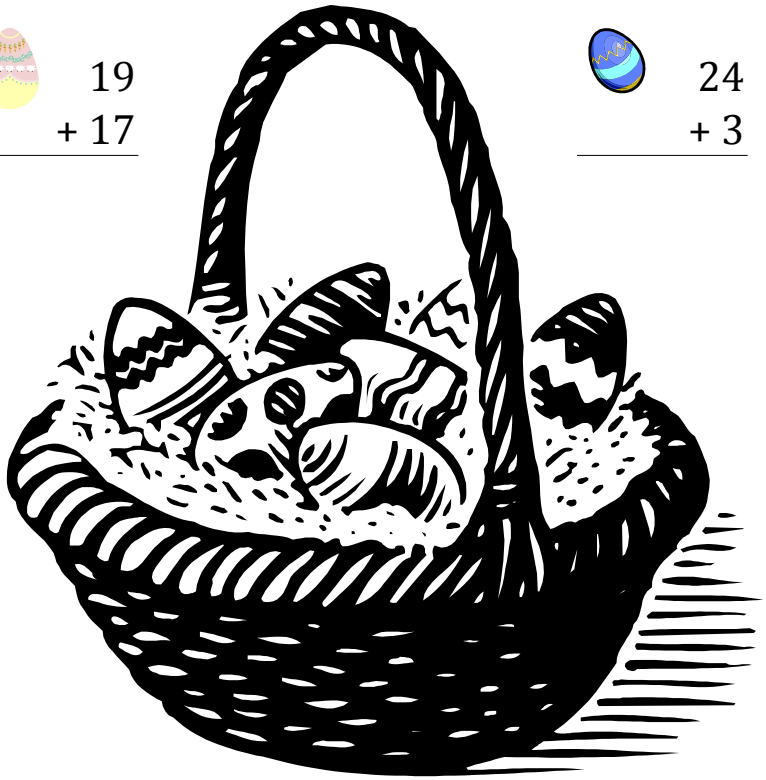

How many Easter eggs go in the basket?

Happy Easter from Math-Drills.Com!

Easter Eggs in a Basket (I) Answers

Put Easter eggs with sums greater than 25 in the basket.

25 + 4 = ***29***	13 + 12 = 25	14 + 21 = ***35***	3 + 3 = 6	23 + 24 = ***47***
13 + 19 = ***32***	8 + 19 = ***27***	6 + 4 = 10	6 + 18 = 24	17 + 14 = ***31***
16 + 3 = 19	19 + 17 = ***36***		24 + 3 = ***27***	5 + 18 = 23
14 + 13 = ***27***				21 + 24 = ***45***
8 + 20 = ***28***				18 + 4 = 22
10 + 8 = 18				14 + 8 = 22

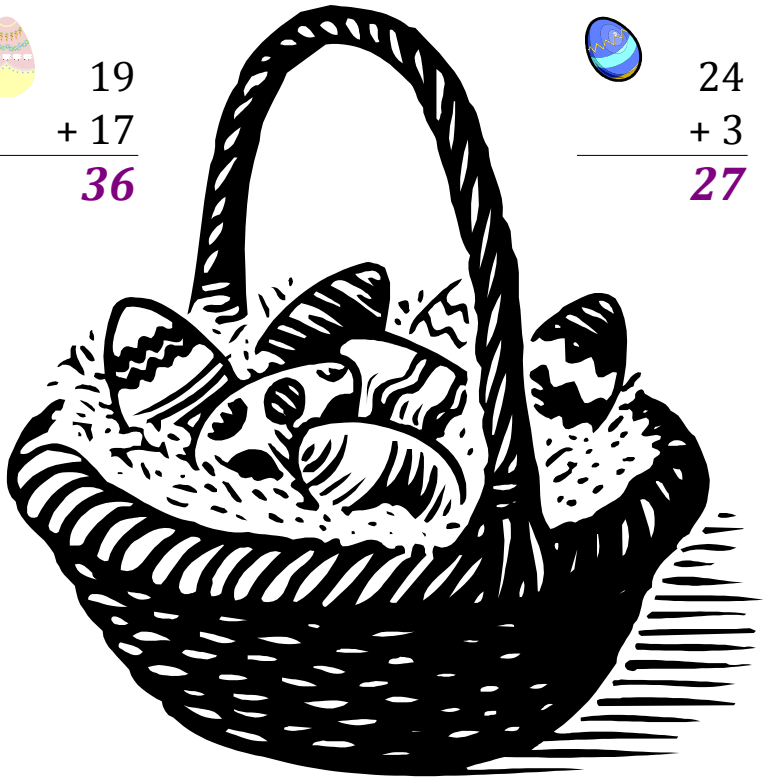

How many Easter eggs go in the basket?

11

Happy Easter from Math-Drills.Com!