Easter Eggs in a Basket (A)

Put Easter eggs with sums greater than 25 in the basket.

16 + 10

25 + 2

4 + 11

4 + 22

22 + 8

6 + 15

25 + 25

23 + 14

21 + 19

17 + 23

6 + 8

7 + 11

18 + 11

16 + 18

9 + 5

11 + 20

22 + 2

5 + 15

21 + 20

10 + 13

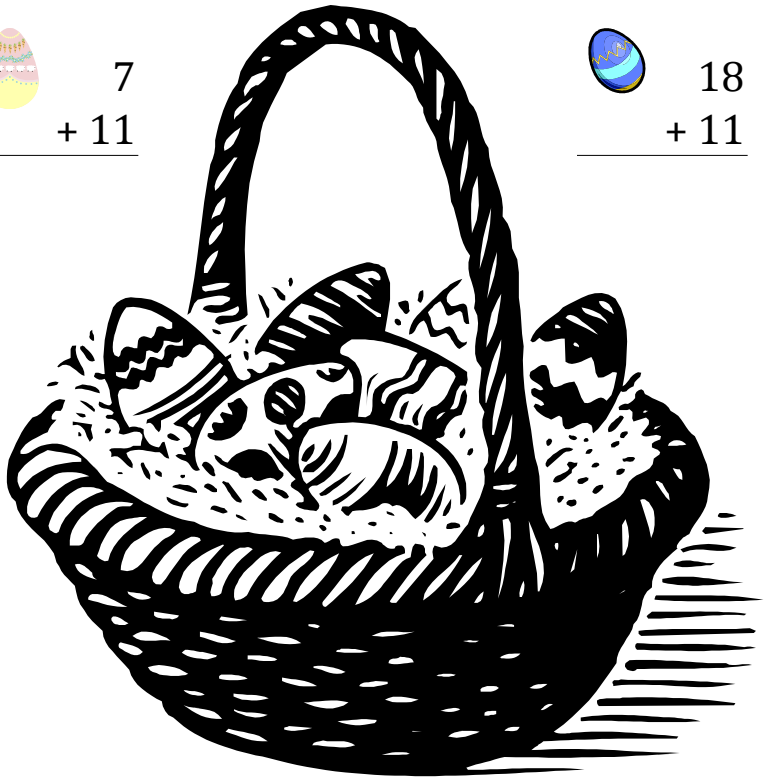

How many Easter eggs go in the basket?

Happy Easter from Math-Drills.Com!

Easter Eggs in a Basket (A) Answers

Put Easter eggs with sums greater than 25 in the basket.

16 + 10 = ***26***	25 + 2 = ***27***	4 + 11 = 15	4 + 22 = ***26***	22 + 8 = ***30***
6 + 15 = 21	25 + 25 = ***50***	23 + 14 = ***37***	21 + 19 = ***40***	17 + 23 = ***40***
6 + 8 = 14	7 + 11 = 18		18 + 11 = ***29***	16 + 18 = ***34***
9 + 5 = 14				11 + 20 = ***31***
22 + 2 = 24				5 + 15 = 20
21 + 20 = ***41***				10 + 13 = 23

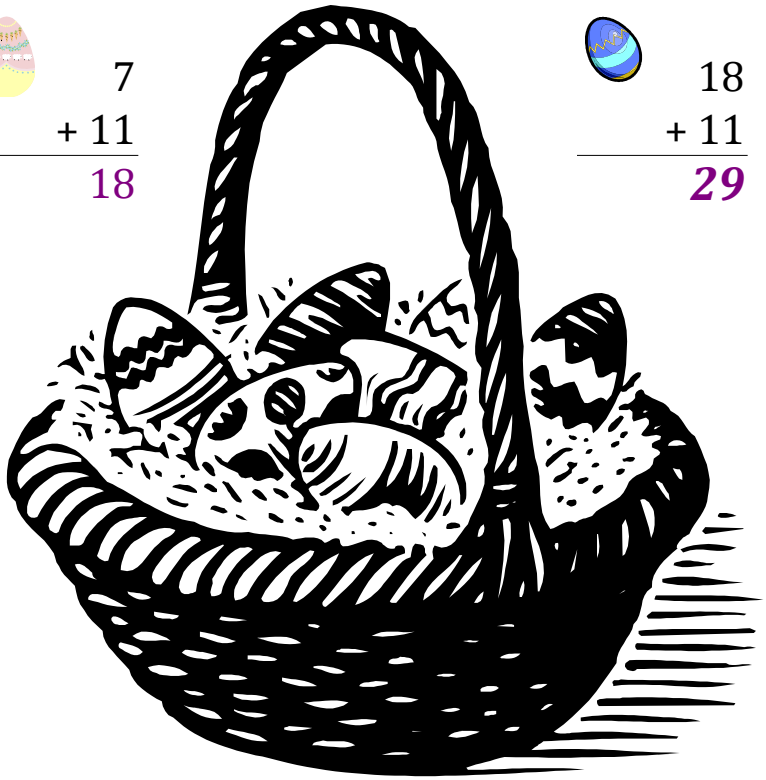

How many Easter eggs go in the basket?

12

Happy Easter from Math-Drills.Com!

Easter Eggs in a Basket (B)

Put Easter eggs with sums greater than 25 in the basket.

4 + 6

2 + 15

18 + 17

14 + 2

19 + 22

4 + 3

8 + 20

9 + 22

4 + 24

12 + 15

17 + 2

15 + 24

18 + 5

5 + 4

25 + 24

21 + 7

11 + 20

22 + 14

15 + 5

12 + 11

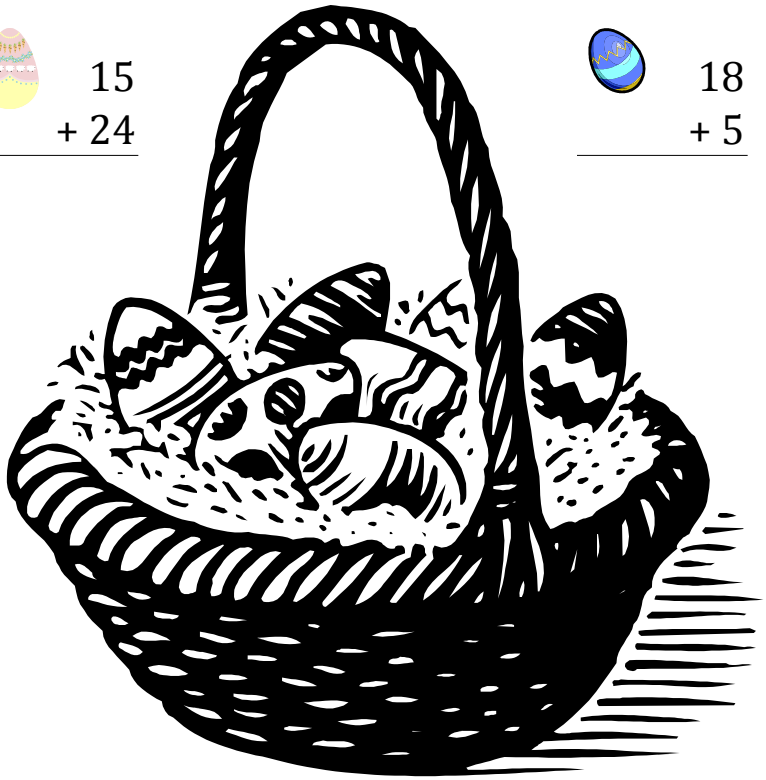

How many Easter eggs go in the basket?

Happy Easter from Math-Drills.Com!

Easter Eggs in a Basket (B) Answers

Put Easter eggs with sums greater than 25 in the basket.

4 + 6 = 10	2 + 15 = 17	18 + 17 = ***35***	14 + 2 = 16	19 + 22 = ***41***
4 + 3 = 7	8 + 20 = ***28***	9 + 22 = ***31***	4 + 24 = ***28***	12 + 15 = ***27***
17 + 2 = 19	15 + 24 = ***39***		18 + 5 = 23	5 + 4 = 9
25 + 24 = ***49***				21 + 7 = ***28***
11 + 20 = ***31***				22 + 14 = ***36***
15 + 5 = 20				12 + 11 = 23

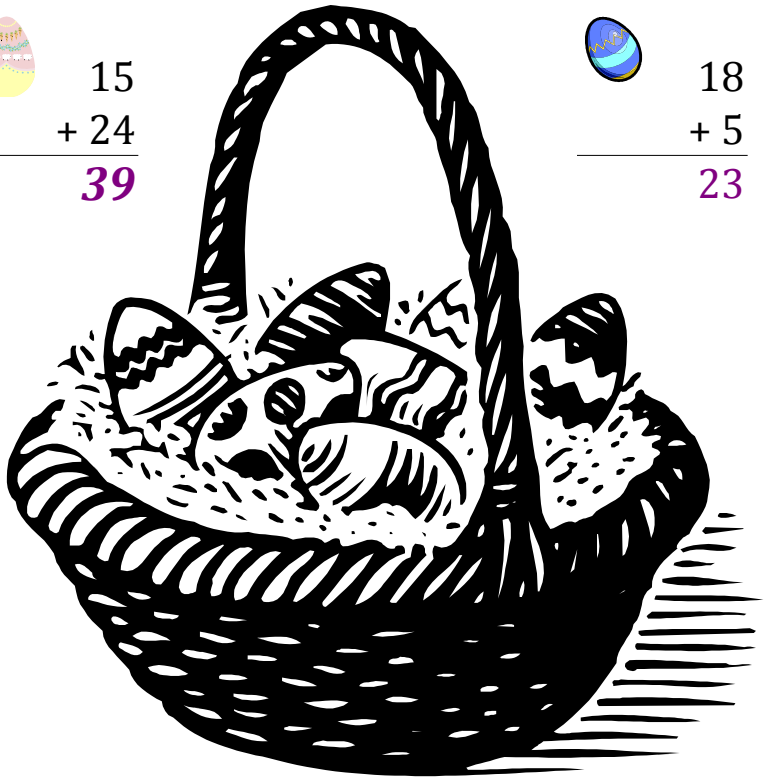

How many Easter eggs go in the basket?

11

Happy Easter from Math-Drills.Com!

Easter Eggs in a Basket (C)

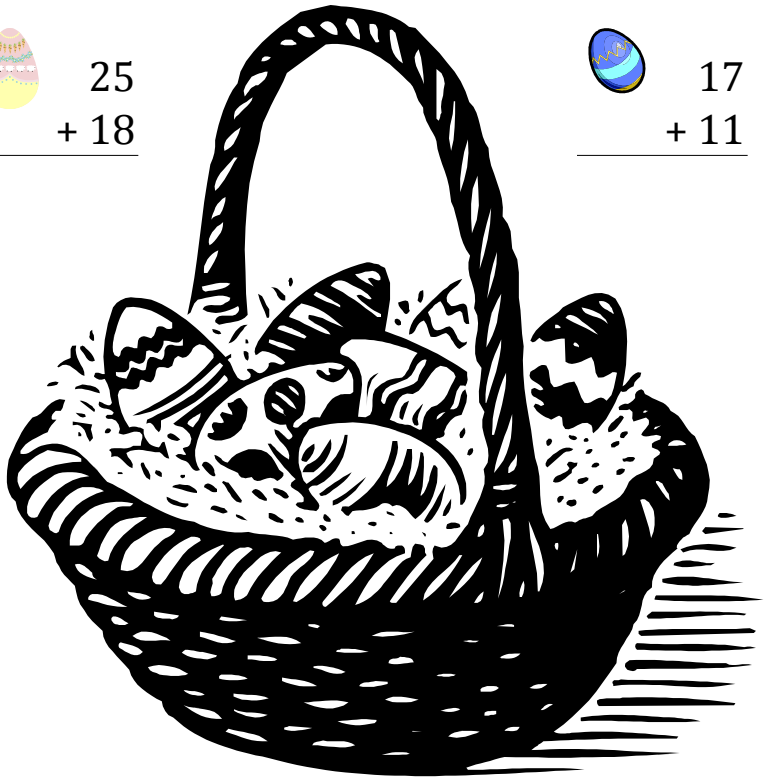

Put Easter eggs with sums greater than 25 in the basket.

17 + 23

3 + 2

8 + 20

16 + 3

16 + 3

3 + 9

20 + 9

16 + 24

13 + 8

24 + 25

10 + 6

25 + 18

17 + 11

23 + 6

8 + 5

6 + 3

13 + 12

6 + 7

25 + 22

8 + 14

How many Easter eggs go in the basket?

Happy Easter from Math-Drills.Com!

Easter Eggs in a Basket (C) Answers

Put Easter eggs with sums greater than 25 in the basket.

17 + 23 = ***40***	3 + 2 = 5	8 + 20 = ***28***	16 + 3 = 19	16 + 3 = 19
3 + 9 = 12	20 + 9 = ***29***	16 + 24 = ***40***	13 + 8 = 21	24 + 25 = ***49***
10 + 6 = 16	25 + 18 = ***43***		17 + 11 = ***28***	23 + 6 = ***29***
8 + 5 = 13				6 + 3 = 9
13 + 12 = 25				6 + 7 = 13
25 + 22 = ***47***				8 + 14 = 22

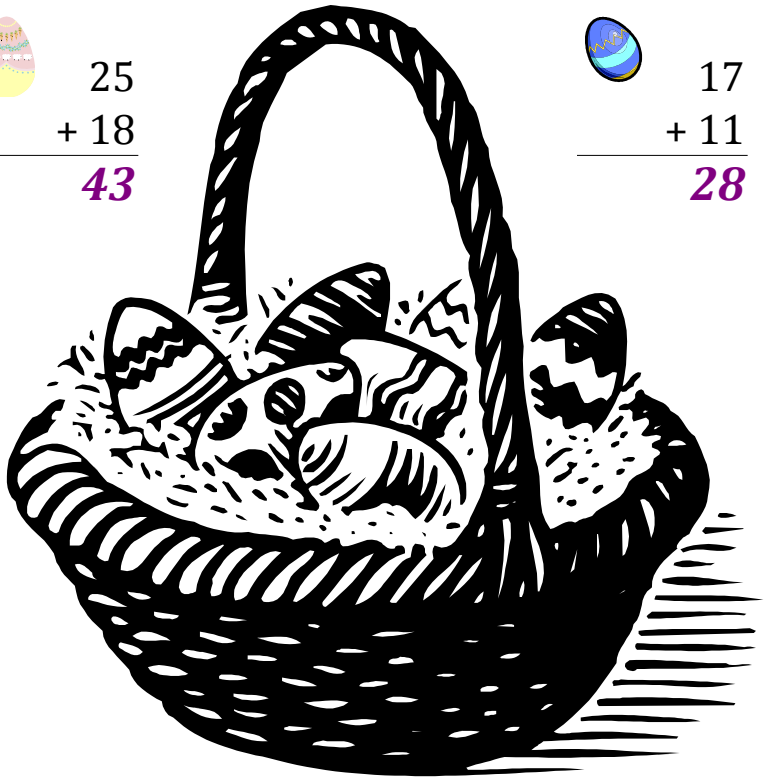

How many Easter eggs go in the basket?

9

Happy Easter from Math-Drills.Com!

Easter Eggs in a Basket (D)

Put Easter eggs with sums greater than 25 in the basket.

21 + 6

4 + 11

21 + 2

18 + 20

7 + 18

19 + 3

9 + 7

18 + 7

11 + 22

11 + 9

8 + 7

15 + 3

21 + 6

6 + 12

12 + 2

4 + 19

14 + 4

25 + 25

3 + 9

14 + 6

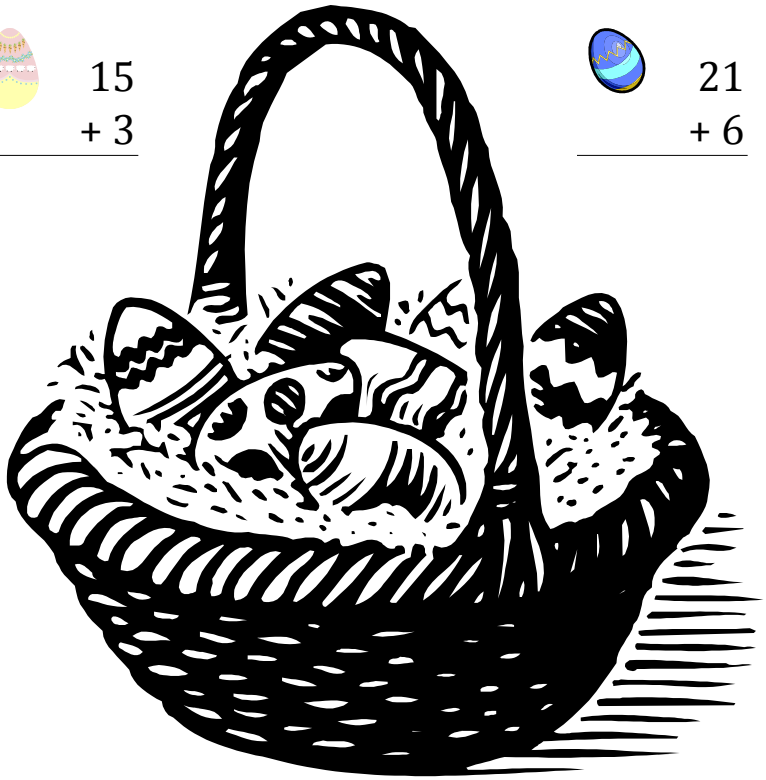

How many Easter eggs go in the basket?

Happy Easter from Math-Drills.Com!

Easter Eggs in a Basket (D) Answers

Put Easter eggs with sums greater than 25 in the basket.

21 + 6 = ***27***	4 + 11 = 15	21 + 2 = 23	18 + 20 = ***38***	7 + 18 = 25
19 + 3 = 22	9 + 7 = 16	18 + 7 = 25	11 + 22 = ***33***	11 + 9 = 20
8 + 7 = 15	15 + 3 = 18		21 + 6 = ***27***	6 + 12 = 18
12 + 2 = 14				4 + 19 = 23
14 + 4 = 18				25 + 25 = ***50***
3 + 9 = 12				14 + 6 = 20

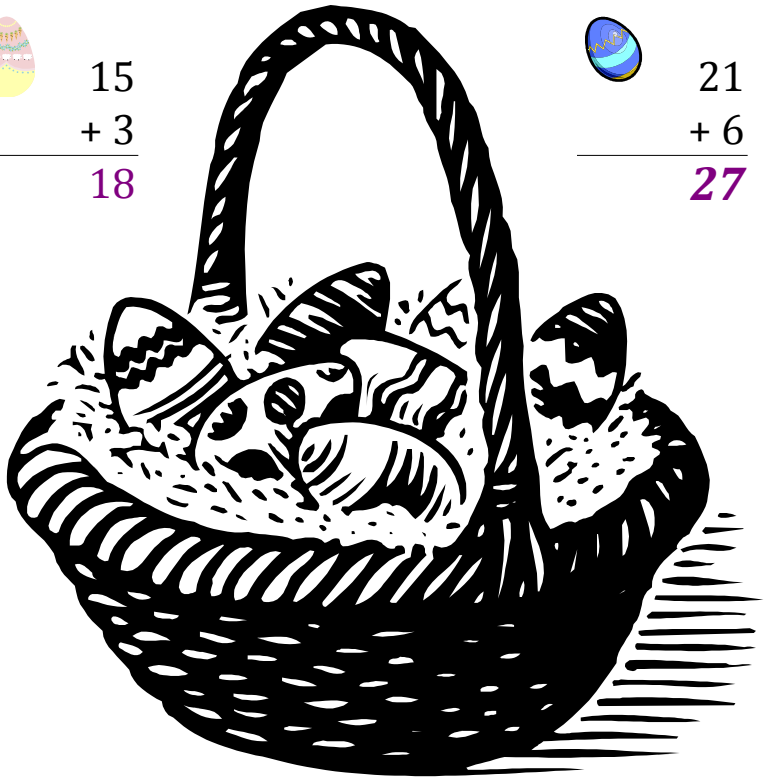

How many Easter eggs go in the basket?

5

Happy Easter from Math-Drills.Com!

Easter Eggs in a Basket (E)

Put Easter eggs with sums greater than 25 in the basket.

20 + 7

14 + 12

10 + 23

16 + 4

10 + 24

16 + 25

14 + 12

21 + 19

5 + 12

18 + 13

24 + 18

22 + 11

2 + 3

5 + 15

13 + 11

22 + 15

6 + 25

23 + 22

4 + 20

16 + 4

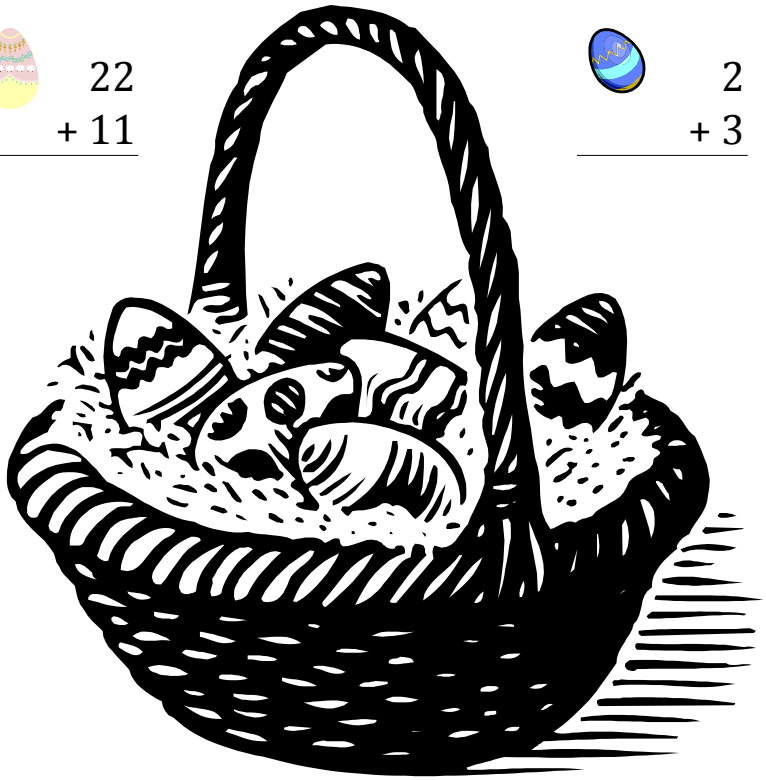

How many Easter eggs go in the basket?

Happy Easter from Math-Drills.Com!

Easter Eggs in a Basket (E) Answers

Put Easter eggs with sums greater than 25 in the basket.

20 + 7 = ***27***	14 + 12 = ***26***	10 + 23 = ***33***	16 + 4 = 20	10 + 24 = ***34***
16 + 25 = ***41***	14 + 12 = ***26***	21 + 19 = ***40***	5 + 12 = 17	18 + 13 = ***31***
24 + 18 = ***42***	22 + 11 = ***33***		2 + 3 = 5	5 + 15 = 20
13 + 11 = 24				22 + 15 = ***37***
6 + 25 = ***31***				23 + 22 = ***45***
4 + 20 = 24				16 + 4 = 20

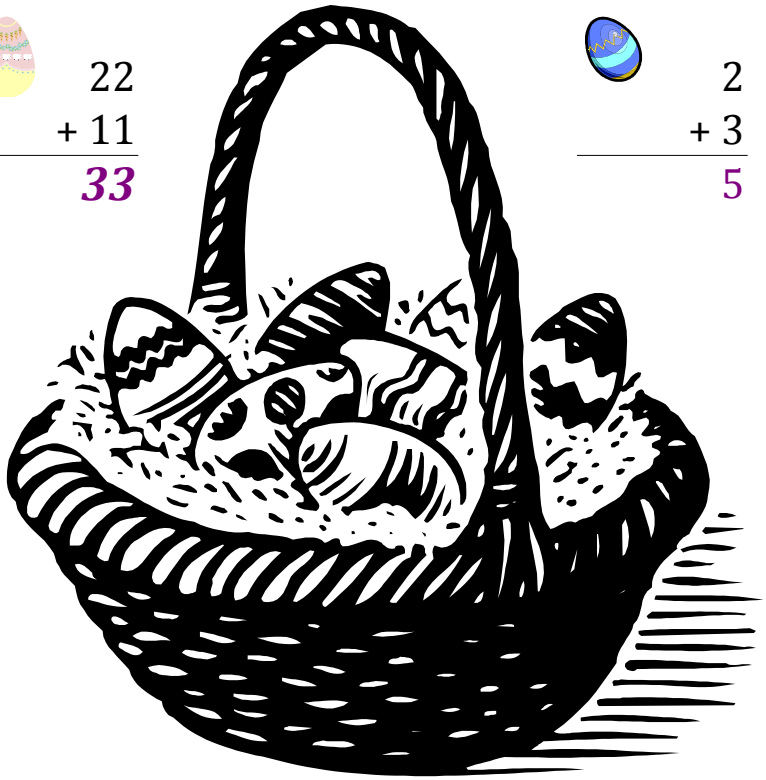

How many Easter eggs go in the basket?

13

Happy Easter from Math-Drills.Com!

Easter Eggs in a Basket (F)

Put Easter eggs with sums greater than 25 in the basket.

18 + 11

21 + 18

5 + 2

16 + 3

21 + 14

14 + 18

25 + 15

17 + 6

22 + 6

16 + 24

22 + 24

14 + 4

7 + 6

11 + 10

22 + 3

14 + 12

19 + 6

21 + 19

19 + 8

18 + 15

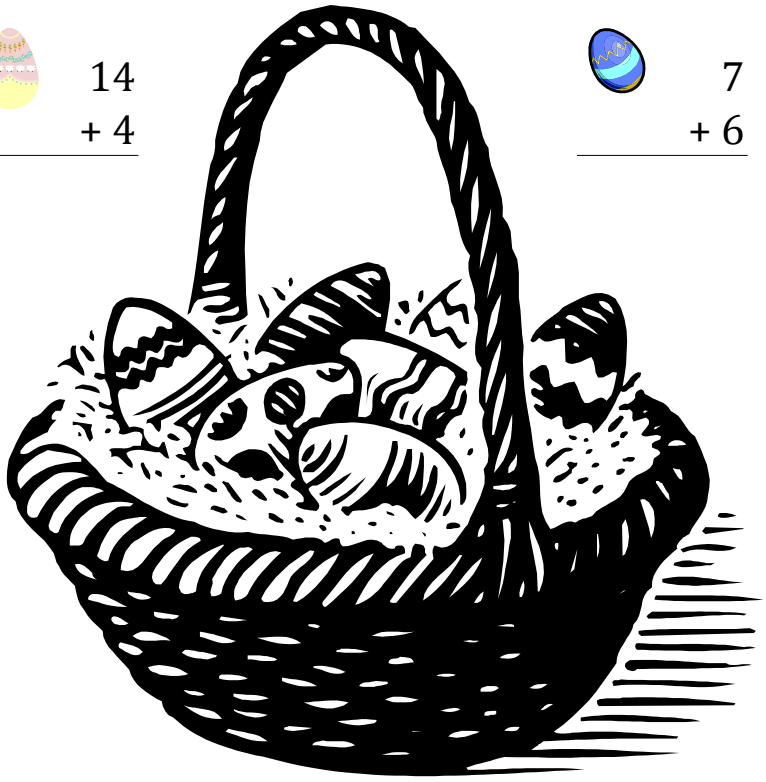

How many Easter eggs go in the basket?

Happy Easter from Math-Drills.Com!

Easter Eggs in a Basket (F) Answers

Put Easter eggs with sums greater than 25 in the basket.

18 + 11 = **29**	21 + 18 = **39**	5 + 2 = 7	16 + 3 = 19	21 + 14 = **35**
14 + 18 = **32**	25 + 15 = **40**	17 + 6 = 23	22 + 6 = **28**	16 + 24 = **40**
22 + 24 = **46**	14 + 4 = 18		7 + 6 = 13	11 + 10 = 21
22 + 3 = 25				14 + 12 = **26**
19 + 6 = 25				21 + 19 = **40**
19 + 8 = **27**				18 + 15 = **33**

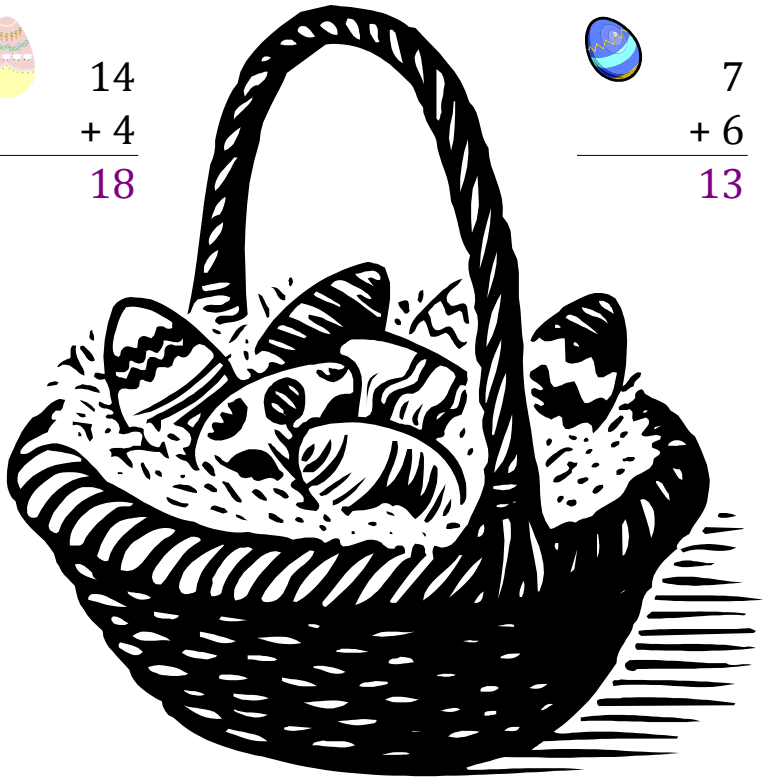

How many Easter eggs go in the basket?

12

Happy Easter from Math-Drills.Com!

Easter Eggs in a Basket (G)

Put Easter eggs with sums greater than 25 in the basket.

18 + 20

24 + 5

19 + 6

19 + 13

3 + 2

6 + 11

19 + 19

21 + 17

21 + 16

18 + 3

13 + 13

19 + 22

15 + 21

22 + 17

7 + 14

5 + 18

3 + 15

12 + 4

5 + 7

8 + 9

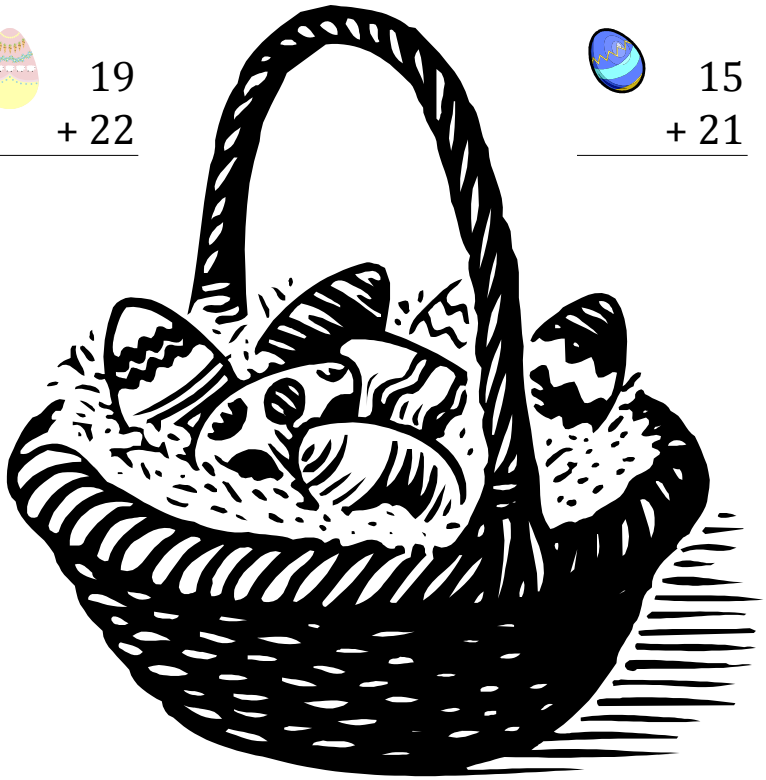

How many Easter eggs go in the basket?

Happy Easter from Math-Drills.Com!

Easter Eggs in a Basket (G) Answers

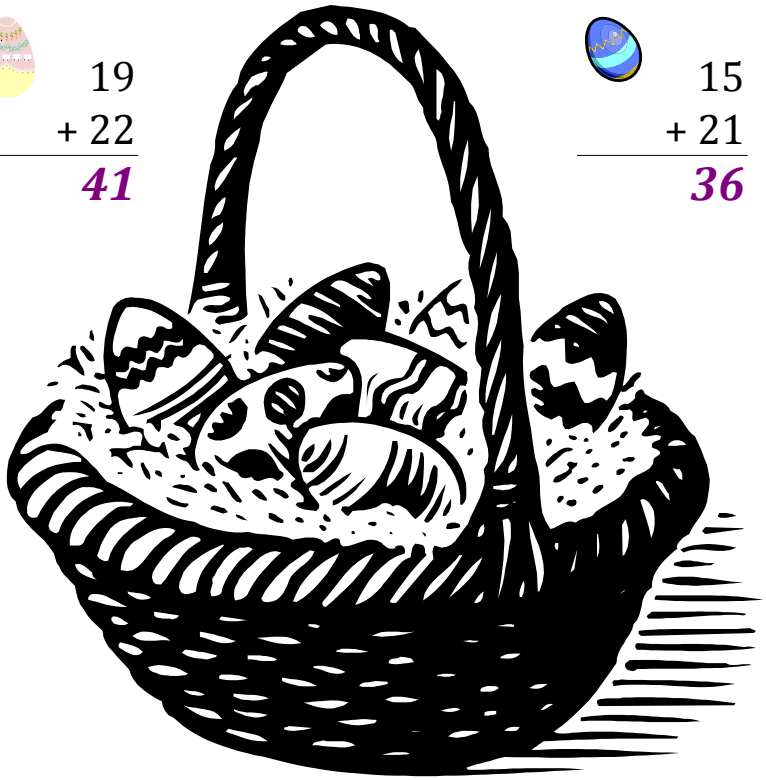

Put Easter eggs with sums greater than 25 in the basket.

18 + 20 = ***38***	24 + 5 = ***29***	19 + 6 = 25	19 + 13 = ***32***	3 + 2 = 5
6 + 11 = 17	19 + 19 = ***38***	21 + 17 = ***38***	21 + 16 = ***37***	18 + 3 = 21
13 + 13 = ***26***	19 + 22 = ***41***		15 + 21 = ***36***	22 + 17 = ***39***
7 + 14 = 21				5 + 18 = 23
3 + 15 = 18				12 + 4 = 16
5 + 7 = 12				8 + 9 = 17

How many Easter eggs go in the basket?

10

Happy Easter from Math-Drills.Com!

Easter Eggs in a Basket (H)

Put Easter eggs with sums greater than 25 in the basket.

11 + 7

3 + 21

11 + 16

7 + 9

7 + 2

9 + 19

20 + 18

16 + 2

16 + 13

11 + 25

6 + 22

8 + 7

14 + 10

3 + 24

10 + 21

23 + 14

6 + 17

12 + 2

20 + 20

10 + 23

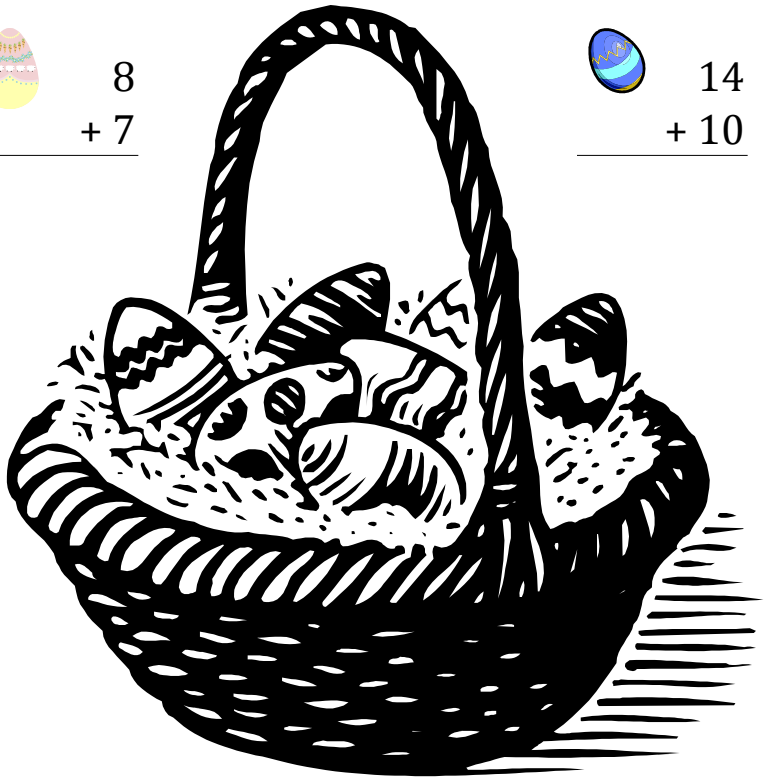

How many Easter eggs go in the basket?

Happy Easter from Math-Drills.Com!

Easter Eggs in a Basket (H) Answers

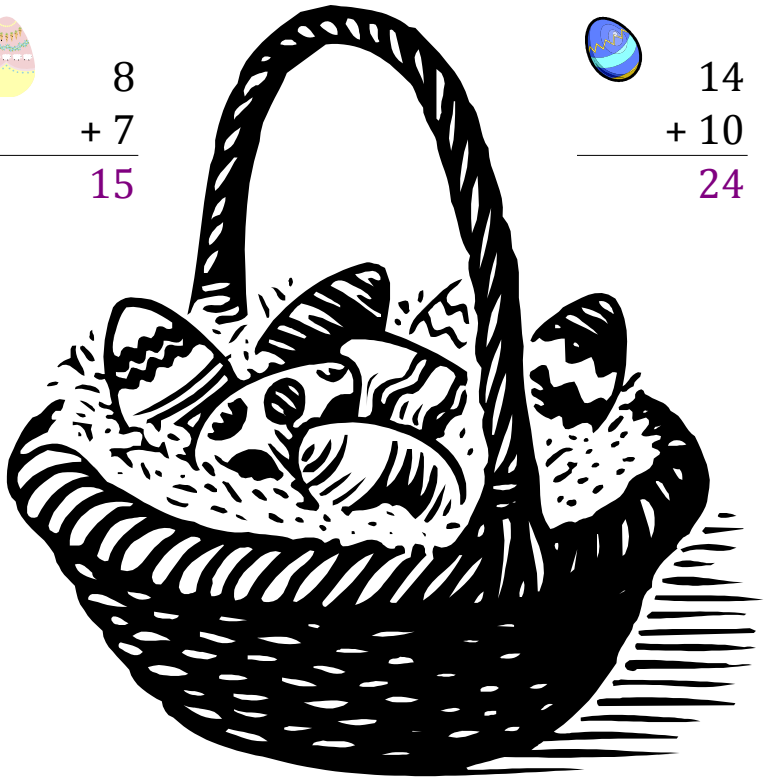

Put Easter eggs with sums greater than 25 in the basket.

11 + 7 = 18	3 + 21 = 24	11 + 16 = ***27***	7 + 9 = 16	7 + 2 = 9
9 + 19 = ***28***	20 + 18 = ***38***	16 + 2 = 18	16 + 13 = ***29***	11 + 25 = ***36***
6 + 22 = ***28***	8 + 7 = 15		14 + 10 = 24	3 + 24 = ***27***
10 + 21 = ***31***				23 + 14 = ***37***
6 + 17 = 23				12 + 2 = 14
20 + 20 = ***40***				10 + 23 = ***33***

How many Easter eggs go in the basket?

11

Happy Easter from Math-Drills.Com!

Easter Eggs in a Basket (I)

Put Easter eggs with sums greater than 25 in the basket.

25 + 4

13 + 12

14 + 21

3 + 3

23 + 24

13 + 19

8 + 19

6 + 4

6 + 18

17 + 14

16 + 3

19 + 17

24 + 3

5 + 18

14 + 13

21 + 24

8 + 20

18 + 4

10 + 8

14 + 8

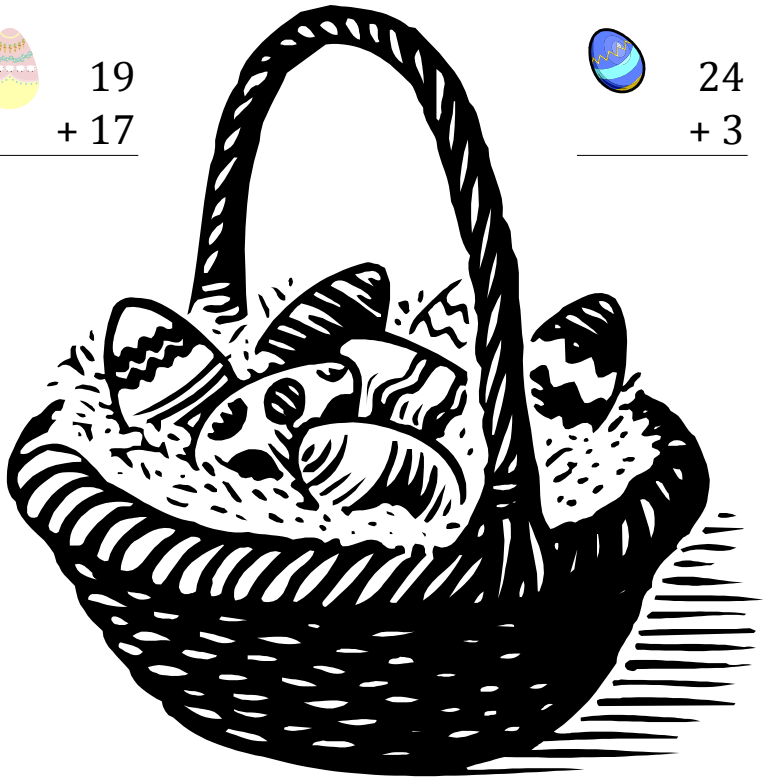

How many Easter eggs go in the basket?

Happy Easter from Math-Drills.Com!

Easter Eggs in a Basket (I) Answers

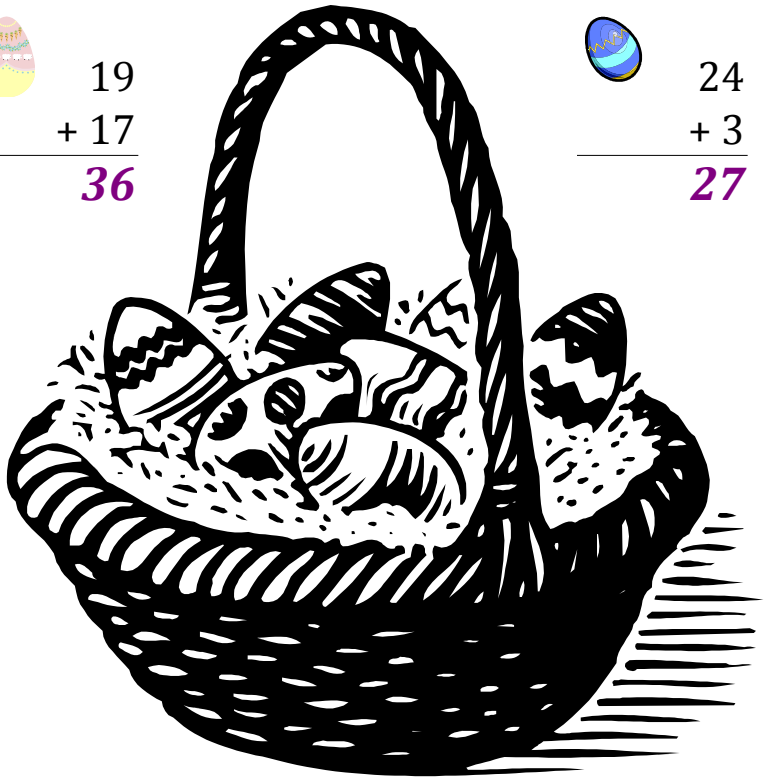

Put Easter eggs with sums greater than 25 in the basket.

25 + 4 = ***29***	13 + 12 = 25	14 + 21 = ***35***	3 + 3 = 6	23 + 24 = ***47***
13 + 19 = ***32***	8 + 19 = ***27***	6 + 4 = 10	6 + 18 = 24	17 + 14 = ***31***
16 + 3 = 19	19 + 17 = ***36***		24 + 3 = ***27***	5 + 18 = 23
14 + 13 = ***27***				21 + 24 = ***45***
8 + 20 = ***28***				18 + 4 = 22
10 + 8 = 18				14 + 8 = 22

How many Easter eggs go in the basket?

11

Happy Easter from Math-Drills.Com!

Easter Eggs in a Basket (J)

Put Easter eggs with sums greater than 25 in the basket.

21 + 2

6 + 25

18 + 20

5 + 23

22 + 25

20 + 8

12 + 4

11 + 11

2 + 2

7 + 20

3 + 2

18 + 6

10 + 21

10 + 11

16 + 18

6 + 13

5 + 7

10 + 5

15 + 23

20 + 11

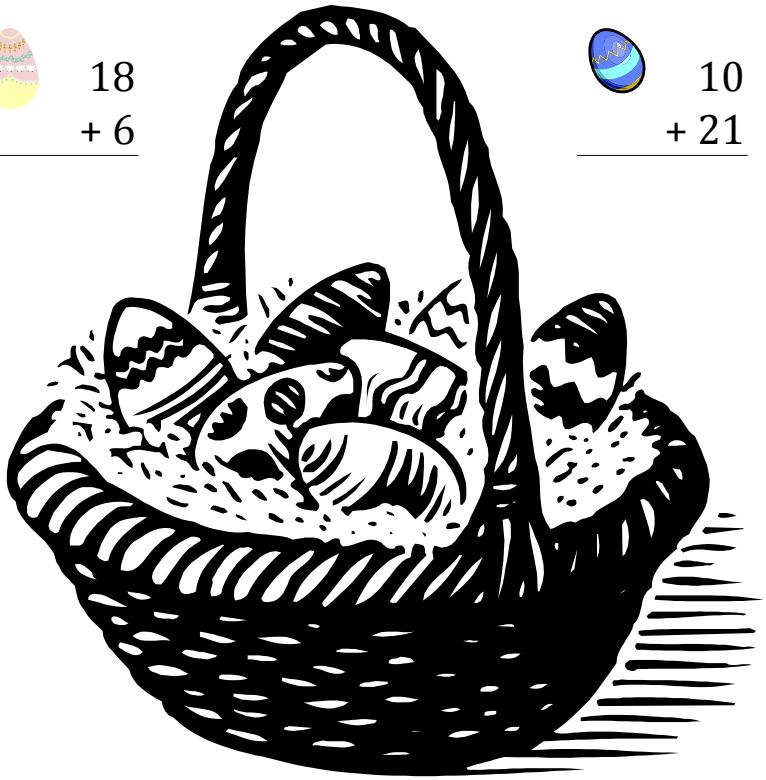

How many Easter eggs go in the basket?

Happy Easter from Math-Drills.Com!

Easter Eggs in a Basket (J) Answers

Put Easter eggs with sums greater than 25 in the basket.

21 + 2 = 23	6 + 25 = ***31***	18 + 20 = ***38***	5 + 23 = ***28***	22 + 25 = ***47***
20 + 8 = ***28***	12 + 4 = 16	11 + 11 = 22	2 + 2 = 4	7 + 20 = ***27***
3 + 2 = 5	18 + 6 = 24		10 + 21 = ***31***	10 + 11 = 21
16 + 18 = ***34***				6 + 13 = 19
5 + 7 = 12				10 + 5 = 15
15 + 23 = ***38***				20 + 11 = ***31***

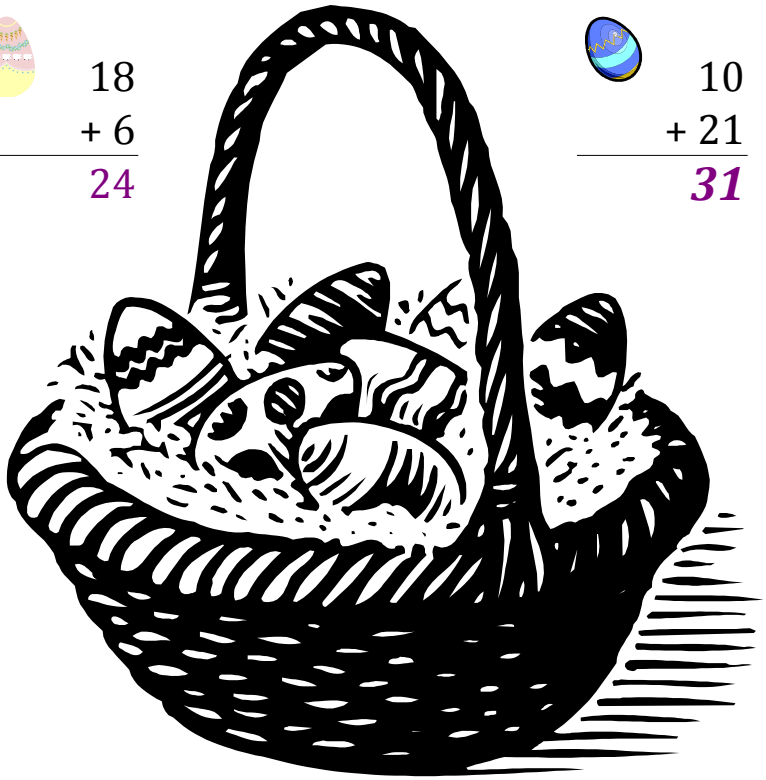

How many Easter eggs go in the basket?

10

Happy Easter from Math-Drills.Com!